For more materials visit www.educationobserver.com/forum

UCO BANK 09

GENERALAWARENESS

Q.1. Recently, U.S. has approved the sale of eight Boeing P-8I Maritime Petrol Aircraft. What is its cost?
a) $ 2.1 bn
b) $ 1.5 bn
c) $ 3 bn
d) $ 2.5 bn
e) None of these

Q.2. When was LIC established?
a) 1972
b) 1956
c) 1974
d) 1966
e) None of these

Q.3. Who was defeated by Babar in 1st Battle of Panipat (1526 A.D.)?
a) Ibrahim Lodhi
b)MahmoodLodhi
c)RanaSanga
d) Akbar
e) None of these

Q.4. Which of the following country will open a Commercial Investment Office in India?
a) Russia
b) China
c) Chile
d) Brazil
e) None of these

Q.5. Where "FifthWorldWater Forum" took place?
a) Turkey
b) Japan
c) Russia
d) China
e) None of these

Q.6. Singapore will host the 15thWorld Conference on Tobacco or Health in----------
a) 2010
b) 2014
c) 2015
d) 2012
e) None of these

Q.7. Which of the following was a prominent leader of Ghadar Party?

For more materials visit www.educationobserver.com/forum

a) B.G. Tilak
b)Hardayal
c)M.Mitra
d)Bipin Chandra Pal
e) None of these

Q.8. How many new IT Gyan Kendra would be set up by Rajasthan?
a) 1200
b) 800
c) 1000
d) 500
e) None of these

Q.9. Who was first Viceroy of India?
a) Lord Canning
b) Lord Hastings
c) Lord Minto
d) Lord Curzon
e) None of these

Q.10. Who has been appointed as next high commissioner to Pakistan?
a)SharatSabharwal
b) D.C. Kumaria
c) R.C. Deka
d)NeelamKapoor
e) None of these

Q.11. When "The Earth Hour" was observed?
a) March,8
b)March,28
c)March,14
d)March,26
e) None of these

Q.12. Which country has recently deployed ballistic missile destroyers for its defence in sea?
a) N. Korea
b) China
c) U.S
d) Japan
e) None of these

Q.13. What is LOHAFEX?
a) The Indo-German Antarctic Scientific Expedition
b) The Indo-U.S. Antarctic Scientific Expedition
c) The Indo-Russian Antarctic Scientific Expedition
d) The Sino-Indian Antarctic Scientific Expedition
e) None of these

For more materials visit www.educationobserver.com/forum

Q.14. With which of the following Ashok Mehta Committee related?
a) Recommendation related to policies andmethod in Higher Education Civil Examination & Admission
b) Recommendation for establishment of second stage Panchayati Raj institutions.
c) Recommendation for inclusion of constitutional reforms and fundamental duties.
d) Recommendation responsible for council of minister in economic planning
e) None of these

Q.15. Why ink pen leaks out in an aeroplane?
a) Due to high speed of aeroplane
b) Due to temperature difference
c) Because Atmosphere pressure increases.
d) Pressure of ink inside is more than the ambient pressure.
e) None of these

Q.16. In --------- the right of private property was dropped from the list of fundamental rights.
a) 24th Amendment
b) 44th Amendment
c) 46th Amendment
d) 34th Amendment
e) None of these

Q.17. By taking cells from a cancerous tumours and reprogramming them to create those identical to the human nervous system, scientists have recently developed ----
a) Artificial brain
b) Artificial kidney
c) Artificial lungs
d) Artificial celebrum
e) None of these

Q.18. What is the meaning of secular state?
a) The state is anti-religious
b) The state has a religion
c) The state is irreligious
d) The state is impartial in the matter of religion.
e) None of these

Q.19. What is the reason behind the RIL-RPL merges?
a) It creates one-fourth of the world's total complex refining capacity.
b) The company became the world's single largest refining company
c) The company became the world's 18th largest refining company
d) Only 1 and 2
e) None of these

Q.20. What was the FDI inflow in the beginning of the current year?
a) $2.73 bn
b) $ 1.76 bn
c) $1.26 bn

For more materials visit www.educationobserver.com/forum

d) $ 2.43 bn
e) None of these

Q.21. Which of the following is the largest trade partner of India?
a) U.S
b) E.U
c) Arab countries
d) China
e) None of these

Q.22. According to the Forbes list the global billionaire club has become poorer by $ 2 trillion in the phase of global recession.Who among the following 25 richest Indian's has/have saw their net worth rise?
a)Malvinder
b)Shivender Singh
c) K.P. Singh
d) 1 & 2
e) None of these

Q.23. Which of the following statements is/are true about Power in India?
(A) India's capacity of manufacturing power equipment is set to increase four fold to around 43,000mw over next five years.
(B) Additional 33,000 mw of equipment manufacturing capacity is expected to be added by the end of 2015
(C) India targets to achieve 80,000 mw power in the current plan period
a) A & B
b) B & C
c) A & C
d) All
e) None of these

Q.24. Howmuch growth rate has been recorded by central PSUs during first half of 2008-09?
a) 36%
b) 30%
c) 49%
d) 56%
e) None of these

Q.25. Which of the following statements is/are true about Handi Craft Export in India?
(A) India's handicraft has been the worst suffer because of global economic meltdown as ex ports dipped down by 50% to $13.53 bn.
(B) Handi-Craft items will be included in VKGUY.
(C) Only 70 items have been included in VKGUY
a) A & B
b) B & C
c) A & C
d) All
e) None of these

For more materials visit www.educationobserver.com/forum

Q.26. To whom Vice-President Hamid Ansari presented Bharat Asmita National Award?
a) Anil Kakodar
b)Dilip Kumar
c) O.P. Bhatt
d)Pratyush Nigam
e) None of these

Q.27. In which of the following state "Exercise Tropex 2009" conducted?
a) Rajasthan
b)Gujrat
c)Hryana
d) U.P.
e) None of these

Q.28. ----------are the most common natural disaster in India .
a) Land Slide
b) Earthquake
c) Floods
d) Cyclone
e) None of these

Q.29. The constitution distributes legislative powers between Parliament and State Legislature as per list entries in the ---------- schedule to the constitution?
a) 7
b) 5
c) 2
d) 3
e) None of these

Q.30. Which of the following statements is/are true about NKCs recommendation?
a) Establishment of an Independent Regulatory Authority for Higher education [IRAHE] which would be responsible for setting the criteria and deciding on entry.
b) Provision of knowledge of services and e-governance to increase transparency of government functioning and empower citizen.
c) Infrastructure development like libraries and laboratories; connectivity to be monitored and upgraded on regular basis
d) All of the above
e) None of these

Q.31. Under which of the following article right to education in a fundamental right?
a) 14th
b) 23rd
c) 21st
d) 26th
e) None of these

Q.32. Why, recently Suman Sharma was in news?

For more materials visit www.educationobserver.com/forum

a) Became the world's first women to flyMiG-35
b) Became the world's first women to fly C-130J
c) Became the world's first to women to fly P-8I
d) 1 and 2 both
e) None of these

Q.33. Which of the following is land locked river?
a) Tapti
b) Krishna
c)Luni
d)Narmada
e) None of these

Q.34. Bill for the universal education to all children's is estimated to cost ----------a year to implement.
a) Rs. 45,000 cr.
b) Rs. 60,000 cr.
c) Rs. 65,000 cr.
d) Rs. 55,000 cr.
e) None of these

Q.35. Who received "SaraswatiSamman ----2008"?
a)Harbhajan Singh
b)ZakirHussain
c) Lakshmi Nandan Bora
d)GundappaVishwanath
e) None of these

Q.36. Where India's largest-ever air show "Aero India 2009" took place?
a) Pune
b) Bangalore
c) Delhi
d) Haryana
e) None of these

Q.37. Currently LIC in India has -------Zonal Offices .
a) 7
b) 8
c) 6
d) 9
e) None of these

Q.38. India is most culturally, linguistically and genetically diverse geographical entity after the -------.
a) U.S.A
b) African continent
c) Switzerland
d) Australian continent
e) None of these

For more materials visit www.educationobserver.com/forum

Q.39. In which of the following year the Life Insurance Act and the Provident Fund Act were passed?
a) 1914
b) 1916
c) 1912
d) 1919
e) None of these

Q.40. Raj RajeshwariMahilaKalyan Yojana---
a) Provides security to women in age group of 10 to 75 years irrespective of their income, occupation or vocation
b) It covers girl child in a family upto age 18 years whoseparents age does not exceed 60 years.
c) It covers women above 55 years of age.
d) It provides security to all women.
e) None of these

Q.41. Nearly how many branches of LIC are located in India?
a) 2048
b) 1058
c) 2098
d) 3008
e) None of these

Q.42. Recently, in which state the post of Inspector General (zone) was abolished?
a) M.P.
b) U.P.
c) Delhi
d) Punjab
e) None of these

Q.43. To ensure employees health and safety, which of the following national policy was approved by? the Union Government?
(A) Safety **(B)** Health **(C)** Environment
a) A & B
b) B & C
c) A,B & C
d) A & C
e) None of these

Q.44. LIC, being largest employer in India, is headed by -------- officers.
a) 5
b) 3
c) 4
d) 6
e) None of these

Q.45. Which of the following is not an objective of LIC?
a) Act as trust of the insured public in their individual and collective capacities.
b) Maximize mobilization of people's savings bymaking insurance-linked savings adequately attractive.

For more materials visit www.educationobserver.com/forum

c) Conducting business with outmost economy and with full realization on that the money belongs to policy holders.
d) All of the above are objective of LIC
e) None of these

Q.46. Who appoints Election Commissioner of India?
a) President
b) Prime Minister
c) Parliament
d)Chief Justice
e) None of these

Q.47. Which gas is used for artificial ripening of fruits?
a) Methane
b) Acetylene
c) Butane
d) Propane
e) None of these

Q.48. Which of the following is related to Indus Valley civilization?
a) Bronze Age
b)Mesolithic Age
c)Neolithic Age
d) Palalethic Age
e) None of these

Q.49. What is the full form of CDMA, a mobile technology used widely?
a) Code Decoder Multiple Access
b) Code Division Multiple Access
c) Code Division Multiplexor Access.
d) Code Decode Multiplexor Access.
e) None of these

Q.50. At present, who is the chairman of LIC?
a) D.K. Mehrotra
b) Thomas Mathew
c) A. Dasgupta
d) T.S. Vijayan
e) None of these

ENGLISHLANGUAGE

Read the following passage carefully and answer the questions given below it. Certain words, phrases are printed in **bold** to help you to locate them while answering some of the questions.
The news from China in recent weeks has been **dire**. Violent strikes and protests are reported almost daily. Millions of workers are out of jobs. Economic indicators presage more gloom, with electricity production for industry falling 4% in October, the first time it has declined in a decade. So is China – the "fragile superpower," as historian Susan Shirk memorably termed it- about to experience the one thing

For more materials visit www.educationobserver.com/forum

its leaders have feared for years : a so-called hard landing of its economy that could spark widespread social unrest?
How will China Weather the Financial Storm? China's View of the Financial Meltdown : Alarmed But Confident. Behind the Global Markets' Meltdown. The gloom-and-doom camp makes a persuasive case. Nouriel Roubini, a professor at New York University, had been warning for years of the dangers of an international financial implosion - and the current economic crisis proved him depressingly right. In a recent article Roubini has laid out a bleak scenario for China. "The risk of a hard landing in China is sharply rising," he writes. "A deceleration in the Chinese growth rate ... is highly likely, and an even worse outcome cannot be ruled out." But a clique of China specialists inside the country predicts a different outcome. They believe that a range of factors unique to China will not only preserve it from the worst of the global meltdown but also keep its economy chugging along at about 8% GDP growth in 2009. So who's right? I'd go with the locally based economists. While the U.S. fiscal package is unlikely to add even 1 percentage point to American growth, a recent report by Merrill Lynch estimates that the $600 billion stimulus Beijing unveiled in mid-November will likely add 3 percentage points. (And that was before China's provinces **unveiled** their own $1.4 trillion bailout plan, which depends on a massive infrastructure-building spree to boost the economy.) Such growth would be unachievable in other economies. But China remains a special mixture of raging capitalism resting on a foundation of state domination. "People who don't follow China on a regular basis can miss some of the underlying drivers of growth," says Arthur Kroeber, a Beijing-based economist, who cites factors such as changing demographics, the adoption of new technology from developed countries and rapid urbanization.
Yes, there will be plenty of pain. Kroeber and others predict a rough next few months. They also concede that a sharp decline in exports will hit China hard, possibly cutting 2.5 percentage points off growth in 2009. There's also the strong likelihood that tens of millions of dollars will disappear into China's bridges to nowhere - or into the pockets of corrupt local officials. Still, if any government can drive change by diktat, it's the Chinese Communist Party. Doomsayer Roubini writes: 'The government cannot force corporations to spend or banks to lend." In fact, Beijing can do exactly that - and is doing so now. "On the outside, China's banks do look a lot more like normal Western commercial banks," says an investment-bank analyst with a decade of experience in China. "But every single senior officer right down to the manager of the smallest branch in Inner Mongolia is a Party member. And when the Party says, **'Jump or we're all in trouble,' they say, 'How high?'**" The same principle applies to state-owned enterprises, which account for about a third of the nation's GDP. Some of the problems China now faces are a result of economic policies that are finally kicking in at an inopportune time. Concerned earlier this year about spiking inflation and a **blistering** yearly growth rate of 11% or more, China's economic czars set out to cool things down. They introduced tough labor laws designed to **decelerate** production of lower-value-added goods. It's in that sector that hundreds of thousands of workers are now losing jobs. The same holds true for the bubbling property market, where Chinese authorities conveyed to potential home buyers that they would be wise to hold off. "The government basically said, 'You'd be an idiot to buy an apartment right now because we're going to make sure that prices drop like a stone'," says the investment-bank analyst. "Chinese people stopped buying. Now the government is telling them, 'It would be a great time to buy, and the banks will be happy to lend to you.' Of course people will start buying again." China's current economic **woes** come at a **momentous** point in history. Dec. 18 marks the 30th anniversary of when Deng Xiaoping launched the nation into the most extraordinary burst of economic development the world has ever seen. For almost this entire period, outsiders have been predicting that it wouldn't last. And each time, China has forged ahead. The financial crisis has led the whole world into uncharted territory. But the one constant in this changing world may be China's ability to surprise once more.

Q.51. Which of the following was the prediction of Roubini regarding China?

For more materials visit www.educationobserver.com/forum

(A) Retardation in rate of growth and financial crisis.
(B) Preservation of China's financial well-being in spite of global meltdown.
(C) Increasing risk of a hard landing.
a) Only(A) & (B)
b) Only (B) & (C)
c) Only (A) & (C)
d) All the three
e) None of these

Q.52. Which of the following statements is definitely **TRUE** in the context of the passage?
(A) The Chinese economists introduced tough labour laws to counter decline in production of lower value added goods.
(B) It is felt that Chinese economy will stand upright despite the global meltdown.
(C) Chinese economy is a blend of capitalism and state domination.
a) (A) & (B) only
b) (B) & (C) only
c) (A) & (C) only
d) All the three
e) None of these

Q.53. In the context of the passage, what is the belief nurtured by China specialist in the period of global meltdown?
(A) China has certain unique factors that would effectively counter the global meltdown.
(B) China will be able to maintain 8% GDP growth in the coming year.
(C) China's superpower has now become vulnerable in the light of global meltdown.
a) (A) only
b) (B) & (C) only
c) (A) & (C) only
d) (A) & (B) only
e) None of these

Q.54. Which of the following are the factors that are in favour of China during the crisis period?
(A) Changing demographics.
(B) Import and adoption of modern technology from developed countries.
(C) Slow but steady organization.
a) (A) & (B) only
b) (B) & (C) only
c) (A) & (C) only
d) All the three
e) None of these

Q.55. 'Jump or we're all in trouble,' they say, 'How high?' What does this sentence signify?
(A) All the decision makers in banks in China fall in line with the political parties' diktat.
(B) The decision making bankers always question the party leaders'decisions.
(C) The bank officials are not bound and willing to work under domination of political party.
a) (A) only
b) (B) only
c) (C) only

For more materials visit www.educationobserver.com/forum

d) (B) & (C) only
e) All the three

Q.56. What is the impact of America's fiscal package on its growth?
a) It is likely to boost economy
b) It will reduce the financial crisis substantially
c) The US$ 600 bn will definitely boost economy.
d) There will be only negligible addition to the growth rate
e) None of these

Q.57. What seems to be the root cause for the disturbances in China in the recent times?
(A) Violent strikes and protests by workers.
(B) Retrenchment of large number of employees.
(C) Threat to Chinese superpower from other countries.
a) Only (A)
b) Only (B)
c) Only (C)
d) All the three
e) None of these

Q.58. Which of the following can be the most correct prediction about China's facing economic crisis?
(A) The burst of economic development of China is not going to last any longer.
(B) China, like most of the countries in the world, will land into uncharted territory in the face of financial crisis.
(C) Though China has forged ahead in the past, this time it will not succeed in countering the global meltdown effectively.
a) (A) & (B) only
b) (B) & (C) only
c) (A) & (C) only
d) All the three
e) None of these

Q.59. Most of the Chinese workers are losing job in ——
(A) Investment Banks. **(B)** Property Market. **(C)** Lower Value Added Goods.
a) All the three
b) (A) & (B) only
c) (B) & (C) only
d)(A) & (C) only
e) None of these

Choose the word which is most nearly the SAME in meaning as the word given in **bold** as used in the passage.

Q.60. Blistering
a) comfortable
b) existing
c) worrying
d) baffling

For more materials visit www.educationobserver.com/forum

e) scorching

Q.61. Woes
a) oaths
b)flamboyancies
c) miseries
d) shambles
e) feasibilities

Q.62. Decelerate
a) up-beat
b) re-invent
c) escalate
d) slow-down
e) de-activate

Choose the word/group of words which is most **OPPOSITE** in meaning of the word given in **bold** as used in the passage.

Q.63. Unveil
a) conceal
b) display
c) explore
d) deplore
e) reveal

Q.64. Dire
a) terrible
b) wonderful
c) unpleasant
d) healthy
e) inextinguishable

Q.65. Momentous
a) earth-shattering
b) significant
c) unsynchronizable
d) inevitable
e) trivial

In each sentence below one word has been printed in **bold.** Below the sentence, five words are suggested; one of which can replace the word printed in **bold,** without changing the meaning of the sentence. Find out the appropriate word in each case.

Q.66. The group of people burnt the **effigy** of the lawyer as a mark of their irritation.
a) briefcase
b) files
c) dummy

For more materials visit www.educationobserver.com/forum

d) copy
e) dress

Q.67. Despite the unpleasant incidence, the manager didn't nurture any **animosity.**
a) instinct
b) hatred
c) goodwill
d) ambiguity
e) prejudice

Q.68. 'Equal pay for **substantially** equal work is the situation even in public sector banks these days. a) equitably
b) similarly
c) measurably
d) exactly
e) considerably

Q.69. We don't mind performing any job however **tedious** it may be.
a) tidy
b) abominable
c) exhaustive
d) boring
e) exciting

Q.70. He appeared so naturally **effervescent** that everybody stood up and greeted him.
a) exuberant
b) expressionless
c) composed
d) emotional
e) indisposed

Rearrange the following six sentences (A), (B), (C), (D), (E) and (F) in the proper sequence to form a meaningful paragraph; then answer the questions given below them.
(A) What appears to be emerging is a new kind of warfare.
(B) This does not mean the advocacy of isolation or going back to concept of a nut-and-bolt form of self-reliance.
(C) Issues of national security are no longer simple considerations of defence but are closely intertwined with many other aspects.
(D) We need to address newer and more sophisticated concepts of protecting our strategic interests.
(E) Trade, commerce, investment, creation of knowledge base and its application are dependent on national security.
(F) If a country does not learn to master these new realities of life, all our aspirations to ensure the prosperity of our people may come to naught.

Q.71. Which of the following should be the **THIRD** statement after rearrangement?
a) (A)
b) (B)
c) (C)

For more materials visit www.educationobserver.com/forum

d) (D)
e) (E)

Q.72. Which of the following should be the **SIXTH (LAST)** statement after rearrangement?
a) (A)
b) (B)
c) (C)
d) (D)
e) (E)

Q.73. Which of the following should be the **FOURTH** statement after rearrangement?
a) (F)
b) (D)
c) (E)
d) (A)
e) (B)

Q.74. Which of the following should be the **FIRST** statement after rearrangement?
a) (A)
b) (B)
c) (C)
d) (D)
e) (E)

Q.75. Which of the following should be the **SECOND** statement after rearrangement?
a) (F)
b) (E)
c) (D)
d) (C)
e) (B)

Which of the phrases a), b), c) and d) given below should replace the phrase given **in bold** in the following sentence to make the sentence grammatically correct. If the sentence is correct as it is and 'No correction is required', mark e) as the answer.

Q.76. Over-exploitation of ground water **has lead to levels falling drastically** and cause draughts.
a) has been led to levels falling drastically
b) was leading levels to be fallen drastically
c) has led to levels falling drastically
d) was being led to levels fell drastically
e) No correction required

Q.77. If you should need my help, please feel free to tell me.
a) If you are in need for
b) If you would need
c) Should you need
d) In case you felt need
e) No correction required

For more materials visit www.educationobserver.com/forum

Q.78. Global recession forces us to think that public and government **should not stop to spending** money on buying houses, cars and other consumables.
a) should not stop spending
b) shall not be stopped to spend
c) will not stop to spend
d) should not be stopping to spend
e) No correction required

Q.79. The boycott by labour unions on attending to work **has been lifted temporarily.**
a) have been temporarily lifted
b) have been lifting temporarily
c) had been lifting temporary
d) has been lifted temporarily
e) No correction required

Q.80. One of the terrorists arrested **have opened admittance** that he had resorted to firing.
a) have open admittance
b) has openly admitted
c) has opened admittance
d) have been open admittances
e) No correction required

Q.81. I.T. experts **may have to stop hunting** for better job opportunities as these are not so easily available now.
a) might have to stop hunting
b) should have to stop hunt
c) may be stopping the hunting
d) must have been hunting
e) No correction required

Q.82. In the **recent held** cricket matches, most of the players scored more than 50 runs.
a) recent holding
b) recently held
c) recently hold
d) recent holdings of
e) No correction required

Q.83. A committee **comprising imminent** members from various technical institutions was set up.
a) compromising with eminent
b) comprised imminent
c) comprising eminent
d) comprising of imminent
e) No correction required

Q.84. The yoga session **is most likelihood to start at** 6.00 a.m.
a) be most likely started by
b) is mostly liked to start at

For more materials visit www.educationobserver.com/forum

c) is mostly like to starting at
d) is most likely to start at
e) No correction required

Q.85. He went to the **blast location to save** his colleague who was stranded there.
a) blasting location to save
b) blast location for saving
c) blast location for safety
d) blast location so that to save
e) No correction required

In each question below four words which are numbered a), b), c) and d) have been printed in **bold** of which one may be wrongly spelt. The number of that word is the answer. If all the four words are correctly spelt, mark e) i.e. 'All Correct' as the answer.

Q.86. The **objective** of the **programme**is to **entertain** the **masses.**
a)**objective**
b)**programme**
c)**entertain**
d)**masses**
e)All Correct

Q.87. His **derogatory** remark **hummiliated**me, but I **controlled** my emotions and didn'tallow my work to be **affected** by it.
a)**derogatory**
b)**hummiliated**
c)**controlle**
d)**affected**
e)All Correct

Q.88. Their **endeavour** is **worthy** of **admiration** and **apreciation.**
a)**endeavour**
b)**worthy**
c)**admiration**
d)**apreciation**
e)All Correct

Q.89. Before he could **rich** the **site** of the maidan, the **criminals** had **decamped.**
a)**rich**
b)**site**
c)**criminals**
d)**decamped**
e)All Correct

Q.90. The **unscrupulous** elements involved in **snatching** ladies' **necklesses**have been **arrested.**
a)**unscrupulous**
b)**snatching**
c)**necklesses**

For more materials visit www.educationobserver.com/forum

d)**arrested**
e)All Correct

In the following passage, there are blanks, each of which has been numbered. These numbers are printed below the passage and against each, five words are suggested, one of which fits the blank appropriately. Find out the appropriate word in each case.

Employee misconduct, **(91)** of leave, tardiness, abuse of lunch hours or coffee breaks, **(92)** tocomply with the agency's procedures, or any other **(93)** of the employee/employer relationship are examples of problems for which disciplinary actions may be **(94)**. Such actions **(95)** from admonishments, warnings and oral or written reprimands **(96) (97)**, reduction-in-grade or pay, or removal. Many agencies have formalized **(98)** in tables of penalties or guidelines **(99) (100)** action.

Q.91.
a) submission
b) cancellation
c) demand
d) application
e) abuse

Q.92.
a) displeasure
b) failure
c) reluctance
d) anxiety
e) hesitation

Q.93.
a) variation
b) instance
c) form
d) breach
e) conduct

Q.94.
a) appropriate
b) sympathetic
c) harsh
d) unprecedented
e) exorbitant

Q.95.
a) root
b) disseminate
c) range
d) deviate
e) emerge

Q.96.

For more materials visit www.educationobserver.com/forum

a) to
b) even
c) with
d) into
e) for

Q.97.
a) punishment
b) memos
c) indiscipline
d) suspensions
e) curtailment

Q.98.
a) all
b) these
c) abundant
d) which
e) only

Q.99.
a) with
b) under
c) for
d) on
e) about

Q.100.
a) harsh
b) decent
c) quick
d) responsible
e) corrective

QUANTITATIVE APTITUDE

In the following questions two equations numbered I and II are given. You have to solve both the equations and—
Give answer
a) If X > Y
b) If X > Y
c) If X< Y
d) If X < Y
e) X = Y or the relationship cannot be established

Q.101.
I. x^2-14x + 48 = 0

For more materials visit www.educationobserver.com/forum

II. $y^2 + 6 = 5y$

Q.102.
I. $x^2 + 9x + 20 = 0$
II. $y^2 + 7y+12 = 0$

Q.103.
I. $x^2 = 529$
II. $y = \sqrt{529}$

Q.104.
I. $x^2 + 13x = -42$
II. $y^2 + 16y + 63 = 0$

Q.105.
I. $2x + 3y=14$
II. $4x+2y=16$

Q.106. In howmany different ways can the letters of the word '**INCREASE**' be arranged?
a) 40320
b)10080
c) 64
d)20160
e) None of these

Q.107. What would be the compound interest accrued on an amount of Rs. 8,400/@12.5 p.c.p.a. at the end of 3 years? (rounded off to two digits after decimal)
a) Rs.4205.62
b) Rs.2584.16
c) Rs.3560.16
d) Rs.3820.14
e) None of these

Q.108. What is the area of a circle whose circumference is 1047.2 metres?
a) 87231. 76 sq.mts.
b) 851 42.28 sq.mts.
c) 79943.82 sq.mts.
d) 78621. 47 sq.mts.
e) 69843.23 sq.mts.

Q.109. The ratio of the ages of a father and son is 1 7 : 7 respectively. 6 years ago the ratio of their ageswas 3 : 1 respectively. What is the father's present age?
a) 64
b) 51
c) 48
d) Cannot be determined
e) None of these

For more materials visit www.educationobserver.com/forum

Q.110. Karan starts a business by investing Rs.60,000/-. 6 months later Shirish joins him by investingRs.1 ,00,000/-. At the end of one year from the commencement of the business, they earn a profitof Rs.1 ,51 ,800/-. What is Shirish's share of the profit?
a) Rs.55,200/-
b) Rs.82,800/-
c) Rs.62,500/-
d) Rs.96,600/-
e) None of these

In the following number series only one number is **wrong.** Find out the **wrong** number.

Q.111. 4 6 18 49201 1011
a) 1011
b) 201
c) 18
d) 49
e) None of these

Q.112. 4872 108 162 243 366
a) 72
b) 108
c) 162
d) 243
e) None of these

Q.113. 2 54 300 1220 3674 7350
a) 3674
b) 1220
c) 300
d) 54
e) None of these

Q.114. 8 27 64 125 218 343
a) 27
b) 218
c) 125
d) 343
e) None of these

Q.115. 19 68 102 129 145 154
a) 154
b) 129
c) 145
d) 102
e) None of these

For more materials visit www.educationobserver.com/forum

Study the table carefully to answer the questions that follow :

PERCENTAGEOFMARKSOBTAINED BY SIX STUDENTS IN SIX DIFFERENT SUBJECTS

Subject Student	Maths (out of 150)	English (out of 75)	Science (out of 125)	Hindi (out of 50)	Social Studies (out of 100)	Marathi (out of 25)
A	74	68	62	68	81	74
B	64	72	82	68	63	66
C	72	84	78	66	77	70
D	78	82	64	70	69	84
E	82	64	84	72	65	60
F	68	72	74	74	83	80

Q.116. If to pass in the exam, a minimum of 54 marks in English and minimum 93 marks in Science are required, how many students passed the exam?
a)One
b) Four
c)Two
d) Three
e) None of these

Q.117. Which student scored the highest marks in all subjects together?
a) F
b) E
c) B
d) C
e) None of these

Q.118. What are the averagemarks obtained by all students together in Hindi? (rounded off to two digitsafter decimal)
a) 35.02
b) 32.68
c) 31.33
d) 30.83
e) None of these

Q.119. What is the overall percentage of marks obtained by F in all subjects together?
a) 74
b) 72
c) 75
d)78
e) None of these

Q.120. What are the total marks obtained by B in Maths and Social Studies together?
a) 153
b) 159

For more materials visit www.educationobserver.com/forum

c) 146
d) 149
e) None of these

What should come in place of the question mark (?) in the following questions?

Q.121. $21^{?} \times 21^{6.5} = 21^{12.4}$
a) 18.9
b) 4.4
c) 6.9
d) 16.4
e) None of these

Q.122. 12.25 ×? × 21.6 = 3545.64
a) 14.8
b) 12.6
c) 15.8
d) 13.4
e) None of these

Q.123. 15.5% of 646 + 24.5% of 298 =?
a) 184.22
b) 173.14
c) 168.26
d) 137.41
e) None of these

Q.124. $2\frac{1}{3} + 1\frac{1}{5} + 2\frac{1}{4} = ?$
a) $8\frac{23}{60}$
b) $4\frac{53}{60}$
c) $5\frac{47}{60}$
d) $6\frac{37}{60}$
e) None of these

Q.125. $\sqrt[3]{4096} = ?$
a) 16
b) 26
c) 18
d) 24
e) None of these

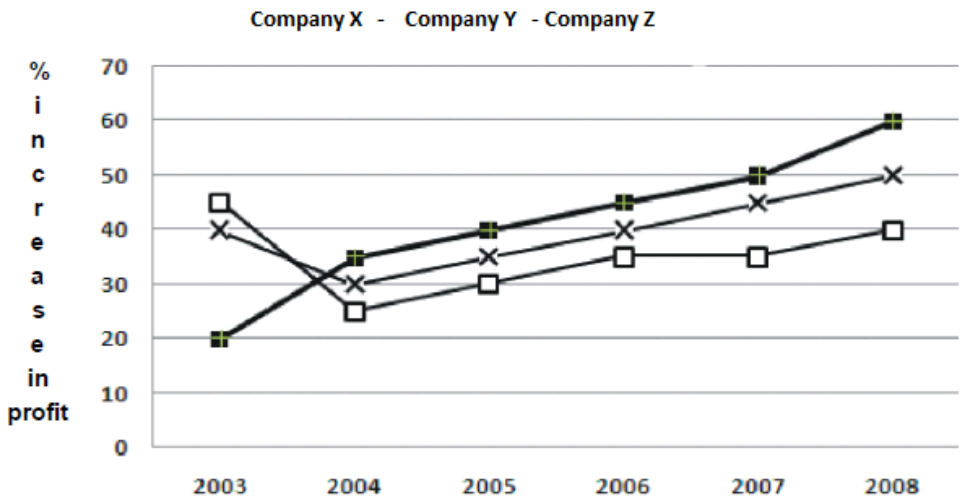

Study the graph carefully to answer the questions that follow:

PERCENT INCREASE IN PROFIT OF THREECOMPANIESOVER THE YEARS

For more materials visit www.educationobserver.com/forum

Q.126. What was the percent increase in profit of Company Y in the year 2008 from the previous year?
a) 2
b) 10
c) 20
d) 15
e) None of these

Q.127. What was the **approximate** percent increase of profit of Company Z in the year 2005 from the previous year?
a) 14
b) 21
c) 8
d) 26
e) 19

Q.128. If the profit earned by Company X in the year 2004 was Rs.2,65,000/-, what was its profit in the year 2006?
a) Rs.6,21,560/-
b) Rs.4,68,290/-
c) Rs.7,05,211/-
d) Rs.5,00,850/-
e) None of these

Q.129. What is the average percent increase in profit of Company Z over the years?
a) $41\frac{5}{6}$
b) $41\frac{2}{3}$
c) $28\frac{1}{6}$
d) $23\frac{1}{3}$
e) None of these

For more materials visit www.educationobserver.com/forum

Q.130. Which of the following statements is TRUE with respect to the graph?
a) Company X incurred a loss in the year 2004
b) The amount of profit earned by Company Y in the year 2006 and 2007 is the same
c) Company Z earned the highest profit in the year 2008 as compared to the other years
d) Profit earned by Company X in the year 2004 is lesser than the profit earned by Company Zin that year
e) None of these

What **approximate** value should come in place of the question mark (?) in the following questions? (Note: You are not expected to calculate the exact value.)

Q.131. $\sqrt[3]{1500}$ = ?
a) 11
b) 6
c) 15
d) 19
e) 4

Q.132. $1\frac{3}{5} * 2\frac{1}{7} * 7\frac{1}{3}$ = ?
a) 17
b) 13
c) 9
d) 29
e) 25

Q.133. 18.999×12.005×25.998 =?
a) 4860
b) 6470
c) 3320
d) 5930
e) 4590

Q.134. 11.5% of 666 × 18.3% of 888 =?
a) 15608
b) 12446
c) 10520
d) 18338
e) 11542

Q.135. 2898÷22 ÷ 2 =?
a) 278
b) 52
c) 66
d) 43
e) 263

For more materials visit www.educationobserver.com/forum

Study the table carefully to answer the questions that follow ;

NUMBEROF STUDENTS (IN LAKHS) STUDYING IN VARIOUS STANDARDS IN DIFFERENT STATES

Standard State	V	VI	VII	VIII	IX	X
P	2.5	2.8	4.3	2.9	4.1	4.3
Q	3.2	2.9	4.1	3.0	3.6	2.7
R	2.3	3.2	3.8	3.5	2.9	3.7
S	4.8	2.4	3.6	3.4	3.4	4.3
T	3.1	3.9	4.7	4.0	3.4	4.0
U	3.3	4.2	2.7	4.1	3.6	3.8

Q.136. Which standard has the highest total number of students from all states together?
a) VII
b)VIII
c)X
d) IX
e) None of these

Q.137. What is the total number of students studying in Standard VII from StateR and Standard VIII from State S?
a) 7200000
b)680000
c)72000
d) 6800000
e) None of these

Q.138. What is the respective ratio of number of students studying in Standard VI of State P to those studying in Standard X of State U?
a)$\frac{7}{8}$
b)$\frac{14}{19}$
c)$\frac{6}{7}$
d)$\frac{12}{13}$
e) None of these

Q.139. Number of students studying in Standard IX of State T formwhat percent of total number of students from that State? (rounded off to two digits after decimal)
a) 16.84
b) 12.95
c) 14.72
d) 15.34
e) None of these

For more materials visit www.educationobserver.com/forum

Q.140. What is the average number of students studying in Standard V from all states together?
a) 1800000
b) 3200000
c) 180000
d) 320000
e) None of these

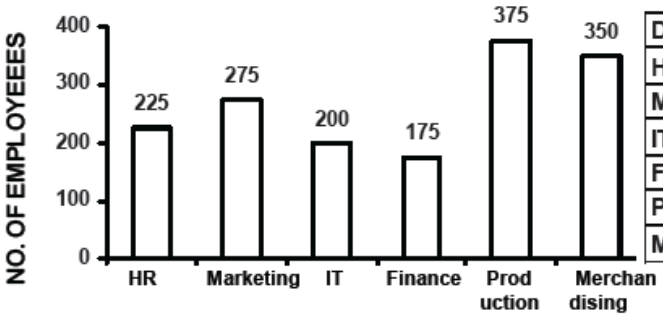

Study the graph carefully to answer the questions that follow:

NUMBEROF EMPLOYEESWORKINGIN DIFFERENT DEPARTMENTSOF AN ORGANIZATION AND THERATIO OFMALES TO FEMALES

Department	Males	Females
HR	9	16
Marketing	3	2
IT	9	31
Finance	2	3
Production	11	4
Merchandising	4	3

Q.141. What is the total number of Males working in all Departments together?
a) 755
b) 925
c) 836
d) 784
e) None of these

Q.142. What is the number of Females working in the HR department?
a) 158
b) 128
c) 136
d) 144
e) None of these

Q.143. What is the respective ratio of total number of employees working in the production department to those working in the Merchandising department?
a) 15:14
b) 8:7
c)14:15
d)7:8
e) None of these

Q.144. In which Department the lowest numbers of Females areworking?
a)Marketing

For more materials visit www.educationobserver.com/forum

b) Production
c)HR
d) Finance
e) None of these

Q.145. What is the total number of employees from all Departments together in the Organization?
a) 1500
b) 1575
c) 1525
d) 1625
e) None of these

Study the information carefully to answer the questions that follow :

In a school consisting of 2800 children, the ratio of girls to boys is 4: 3 respectively. All thechildren have taken different hobby classes viz. Singing, Dancing, Painting and Cooking. 20 percent of the boys take Painting Classes. The number of girls taking Dancing Classes is five-fourth of the number of boys taking the same. One-fourth of the girls take cooking classes. The total number of students taking cooking classes is 700. Two-fifth of the boys takes Singing Classes and the remaining boys take Dancing Classes. The girls taking Singing Classes is twice the number of boys taking the same. The remaining girls take Painting Classes.

Q.146. What is the respective ratio of boys taking painting classes to the boys taking Singing Classes?
a) 4:3
b) 2 :1
c) 6 : 5
d) 3:4
e) None of these

Q.147. The number of girls taking cooking classes is what percent of the total number of children in the school? (rounded off to the nearest integer)
a) 14
b) 20
c) 6
d) 26
e) None of these

Q.148. The number of boys taking cooking classes is what percent of the total number of children in the school? (rounded off to two digits after decimal)
a) 9.68
b) 12.61
c)10.71
d) 8.43
e) None of these

Q.149. What is the total number of children taking Dancing Classes?
a) 325
b) 445
c) 390

For more materials visit www.educationobserver.com/forum

d) 405
e) None of these

Q.150. What is the number of girls taking Painting Classes?
a)116
b) 15
c) 125
d) 28
e) None of these

REASONINGABILITY

Q.151. Four of the following five are alike in a certainway and so form a group.Which is the one that doesnot belong to that group?
a) 28
b) 42
c) 35
d) 21
e) 65

Q.152. '**MP**' is related to '**NQ**' in the same way as '**BE**' is related to ——.
a) CF
b) DG
c) CG
d) DF
e) None of these

Q.153. In a certain code **GONE** is written as **'5139**' and **NODA**L is written as '**31268'**. How is **LODGE**written in that code?
a) 81259
b) 84259
c)82459
d) 82659
e) None of these

Q.154. How many such digits are there in the number **52361984** each of which is as far away from thebeginning of the number as when the digits are rearranged in ascending order within the number?
a)None
b)One
c)Two
d)Three
e)Morethanthree

Q.155. In a certain code **MEADOW** is written as **BFNVNC**. How is **CORNER** written in that code?
a) DPSQDM
b) SPDMDQ
c) SPDQDM
d) DPSMDQ

For more materials visit www.educationobserver.com/forum

e) None of these

Q.156. Howmanymeaningful English words can bemade with the letters **ARTSE** using each letter onlyonce in each word?
a)None
b)One
c)Two
d)Three
e)Morethanthree

Q.157. If '**P**' means '**divided** by', '**R**' means '**multiplied** by', **T** means '**added to**' and '**W**" means'**subtracted from**', then——
60 T 48 P 8 W 6 R 9 =?
a) 12
b) $61\frac{1}{23}$
c)-$40\frac{1}{2}$
d) 24
e) None of these

Q.158. Four of the following five are alike in a certainway and so form a group.Which is the one that doesnot belong to that group?
a) Radish
b)Ginger
c) Turmeric
d) Potato
e)Cabbage

Q.159. Among M, N, P, R and T each one has secured different marks in an examination. R secured moremarks thanMand T. N secured less marks than P.Who among them secured third highestmarks?
a)N
b)R
c)M
d)T
e) Data Inadequate

Q.160. What should come next in the following number series?
2 1 2 1 3 2 1 3 4 2 1 3 4 5 2 1 3 4 5 6 2 1 3 4 5
a) 6
b) 7
c) 8
d) 5
e) None of these

Q.161. Howmany such pairs of letters are there in the word **PROFITABLE** each of which has as manyletters between them in the word as in the English alphabet?
a)None
b)One

For more materials visit www.educationobserver.com/forum

c)Two
d)Three
e)Morethanthree

Following questions are based on the five three-digit numbers given below:
519 368 437 246 175

Q.162. Which of the following is the sum of the middle digits of the highest and the lowest numbers?
a) 6
b) 9
c) 8
d) 5
e) None of these

Q.163. Which of the following is the third digit of the second highest number?
a) 9
b) 8
c) 7
d) 6
e) 5

Study the following information carefully to answer these questions.
(i) 'P x Q' means 'P is brother of Q'.
(ii) 'P - Q' means 'P is sister of Q'.
(iii) 'P + Q' means 'P is mother of Q'.
(iv) 'P ÷ Q' means 'P is father of Q'.

Q.164. Which of the following means 'M is daughter of R'?
a) R ÷ D x M
b) R + D x M
c) M-J × R+T
d) R + M-T
e) None of these

Q.165. Which of the following means 'K is maternal uncle of W?
a) K-J + W
b) K x J ÷ W
c) K x J + W
d) W + J x K
e) None of these

Q.166. Four of the following five are alike in a certain way and so form a group. Which is the one that**does not** belong to that group?
a) June
b)December
c) January
d) July
e) May

For more materials visit www.educationobserver.com/forum

In each of the questions below are given four statements followed by four conclusions numberedI, II, III and IV. You have to take the given statements to be true even if they seem to be at variancefrom commonly known facts. Read all the conclusions and then decide which of the givenconclusions logically follows from the given statements disregarding commonly known facts.

Q.167. Statements: All pens are books. All books are chairs.
Some chairs are desks. Some desks are tables.
Conclusions: I. Some tables are chairs. **II.** Some desks are pens.**III.** Some chairs are pens. **IV.** All pens are chairs.
a) Only I and II follow
b) Only I and III follow
c) Only I and IV follow
d) Only III and IV follow
e) None of these

Q.168. Statements: Some trains are buses. Some buses are trucks.
Some trucks are boats. Some boats are cars.
Conclusions: I. Some trucks are trains. **II.** Some cars are trucks.**III.** Some boats are buses. **IV.** Some boats are trains.
a) None follows
b) Only I and II follow
c) Only III follows
d) Only IV follows
e) Only III and IV follow

Q.169. Statements: Some chains are bangles. Some bangles are rings.
All rings are tyres. All tyres are tables.
Conclusions: I. Some tables are bangles. **II.** Some tyres are bangles.**III.** Some tables are chains. **IV.** Some tyres are chains.
a) Only I follow
b) Only I and II follow
c) Only I and III follow
d) Only I, II and III follow
e) None of these

Q.170. Statements: All hills are roads. All roads are stones.
All stones are jungles. All jungles are rivers.
Conclusions: I. Some rivers are stones. **II.** Some jungles are hills.**III.** Some stones are hills. **IV.** All rivers are jungles.
a) Only I and II follow
b) Only II and III follow
c) Only I, II and III follow
d) Only II, III and IV follow
e) All follow

Q.171. Statements: All needles are threads. Some threads are clothes.
No cloth is room. All rooms are houses.

For more materials visit www.educationobserver.com/forum

Conclusions: I. Some houses are needles. **II.** Some rooms are threads.**III.** No house is needle. **IV.** Some clothes are needles.
a) Only I follows
b) Only III follows
c) Only either I or III follows
d) Only IV follows
e) None of these

Q.172. Statements: Some bags are toys. All toys are curtains.
Some curtains are walls. All walls are roofs.
Conclusions: I. Some roofs are curtains. **II.** Some walls are toys.**III.** Some walls are bags. **IV.** Some curtains are bags.
a) Only I, II and III follow
b) Only I, II and IV follow
c) Only II, III and IV follow
d) All follow
e) None of these

Study the following arrangement carefully and answer the questions given below:
R D @ 5 M E 7 9 T © B % W 2 H 6 $ K P 1 A 4 Q I V * U N 8 3 Z F Y

Q.173. How many such consonants are there in the above arrangement, each of which is immediatelypreceded by a number and immediately followed by a symbol?
a)None
b)One
c)Two
d)Three
e)More than three

Q.174. Four of the following five are alike in a certainwaybased on their positions in the above arrangementand so form a group.Which is the one that **does not** belong to that group?
a) TB9
b) PAK
c) 4IA
d) U 8 *
e) 2%H

Q.175. What should come in place of the question mark (?) in the following series based on the abovearrangement?
D 5 E, T B W, 6 K 1 ,?
a) QV*
b)QVU
c) Q I *
d) 4 I *
e) None of these

Q.176. How many such numbers are there in the above arrangement, each of which is immediatelypreceded by a letter and also immediately followed by a letter?

For more materials visit www.educationobserver.com/forum

a)None
b)One
c)Two
d)Three
e)Morethanthree

Q.177. Which of the following is the ninth to the right of the sixteenth from the right end of the abovearrangement?
a) 7
b) B
c)U
d) V
e) None of these

Q.178. Which of the following is the sixth to the left of the sixteenth from the left end of the abovearrangement?
a) ©
b) I
c) 4
d)%
e) None of these

In the following questions, the symbols@, ©, $,%and * are used with the followingmeaning asillustrated below:
'P © Q 'means' P is not smaller than Q'.
'P * Q 'means' P is not greater than Q'.
'P@Q'means' 'P is neither greater than nor equal to Q'.
'P $ Q 'means' P is neither smaller than nor equal to Q'.
'P % Q 'means' P is neither greater than nor smaller than Q'.

Q.179. Statements:J $ K, K * T, T @ N, N © R
Conclusions: I. J $ T **II.** R * T **III.** N $ K **IV.** R * K
a) None is true
b) Only I is true
c) Only II is true
d) Only III is true
e) Only IV is true

Q.180. Statements:F % W, W © R, R @ M, M $ D
Conclusions: I. D @ R **II.** M$F **III.** R@ D **IV.** R * F
a) None is true
b) Only I is true
c) Only II is true
d) Only IV is true
e) Only III is true

Q.181. Statements:H @ B, B * E, V©E, W$V
Conclusions: I. W $ E **II.** H @ E **III.** H @ V **IV.** W $ B

For more materials visit www.educationobserver.com/forum

a) Only I and II are true
b) Only I, II and III are true
c) Only II, III and IV are true
d) All I, II, III and IV are true
e) None of these

Q.182. Statements:R© K, K * N, N $ J,J % H
Conclusions: I. R $ N **II.** J @ K **III.** H @ N **IV.** R $ H
a) None is true
b) Only I is true
c) Only II is true
d) Only IV is true
e) Only III is true

Q.183. Statements:K * D, D $ N, N % M, M © W
Conclusions: I. M @ K **II.** N @ K **III.** M @ D **IV.** W * N
a) Only I and II are true
b) Only I, II and III are true
c) Only III and IV are true
d) All I, II, III and IV are true
e) None of these

Q.184. Statements:N $ T, T© R, R % M, M @ D
Conclusions: I. D $ R **II.** M.@T **III.** M%T **IV.** M $ D
a) Only I is true
b) Only either II or III is true
c) Only either II or III and I are true
d) Only III is true
e) None of these

In each question below is given a group of letters followed by four combinations of digits/symbolsnumbered a), b), c) and d). You have to find out which of the four combinations correctlyrepresents the groups of letters based on the following coding system and the conditions andmark the number of that combination as youranswer. If none of the combinations correctlyrepresents the group of letters, mark e) i.e. 'None of these' as your answer.

Letter: M I K T A B E J W F H U D P Y
Digit/Symbol Code: 6 * 5 © 7 8 @ 1 2 3 4 % 9 # $
Conditions:
(i) If the first letter is a vowel and the last letter is a consonant, the codes are to be interchanged,
(ii) If the first letter is a consonant and the last letter is a vowel, both are to be coded as the codefor the vowel,
(iii) If both the first and the last letters are vowels, both are to be coded as 'ð'.

Q.185. IPTWHY
a) $#©24*
b) *#©24$
c) $#©24$

For more materials visit www.educationobserver.com/forum

d) *#©24*
e) None of these

Q.186. HFIMED
a) 4*36@9
b) 93*6@4
c) 43*6@4
d) 93*6@9
e) None of these

Q.187. EYBEJA
a)@$8@17
b) 7$8@1∂
c)∂8@1∂
d) 7$8@1@
e) None of these

Q.188. BMJKPU
a) 8615#%
b)%615#%
c)%615#8
d) 8615#8
e) None of these

Q.189. ABJFEP
a) 7813@7
b) #813@7
c) 7813@#
d) #183@7
e) None of these

Q.190. MEAPTD
a) 9@7#@6
b) 6@7#©6
c) 67@#©9
d) 6@7#©9
e) None of these

Study the following information carefully and answer the questions given below:A, B, C, D, E, F, G and H are sitting around a circle facing at the center. G is fourth to the right ofA who is second to the right of D. E is second to the right of C who is not an immediate neighbourof G or D. B is second to the right of F.

Q.191. In which of the following pairs is the first person sitting to the immediate right of the secondperson?
a) EG
b)GF
c) HE
d) BD

For more materials visit www.educationobserver.com/forum

e) None of these

Q.192. Who is third to the left of H?
a) A
b)D
c) B
d) Data inadequate
e) None of these

Q.193. Who is second to the right of H?
a) E
b)G
c) F
d) Data inadequate
e) None of these

Q.194. What is F's position with respect to C?
(A) Fourth to the left **(B)** Fifth to the left**(C)** Fourth to the right **(D)** Third to the right
a) Only (A)
b) Only (B)
c) Only (A) and (D)
d) Only (B) and (C)
e) Only (A) and (C)

Q.195. Who is to the immediate right of G?
a) F
b)G
c)D
d) Data inadequate
e) None of these

In making decisions about important questions, it is desirable to be able to distinguish between 'strong' arguments and 'weak' arguments. 'Strong' arguments are thosewhich are both important and directly related to the question. 'Weak' arguments are those which are of minor importanceand also may not be directly related to the question or may be related to a trivial aspect of thequestion.

Q.196. Statement: Should the govt. deregulate the retail prices of petrol, diesel and cooking gasand allow the prices to be driven by market conditions?

Arguments:
I.Yes, this will largely help the oil companies to sell their products at competitiveprice.
II. No, the general public cannot affordmarket driven prices of these products.
III. Yes, govt. needs to stop subsidizing these products and channelize themoney for developmental projects.
a) Only I and II are strong
b) Only I and III are strong
c) Only II and III are strong
d) All I, II and III are strong

For more materials visit www.educationobserver.com/forum

e) None of these

Q.197. Statement: Should the govt. take over all the private passenger transport companies acrossthe country?
Arguments:
I. Yes, this should be done as the govt. runs the railways.
II. No, govt. does not have expertise to handle such operations.
III. Yes, this way general public can be taken out of the clutches of the privatetransport companies.
a) Only I is strong
b) Only I and II are strong
c) Only II and III are strong
d) All I, II and III are strong
e) None of these

Q.198. Statement: Should the institutes of higher learning's in India like IITs and IIMs be madetotally free from govt. control?
Arguments:
I. Yes, such institutes in the developed countries are run by non-govt. agencies.
II. No, govt. needs to regulate functions of these institutes for national interest
III. No, these institutes are not capable to take policy decisions for smoothfunctioning.
a) Only I is strong
b) Only II is strong
c) Only III is strong
d) Only I and III are strong
e) None of these

Q.199. Statement: Should the parliament elections in India be held on a single day throughoutthe country?
Arguments:
I. Yes, this is the only way to handle such elections.
II. Yes, this will help the commission to concentrate on a single day for electionrelated issues.
III. No, some other countries hold such elections spread over several days.
a) None is strong
b) Only I is strong
c) Only II is strong
d) Only III is strong
e) Only I and II are strong

Q.200. Statement: Should there be a common pay structure of the central govt. and all stategovt. employees in the country?
Arguments:
I. No, each state govt. should have the freedom to decide the pay structure of its employees.
II. No, the workload and responsibilities of central govt. and state govt.employees differ and hence there should be different pay structure.
III. Yes, all are govt. employees and hence they should be treated equallyirrespective of their working with central govt. or any state govt.
a) Only I is strong
b) Only I and III are strong

For more materials visit www.educationobserver.com/forum

c) Only III is strong
d) Only II and III are strong
e) None of these

In each question below is given a statement followed by three courses of action numbered I, IIand III. A course of action is a step or administrative decision to be taken for improvement, follow-up or further action in regard to the problem, policy, etc. On the basis of the information given inthe statement, you have to assume everything in the statement to be true, and then decide which ofthe suggested courses of action logically follow(s) for pursuing.

Q.201. Statement: The major road connecting the two main parts of the city is inundated due toheavy rains during past two days.
Courses of action:
I. The govt. should immediately send a relief team to the affected area.
II. Themunicipal authority should make immediate effort to pump out waterfrom the road.
III. The municipal authority should advise the general public to stay indoorstill the water is cleared.
a) Only I follows
b) Only I and II follow
c) Only I and III follow
d) Only II and III follow
e) None of these

Q.202. Statement: The prices of essential commodities have gone up substantially during thepast few weeks.
Courses of action:
I. The government should set up an expert committee to study the trend ofprices.
II. The govt. should immediately abolish taxes on essential commodities.
III. The govt. should advise the general public to refrain from purchasingessential commodities for few days.
a) None follows
b) Only I follows
c) Only II follows
d) Only III follows
e) Only I and II follow

Q.203. Statement: Large number of students of the local school fell ill after having their middaymeal provided by the school.
Courses of action:
I. The govt. should immediately suspend the school Principal.
II. The school authority should initiate an enquiry to find out the reason forstudent's sickness.
III. The govt. should instruct all the schools to suspend their mid-daymealscheme till further order.
a) Only I follows
b) Only II follows
c) Only III follows
d) Only II and III follow
e) None of these

For more materials visit www.educationobserver.com/forum

Q.204. Statement: Many people living in the slums of western part of the town are diagnosed tobe suffering from malaria.
Courses of action:
I. The municipal corporation should immediatelymake necessaryarrangements to spray mosquito repellent in the affected area.
II. Themunicipal authority should immediatelymake necessary arrangementsto provide quick medical help to the affected people.
III. Themunicipal authority should take steps to shift all the people staying inthe slums of western part of the town to other areas.
a) Only I follows
b) Only II follows
c) Only I and II follow
d) All I, II and III follow
e) None of these

Q.205. Statement: Many teachers of the local school have rendered their resignation to thePrincipal to protest themanagement's decision for not implementing revisedpay scales.
Courses of action:
I. The schoolmanagement should accept the resignations and appoint newteachers.
II. The school management should persuade the teachers to continue withan assurance of considering the pay hike issue.
III. The schoolmanagement should approach the govt. for guidelines.
a) None follows
b) Only either I or II follows
c) Only III follows
d) Only I follows
e) Only II follows

Below is given a passage followed by several possible inferences which can be drawn from thefacts stated in the passage. You have to examine each inference separately in the context of thepassage and decide upon its degree of truth or falsity.
Mark answer a) if the inference is 'definitely true', i.e. it properly follows from the statement offacts given.
Mark answer b) if the inference is 'probably true' though not 'definitely true' in the light of the facts given
Mark answer c) if the 'data are inadequate', i.e. from the facts given you cannot saywhetherthe inference is likely to be true or false.
Mark answer d) if the inference is 'probably false', though not 'definitely false' in the light of thefacts given.
Mark answere) if the inference is 'definitely false', i.e. it cannot possibly be drawn from thefacts given or it contradicts the given facts.

Hurdles imposed in the path of foreign investors by regulations must be removed if the countrywants to attract quality foreign investment. Particularly, when foreign institutional investors nolonger seem very enamoured by the Indian story. Although the foreign exchange reserve does notface the risk of falling to the levels of early 1990, the country should create an environment toattract more long term investments instead of just portfolio inflows or hot money. Essentially adiluted version of Regulation issued in 1998 with its requirement that foreign partners with JVs setup in India prior to

For more materials visit www.educationobserver.com/forum

2005 must obtain a green light from the domestic partner to set up anothersimilar venture has the potential to be misused. Further, the foreign partner is also required toobtain prior approval from the government before a new venture in the same area of business asthe existing one is set up.

Q.206. Foreign investors are keen to invest in long term projects in India in the current scenario.

Q.207. Many countries in the Asian continent have foreign investor friendly guidelines.

Q.208. India's foreign exchange reserve in early 1990s wasmuch below the current level.

Q.209. India needs to tighten its norms for granting foreign investments in key sectors.
Q.210. Foreign direct investment in India is mainly short-term investment.

In each of the following questions, a related pair of figures (unnumbered) is followed by fivenumbered pairs of figures.Out of these five, four have relationship similar to that in the unnumberedpair. Only one pair of figures does not have similar relationship. Select that pair of figures whichdoes not have a similar relationship to that in the unnumbered pair. Number of that pair is youranswer.

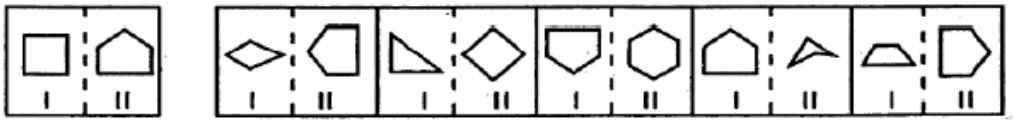

Study the following question.

a)b)c)d)e)

In this question, element II of unnumbered pair of figures is related to element I in a certain way.The element II has one side more that the element I. The numbered figures 1, 2, 3 and 5 havea similar relationship i.e. element II of each figure has one sidemore that the element I.However,elements in figure No. 4 do not have such a relationship. Therefore, 4 is the answer.

Q.211.

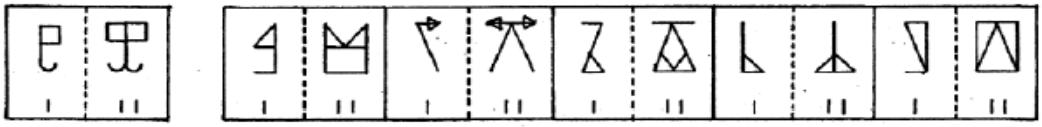

a)b)c)d)e)

Q.212.

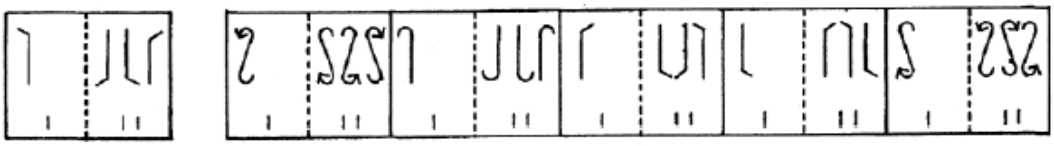

a) b)c)d)e)

Q. 213.

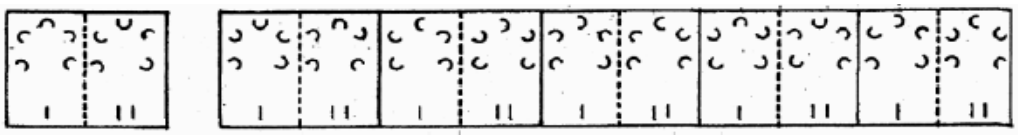

a) b)c)d)e)

For more materials visit www.educationobserver.com/forum

Q. 214.

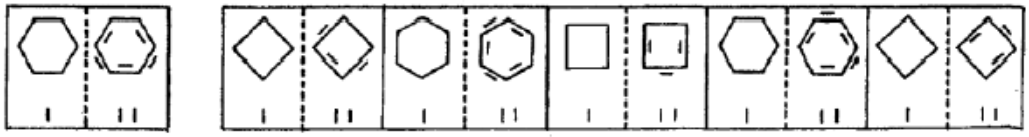

a) b)c)d)e)

Q.215.

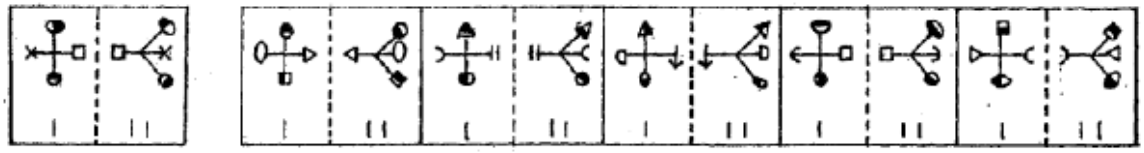

a) b)c)d)e)

In each of the following questions series begins with unnumbered figure on the extreme left.Oneand only one of the five numbered figures in the series does not fit into the series. The twounnumbered figures one each on the extreme left and the extreme right fit into the series. Youhave to take as many aspects into account as possible of the figures in the series and find outthe one and only one of the five numbered figures which does not fit into the series. The numberof that figure is the answer.

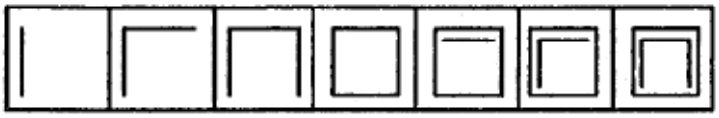

Study the following question.

In this question the number of lines in the figures goes on increasing one from left to right. If wego by this aspect of number of lines' only then there is no wrong figure in the series. But if wealso consider the 'manner' in which the 'number of lines' in the figures goes on increasing fromleft to right we come to know that the figure No. 4 does not fit into the series. Therefore, 4 isthe answer.

Q.216.

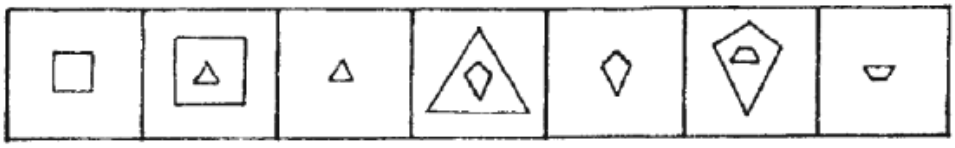

a)b)c)d)e)

Q.217.

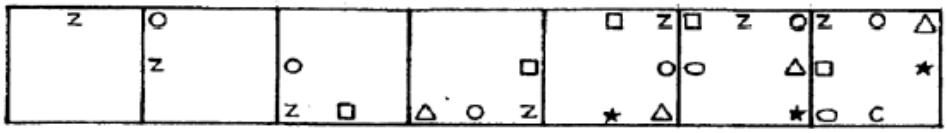

a)b)c)d)e)

Q.218.

For more materials visit www.educationobserver.com/forum

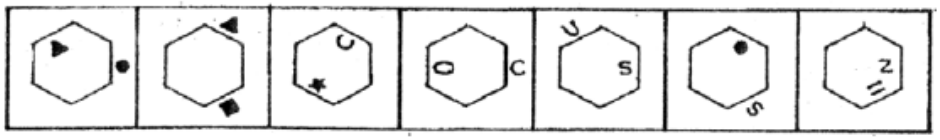

a)b)c)d)e)

Q.219.

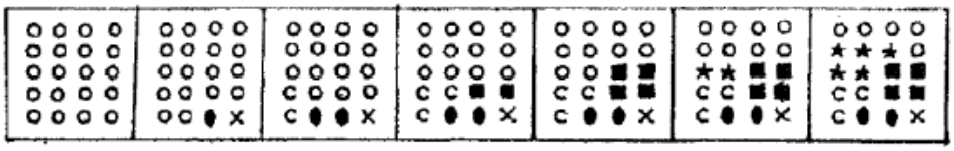

a)b)c)d)e)

Q.220.

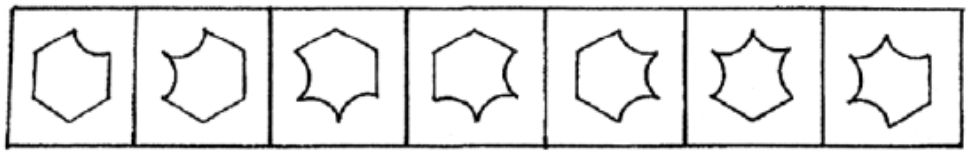

a)b)c)d)e)

In each of the questions given below which one of the five answer figures on the right shouldcome after the problem figures on the left, if the sequence were continued?

PROBLEMFIGURESANSWER FIGURES

Q.221.

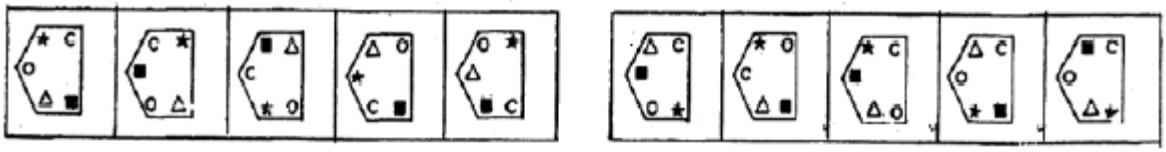

a)b)c)d)e)

Q.222.

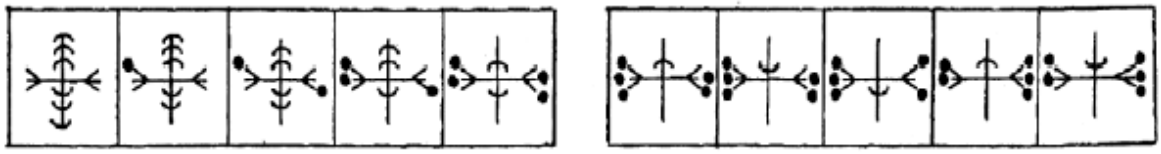

a)b)c)d)e)

Q.223.

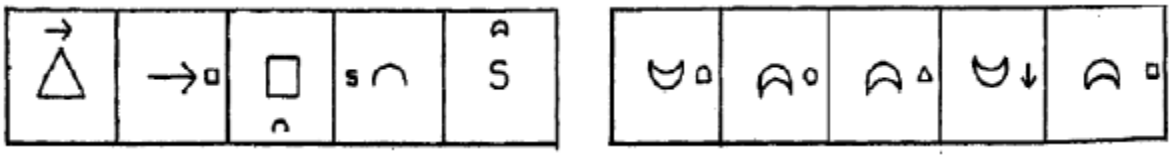

a)b)c)d)e)

Q.224.

For more materials visit www.educationobserver.com/forum

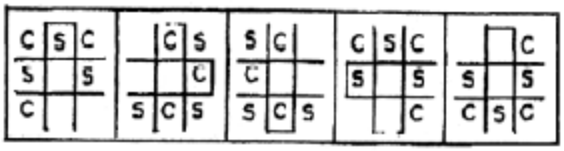

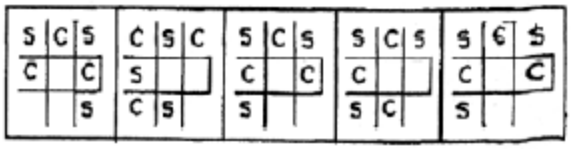

a)b)c)d)e)

Q.225.

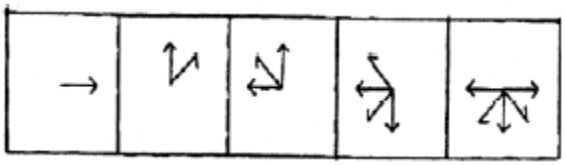

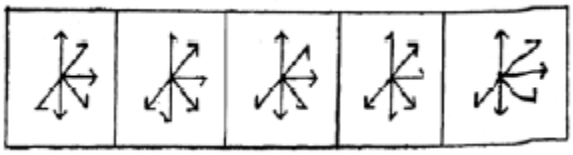

a)b)c)d)e)

ANSWERS

Q.1	A	Q.22	D	Q.43	C	Q.64	B
Q.2	B	Q.23	D	Q.44	C	Q.65	E
Q.3	A	Q.24	A	Q.45	D	Q.66	C
Q.4	C	Q.25	D	Q.46	A	Q.67	B
Q.5	A	Q.26	A	Q.47	B	Q.68	E
Q.6	D	Q.27	B	Q.48	A	Q.69	D
Q.7	B	Q.28	C	Q.49	B	Q.70	A
Q.8	C	Q.29	A	Q.50	D	Q.71	B
Q.9	A	Q.30	D	Q.51	C	Q.72	A
Q.10	A	Q.31	C	Q.52	B	Q.73	B
Q.11	B	Q.32	A	Q.53	D	Q.74	C
Q.12	D	Q.33	C	Q.54	A	Q.75	B
Q.13	A	Q.34	D	Q.55	A	Q.76	C
Q.14	B	Q.35	C	Q.56	D	Q.77	E
Q.15	D	Q.36	B	Q.57	B	Q.78	A
Q.16	B	Q.37	B	Q.58	E	Q.79	D
Q.17	A	Q.38	B	Q.59	A	Q.80	B
Q.18	D	Q.39	C	Q.60	E	Q.81	D
Q.19	D	Q.40	A	Q.61	C	Q.82	B
Q.20	A	Q.41	A	Q.62	D	Q.83	C
Q.21	B	Q.42	B	Q.63	A	Q.84	D

For more materials visit www.educationobserver.com/forum

Q.85	E	Q.126	E	Q.167	D	Q.208	C
Q.86	E	Q.127	A	Q.168	A	Q.209	B
Q.87	B	Q.128	D	Q.169	B	Q.210	B
Q.88	D	Q.129	B	Q.170	C	Q.211	C
Q.89	A	Q.130	C	Q.171	C	Q.212	D
Q.90	C	Q.131	A	Q.172	E	Q.213	B
Q.91	C	Q.132	(5	Q.173	B	Q.214	A
Q.92	C	Q.133	D	Q.174	E	Q.215	E
Q.93	C	Q.134	B	Q.175	B	Q.216	E
Q.94	A	Q.135	C	Q.176	D	Q.217	D
Q.95	C	Q.136	A	Q.177	C	Q.218	B
Q.96	A	Q.137	E	Q.178	A	Q.219	C
Q.97	D	Q.138	B	Q.179	D	Q.220	B
Q.98	B	Q.139	E	Q.180	D	Q.221	E
Q.99	C	Q.140	D	Q.181	D	Q.222	A
Q.100	E	Q.141	E	Q.182	E	Q.223	B
Q.101	A	Q.142	E	Q.183	C	Q.224	A
Q.102	D	Q.143	A	Q.184	C	Q.225	C
Q.103	D	Q.144	B	Q.185	A		
Q.104	B	Q.145	D	Q.186	E		
Q.105	C	Q.146	E	Q.187	C		
Q.106	D	Q.147	A	Q.188	B		
Q.107	E	Q.148	C	Q.189	B		
Q.108	A	Q.149	D	Q.190	D		
Q.109	B	Q.150	B	Q.191	D		
Q.110	E	Q.151	E	Q.192	C		
Q.111	C	Q.152	A	Q.193	B		
Q.112	E	Q.153	A	Q.194	E		
Q.113	A	Q.154	E	Q.195	A		
Q.114	B	Q.155	C	Q.196	E		
Q.115	D	Q.156	C	Q.197	E		
Q.116	C	Q.157	A	Q.198	E		
Q.117	D	Q.158	E	Q.199	A		
Q.118	E	Q.159	E	Q.200	E		
Q.119	A	Q.160	A	Q.201	B		
Q.120	B	Q.161	C	Q.202	E		
Q.121	E	Q.162	C	Q.203	C		
Q.122	D	Q.163	C	Q.204	C		
Q.123	B	Q.164	D	Q.205	E		
Q.124	C	Q.165	C	Q.206	D		
Q.125	A	Q.166	A	Q.207	C		

For more materials visit www.educationobserver.com/forum