For more materials visit www.educationobserver.com/forum

OVERSEAS BANK - 2009

TEST - I
REASONING ABILITY

Q.1. Four of the following five are alike in a certain way and so form a group. Which is the one that**does not** belong to that group?
a) Black
b) Yellow
c) Red
d) Green
e) Violet

Q.2. How many such pairs of letters are there in the word **FOREIGN** each of which has as manyletters between them in the word as in the English alphabet?
a) None
b) One
c) Two
d) Three
e) More than three

Q.3. Each vowel in the word **JOURNEY** is replaced by the previous letter in the English alphabet andeach consonant is replaced by the next letter in the English alphabet, then the substituted lettersare arranged in alphabetical order. Which of the following will be the fifth from the left end?
a) D
b) K
c) O
d) T
e) None of these

Q.4. How many such digits are there in the number **5846937** each of which is as far away from thebeginning of the number as when the digits are arranged in ascending order within the number?
a) None
b) One
c) Two
d) Three
e) More than three

Q.5. In a certain code language, '**food is good**' is written as '**ho na ta**', '**eat food regularly**' is written as'**sa ta la**' and '**keep good health**' is written as '**da na ja**'. How is **'eat'** written in that code language?
a) sa
b) la
c) sa or la
d) Data inadequate
e) None of these

Q.6. In a row of thirty boys, R is fourth from the right end and W is tenth from the left end. How manyboys are there between R and W?
a) 15
b) 16
c) 17
d) Cannot be determined
e) None of these

For more materials visit www.educationobserver.com/forum

Q.7. Among A, B, C, D and E each having a different weight, D is heavier than A and E and B is lighter than C. Who among them is the heaviest?
a) D
b) B
c) C
d) Data inadequate
e) None of these

Q.8. In a certain code **CORDIAL** is written as '**SPDCMBJ**'. How is **SOMEDAY** written in that code?
a) NPTDEBZ
b) NPTFZBE
c) TPNDZBE
d) NPTDZBE
e) None of these

Q.9. How many meaningful English words can be made with the letters **EMLI** using each letter only once in each word?
a) One
b) Two
c) Three
d) Four
e) More than four

Q.10. Four of the following five are alike in a certain way and so form a group. Which is the one thatdoes not belong to that group?
a) 45
b) 51
c) 39
d) 93
e) 85

Q.11. What should come next in the following letter series?
A Z A B Y A B C X A B C D W A B C D E V A B C D E
a) U
b) T
c) A
d) G
e) None of these

Q.12. If 'P' denotes 'multiplied by'; 'R' denotes 'added to'; T' denotes 'subtracted from' and 'W denotes 'divided by', then——
64 W 4 P 8 T 6 R 4 =?
a) 96
b) $2\frac{2}{3}$
c) 130
d) 126
e) None of these

Q.13. If it is possible to make only one meaningful English word with the first, the sixth, the eighth andthe ninth letters of the word **HOARDINGS**, which of the following will be the third letter of thatword? If no such word can be made, give 'X' as the answer and if more than one such word canbe made, give Y as the answer.
a) G
b) I
c) S

For more materials visit www.educationobserver.com/forum

d) X
e) Y

Q.14. In a certain code **DOES** is written as '**5$3%**' and **SITE** is written as '**%4#3**'. How is **EDIT** writtenin that code?
a) 354#
b) 3#54
c) 3$4#
d) 35$#
e) None of these

Q.15. D is brother of B. M is brother of B. K is father of M. T is wife of K. How is B related to T?
a) Son
b) Daughter
c) Son or Daughter
d) Data inadequate
e) None of these

Study the following arrangement carefully and answer the questions given below:
B 2 M E J % R 5 @ N D I P 4 © T 3 9 F U 1 $ 6 H J A 7 * G Q #
Q.16. Four of the following five are alike in a certain way based on their positions in the above arrangement and so form a group. Which is the one that **does not** belong to that group?
a) 5NI
b) 9U$
c) HA*
d) 7G#
e) DPT

Q.17. How many such vowels are there in the above arrangement, each of which is immediatelypreceded by a number and immediately followed by a consonant?
a) None
b) One
c) Two
d) Three
e) Four

Q.18. Which of the following is the fifth to the left of the eighteenth from the left end of the abovearrangement?
a) %
b) A
c) D
d) 3
e) None of these

Q.19. If all the symbols in the above arrangement are dropped, which of the following will be the twelfthfrom the right end?
a) 4
b) 3
c) 9
d) F
e) None of these

Q.20. How many such consonants are there in the above arrangement, each of which is immediatelypreceded by a number and immediately followed by a letter?
a) None

For more materials visit www.educationobserver.com/forum

b) One
c) Two
d) Three
e) More than three

Q.21. Which of the following is the ninth to the right of the twentieth from the right end of the abovearrangement?
a) D
b) @
c) 1
d) 6
e) None of these

In each of the questions below are given three statements followed by three conclusionsnumbered I, II & III. You have to take the given statements to be true even if they seem to be atvariance from commonly known facts. Read all the conclusions and then decide which of thegiven conclusions logically follows from the given statements disregarding commonly knownfacts.

Q.22. Statements : All windows are doors. All buildings are doors. All doors are boats.
Conclusions: I. All windows are boats.**II.** All buildings are boats.**III.** Some boats are doors.
a) Only I and II follow
b) Only I and III follow
c) Only II and III follow
d) All follow
e) None of these

Q.23. Statements: Some desks are chairs. Some chairs are pens. Some pens are drawers.
Conclusions: I. Some drawers are desks.**II.** Some drawers are chairs.**III.** No drawer is chair.
a) None follows
b) Only II follows
c) Only III follows
d) Only either II or III follow
e) Only I and either II or III follow

Q.24. Statements : All flowers are trees. Some trees are houses. All houses are wheels.
Conclusions : I. Some wheels are trees.**II.** Some trees are flowers.**III.** Some wheels are flowers.
a) Only I and II follow
b) Only I and III follow
c) Only II and III follow
d) All I, II and III follow
e) None of these

Q.25. Statements : Some radios are telephones. All telephones aremirrors. Allmirrors are desks.
Conclusions : I. Some radios are desks.**II.** Some radios are mirrors.**III.** Some desks are telephones.
a) Only I and II follow
b) Only I and III follow
c) Only II and III follow
d) All follow
e) None of these

Q.26. Statements : All furnitures are jungles. No jungle is road. Some roads are hills.
Conclusions : I. Some roads are furnitures.**II.** Some jungles are furnitures.**III.** Some hills are jungles.
a) Only I follows
b) Only II follows

For more materials visit www.educationobserver.com/forum

c) Only III follows
d) Only I and II follow
e) None of these

Q.27. Statements : All bricks are stones. Some stones are rocks. All rocks are mountains.
Conclusions : I. Some mountains are stones. **II.** Some mountains are bricks.**III.** Some stones are bricks.
a) Only I follows
b) Only III follows
c) Only I and III follow
d) All follow
e) None of these

In the following questions, the symbols #, %,@, $ and ©are used with the following meaningsillustrated.
'P # Q' means 'P is not smaller than Q'
'P % Q'means'P is not greater than Q'.
'P @ Q' means 'P is neither smaller than nor equal to Q'.
'P $ Q' means 'P is neither greater than nor equal to Q'.
'P © Q' means 'P is neither smaller than nor greater than Q'.
In each of the following questions assuming the given statements to be true, find out which of thetwo conclusions I and II given below them is/are definitely true.
Give answer a) if only conclusion I is true.
Give answer b) if only conclusion II is true.
Give answer c) if either conclusion I or conclusion II is true.
Give answer d) if neither conclusion I nor conclusion II is true.
Give answer e) if both conclusions I and II are true.
Q.28. Statement : H © W, W % R, R @ F
Conclusions: I. R©H **II.** R @ H

Q.29. Statement : M$T, T@K, K©D
Conclusions : I. D$T **II.** K$M

Q.30. Statement : R % N, N # F, F @ B
Conclusions : I. F©R **II.** B$N

Q.31. Statement : H @ W, W $ M, M # K
Conclusions : I. K$W **II.** H @ M

Q.32. Statement : R#T, T©M, M @ D
Conclusions : I. D$T **II.** R#M

Q.33. Statement : F # K, K $ B, B % M
Conclusions : I. M @ F **II.** B @ F

Q.34-39.A word and number arrangement machine when given an input line of words and numbersrearranges them following a particular rule in each step. The following is an illustration of inputand rearrangement.
Input : go now 52 38 17 for again 65
Step I : 65 go now 52 38 17 for again
Step II : 65 again go now 52 38 17 for
Step III : 65 again 52 go now 38 17 for
Step IV : 65 again 52 for go now 38 17
Step V : 65 again 52 for 38 go now 17
Step VI : 65 again 52 for 38 go 17 now
Step VI is the last step of the rearrangement.

For more materials visit www.educationobserver.com/forum

As per the rules followed in the above steps, find out in each of the following questions theappropriate step for the given input.

Q.34. Input: home turf 39 24 86 44 roll over

Which of the following steps will be the last?

a) X
b) IX
c) VIII
d) VII
e) None of these

Q.35. Step III of input is:**94 car 86 window shut 52 31 house**

Which of the following is definitely the input?

a) 94 car window 86 shut 52 31 house
b) 86 window 94 car shut 52 31 house
c) car shut window 86 52 31 house 94
d) Cannot be determined
e) None of these

Q.36. Step IV of an input is:**58 box 47 dew 15 21 town pot**

Which of the following steps will be the last?

a) VII
b) VI
c) VIII
d) IX
e) None of these

Q.37. Input: show 51 36 new far 81 46 goal

Which of the following steps will be the last but one?

a) VII
b) VIII
c) VI
d) V
e) None of these

Q.38. Input: buywin task 52 38 43 door 12

Which of the following will be step IV?

a) 52 buy 43 door 38 task 12 win
b) 52 buy 43 door 38 task win 12
c) 52 buy 43 door task win 38 12
d) There will be no such step
e) None of these

Q.39. Step II of an input is : **76 ask 12 32 begin over join 42**

How many more steps will be required to complete the rearrangement?

a) Four
b) Five
c) Six
d) Three
e) None of these

In each question below is given a group of letters followed by a combination of digit/symbolsnumbered a), b), c) and d). You have to find out which of the combination correctly representsthe group of letters based on the following coding

For more materials visit www.educationobserver.com/forum

system and conditions. If none of thecombinations correctly represents the group of letters give e) i.e. 'None of these' as your answer.

Letters : M R I T J P Q E U D A F H W

Digit/SymbolCode: 8 4 9 5 1 # @ 2 6 © 3 $ * 7

Conditions :

(i) If the first letter is a consonant and the last letter is a vowel, the codes are to be interchanged,

(ii) If the first letter is a vowel and the last letter is a consonant both are to be coded as %.

(iii) If both the first and the last letters are vowels, both are to be coded as the code for the firstletter.

Q.40. AMQDHI

a) 38@©*9
b) 98@©*9
c) 98@©*3
d) 38@©*3
e) None of these

Q.41. UMQJPA

a) 38@1#6
b) 68@1#3
c) 68@1#6
d) 6@81#C
e) None of these

Q.42. IREDHP

a) %42©*%
b) 942©*#
c) #42©*9
d) 942©*9
e) None of these

Q.43. RPJWQE

a) 2#17@4
b) 4#17@2
c) 2#17@2
d) 4#17@4
e) None of these

Q.44. JDWPUH

a) 17©#6*
b) 1©7#6*
c) *1©7#6
d) *©7#6I
e) None of these

Q.45. FTMQEW

a) $85@27
b) 758@ 2$
c) $58@ 2$
d) 758 @ 27
e) None of these

Study the following information carefully and answer the questions given below:

P, Q, R, S, T, V and W are sitting around a circle facing at the centre. V is second to the left of Pand second to the right of W. T is third to the right of Q and is not an immediate neighbour of V.

For more materials visit www.educationobserver.com/forum

S is third to the right of R.

Q.46. Who is to the immediate left of S?
a) V
b) T
c) Q
d) W
e) None of these

Q.47. Who is third to the left of V?
a) T
b) S
c) W
d) R
e) None of these

Q.48. In which of the following groups the first person is sitting between the second and the thirdpersons?
a) RPQ
b) TWS
c) QPR
d) QVS
e) None of these

Q.49. Who is second to the right of Q?
a) R
b) W
c) T
d) S
e) None of these

Q.50. Who is to the immediate right of R?
a) W
b) T
c) P
d) Data inadequate
e) None of these

In each question below is given a statement followed by two assumptions numbered I and II.
Assumptions something supposed or taken for granted. You have to consider the statementand the following assumptions and decide which of the assumptions is implicit in the statement.
Give answer a) if only assumption I is implicit.
Give answer b) if only assumption II is implicit.
Give answer c) if either assumption I or II is implicit.
Give answer d) if neither assumption I nor II is implicit.
Give answer e) if both assumptions I and II are implicit.

Q.51. Statement : Many employees of the organization applied for special sabbatical leave oftwo years to pursue higher education.
Assumptions : I. The management of the organization may not grant leave to most of theseemployees.
II. These employees may be able to complete their education during thesabbatical leave.

Q.52. Statement : Most of the private companies have decided against awarding annual increasein the salaries of their employees for the previous year due to current economicsituations.

For more materials visit www.educationobserver.com/forum

Assumptions : I. Majority of the employees may leave their job to protest against the decision.
II. These companies may announce hike in salaries next year.

Q.53. Statement : The college administration has instructed all the students to stop using cellphones within the college premises.
Assumptions : I. The students may stop using cell phones in the college premises.
II. The students may continue to use cell phones in the college premises.

Q.54. Statement : The Govt. has decided to levy congestion tax to passengers traveling by air toand from the metro cities.
Assumptions : I. The tax so collected may be adequate to meet part of the expenses forproviding additional resources to handle huge traffic.
II. Passengers traveling by air to and for these cities may be able to pay extraamount by way of congestion tax.

Q.55. Statement : The local citizens group submitted a memorandum to the civic authority forallowing them to convert the vacant plot in the locality into a garden at theirown cost.
Assumptions : I. The local citizen group may be able to gather enough funds to develop thegarden.
II. The civic authoritymay not accede to the request of the local citizen group.

Below in each question are given two statements (A) and (B). These statements may be eitherindependent causes or may be effects of independent causes or a common cause.One of thesestatements may be the effect of the other statement. Read both the statements and decidewhich of the following answer choice correctly depicts the relationship between these twostatements.
Mark answer a) if statement (A) is the cause and statement (B) is its effect.
Mark answer b) if statement (B) is the cause and statement (A) is its effect.
Mark answer c) if both the statements (A) and (B) are independent causes.
Mark answer d) if both the statements (A) and (B) are effects of independent causes.
Mark answer e) if both the statements (A) and (B) are effects of some common cause.

Q.56. A. All the airlines companies in India have increased the airfares in all routes with immediateeffect.
B. There has been substantial reduction in aviation fuel prices in India during the past fewweeks.

Q.57. A. There has been continuous increase in average temperature during winter in many parts ofthe country over the past few years.
B. There has been significant changes in the wind pattern across the country over the last few years.

Q.58. A. The conditions of all the major roads in the city have deteriorated causing hardship tomotorists.
B. The municipal authority have sanctioned significant amount to repair all the major roads inthe city.

Q.59. A. The BPO sector has laid off a large number of employees in the recent months.
B. Very few projects are now being outsourced to BPO sector.

Q.60. A. There has been sharp decline in sales of passenger cars during the last few months.
B. Many finance companies have announced attractive schemes of car loans with moderateinterest rate.

In each of the questions given below which one of the five answer figures on the right shouldcome after the problem figures on the left, if the sequence were continued?

PROBLEM FIGURES **ANSWER FIGURES**

Q.61.

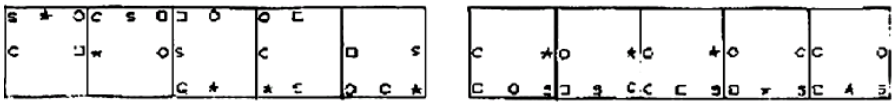

a) b)c)d)e)

For more materials visit www.educationobserver.com/forum

Q.62.

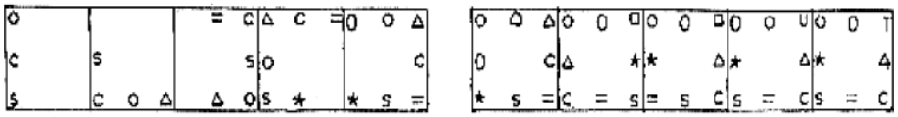

a) b)c)d)e)

Q.63.

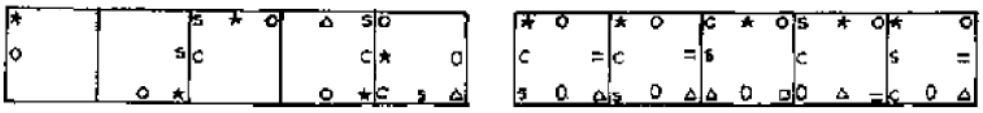

a) b)c)d)e)

Q.64.

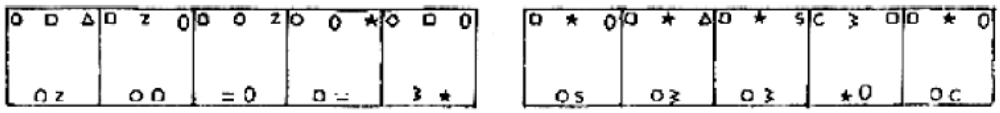

a) b)c)d)e)

Q.65.

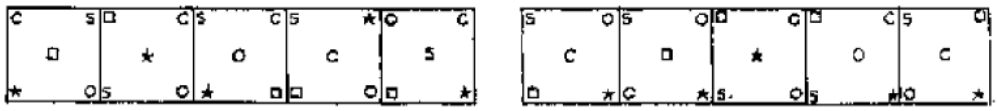

a) b)c)d)e)

The first figure in the first unit of the problem figures bears a certain relationship to the secondfigure. Similarly one of the figures in the answer figures bears the same relationship to thesecond figure in the second unit of the problem figures. You are therefore to locate the figurewhich would fit in the question mark.

PROBLEM FIGURES **ANSWER FIGURES**

Q.66.

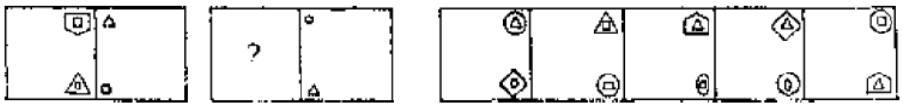

a)b)c)d)e)

Q.67.

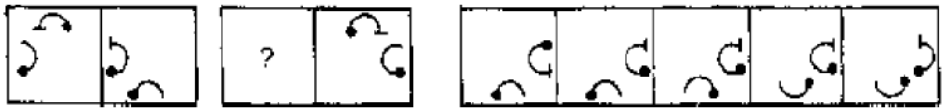

a)b)c)d)e)

Q.68.

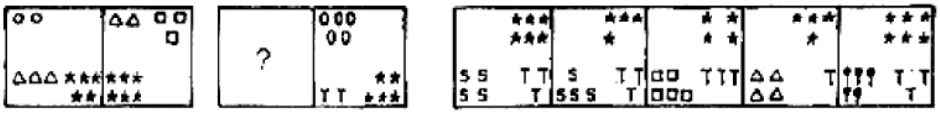

a)b)c)d)e)

Q.69.

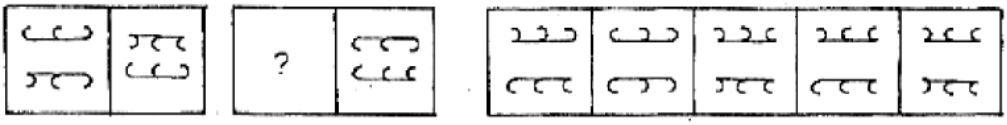

a)b)c)d)e)

Q.70.

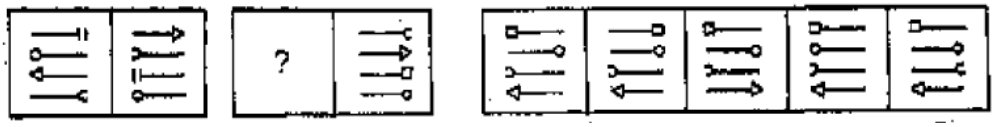

For more materials visit www.educationobserver.com/forum

a)b)c)d)e)

In each of the following questions in four out of the five figures, element I is related to element II in the same particular way. Find out the figure in which the element I is **NOT** so related to element II.

Q.71.

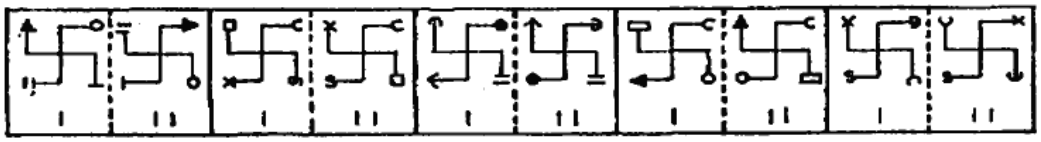

a)b)c)d)e)

Q.72.

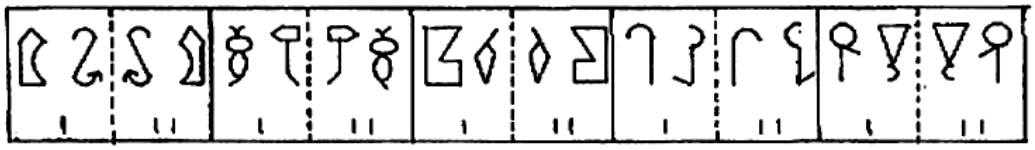

a)b)c)d)e)

Q.73.

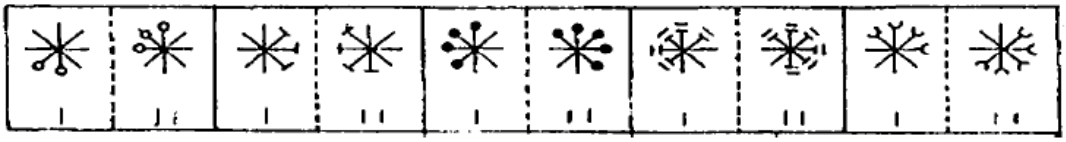

a)b)c)d)e)

Q.74.

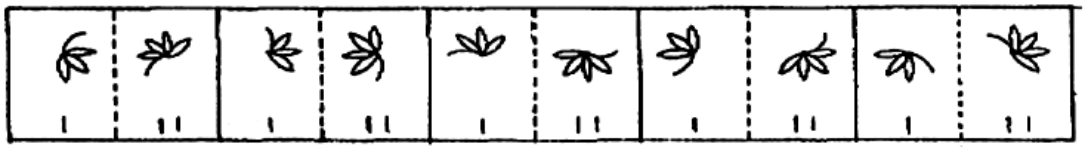

a)b)c)d)e)

Q.75.

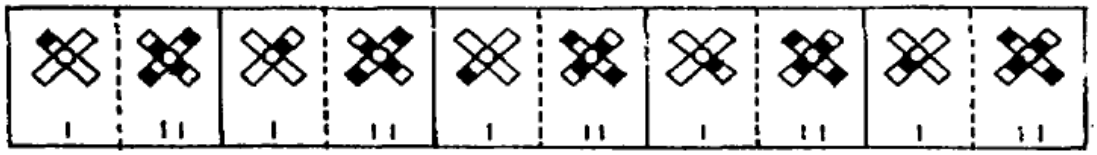

a)b)c)d)e)

TEST - II

QUANTITATIVE APTITUDE

Q.76. Which number should replace both the question marks (?) in the following equation?

$$\frac{?}{576} = \frac{256}{?}$$

a) 384

b) 398

c) 404

d) 416

For more materials visit www.educationobserver.com/forum

e) None of these

Q.77. If the numerator of a fraction is increased by 200% and the denominator is increased by 350%. The resultant fraction is $\frac{5}{12}$. What was the original fraction?

a) $\frac{5}{9}$
b) $\frac{5}{8}$
c) $\frac{7}{12}$
d) $\frac{11}{12}$
e) None of these

Q.78. If 3Y + 9X = 54 and $\frac{28X}{13Y} = \frac{140}{39}$, then what is the value of Y- X?

a) –1
b) – 2
c) 2
d) 1
e) None of these

Q.79. The difference between the $\frac{3}{4}$th of $\frac{4}{5}$th of a number and $\frac{1}{6}$th of $\frac{2}{5}$th of the same number is 648. What is the number?

a) 1110
b) 1215
c) 1325
d) 1440
e) None of these

Q.80. On a School's Annual Day sweets were to be equally distributed amongst 112 children. But on that particular day, 32 children were absent. Thus the remaining children got 6 extra sweets. How many sweets was each child originally supposed to get?

a) 24
b) 18
c) 15
d) Cannot be determined
e) None of these

Q.81. If $3\frac{4}{5}$ is subtracted from $6\frac{3}{5}$ and difference is multiplied by 355 then what will be the final number?

a) 1004
b) 884
c) 774
d) 994
e) None of these

Q.82. An order was placed for supply of carpet of breadth 3 metres, the length of carpet was 1.44 times of breadth. Subsequently the breadth and length were increased by 25 and 40 percent respectively. At the rate of Rs. 45 per square metre, what would be the increase in the cost of the carpet?

a) Rs. 1020.6
b) Rs.398.8
c) Rs.437.4
d) Rs.583.2
e) None of these

For more materials visit www.educationobserver.com/forum

Q.83. The length of a rectangular plot is thrice its breadth. If the area of the rectangular plot is 7803sq. mts., what is the breadth of the rectangular plot?
a) 51 metres
b) 153 metres
c) 104 metres
d) 88 metres
e) None of these

Q.84. Ratio of Rani's and Komal's age is 3 : 5 respectively. Ratio of Komal's and Pooja's age is 2 : 3 respectively. If Rani is two-fifth Pooja's age, what is Rani's age?
a) 10 years
b) 15 years
c) 24 years
d) Cannot be determined
e) None of these

Q.85. In a mixture of milk and water the proportion of water by weight was 75%. If in the 60 gms mixture 15 gms. water was added, what would be the percentage of water? (weight in gms.)
a) 75%
b) 88%
c) 90%
d) 100%
e) None of these

Q.86. The sum of five numbers is 290. The average of the first two numbers is 48.5 and the average of last two numbers is 53.5. What is the third number?
a) 72
b) 84
c) 96
d) 108
e) None of these

Q.87. In how many different ways can the letters of the word 'SMART' be arranged?
a) 25
b) 60
c) 180
d) 200
e) None of these

Q.88. A sum of Rs.2,236/- is divided among A, B and C such that A receives 25% more than C and C receives 25% less than B. What is A's share in the amount?
a) Rs. 460/-
b) Rs. 890/-
c) Rs. 780/-
d) Rs.1,280/-
e) None of these

Q.89. The average weight of a group of 53 girls was calculated as 58 kgs. It was later discovered that the weight of one of the girls was read as 65 kgs., whereas her actual weight was 45 kgs. What is the actual average weight of the group of 53 girls? (rounded off to two digits after decimal)
a) 58.62
b) 58.37
c) 57.37

For more materials visit www.educationobserver.com/forum

d) 57.62
e) None of these

Q.90. What would be the compound interest obtained on an amount of Rs.20,000/- at the rate of 15 p.c.p.a. after 4 years?
a) Rs.14,980.125
b) Rs.19,680.125
c) Rs.16,780.125
d) Rs.18,980.125
e) None of these

What should come in place of question mark (?) in the following number series?
Q.91. 0 5 18 43 84 145?
a) 220
b) 240
c) 260
d) 280
e) None of these

Q.92. 10 17 48 165 688 3475?
a) 27584
b) 25670
c) 21369
d) 20892
e) None of these

Q.93. 1 3 24 360 8640 302400?
a) 14525100
b) 154152000
c) 14515200
d) 15425100
e) None of these

Q.94. 12 14 32 102 416 2090?
a)15522
b) 12552
c) 13525
d) 17552
e) None of these

Q.95. 7 16 41 90 171?
a) 292
b) 392
c) 537
d) 448
e) None of these

NO PIE DIAGRAM IN PDF
Study the following Pie-charts carefully ' to answer the questions that follow :
PERCENTAGE OF STUDENTS ENROLLED IN DIFFERENT STREAMS IN A COLLEGE THESE STREAMS OUT OF THE TOTAL STUDENTS
PERCENTAGE BREAK-UP OF GIRLS ENROLLED IN

For more materials visit www.educationobserver.com/forum

Total number of students = 3,500 Total number of girls = 1,500

Q.96. What is the total number of boys enrolled in Management and IT together?
a) 1050
b) 810
c) 1120
d) 980
e) None of these

Q.97. What is the respective ratio of number of girls enrolled in Arts to the number of boys enrolled in Science?
a) 14:23
b) 2:3
c) 114:121
d) 53:65
e) None of these

Q.98. What is the total number of girls enrolled in Science and Commerce together?
a) 450
b) 495
c) 345
d) 480
e) None of these

Q.99. If 20% of the girls enrolled in Science change their stream to Management then what will be the new number of Management students altogether?
a) 593
b) 733
c) 453
d) 1003
e) None of these

Q.100. Number of girls enrolled in Arts, Science and Commerce forms. What percent of total number of students in the college?
a) 25
b) 40
c) 60
d) 75
e) None of these

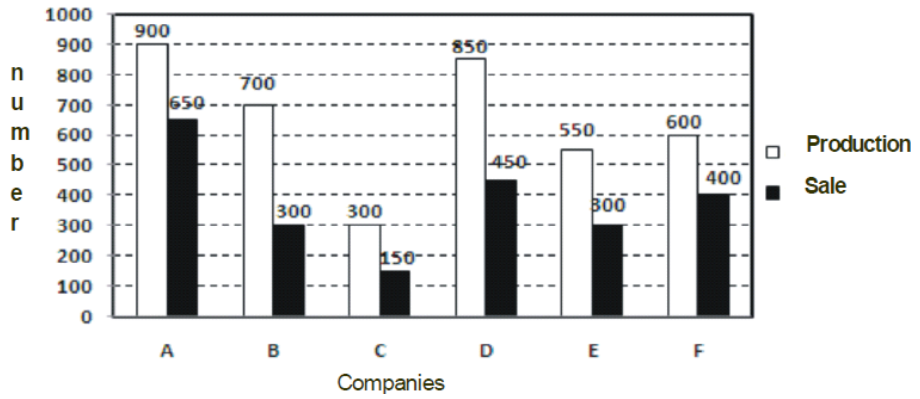

Study the following graph carefully to answer the questions that follow:

PRODUCTION AND SALE OF PRINTERS OF VARIOUS COMPANIES IN A MONTH

For more materials visit www.educationobserver.com/forum

Q.101. What is the respective ratio of the total production of companies D and E to the total sale of the same Companies?
a) 28:15
b) 9:5
c) 15:11
d) 2:3
e) None of these

Q.102. What is the average number of Units produced by all the Companies together?
a) 675
b) 650
c) 625
d) 600
e) None of these

Q.103. Which Company had the highest percentage of sale with respect to its production?
a) D
b) B
c) E
d) A
e) None of these

Q.104. What is the average number of Units sold by all the Companies together?
a) 360
b) 390
c) 375
d) 410
e) None of these

Q.105. The total units sold by these Companies A, B and C together is **approximately** what percent ofthe total units produced of these Companies?
a) 62
b) 50
c) 76
d) 84
e) 58

Study the table carefully to answer the questions that follow:

NUMBER OF WORKERS WORKING DURING SIX MONTHS IN VARIOUS FACTORIES
(NUMBER IN HUNDREDS)

	FACTORIES				
MONTHS	**A**	**B**	**C**	**D**	**E**
January	65	41.2	72.4	63.5	83
February	78	30	61	60	74
March	42	65	71.6	76	70.3
April	51	72.5	83.5	21.8	66
May	60	68.2	61.6	80.2	56.9
June	63.5	52.5	73.2	57	44.7

For more materials visit www.educationobserver.com/forum

Q.106. What is the difference in the total number of workers working in various months from factory Aand the total number of workers working in various months from factory E?
a) 3540
b) 3940
c) 3290
d) 4230
e) None of these

Q.107. The total number of workers from factory B is **approximately** what percent of the total numberof workers from factory D?
a) 56
b) 65
c) 76
d) 84 (
5) 92

Q.108. What is the average number of workers working in various months from, factory C?
a) 70.55
b) 7055
c) 6780
d) 67.80
e) None of these

Q.109. What is the respective ratio of the total number of workers from factory B and C working in themonth of March and the total number of workers working in the same month from factory A andD?
a) 5:6
b) 238:345
c) 59:69
d) 683:590
e) None of these

Q.110. What is the total of the average of number of workers working in the month of January from allthe factories and the average of number of workers working in the month of April from all thefactories?
a) 10098
b) 11290
c) 12404
d) 13516
e) None of these

Study the information carefully to answer the following questions:
A management institute offers MBA with specialization in Marketing, Finance and HR. Amongthe total number of students in the institute 45%are girls. Number of boys studying Marketing is30% of the total number of boys in the institution which is 297.40% of the girls are studying HR.Number of boys and girls studying Marketing are in the ratio of 3 : 2. 50% of boys are studyingFinance.

Q.111. How many girls are studying Finance?
a) 288
b) 198
c) 324
d) 495
e) None of these

Q.112. Number of girls studying Marketing is what percent of the number of boys studying Finance?

For more materials visit www.educationobserver.com/forum

a) 20
b) 35
c) 50
d) 65
e) None of these

Q.113. Number of boys studying Finance is what percent of the total number of students in the institution?
a) 33.33
b) 27.5
c) 47.8
d) 13.98
e) None of these

Q.114. What is the respective ratio between number of boys and girls studying HR?
a) 5:9
b) 15:34
c) 99:161
d) 11:18
e) None of these

Q.115. What is the total number of students in the institute?
a) 1000
b) 1500
c) 1800
d) 900
e) None of these

Each question below is followed by two statements A and B. You are to determine whether the data given in the statement is sufficient for answering the question. You should use the dataand your knowledge of Mathematics to choose between the possible answers.
Giveanswer a) if the statement A alone is sufficient to answer the question, but theStatement B alone is not sufficient.Give answer b) if the statement B alone is sufficient to answer the question, but the StatementA alone is not sufficient.
Give answer c) if both statements A and B together are needed to answer the question.
Give answer d) if either the statement A alone or statement B alone is sufficient to answerthe question.
Give answer e) if you cannot get the answer from the statement A and B together, but needeven more data.

Q.116. What is the speed of the car?
A. The car covers a distance of 135 kms. in 3 hours.
B. The car covers a distance of 270 kms. in 6 hours.

Q.117. What is the value of the two digit number?
A. The product of the digits is 72 and the difference between the digits is 1.
B. The digit at the unit place is greater than the other.

Q.118. What is the ratio of the total number of girls to the total number of boys in a college?
A. There are 2500 students in the college out of which 40% are boys.
B. The ratio of the total number of boys to the total number of girls in the last year was 5 : 6.

Q.119. What is the number?
A. 75% of that number is three-fourth of that number.
B. One-third of that number is less by 27 of the half of that number.

For more materials visit www.educationobserver.com/forum

Q.120. What is Deepali's age?
A. Deepali is two times younger to Nisha.
B. Supriya is twice the age of Nisha.

Study the Table carefully to answer the questions that follow:

NUMBER OF STUDENTS APPEARED (A) AND QUALIFIED (Q), IN AN EXAMINATION FROM VARIOUS INSTITUTES OVER THE YEARS

Years	2003		2004		2005		2006		2007	
Institute	A	Q	A	Q	A	Q	A	Q	A	Q
B	1545	1240	1654	1566	1684	1500	1440	1165	1564	1462
C	1647	1106	1897	1689	1550	1278	1390	1072	1575	1388
D	1765	1567	1574	1024	1754	1210	1364	1145	1510	1214
E	1530	1234	1886	1542	1806	1586	1478	1388	1654	1296
F	1605	1356	2004	1930	1666	1498	1560	1389	1690	1480

Q.121. What is the difference between the number of students appeared but not qualified in the examfrom Institute B in the year 2004 and the number of students appeared but not qualified in theexam from the same Institute in the year 2006?
a) 187
b) 88
c) 275
d) 373
e) None of these

Q.122. What is the **approximate** average number of candidates appeared for the exam from InstituteE over the years?
a) 1759
b) 1586
c) 1671
d) 1924
e) 1837

Q.123. Percentage of candidates qualified over appeared from Institute D is the lowest during which ofthe following years?
a) 2003
b) 2004
c) 2005
d) 2007
e) None of these

Q.124. What is the percentage of the candidates qualified over the number of candidates appeared forthe exam in the year 2005 from all Institutes together? (rounded off to two digits after decimal)
a) 92.34
b) 73.47
c) 66.94
d) 83.59
e) None of these

Q.125. Approximately what is the percentage of candidates qualified over appeared from all theInstitutes together in 2007?
a) 68
b) 55
c) 74
d) 92

For more materials visit www.educationobserver.com/forum

e) 86

TEST - III
GENERAL AWARENESS
Q.126. Which of the following is not a "Social Sector Programme" run by the Govt. of India?
a) National Rural Health Mission
b) Sarva Shiksha Abhiyan
c) Mid Day Meal Scheme
d) Integrated Child Development Programme
e) Bharat Nirman Yojana

Q.127. What is the minimum annual deposit amount as prescribed by NPS?
a) Rs. 5000
b) Rs. 6000
c) Rs. 10000
d) Rs. 15000
e) None of these

Q.128. On which of the following day "World Environment Day" Celebrated?
a) June, 5
b) June, 20
c) June, 23
d) June, 27
e) None of these

Q.129. In which field, J.J. Singh has received prestigious Mother Teresa Lifetime Achievement Award?
a) Social Work
b) Medicine
c) Music
d) Film
e) None of these

Q.130. Who has been appointed as Special Senior Adviser to the President of 192- member GeneralAssembly?
a) Nirupam Sen
b) Anjali Waghmare
c) V.S. Sampath
d) Abbas Kazme
e) None of these

Q.131. Which of the following statements is/are true about G-20 summit?
(A) G-20 countries represent 85% of the world's out-put.
(B) London summit was chaired by U.K. Prime Minister Gordon Brown.
(C) Next Summit will held in Petersburg.
a) A and B
b) B and C
c) A and C
d) All
e) None of these

Q.132. Santha Rama Rau passed away recently. With which field was he associated?
a) Journalism
b) Music
c) Film

For more materials visit www.educationobserver.com/forum

d) Medicine
e) None of these

Q.133. Which of following statement(s) is/are **TRUE** about the "Sarva Shiksha Abhiyaan"?
(A) The Sarva Shikhsha Abhiyaan (SSA) was launched in 2001
(B) The objective of the scheme is-All children complete eight years of elementary schooling by2010.
(C) Rs. 50, 000 crore spent on Sarva Shiksha Abhiyaan since its launch in 2001.
a) A and B
b) B and C
c) A and C
d) All
e) None of these

Q.134. Which state tops the list of candidates (Lok Sabha) facing criminal charges?
a) U.P
b) Bihar
c) M.P.
d) Andhra Pradesh
e) None of these

Q.135. Which of the following statements is/are **TRUE** about SIT, a term frequently used in newspapersand magazines?
(A) It stands for special investigation team.
(B) It was constituted by Supreme Court to investigate post Godra- riots 2002.
(C) It is headed by former CBI chief R. K Raghawan and has submitted its report recently.
a) A and B
b) B and C
c) A and C
d) All
e) None of these

Q.136. Why Benjamin Netanyahu was in news recently?
a) Appointed as new Prime Minister of Israel
b) Appointed as new Prime Minister of Thailand
c) Appointed as new President of Thailand
d) Appointed as new President of Israel
e) None of these

Q.137. Who is "Times" most influential person of the year?
a) Roger Fedrer
b) Christopher Pole
c) Christiano Ronaldino
d) Angel Cabrera
e) None of these

Q.138. Which of the following statement(s) is/are **TRUE** about RBI's recent survey?
(A) RBI estimated that Indian economy would grow at 5.7% in 2009- 10.
(B) The G.D.P growth rate has been projected at 6.6% for 2009-10.
(C) Agriculture Sector is projected to grow at 3% during 2009-10.
a) A and B
b) B and C
c) A and C
d) All
e) None of these

For more materials visit www.educationobserver.com/forum

Q.139. How many Indian firms have been included in Forbes Top Global Companies list?
a) 20
b) 35
c) 47
d) 51
e) None of these

Q.140. What was foreign debt of India at the end of December?
a) $ 230.85 bn
b) $ 250.90 bn
c) $ 280.85 bn
d) $ 290.89 bn
e) None of these

Q.141. What is the extension of MSS?
a) Market Stabilisation Scheme
b) Monetary Stabilization Scheme
c) Market Statutory Scheme
d) Monetary Statutory Scheme
e) None of these

Q.142. On which of the following day "World Health Day" is celebrated?
a) 22 June
b) 7 April
c) 5 April
d) 30 June
e) None of these

Q.143. What is India's position in Networked Readiness Index (NRI)?
a) 47
b) 51
c) 54
d) 57
e) None of these

Q.144. Which of the following statements is/are **TRUE** about World's Innovative list?
(A) Apple tops the list, followed by Google and Toyota Motors.
(B) Three Indian entries—Reliance Industries, Tata Group and Infosys Technologies haveentered the list.
(C) World's 50 most innovative companies have been included in Business Week Magazinelist.
a) A and B
b) B and C
c) A and C
d) All
e) None of these

Q.145. Which country planned fresh stimulus spending worth at least $ 100bn to rescue Asia's biggesteconomy from its worst crises since World War II?
a) Japan
b) China
c) Russia
d) S. Korea
e) None of these

For more materials visit www.educationobserver.com/forum

Q.146. To hear the cases of CBI, howmany dedicated courts have been proposed byK.G. Bala Krishnan?
a) 40
b) 60
c) 80
d) 90
e) None of these

Q.147. Which of the following statements is/are **TRUE** regarding SCO?
(A) Sanghai Cooperation Organization was founded in 2000.
(B) India received the observer status with SCO in 2005.
(C) The latest SCO meeting was held in Moscow in March 2009.
a) Only A
b) Only B
c) Only C
d) B and C
e) None of these

Q.148. Which of the following State Governments has set in motion the process of revoking of theArmed Forces Special Power Act?
a) Jharkhand
b) Madhya Pradesh
c) Jammu and Kashmir
d) Mizoram
e) None of these

Q.149. Which of the following cities was declared the first 100 percent e-literate city?
a) Kozhikode
b) Kochi
c) Pune
d) Madurai
e) None of these

Q.150. Who amongst the following Indians has been elected to the UN Appeals Tribunal (UNSAT) for aseven year term?
a) Kiran Pathkar
b) Megha Das
c) Kamaljit Singh Garewal
d) Satish Nambiar
e) None of these

Q.151. Which of the following statements is/are **TRUE** about IMF meet?
(A) IMF meet was held in Washington
(B) In a first stage, $ 250 bn will be available through a special facility to help member countrieswith external financing needs ".
(C) IMF has forecast that global economy would contract by 1.3% this year before returning togrowth of 1.9% in 2010.
a) A and B
b) B and C
c) A and C
d) All
e) None of these

Q.152. With which country has Russia ended 10 years war?
a) Chechnya

For more materials visit www.educationobserver.com/forum

b) Venezuela
c) Israel
d) Cuba
e) None of these

Q.153. Which of the following statement(s) is/are **TRUE** about economic stimulus plans of Japan?
(A) Japan's ruling party unveiled country "biggest ever economic stimulus plan of $ 154.4 bn.
(B) Its aim is to stem a deepening recession in world's second biggest economy.
(C) Japan is reeling from worst recession since world war II, as its mainstay exports are hit byglobal collapse in demand.
a) A and B
b) B and C
c) A and C
d) All
e) None of these

Q.154. Which Bollywood actresses received the Nielson Box Office Award for outstanding contributionto Asian Cinema?
a) Aishwarya Rai
b) Kareena Kapoor
c) Bipasha Basu
d) Priyanka Chopra
e) None of these

Q.155. What amount hasHindustanConstructionCompany (HCC) bagged for 1200MWPunatsangchuu-I Hydro Electric Project?
a) Rs. 538 cr.
b) Rs. 688 cr.
c) Rs. 638 cr.
d) Rs. 588 cr.
e) None of these

Q.156. Tennis player Guillermo Coria announced his retirement. He belongs to which country?
a) Argentina
b) USA
c) Japan
d) Russia
e) None of these

Q.157. Government will introduce a new Consumer Price Index by --------.
a) September 2010
b) August 2010
c) November 2010
d) July 2010
e) None of these

Q.158. The centre has approved 22 Foreign Direct Investment proposals worth--------.
a) Rs.541.25 cr.
b) Rs.237.26 cr.
c) Rs.90.2 cr.
d) Rs.157.47 cr.
e) None of these

Q.159. The final match of the ICC World Cup 2011 will be hosted in-
a) Bangladesh

For more materials visit www.educationobserver.com/forum

b) Sri Lanka
c) Pakistan
d) India
e) None of these

Q.160. According to Global Financial Integrity, what is the position of India in the list of 160 developingcountries suffering outflow of huge amounts through illicit channels?
a) 6th
b) 3rd
c) 4th
d) 5th
e) None of these

Q.161. Which state will set up five new bio-medical waste treatment plant?
a) Maharashtra
b) West Bengal
c) Bihar
d) Uttar Pradesh
e) None of these

Q.162. Which company becomes world's third largest Mobile Operator?
a) Vodafone
b) Idea
c) Airtel
d) Reliance
e) None of these

Q.163. India successfully tested the nuclear capable-----Agni-II Missile from a defence base in Orissa.
a) Air to Air
b) Air to Surface
c) Surface to Air
d) Surface to Surface
e) None of these

Q.164. Who is the new Chief Minister of Sikkim?
a) Neeru Sewa
b) D.B.Thapa
c) T.T.Bhutia
d) Pawan Chamling
e) None of these

Q.165. Yash Birla Group has acquired --------.
a) Zed-Axis Technologies Pvt. Ltd.
b) Radix Web India
c) Melstar Information Technologies Ltd.
d) Polaris Software Lab Ltd.
e) None of these

Q.166. Why Rakesh Mohan, the Deputy Governor of RBI, resigned recently?
a) He has been appointed as a consulting professor in Centre of International Development in Stanford University.
b) He has been nominated as next RBI Governor.
c) He has been caught in Money Laundering.
d) He has been appointed as Consulting Professor in Centre of Economic Development in Howard University.

For more materials visit www.educationobserver.com/forum

e) None of these

Q.167. Recently, DIAL has managed to raise over Rs. 1000 cr. to meet its obligations for the Rs. 8890 cr. Project. DIAL is related to-

a) Infrastructure Development
b) Financial Reforms
c) International Airport Development
d) Road Development
e) None of these

Q.168. What is GLTE?

a) It is a consortium to improve work environment in industrial sector.
b) It is a consortium formed to help industrial group share technology and innovation.
c) It is a global body to check CO2 emissions by industries.
d) It is a consortium formed to keep CO2 emissions as per norms of Ideal World Standard.
e) None of these

Q.169. Which of the following statements is/are **TRUE** about Indo-UK program on climate change?

a) India and UK announced five new projects to assess the potential impact of climate change on the country.
b) The Projects will develop improved scenarios for predicting the impact of climate change.
c) Two regional projects will be executed inOrissa andMadhya Pradesh to assess the impact and vulnerability and to develop adaptation option.
d) All
e) None of these

Q.170. Which of the following statements is/are **TRUE** about the India and Nepal?

(A) India and Nepal have decided to prepare a Detailed Feasibility Report (DFR) to construct a 41 km long oil pipeline to smoothen the supply of petroleum products.
(B) It is set up between Raxaul to Amlekhgunj to reduce the transportation cost by at least 40 percent.
(C) NepalOil Corporation (NOC) currently imports around 100000 kiloliter of various petroleum products from Indian Oil Corporation.

a) Only C
b) A and B
c) B and C
d) All are true
e) None of these

Q.171. Approximately howmuch investment would be required byNHPC to take up projects in Myanmar and Bhutan?

a) Rs. 55000 cr.
b) Rs. 60000 cr.
c) Rs. 65000 cr.
d) Rs. 45000 cr.
e) None of these

Q.172. Which of the following Statements is/are **TRUE** about Mumbai Sea Bridge?

(A) This is first sea bridge of India named as "Bandra Worli" sea link project.
(B) Business Week has included it into top 10 wonderful construction of world.
(C) It took around 10 years to complete the project.

a) A and B
b) B and C
c) A and C
d) All are true
e) None of these

For more materials visit www.educationobserver.com/forum

Q.173. Whichof thefollowingstatementsis/are**TRUE**about theTimeMagazine's100most influentialpeoplelist?
(A) In this year's list SoniaGandhi, Ronnie Screwwala andRatanTata have been included.
(B) Founder of 4 shen dot comCristopherPole has acquired first place in this list.
(C) In this listBarackObama is at 37th place and Dalai Lama is at 61st place.
a) Aand B
b) All are true
c)OnlyA
d) BandC
e) None of these

Q.174. Which of the following statements is/are **TRUE**about theWorld Bank's report on poverty?
(A) According to it up to 2015 India's one third population will live below$1.25 per day income.
(B) For China it is 6.1 percent and for Sub Sahara Africa it is 37.1 percent.
(C) This report is based on the dollar's value, in 2005.
a) All are true
b) BandC
c) AandC
d)OnlyC
e) None of these

Q.175. Which country's five universities are among the top 100 Universities in Asia, according to Times Higher EducationQuacquarellie?
a)Malaysia
b)China
c) Thailand
d) India
e) None of these

TEST - IV
ENGLISH LANGUAGE
Read the following passage carefully and answer the questions given below it. Certain words have been printed in **bold** to help you locate them while answering some of the questions.

Goldman Sachs predicted that crude oil price would hit $200 and just as it appeared thatalternative renewable energy had a chance of becoming an economically viable option, the international price of oil fell by over 70%. After hitting the all-time high of $147 a barrel, a month ago, crude fell to less than $40 a barrel. What explains this sharp decline in the international price of oil? There has not been anymajor new discovery of a hitherto unknown source of oil or gas. The short answer is that the demand does not have to fall by a very sizeable quantity for the price of crude to respond as it did. In the short run, the price elasticity of demand for crude oil is very low. **Conversely**, in the short run, even a relatively big change in the price of oil does not immediately lower consumption. It takes months, or years, of high oil price to **inculcate**habits of energy conservation.World crude oil price had remained at over $60 a barrel for most of 2005-2007 without making any major **dent** in demand.

The long answer is more complex. The economic slowdown in the US, Europe and Asia alongwith dollar depreciation and commodity speculation have all had some role in the downward descent in the international price of oil. In recent years, the supply of oil has been rising but not enough to catch up with the rising demand, resulting in an almost vertical escalation in its price.

The number of crude oil futures and options contracts have also increased manifold which hasled to significant speculation in the oil market. In comparison, the role of the Organization of Petroleum Exporting Countries (OPEC) in fixing crude price has considerably weakened. OPEC is often accused of operating as a cartel restricting output thus keeping prices artificially high. It did succeed in setting the price of crude during the 1970s and the first half of the '80s. But, with increased futures trading and contracts, the control of crude pricing has moved from OPEC to banks and markets'that deal with futures trading and contracts. It is true that most oil exportingregions of the world have remained politically unstable **fuelling** speculation over the price ofcrude. But there is little evidence that the geopolitical

For more materials visit www.educationobserver.com/forum

uncertainties in west Asia have improvedto **weaken** the price of oil. Threatened by the downward slide of oil price, OPEC has, in fact, announced its decision to curtail output.

However, most oil importers will heave a sigh of relief as they find their oil import bills declineexcept for those who bought options to import oil at prices higher than market prices. Exporting nations, on the other hand, will see their economic prosperity slip. Relatively low price of crude is also bad news for investments in alternative renewable energy that cannot compete with cheaper and non-renewable sources of energy.

Q.176. What does the phrase "the price elasticity of demand for crude oil is very low" imply?
a) When the price rises the demand for crude oil falls immediately.
b) A small change in demand will result in a sharp change in the price of crude.
c) Within a short span of time the price of crude oil has fluctuated sharply.
d) Speculation in oil does not have much of an irnpact on its price.
e) None of these

Q.177. Which of the following factors is responsible for rise in speculation in crude oil markets?
(A) OPEC has not been able to restrict the oil output and control prices.
(B) The supply of oil has been rising to match demand.
(C) Existence of large number of oil futures and oil contracts.
a) Only A
b) Both A & B
c) Only C
d) AII A, B & C
e) None of these

Q.178. Why are oil importing countries relieved?
a) Price of crude reached $ 147 not $ 200 as was predicted.
b) Discovery of oil reserves within their own territories.
c) Demand for crude has fallen sharply.
d) There is no need for them to invest huge amounts of money in alternative sources of energy.
e) None of these

Q.179. Which of the following is **NOT TRUE** in the context of the passage?
(A) Opec was established in 1970 to protect the interests of oil importing countries.
(B) When demand for oil exceeds supply there is a sharp rise in price.
(C) Today futures trading markets set the oil prices to a large extent.
a) Only A
b) Only C
c) Both A & C
d) Only B
e) None of these

Q.180. Which of the following is the function of OPEC?
a) Controlling speculation in oil.
b) Ensuring profits are equally distributed to all its members.
c) Monitoring inflation in oil prices and taking necessary steps to lower it.
d) Guaranteeing political instability in oil exporting countries does not impact output.
e) Determining prices of crude oil.

Q.181. What does the author want to convey by citing the statistics of 2005-2007?
a) The prices of crude were rising gradually so people were not alarmed.
b) The dollar was a strong currency during that period.
c) Many people turned to alternative renewable energy sources because of high oil prices.
d) If the price of oil is high for a short time it does not necessarily result in a drop in consumption.

For more materials visit www.educationobserver.com/forum

e) People did not control their demand for fuel then which created the current economic slowdown.

Q.182. Which of the following factors is not responsible for the current drop in oil prices?
a) Economic crisis in America, European and Asian nations.
b) Speculation in oil markets
c) Weakening of the dollar
d) Political stability in oil exporting countries
e) All the above are not responsible for the current drop in oil prices

Q.183. Which of the following is/are **TRUE** in the context of the passage?
(A) The decline in oil prices has benefited all countries.
(B) Renewable energy sources are costlier than nonrenewable ones.
(C) Lack of availability of alternative renewable energy resulted in rise in demand for crude.
a) OnlyB
b) Both A & B
c) Both B & C
d) Only C
e) None of these

Q.184. What has the impact of the drop in oil prices been?
a) Exploration for natural gas resources has risen.
b) The dollar has fallen sharply.
c) OPEC has decided to restrict its production of oil.
d) Economic depression in oil importing countries.
e) Drastic fall in demand for crude oil.

Q.185. What led to alternative energy sources being considered economically feasible?
a) The price of oil rose by 70 percent while renewable energy sources are cheap.
b) Exorbitant crude oil prices made alternative energy sources an attractive option.
c) Expert predictions that the price of oil would alternately escalate and plunge sharply
d) Evidence that no new sources of oil and gas are available
e) None of these

Choose the word which is most similar in meaning to the word printed in **bold** as used in the passage.
Q.186. FUELLING
a) Incentive
b) Supplying
c) Stimulating
d) Irritating
e) Restoring

Q.187. DENT
a) Reduction
b) Break
c) Tear
d) Breach
e) Split

Q.188. INCULCATE
a) Modify
b) Construct
c) Initiate
d) Fix

For more materials visit www.educationobserver.com/forum

e) Instill

Q.189-190. Choose the word which is most opposite in meaning to the word printed in **bold** as used in the passage.
Q.189. CONVERSELY
a) Compatibly
b) Similarly
c) Likely
d) Aligning
e) Resembling

Q.190. WEAKEN
a) Powerful
b) Nourish
c) Intense
d) Boost
e)Energize

Which of the phrases a), b), c) and d) given below each sentence should replace the phrase printed in **bold** in the sentence to make it grammatically correct? If the sentence is correct as it is given and no correction is required mark e) as the answer.
Q.191. The equipment is in such poor condition that we have **no alternative** to buy new ones.
a) many alternative like
b) any alternative except
c) no other alternative
d) no alternative but
e) No correction required

Q.192. Since the deadline has been changed from next week to this Thursday you should **give this workpriority.**
a) be given this work priority
b) not give priority this work
c)prioritized this work
d) priority this work
e) No correction required

Q.193. After the success of our project we have been receiving **more requests than** we do not have the resources to handle them.
a) many requests but
b) most of the requests
c) more requests that
d) too many requests
e) No correction required

Q.194. We have hired an advertising agency to prepare a campaign to encourage **people votes.**
a) people from voting
b) voting for people
c) people to vote
d) votes by people
e) No correction required

Q.195. During the training program the new recruits will be briefed **about how their role** in the new organisation.
a) what their roles
b) about their role
c) for its roles

For more materials visit www.educationobserver.com/forum

d) which are their role
e) No correction required

In each question below, a sentence with four words printed in **bold** type is given. These are numbered as a), b), c) and d).One of these four words printed in **bold** may be either **wrongly spelt or inappropriate** in the context of the sentence. Find out the word which is wrongly spelt or inappropriate, if any. The number of that word is your answer. If all the words printed in **bold** are correctly spelt and also appropriate in the context of the sentence, mark e) i.e. 'All correct' as your answer.

Q.196. We shall have to **await** and see if these **measures** are **sufficient** to **address** the problem.
a) await
b)measures
c)sufficient
d) address
e)All correct

Q.197. The document he gave me was long and **complicated** and I **struggled** to **understand** it.
a)document
b)complicated
c)struggled
d)understand
e)All correct

Q.198. The company has **decided** to **allott** a **substantial portion** of its profits to research and
a)decided
b)allot
c)substantial
d) portion
e)All correct

Q.199. It remains to be seen **whether** these **reforms** will be **acceptable** by the Board.
a)remains
b)whether
c)reforms
d) acceptable
e)All correct

Q.200. They are **negotiating** to try and **reach** an agreement which will **beneficial** everyone.
a)negotiating
b)reach
c)beneficial
d)concerned
e)All correct

Rearrange the following five sentences (A), (B), (C), (D)-and (E) in the proper sequence to form a meaningful paragraph; then answer the questions given below them.

(A) For instance, if we measure the room temperature continuously and plot its graph with time on X -axis and temperature on the Y - axis, we get a continuous waveform, which is an analog signal. Analog is always continuous.
(B) The absence or presence of something can be used to plot a digital signal.
(C) An analog signal is a continuously varying signal, similar to a sinusoidal waveform.
(D) Any signal can be classified into one of the two types: analog and digital.
(E) In contrast, a digital signal takes the form of pulses, where we have something or nothing.

Q.201. Which of the following should be the **FIRST** sentence after rearrangement?

For more materials visit www.educationobserver.com/forum

a) A
b) B
c) C
d) D
e) E

Q.202. Which of the following should be the **THIRD** sentence after rearrangement?
a) A
b) B
c) C
d) D
e) E

Q.203. Which of the following should be the **SECOND** sentence after rearrangement?
a) A
b) B
c) C
d) D
e) E

Q.204. Which of the following should be the **FOURTH** sentence after rearrangement?
a) A
b) B
c) C
d) D
e) E

Q.205. Which of the following should be the **FIFTH** sentence after rearrangement?
a) A
b) B
c) C
d) D
e) E

Read each sentence to find out whether there is any grammatical error or idiomatic error in it. The error, if any, will be in one part of the sentence. The number of that part is the answer. If there is no error, the answer is e) (Ignore errors of punctuation, if any.)

Q.206.
a)The government has
b)launched many creative schemes
c) to make banking services
d)available to everyone.
e)No error

Q.207.
a)We have received many
b)of the letters from customers
c)asking us to extend
d)the deadline to repay their loans.
e)No error

Q.208.
a)Under the terms of the new deal

For more materials visit www.educationobserver.com/forum

b)the channel can broadcast
c)the next cricket tournament to be
d)played among India and Australia.
e)No error

Q.209.
a)This is turned out to be
b)one of our most successful projects
c)and we have made quite
d)a large profit from it.
e)No error

Q.210.
a)A non-banking financial company is a
b)financial institution similarly to a bank
c)but it cannot issue
d)cheque books to customers.
e)No error

Q.211.
a)He has taken care to
b)compliance with the norms
c)so he expects the proposal
d)to be approved without delay.
e)No error

Q.212.
a)Since I had lived there
b)for many years the villagers
c)were very comfortable talked
d)to me about their problems.
e)No error

Q.213.
a)Our equipment gets damage
b)very often in summer
c)because there are
d)frequent power cuts.
e)No error

Q.214.
a)We have been under
b)a lot of pressure to
c)open fifty new stores
d)by the ending of the year.
e)No error

Q.215.
a)The company is in debt
b)and has been unable
c)to pay their employees' salaries
d)for the past six months.
e)No error

For more materials visit www.educationobserver.com/forum

In the following passage there are blanks, each of which has been numbered. These numbers are printed below the passage and against each, five words are suggested, one of which fits the blank appropriately. Find out the appropriate word in each case.

OnOctober 2, 1983 the Grameen Bank Project **(216)** the Grameen Bank.We invited the FinanceMinister to be the Chief Guest at our **(217)** ceremony. But when the Ministry came to **(218)** that the ceremony would take place in a remote district, they said it would not be an **(219)** place to launch a Bank and that the ceremony should be **(220)** in Dhaka so that all the top Government Officials could **(221).** We stood firm and **(222)** to them that we did not work in urban areas so it made no **(223)** to have the ceremony in a city **(224)** we had no borrowers. We had the ceremony in a big open field with the Finance Minister present as Chief Guest. For all of us who had worked so hard to **(225)** this it was a dream come true.

Q.216.
a) became
b)reorganized
c) merged
d) named
e) converted

Q.217.
a) induction
b) opening
c) closing
d) dedicated
e) inaugurate

Q.218.
a) acquaint
b) reveal
c) know
d) aware
e) inform

Q.219.
a) obvious
b) excellent
c) available
d) inauspicious
e) appropriate

Q.220.
a) held
b) invited
c) assembled
d) done
e) shifted

Q.221.
a) entertain
b) present
c) accompany
d) attend
e) involve

For more materials visit www.educationobserver.com/forum

Q.222.
a) refused
b) apologised
c) told
d) explained
e) denied

Q.223.
a) point
b) difference
c) sense
d) difficulty
e) meaning

Q.224.
a) which
b) where
c) while
d) that
e) however

Q.225.
a) perform
b) obey
c) achieve
d) discover
e) built

ANSWERS

Q.1	**A**	**Q.18**	**E**	**Q.35**	**D**	**Q.52**	**D**
Q.2	**C**	**Q.19**	**B**	**Q.36**	**B**	**Q.53**	**A**
Q.3	**E**	**Q.20**	**D**	**Q.37**	**C**	**Q.54**	**E**
Q.4	**B**	**Q.21**	**C**	**Q.38**	**E**	**Q.55**	**B**
Q.5	**C**	**Q.22**	**D**	**Q.39**	**A**	**Q.56**	**D**
Q.6	**B**	**Q.23**	**D**	**Q.40**	**D**	**Q.57**	**E**
Q.7	**D**	**Q.24**	**A**	**Q.41**	**C**	**Q.58**	**A**
Q.8	**D**	**Q.25**	**D**	**Q.42**	**A**	**Q.59**	**B**
Q.9	**B**	**Q.26**	**B**	**Q.43**	**A**	**Q.60**	**A**
Q.10	**A**	**Q.27**	**C**	**Q.44**	**B**	**Q.61**	**D**
Q.11	**E**	**Q.28**	**C**	**Q.45**	**E**	**Q.62**	**B**
Q.12	**D**	**Q.29**	**A**	**Q.46**	**D**	**Q.63**	**C**
Q.13	**A**	**Q.30**	**B**	**Q.47**	**A**	**Q.64**	**C**
Q.14	**A**	**Q.31**	**D**	**Q.48**	**E**	**Q.65**	**B**
Q.15	**C**	**Q.32**	**E**	**Q.49**	**A**	**Q.66**	**D**
Q.16	**E**	**Q.33**	**D**	**Q.50**	**B**	**Q.67**	**E**
Q.17	**A**	**Q.34**	**E**	**Q.51**	**B**	**Q.68**	**B**

For more materials visit www.educationobserver.com/forum

Q.69	C	Q.109	D	Q.149	A	Q.189	B
Q.70	D	Q.110	C	Q.150	C	Q.190	D
Q.71	A	Q.111	A	Q.151	D	Q.191	D
Q.72	D	Q.112	E	Q.152	A	Q.192	E
Q.73	C	Q.113	B	Q.153	D	Q.193	A
Q.74	C	Q.114	D	Q.154	D	Q.194	C
Q.75	E	Q.115	C	Q.155	B	Q.195	B
Q.76	A	Q.116	D	Q.156	A	Q.196	A
Q.77	B	Q.117	A	Q.157	B	Q.197	E
Q.78	B	Q.118	A	Q.158	A	Q.198	B
Q.79	B	Q.119	B	Q.159	D	Q.199	D
Q.80	C	Q.120	E	Q.160	D	Q.200	C
Q.81	D	Q.121	A	Q.161	A	Q.201	D
Q.82	C	Q.122	C	Q.162	C	Q.202	A
Q.83	A	Q.123	B	Q.163	D	Q.203	C
Q.84	D	Q.124	E	Q.164	D	Q.204	E
Q.85	E	Q.125	E	Q.165	C	Q.205	B
Q.86	E	Q.126	E	Q.166	A	Q.206	E
Q.87	E	Q.127	B	Q.167	C	Q.207	B
Q.88	C	Q.128	A	Q.168	B	Q.208	D
Q.89	D	Q.129	A	Q.169	D	Q.209	A
Q.90	A	Q.130	A	Q.170	D	Q.210	B
Q.91	E	Q.131	D	Q.171	C	Q.211	B
Q.92	D	Q.132	A	Q.172	D	Q.212	C
Q.93	C	Q.133	D	Q.173	B	Q.213	A
Q.94	B	Q.134	B	Q.174	A	Q.214	D
Q.95	E	Q.135	D	Q.175	A	Q.215	C
Q.96	B	Q.136	A	Q.176	E	Q.216	A
Q.97	C	Q.137	B	Q.177	C	Q.217	B
Q.98	D	Q.138	D	Q.178	E	Q.218	C
Q.99	A	Q.139	C	Q.179	A	Q.219	E
Q.100	E	Q.140	A	Q.180	E	Q.220	A
Q.101	A	Q.141	A	Q.181	D	Q.221	D
Q.102	B	Q.142	B	Q.182	B	Q.222	D
Q.103	D	Q.143	C	Q.183	A	Q.223	C
Q.104	C	Q.144	D	Q.184	C	Q.224	B
Q.105	E	Q.145	A	Q.185	B	Q.225	C
Q.106	A	Q.146	B	Q.186	C		
Q.107	E	Q.147	D	Q.187	A		
Q.108	B	Q.148	C	Q.188	E		