For more materials visit www.educationobserver.com/forum

ANDHRA BANK 07

TEST - I
TESTOF REASONING
Q.1. Four of the following five are alike in a certain way and so form a group which is the one that **doesnot** belong to that group?
a) Gold
b) Silver
c) Platinum
d)Mercury
e) Lead

Q.2. Four of the following five are alike in a certain way and so form a group.Which is the one that **doesnot** belong to that group?
a)Goggles
b) Accessories
c) Bangles
d)Ring
e)Watch

Q.3. If yellow is called blue, blue called red, red is called pink, pink is called black and black is calledorange then what is the colour of blood?
a)Yellow
b)Orange
c)Pink
d)Blue
e) None of these

Q.4. How many such pairs of letters are there in the word **CREDITABLE** each of which has as manyletters between them as they have in English alphabet?
a)One
b)Two
c) Three
d) Four
e)More than four

Q.5. The positions of how many digits in the number **7136985** will remain unchanged when the digitsare rearranged in ascending order?
a)None
b)One
c)Two
d) Three
e) Four

Q.6. In a certain code **BEND** is written as **'6392'** and RAIN is written as '**5149**' how is **DARE** written inthat code?
a) 2153
b) 2351
c) 2315
d) 2135
e) None of these

For more materials visit www.educationobserver.com/forum

Q.7. If **+** means **-**, **-** means **÷**, **÷** means **×** and **×** means **+,** what is the value of
125 - 5 × 10 ÷ 13 + 28 =?
a) 129
b) 127
c) 149.15
d) 150
e) None of these

Q.8. If it is possible to make only onemeaningful English word with the fourth, the sixth, the ninth, andthe eleventh letters of the word **QUALIFICATION**, which of the following will be the third letter ofthat word? If more than one such word can be formed, giveMas the Answer and if no such wordcan be formed, give 'N' as the answer
a) A
b) I
c) L
d) M
e) N

Q.9. Pointing to a boy, Divya said "He is the son of my father's only brother". How is Divya related tothat boy?
a) Sister
b) Cousin Sister
c)Daughter
d) Data inadequate
e) None of these

Q.10. In a certain code **KINGDOM** is written as **JMCLJHP** How is **QUANTUM** written in that code?
a) VOLVPZS
b) SZPLOW
c) RVBOUVN
d) PZSLVOV
e) None of these

Q.11. In a certain code **GOAL** is written as **AGLO** and **BEAR** is written as **ABRE**. How is **SEND** writtenin that code ''
a) NSDE
b) NDES
c) DENS
d) SNED
e) None of these

Q.12. Four of the following five are alike in a certain way and so form a group.Which is the one that **doesnot** belong to that group?
a) Stone
b) Sand
c)Cement
d) Rock
e) Pebble

Q.13. '**MP**' is related to '**OR**' and '**DG**' is related to '**FI**' in the same way as '**RU**' is related to --.

For more materials visit www.educationobserver.com/forum

a)TX
b) TW
c) TY
d)UW
e) None of these

Q.14. Four of the following five are alike in a certain way and so form a group. Which is the one thatdoes not belong to that group?
a) 93
b) 26
c) 34
d) 69
e) 42

Q.15. What should come next in the following letter sequence?
A A B A B C A B C D A B C D E A B C D E F A B
a) D
b) E
c) G
d) C
e) F

Study the following information carefully and answer the questions given below:
Give answer a) if the data in statement I alone are sufficient to answer the question, while thedata in statement II alone are not sufficient to answer the question.
Give answer b) if the data in statement II alone are sufficient to answer the question, whilethe data in statement I alone are not sufficient to answer the question.
Give answer c) if the data either in statement I alone or in statement II alone are sufficient toanswer the question.
Give answer d) if the data given in both the statements I & II together are not sufficient toanswer the question, and
Give answer e) if the data in both the statements I and II together are necessary to answerthe question.
Q.16. Who among P, Q, R, T and W is the oldest?
I. R and T are older than P and W.
II. O is older than P but younger than R

Q.17. What is T's position with respect toW when T,W, R, J and M are sitting around a circle facing atthe center?
I. R is second to the left of M and second to the right of W.
II. J is not an immediate neighbour of M.

Q.18. How is 'come' written in a code language?
I. 'come and go' is written as 'pit ka ja' in that code language.
II. 'go and tell' is written as 'ja ma ka' in that code language.

Q.19. How is P related to N?
I. P's mother is sister of N's father,
II. N's uncle is grandfather of P's brother.

Q.20. On which day of the week did Mohan visit Bangalore?

For more materials visit www.educationobserver.com/forum

I. Mohan took leave onWednesday.
II. Mohan visited his brother on Friday the previous day of his visit to Bangalore.

In each of the questions below a group of letters are given followed by four groups of digit/symbolcombinations numbered a), b), c) and d), letters are to be coded as per the codes and conditions given below. You have to find out which of the combinations a), b), c) and d) is correctand indicate your answer accordingly. If none of the four represents the correct code, mark e)i.e. 'None of these' as your answer

Letter: B H S N T OA K R I E UG
Digit/Symbol Code: 6 8 1 # 5 2 $ 3 9 @4 7 %
Conditions:
(i) The first as well as last letter is vowel, both are to be coded as '0'.
(ii) If the first letter is a vowel and the last letter is a consonant, both are to be coded as 'Z'.
(iii) If the first letter is a consonant and the last letter is a vowel, both are to be coded as '*'.

Q.21. BKAEUG
a) 03$470
b) 63$470
c) 03$47%
d) 63$47%
e) None of these

Q.22. ORHSNU
a) 098#17
b) 0981#0
c) 298#10
d) 2981#7
e) None of these

Q.23. STOKGA
a) 1523%$
b) 1523%*
c) *523%*
d) * 523%$
e) None of these

Q.24. KIUBSR
a) 3@7619
b) 0@7610
c) 3@7691
d) 3@6719
e) None of these

Q.25. ONSIRT
a) 2#1@95
b) Z#@195
c) Z#19@Z
d) Z#1@95
e) None of these

Study the following information carefully and answer the questions given below:—

For more materials visit www.educationobserver.com/forum

Eight familymembers Dhruv, Garima, Avinash, Varsha, Aakash, Deepti, Charu and Moksh aresitting around a square table in such a way that two persons sit on each of the four sides of thetable facing the center Members sitting on opposite sides are exactly opposite to each other.Aakash and Garima are exactly opposite to each other. Deepti is immediately right to Garima.Dhruv and Moksh are sitting on the same side. Moksh is exactly opposite of Avinash who is tothe immediate left of Varsha, Dhruv is towards right of Deepti.

Q.26. Who is sitting opposite to Deepti
a) Moksh
b) Charu
c) Varsha
d) Charu or Varsha
e) None of these

Q.27. Who is next to Varsha in anti-clockwise direction?
a) Garima
b) Avinash
c)Dhruv
d) Deepti
e) None of These

Q.28. Who is sitting opposite to Dhruv?
a) Charu
b) Deepti
c) Varsha
d) Moksh
e) None of these

Q.29. Which of the following pairs of persons has both the persons sitting on the same side with firstperson sitting to the left of second person?
a) Aakash - Charu
b)Moksh-Charu
c) Dhruv – Aakash
d) Avinash - Charu
e) None of these

Q.30. Which of the following statement is definitely true?
a) Charu is opposite to Varsha
b) Deepti is to the left of Garima
c) Avinash is towards right of Aakash
d) Moksh is sitting opposite to Dhruv
e) None of these

These questions are based on the following arrangements. Study the arrangement carefully andanswer the questions:

M 8 N @ P K $ 9 E F % 1 W 3 & Q J A # L 2 T H 5 * B G © 4 I Z 6 OS 7

Q.31. How many such symbols are there in the above arrangement each of which is immediatelypreceded by a number and also immediately followed by a consonant?
a)None
b)One
c)Two
d) Three

For more materials visit www.educationobserver.com/forum

e) None of these

Q.32. How many such vowels are there in the above arrangement each of which is immediately preceded by a consonant and also immediately followed by a symbol?
a)None
b)One
c)Two
d) Three
e) More than three

Q.33. How many such numerals are there in the above arrangement each of which is immediatelypreceding a symbol?
a)None
b)One
c)Two
d) Three
e) More than three

Q.34. Four of the following five are alike in a certain way on the basis of the above arrangement whichis the one that **does not** belong to the group?
a) $F@
b)©Z*
c) 3J%
d) LHJ
e) 2A5

Q.35. What should come in place of question mark (?) in the following series based on the abovearrangement?
N@K EF1 &QA 2T5?
a) G©l
b) BG4
c)TH*
d) ©4Z
e) Z6S

Symbols@, %, *, $ and # are used with different meanings as explained below:
'A $ B' means 'A is not greater than B.
'A # B' means 'A is not smaller than B.
'A@ B' means 'A is neither greater than nor equal to B'.
'A % B' means 'A is neither smaller than nor equal B'.
'A *B' means 'A is neither smaller than nor greater than B'.
In each question, three statements showing relationships have been given, which are followed bytwo conclusions I and II. Assuming that the given statements are true, find out which conclusion(s)is/are **definitely true**.
Give answer a) if only conclusion I is true
Give answer b) if only conclusion II is true.
Give answer c) if either conclusion I or II is true.
Give answer d) if neither conclusion I nor II is true.
Give answer e) if both conclusions I and II are true.

Q.36. Statements : B ⍰S, S @ D, U # D

For more materials visit www.educationobserver.com/forum

Conclusions : I. S @ U **II.** D % B

Q.37. Statements : H % L, L⍰G, G # M
Conclusions : I. H # M **II.** H % G,

Q.38. Statements : A $ J, J % R, P @ R
Conclusions : I. J % P **II.** P ⍰A

Q.39. Statements : K % N, N # U, U $ M
Conclusions : I. N ⍰M **II.** N % M

Q.40. Statements: E % I, I ⍰K, K @ J
Conclusions : I. K % E **II.** J % I

A codingmachine generates pass codes in steps. The process begins at 10 a.m. and each stepis an hour in duration. There is a rest period of an hour at 2 p.m. after which the duration of eachstep is 45 minutes.
Input : trucks 49 carry 36 massive 25 load 16
Step I : carry trucks 49 36 massive 25 load 16
Step II : carry 16 trucks 49 36 massive 25 load
Step III : carry 16 load trucks 49 36 massive 25
Step IV : carry 16 load 25 trucks 49 36 massive
StepV : carry 16 load 25 massive trucks 49 36
Step VI : carry 16 load 25 massive 36 trucks 49
Step VI is the last step for the above input.
Now answer the following questions, following the same rules as illustrated above for rearrangement of the input.
Q.41. If the third step of the input is **"is 4 material 36 test 16 packed 64"** which of the following will bethe fifth step?
a) is 4 material 16 packed 64 test 36
b) is 4 material 16 packed 36 test 64
c) is 4 material 16 test 36 packed 64
d) There are only four steps
e) None of these

Q.42. if the input is **"the 36 issue 49 became 9 serious 25"** how many steps will be required tocomplete the rearrangement?
a) Three b) Four c) Five d) Six e) None of these

Q.43. How long excluding the rest period will it take to rearrange the input—**"you 49 visited 81 their16 relative 25'?**
a) 5 hours 45 minutes
b) 5 hours
c) 5 hours 30 minutes
d) 4 hours 45 minutes
e) None of these

Q.44. What will be the input if the fourth step of the arrangement is — **"most 16 people 25 similarly 81 think 36"?**
a) most 25 people 16 similarly 81 think 25
b) most 25 people 16 think 81 similarly 36

For more materials visit www.educationobserver.com/forum

c) most 16 people 25 think 36 similarly 81
d) Cannot be determined
e) None of these

Q.45. What will be the third step of the input —"**ministers 25 solved 36 their 81 problems 64**"?
a) ministers 25 problems 36 solved 81 their 64'
b) ministers 25 problems 36 solved 64 their 81
c) ministers 25 problems 36 their 81solved 64
d) ministers 25 solved 36 problems 81 their 64
e) None of these

In each of the questions below are given three statements followed by three conclusions numbered I, II, and Ill. You have to take the given statement to be true even if they seem to be atvariance from commonly known facts. Read all the conclusions and then decide which of thegiven conclusions logically follow (s) from the given statements disregarding commonly knownfacts

Q.46. Statements : All bananas are apples. Some apples are oranges. All oranges are grapes.
Conclusions : I. Some grapes are bananas. **II.** Some grapes are apples.**III.** Some oranges are bananas.
a) None follows
b) Only I follows
c) Only II follows
d) Only I and II follow
e) Only II and III follow

Q.47. Statements : Some cards are files. Some files are-ink-pots. Some ink-pots are pads.
Conclusions : I. Some ink-pots are cards. **II.** Some cards are pads**III.** Some pads are files
a) None follows
b) Only I follows
c) Only II follows
d) Only III follows
e) All follow

Q.48. Statements : Some keys are locks. All locks are doors. Some doors are windows.
Conclusions : I. All keys are locks. **II.** Some doors are locks**III.** No window is a key
a) Only I follow
b) Only II follows
c) Only either I or III and II follow
d) Only either I or III follows
e) None of these

Q.49. Statements : Some tables are chairs. All chairs are benches. All benches are desks.
Conclusions : I. Some desks are tables. **II.** Some benches are tables.
III. Some desks are chairs
a) Only I follows
b) Only II follows
c) Only III follows
d) Only II and III follow
e) All follow

Q.50. Statements : All rats are cats. No cow is cat. All dogs are cows.
Conclusions : I. No dog is rat **II.** No dog is cat.

For more materials visit www.educationobserver.com/forum

III. No cow is rat.
a) None follows
b) Only III follows
c) Only I and II follow
d) Only II and III follow
e) All follow

Study the following information carefully to answer these questions:
Spectra Ltd. Co. wants to recruit computer operators for its branch offices in various places. Following criteria are laid down for selection -.
(A) Be a graduate with at least 60% marks.
(B) Have passed a PG Degree/Diploma in computer applications with at least 65% marks.
(C) Have cleared the computer skill test with at least 55% marks. ,
(D) Be not less than 24 years and not more than 30 years of age as on 01.09.07
However, if a candidate satisfies all these conditions except———
(i) at (B) above, but has secured at least 70% marks in computer skill test, the case to be referred to the GM-Admn of the company
(ii) at (D) above, but has a working experience of at least two years in Information Technology,the case is to be referred to the GM-Personnel of the company.

In each of the following questions, details of one candidate are given as regards his/her candidature. You have to read the information provided, and decide his/her status based on the conditions given above and the information provided. You are not to suppose anything other than theinformation provided in each of the following questions. All these cases are given to you as on01.09.07.

Give Answer If
a)The candidate is to be selected,
b)The case is to be referred to the GM-Admn.
c)The case is to be referred to the GM- Personnel.
d)The data provided are inadequate to take a decision.
e)The candidate is not to be selected.

Q.51. Mohnish has passed B Sc. (Botany) with 58% marks and has done a PG Diploma in ComputerApplications. His date of birth is 14th August 1984. He has cleared the Computer Skill Test with58% marks.

Q.52. Rajat Batra has passed BCA as well as MCA with 73% marks. He has cleared the ComputerSkill Test with 79% marks. His date of birth is 5th August 1976.

Q.53. Amita Sharma passed BCA examination in 2002 at the age of 22 years with 80% marks. Afterworking for two years she enrolled for post-graduation in Computer Applications. She has secured 55% marks in Computer Skill Test.

Q.54. Devyani Prakash has obtained engineering degree in Computer Science with 66% marks and MCA with 61% marks. She has secured 82% marks in Computer Skill Test. She has completed 26 years of age in May 2007.

Q.55. Vishal Kumar has passed B.A. with 68% marks and PG Diploma in Computer Applications with 70% marks. He has secured 70% marks in Computer Skill Test. His date of birth is 08.02.1982

For more materials visit www.educationobserver.com/forum

Q.56. Amar Tanwar is a science graduate with 61% marks. He has done MCA with 65% marks and 5years of experience in the area of IT. He has secured 60%marks in Computer Skill Test. His dateof birth is 01.01.1977.

Q.57. Monika Sharma has obtained post graduate degree in Computer Applications from a reputedinstitute. She has cleared the Computer Skill Test with 56% marks. She has completed 27years of age in July 2007.

Q.58. Fatima Sheikh has passed B.Sc. (honours) and MCA with 73% and 78% marks respectively. She has cleared the Computer Skill Test with 79% marks. Her date of birth is 16.06.1981.

Q.59. Siji Mathew has done B.Sc. (Physics) and PG diploma in Computer Applications with 69%marks and 56% marks respectively. She has secured 76% in Computer Skill Test. Her date ofbirth is 10.03.1983.

Q.60. Sukumar Rath passed PGDCA examination in 2002 at the age of 28 years with 66%marks .Afterworking for three years in Information Technology he enrolled for PG degree in ComputerApplications last year. He has secured 85% marks in his graduation as well as in Computer Skill Test.

In each question below five figures are given. Four are similar in a certain way and so form a group. Which one of the figures does not belong to that group?

Q.61.

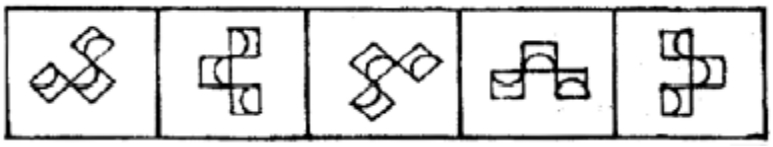

a)b)c)d)e)

Q.62.

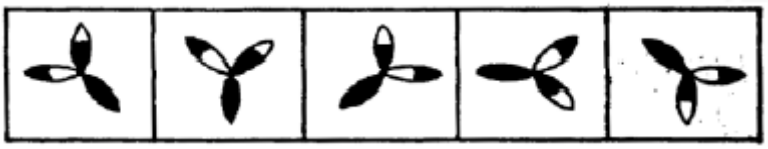

a)b)c)d)e)

Q.63.

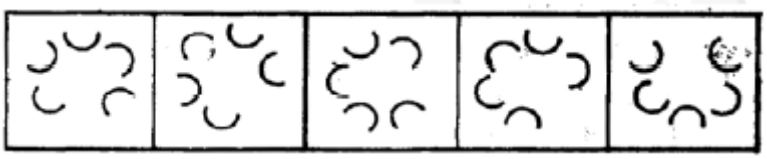

a)b)c)d)e)

Q.64.

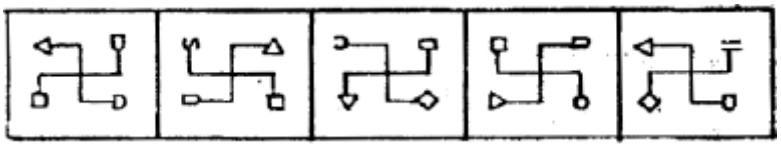

a)b)c)d)e)

Q.65.

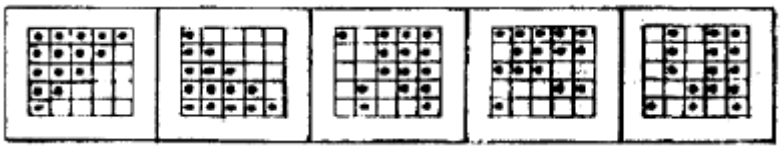

For more materials visit www.educationobserver.com/forum

a)b)c)d)e)

In each of the questions there are two sets of figures. The figures on the left are problem Figures(four figures and one question-marked space) and those on the right are Answer Figures Indicated by numbers 1, 2, 3, 4 and 5. A series is established if one of the five Answer Figures isplaced at the "Question-marked space".

Q.66.

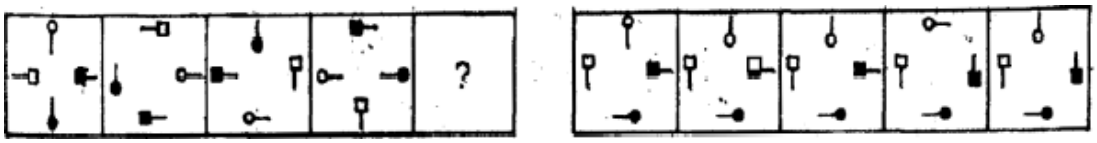

a)b)c)d)e)

Q.67.

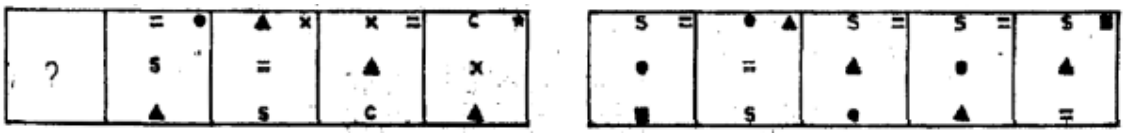

a)b)c)d)e)

Q.68.

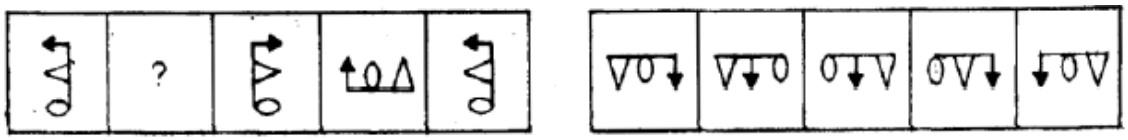

a)b)c)d)e)

Q.69.

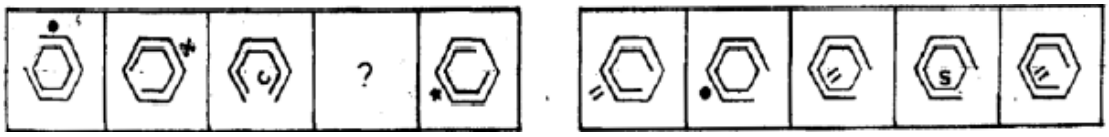

a)b)c)d)e)

Q.70.

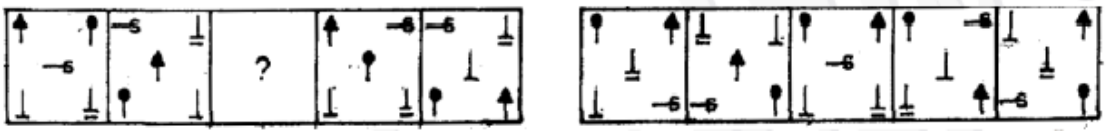

a)b)c)d)e)

Q.71-75. In each of the Questions given below which one of the five answer figure on the right should come afterthe problem figures on the left, if the sequence were continued.

PROBLEM ANSWER

Q.71.

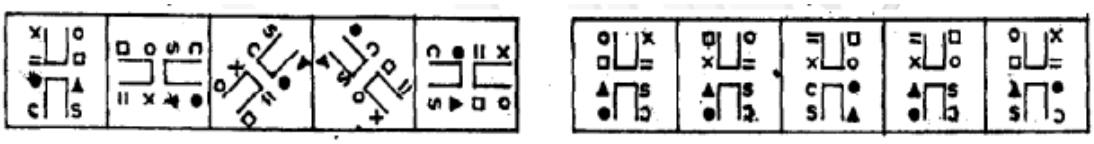

a)b)c)d)e)

Q.72.

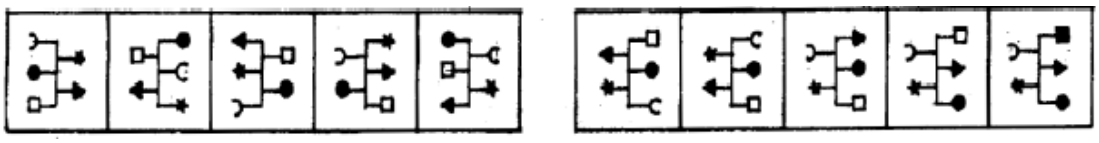

a)b)c)d)e)

Q.73.

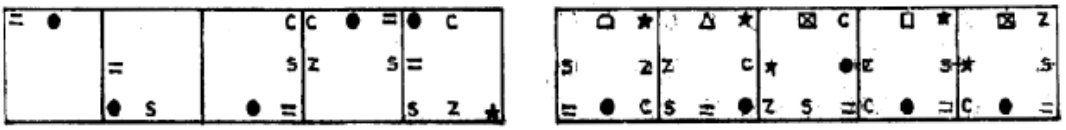

For more materials visit www.educationobserver.com/forum

a)b)c)d)e)

Q.74.

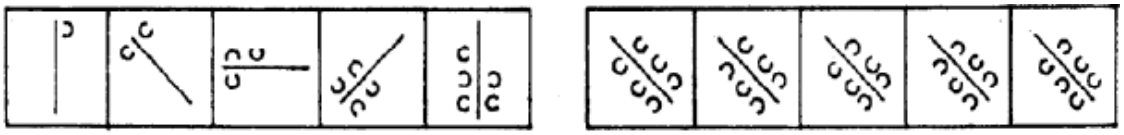

a)b)c)d)e)

Q.75.

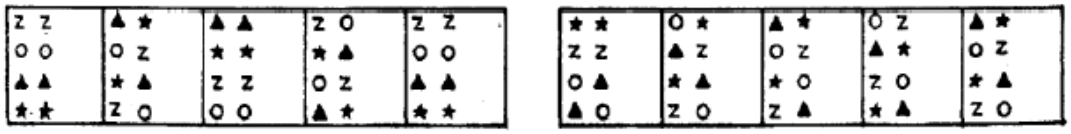

a)b)c)d)e)

TEST - II

QUANTITATIVEAPTITUDE

What should come in place of question mark (?) in the following questions?

Q.76. 38.5 ÷ 5.5 x 12 - 4 =?

a) 84
b) 48
c) 40
d) 75
e) None of these

Q.77. 538 x? = 3497

a) 5.75
b) 3.25
c) 6.50
d) 5.65
e) None of these

Q.78. 3251 + 587 + 369 -? = 3007

a) 1250
b) 1300
c) 1375
d) 1200
e) None of these

Q.79. 5.43 + 4.35 + 0.45 + 45.34 + 534 =?

a) 597.27
b) 589.57
c) 596.87
d) 569.67
e) None of these

For more materials visit www.educationobserver.com/forum

Q.80. $(?)^2 + (79)^2 = (172)^2 - (88)^2 - 8203$
a) 96
b) 89
c) 83
d) 81
e) None of these

Q.81. 416 x? x 8 = 59904
a) 17
b) 12
c) 21
d) 15
e) None of these

Q.82. $[(222)^2 \div 48 \times 16] \div 24 = ?$
a) 654.25
b) 624
c) 684.5
d) 678.75
e) None of these

Q.83. (52% of 3543) - (38%of 2759) =?
a) 653.36
b) 993.24
c) 821.64
d) 793.94
e) None of these

Q.84. - 92 x 42+ 158 =?
a) 3864
b) - 3706
c) - 4022
d) 18400
e) None of these

Q.85. 8.905 + 5.675 - 4.632 + 1.280 =?
a) 11.228
b) 9.428
c) 12.822
d) 10.282
e) None of these

What **approximate** value should come in place of question mark (?) in the following questions? (You are not expected to calculate the exact value.)
Q.86. 5624.863 ÷ 309.721 x 90.628 =?
a) 1426
b) 1558
c) 1646
d) 1748
e) 1812

For more materials visit www.educationobserver.com/forum

Q.87. $(802.86)^2$ =?
a) 645000
b) 644600
c) 645400
d) 645800
e) 646200

Q.88. $(1513)^2$ =? x 3294
a) 688
b) 674
c) 700
d) 695
e) 706

Q.89. (682% of 782) ÷ 856 =?
a) 4.50
b) 10.65
c) 2.55
d) 8.75
e) 6.25

Q.90. (8531+ 6307 + 1093) ÷ (501+ 724 + 396) =?
a) 19
b) 10
c) 16
d) 7
e) 13

What should come in place of question mark (?) in the following number series?
Q.91. 45 43 83 245 975 4869?
a) 29214
b) 24501
c) 19476
d) 29207
e) 30058

Q.92. 289 303 324 352 387 429?
a) 478
b) 508
c) 487
d) 558
e) 473

Q.93. 16 24 36 54 81 121.5?
a) 200
b) 195.75
c) 182.25
d) 150.5
e) 170.25

For more materials visit www.educationobserver.com/forum

Q.94. 31 34 71 216 867 4338?
a) 26028
b) 26031
c) 21690
d) 23150
e) 23432

Q.95. 16 16 40 140 840 7980?
a) 163290
b) 136290
c) 132690
d) 126390
e) 123690

Study the table carefully to answer the questions that follow:-

Total Number of Students Studying in Various Colleges over the Years

YEARS	COLLEGE				
	A	B	C	D	E
2001	860	890	780	900	840
2002	910	980	820	970	880
2003	930	1040	910	908	990
2004	990	1000	980	940	1000
2005	940	940	980	960	1050
2006	980	960	1020	920	1120

Q.96. What is the average number of students studying in the college D over the given years?
a) 928
b) 930
c) 933
d) 941
e) None of these

Q.97. The number of students studying in college C in the year 2004 is approximately what percent ofthe total number of students studying in various Colleges in that year?
a) 20
b) 23
c) 17
d) 25
e) 15

Q.98. What is the respective ratio of number of students studying in College A to the number of studentsstudying in College E in the year 2006?
a) 15: 14
b) 7:8
c) 9 : 3
d) 10:11
e) None of these

Q.99. What is the difference between the average number of students studying in College A over thegiven years and the average number of students studying in College C over the given years?

For more materials visit www.educationobserver.com/forum

a) 23
b) 128
c) 120
d) 32
e) None of these

Q.100. What is the difference between the total number of students studying in College B over the givenyears and the total number of students studying in College D over the given years?
a) 218
b) 35
c) 32
d) 212
e) None of these

Q.101. Which number should replace both the question marks in the following equation?
$\frac{?}{\mathbf{928}} = \frac{\mathbf{58}}{?}$
a) 212
b) 227
c) 232
d) 247
e) None of these

Q.102. In how many ways can 5 colours be selected out of 9?
a) 98
b) 142
c)72
d) 126
e) None of these

Q.103. Ratio of earnings of A and B is 4 : 5 respectively. If the earnings of A increase by 20% and theearnings of B decrease by 20%, the new ratio of their earnings became 6 : 5 respectively. Whatare A's earnings?
a) Rs. 22000
b) Rs 27500
c) Rs.26400
d) Cannot be determined
e) None of these

Q.104. What will be the difference in simple and compound interest@12%per annum on the sum of Rs960/- after 2 years?
a) Rs 13.824
b) Rs 24.04
c) Rs. 20.224
d) Rs.31/-
e) None of these

Q.105. By how much is $\frac{5}{6}$th 186 less than $\frac{3}{4}$ th of 228?
a) 16
b) 24
c) 26

For more materials visit www.educationobserver.com/forum

d) 18
e) None of these

Study the following table carefully to answer the questions that follow:

Percent rise in production of Six companies over the years.

YEARS	COMPANY					
	P	Q	R	S	T	U
2000	25	30	20	45	25	45
2001	20	55	45	50	45	40
2002	35	60	35	35	30	20
2003	40	30	25	30	55	55
2004	30	40	30	25	35	15
2005	45	45	40	20	45	25

Q.106. What is the difference in the percent rise in production of Company U in the year 2003 from theyear 2000?
a) 22
b)12
c) 18
d) 9
e) None of these

Q.107. If the production of Company T in the year 2000 was 3,55,000 units, what was its production in theyear 2002?
a) 6,69,175 units
b) 5,14,251 units
c) 7,21,345 units
d) 4,22,895 units
e) None of these

Q.108. What is the per cent increase in per cent rise of production of Company R in the year 2001 fromthe previous year?
a) 55
b) 115
c) 125
d) 130
e) None of these

Q.109. Which company has the highest average percent rise in production over the years?
a) U
b) T
c) S
d) Q
e) None of these

Q.110. If the production of CompanyS in the year 2002 was 3,57,750 units, what was its production in theyear 2001?
a) 3,40,000 units
b) 2,65,000 units
c) 2,30.000 unit

For more materials visit www.educationobserver.com/forum

d) 2,55,000 units
e) None of these

Study the pie-chart carefully to answer the following questions.
1 - Percentage of students enrolled in different activities in a school N = 3000
2 - Percentage break-up of girls enrolled inactivities out of the total studentsN = 1750

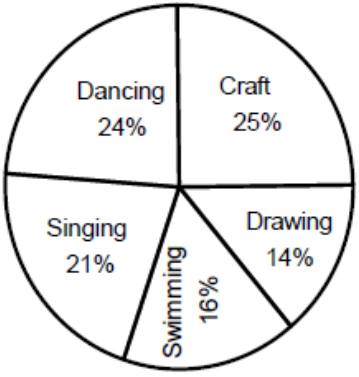

1

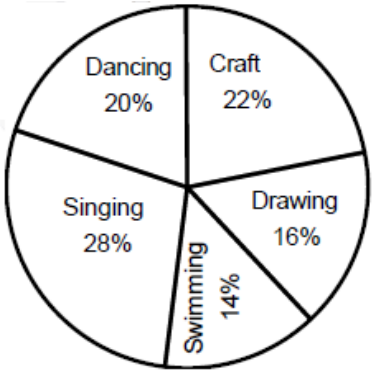

2

Q.111. Number of girls enrolled in Dancing is what per cent of total number of students in the school(rounded off to two digits after decimal)
a) 12.35
b) 14.12
c) 11.67
d) 10.08
e) None of these

Q.112. What is the respective ratio of number of girls enrolled in Swimming to the number of boys enrolledin Swimming?
a) 47 : 49
b) 23:29
c) 29 : 23
d) 49 : 47
e) None of these

Q.113. What is the **approximate** percentage of boys in the school?
a) 34
b) 56
c) 28
d) 50
e) 42

Q.114. Howmany boys are enrolled in Singing and Craft together?
a) 505
b) 610
c) 485
d) 420
e) None of these

Q.115. What is the total number of girls enrolled in Swimming and Drawing together?
a) 480
b) 525
c) 505

For more materials visit www.educationobserver.com/forum

d) 495
e) None of these

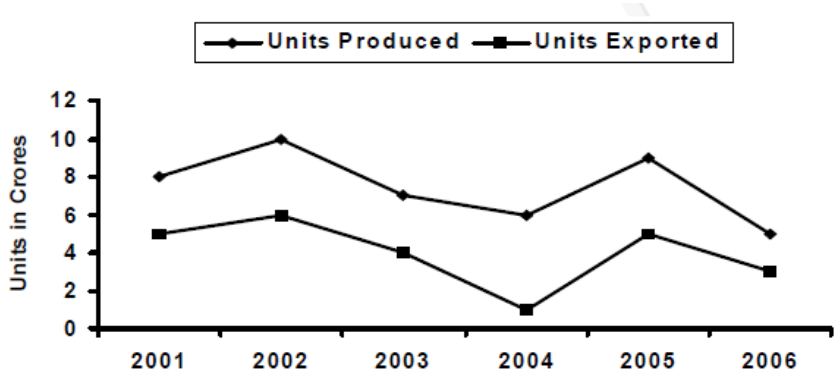

Study the following graph carefully to answer the questions:
Number of units produced (In crores) and exported (in crores) by a Company over the years

Q.116. In which year is the difference between the units produced and exported the maximum?
a) 2002
b) 2003
c) 2004
d) 2005
e) None of these

Q.117. In which year is the percent of units exported to the units produced the maximum?
a) 2003
b) 2004
c) 2005
d) 2006
e) None of these

Q.118. What is the difference between the number of units exported in 2002 and 2005?
a) 100000000
b) 1000000
c) 10000000
d) 100000
e) None of these

Q.119. In which year is the percent of units exported to the units produced the minimum?
a) 2001
b) 2002
c) 2003
d) 2004
e) None of these

Q.120. What is the average number of units exported over the years?
a) 40000000
b) 38333333
c) 36666666
d) 20000000
e) None of these

For more materials visit www.educationobserver.com/forum

Q.121. The profit earned after selling an article for Rs. 536/- is the same as loss incurred after selling thearticle for Rs. 426/-. What is the cost price of the article?
a) Rs.448/-
b) Rs. 470/-
c) Rs.481/-
d) Rs. 500/-
e) None of these

Q.122. The ages of Surabhi and Neerja are in the ratio of 6 : 7 respectively. After 6 years the ratio of theirages will be 15 :17. What is the age of Neerja?
a) 24 years
b) 32 years
c) 26 years
d) 28 years
e) None of these

Q.123. A sum of money is divided amongW, X, Y and Z in the ratio of 3 : 7 : 9 :13 respectively. If the shareofW and Y together is Rs.. 11,172, then what is the difference between the amounts of X and Z?
a) Rs. 7672
b) Rs. 6,834
c) Rs. 5586
d) Cannot be determined
e) None of these

Q.124. In a class of 90 students, amongst 50% of the students each student got number of sweets thatare 20% of the total number of students and the amongst remaining 50% of the students eachstudent got number of sweets that are 10% of the total number of students. How many sweetswere distributed among 90 students?
a) 1620
b) 1215
c) 960
d) Cannot be determined
e) None of these

Q.125. Mrs. Sharma invests 15% of her monthly salary, i.e. Rs. 4,428/- in Mutual Funds. Later sheinvests 18%of her monthly salary on Pension Policies; also she invests another 9%of her salaryon Insurance Policies. What is the total monthly amount invested by Mrs. Sharma?
a) Rs.113356.8
b) Rs. 12,398.4
c) Rs. 56,678.4
d) Cannot be determined
e) None of these

TEST - III
GENERAL AWARNESS
Q.126. Recently the UN has announced a "World Judiciary Day" which will start from 2009.Which of thefollowing date has been announced for it?
a) 20 Feb.
b) 20 March

For more materials visit www.educationobserver.com/forum

c) 20 April
d) 20 May
e) None of these

Q.127. Who will be the new chairman of FICCI from January 2008?
a)M.Damodaran
b) Rajiv Chandrashekharan
c) Kiran Karnik
d) Ratan Tata
e) None of these

Q.128. At which place are the Headquarter of International Monetary Fund (IMF) located?
a)Vienna
b) The Hague
c)Washington
d) Denmark
e) None of these

Q.129. In which of the following cities, 'World Economic Summit' will be held in January 2008?
a) Davos
b)Geneva
c) Berlin
d) London
e) None of these

Q.130. Who has written the book, 'India's Century'?
a) P.Chidambaram
b) Kamalnath
c) Amartya Sen
d) PranavMukherjee
e) None of these

Q.131. At which place was themeeting of 'The Commonwealth Heads of Government (CHOGM)' held?
a) Dhaka
b) Uganda
c) Canberra
d) Suva
e) None of these

Q.132. India and ASEAN agreed to enhance bilateral trade upto howmany billion dollar, in the next threeyears?
a) $ 50 ab
b) $ 60 ab
c) $ 65 ab
d) $ 55 ab
e) None of these

Q.133. Which of the following statements is/are **TRUE** about the Red Ribbon Express?
(A) The Red Ribbon Express carrying themessage of HIV/AIDS awareness has been flagged offin New Delhi on December 1 marking theWorld AIDS Day.

For more materials visit www.educationobserver.com/forum

(B) The special train with seven coaches will stopped at 180 railway stations during its 9000 kmlong journey.
(C) It is launched jointly by National AIDS Control Organization and the Union RailwayMinistry.
(D) It is expected to increase accurate knowledge levels about AIDS.
a) A, B and C
b) B, C and D
c) All are true
d) A, C and D
e) None of these

Q.134. Which of the following bank has started the first biometric ATM in India?
a) Punjab National Bank
b) State Bank of India
c) Bank of Baroda
d) Oriental Bank of Commerce
e) None of these

Q.135. Which of the following statements is/are **TRUE** according to the Organization for Economic Co-operation and Development?
(A) Total Property and Infrastructure exposure is forecast to rise to $ 35 trillion 9% of projectedglobal GDP.
(B) Guangzhou in China will be second most exposed city in terms of assets in 2070.
(C) The report analyzed the vulnerability now and in the future of 130 part cities to a major flood ona scale likely to occur once in 100 years.
a) Only A
b) Only B
c) Only C
d) A and B
e) All of the above

Q.136. According toUN studyon climate change that net investment of $ 200-210 billion bywhich yearwereneeded in cleaner areas, such as renewable energies in a gigantic shift from dirtier fossil fuels?
a) 2015
b) 2020
c) 2030
d) 2040
e) None of these

Q.137. According to a report, at present the contribution of urban sector to India's GDP is about 62-63percent. By which year will it be 75 percent?
a) 2012
b) 2015
c) 2020
d) 2021
e) None of these

Q.138. InwhichcountrywillthenationalBank ofPakistan(NBP)open its firstbranch?
a) India
b)China
c)Bhutan

For more materials visit www.educationobserver.com/forum

d)Bangladesh
e)Noneof these

Q.139. The Hindu Rights Action Force (Hindraf), the Organization of the Hindus was recently in thenews. It belongs to which of the following countries?
a) Malaysia
b) Nepal
c) Myanmar
d) Canada
e) None of these

Q.140. Upto howmany low budget hotels will be set up by the Indian Railways with private participation?
a) 100
b) 170
c) 248
d) 525
e) None of these

Q.141. International Conference on T.B held on?
a)Geneva
b) Vienna
c) Singapore
d) Cape Town
e) None of these

Q.142. Which of the following statements is/are **TRUE** about the report of National Rural HealthMission?
(A) According to it nearly 8% primary health centres do not have a doctor.
(B) According to it about 39%were running without a lab technician and about 17.7%without apharmacist.
(C) The country's 22669 primary health centres were facing acute shortage of trained medicalpersonals.
(D) The condition of 3910 community health centres supposed to provide specialized medicalcare.
a) A, B and C
b) B and D
c) All are true
d) A, C and D
e) None of these

Q.143. According to the current report of Inter Government Panel on Climate change (IPCC), the averagetemperature of our earth is currently 15.80 Celsius what would be its average temperature in theyear 2100?
a) 280 C
b) 250C
c) 210 C
d) 260 C
e) None of these

Q.144. Which of the following statements is/are **TRUE** about the mid-term review of the annual policyannounced by the RBI?

For more materials visit www.educationobserver.com/forum

a) The Reserve Bank of India has hiked the Cash Reserve Ratio (CRR) by 50 bases points to7.5%with effect from November 10.
b) Hike of 50 bases points in CRR will suck out Rs. 16000 cr. from the system.
c) The RBI left the key rates such as repo, reserve repo and bank rate unchanged
d) The Policy said that inflation would be contained close to 5 percent during 2007-08.
e) All are true.

Q.145. Which of the following statements is/are **TRUE** about theMinistry of NewandRenewable Energy?
(A) It has celebrated its Silver Jubilee Year.
(B) Under this ministry about 40 lakh biogas plants are under operation.
(C) The different wind power plants are producing 75000MW wind power under the ministry,which is at fourth position globally.
a) Only A
b) A and B
c) All are true
d) B and C
e) None of these

Q.146. Who has sworn in as the caretaker Prime Minister of Pakistan?
a) Nawaz Sharif
b) SoomroMuhummedmian
c) Benzir Bhutto
d) Chaudhry Shujaat Hussain
e) None of these

Q.147. Which of the following statement is/are **TRUE** about ASEAN declaration on greening the regionby 2020?
a) The main aim of ASEAN declaration is to reduce the emission of greenhouse gases.
b) More than 10 million hectares of trees will be planted by the members of ASEAN.
c) The declaration will also urge themember countries to promote coral reef protection.
d) 1, 2 and 3
e) None of these

Q.148. Which of the following statements is/are **TRUE** about the Prime Minister Manmohan Singh'sRussia visit?
(A) During this visit India and Russia will be ready to launch an ambitious Chandrayaan- 2, ajoint unmanned lunar exploration programme.
(B) Both sides have decided to jointly develop and build multi-role transport aircraft.
(C) They also signed an agreement on drug trafficking and on the rupee-rouble debt.
a) A and B
b) Only B
c) B and C
d) All are true
e) None of these

Q.149. "World Energy Conference" was held in which of the following city?
a)Rome
b) Bali
c) Beijing
d)Mumbai

For more materials visit www.educationobserver.com/forum

e) None of these

Q.150. Which of the following bank has entered into an agreement with UK based legal and GeneralGroup to set up a Life Insurance Venture?
a) Punjab National Bank
b) Bank of Baroda
c)Allahabad Bank
d) SBI
e) None of these

Q.151. About how much railway station has been used as the "Krishi Outlet" according to the RailwayMinistry?
a) 800
b) 1375
c) 7500
d) 10000
e) None of these

Q.152. How much many billion dollars have been attracted as FDI in India in the first half of 2007-08?
a) $ 37 bn.
b) $ 49 bn.
c) $ 56 bn.
d) $ 28 bn.
e) None of these

Q.153. Which of the following statements is/are **TRUE** about the Aravali Super Thermal Power Plant?
(A) It is a joint venture of NTPC, Delhi and Haryana Government.
(B) This is a coal based power plant, which will provide electricity to Delhi and Haryana.
(C) This power plant will have three units of 500 MW each.
(D) It will set up in Jhajjar with the 50:50 share of Delhi and Haryana Government.
a) A and B
b) All are true
c) B,C and D
d) A,C and D
e) None of these

Q.154. Which of the following statements is/are **TRUE** about the Aam Admi Bima Yojana?
(A) This scheme has been launched onGandhi Jayanti for the benefit of rural landless households.
(B) The Centre, State Union Territory Governments present this scheme administered by LIC forrural landless households.
(C) The member should be aged between 18 to 59 years.
(D) The premium under the scheme shall be Rs. 200 out of which 50%shall be subsidized fromthe fund created by the Central Government and the remaining 50%shall be contributed bythe State Government.
(E) It provides a cover of Rs. 30000 to the member for Natural death while Rs. 75000 on deathdue to an accident.
a) A,B and C
b) B,C and D
c) All are true
d) B,D and E

For more materials visit www.educationobserver.com/forum

e) None of these

Q.155. At which place a two day summit of SAARC countries on the support of United Nations Office onDrug and Crime to reduce women and child trafficking held?
a) Hyderabad
b) New Delhi
c) Lucknow
d) Nagpur
e) None of these

Q.156. Which of the following statements is/are **TRUE** about the participatory notes (PNs) by ForeignInstitutional Investors?
(A) SEBI has proposed an immediate ban on issue of PN with underlying derivatives.
(B) It has also proposed a restriction on issue of PN with underlying shares.
(C) FIIs are required to wind up outstanding PNs over 18 months.
a) Only A
b) Only B
c) Only C
d) All are true
e) None of these

Q.157. Which of the following statements is/are **TRUE** about the National Family and Health Survey-3(NFHS-3)?
(A) It has put the HIV prevalence rate in the country at 0.28 percent compared to 0.36 percentclaimed by the National AIDS Control Organization (NACO).
(B) The prevalence rate amongmen is 0.36 percent which is higher than the rate among womeni.e. 0.22 percent.
(C) For bothmen and women the prevalence is highest in the 30-34 age groups and the rate is 40percent higher in cities than in rural areas.
a) Only A
b) A and B
c) All are true
d) A and C
e) None of these

Q.158. Which of the following statements is/are **TRUE** about the recommendation of Deepak ParekhCommittee on Infrastructure Financial estimates?
(A) According to it about Rs. 1900000 crore needed for the infrastructure sector over next fiveyears.
(B) For Power sector Rs. 800000 crore is needed over next 7 years.
(C) For Roads Rs. 200000 crore is needed over next five year.
(D) For telecom sector Rs. 88000 crore is needed.
a) A and B
b) A,C and D
c) All are true
d) B and D
e) None of these

Q.159. What is the National Birth Rate, according to NSSO?
a) 16.25%
b) 31.46%
c) 23.80%

For more materials visit www.educationobserver.com/forum

d) 28.54%
e) None of these

Q.160. By which years have India, Brazil and South Africa committed themselves to increasing tradeamong themselves to $15 bn.?
a) 2010
b) 2009
c) 2012
d) 2015
e) None of these

Q.161. Upto which years will Revenue Deficit is totally phased out, according to Central Government?
a) 2007-08
b) 2009-10
c) 2008-09
d) 2010-11
e) None of these

Q.162. Which of the following leading industrialist families of India got the 'CarnegieMedal of Philanthropy'?
a) Sahara Group
b) Ambani Group
c) Tata Group
d) Bharti Group
e) None of these

Q.163. The International Monetary Fund has warned that the continued expansion of Global Economywill slow down due to the recent-----.
a) Terrorist attacks on different places
b) Increasing level of GlobalWarming
c) Financial Turmoil
d) Indo-US Nuclear Deal
e) None of these

Q.164. Who has been selected for Gandhi Global Non-Violence Award?
a) Desmond Tutu
b) NelsonMandela
c) Bill Clinton
d) Shirin Ebadi
e) None of these

Q.165. GSLV-F04 satellite launch vehicle has successfully put------satellite INSAT-4CR in orbit.
a) Defence
b) Communication
c) Agricultural
d)Weather
e) None of these

Q.166. Howmany Central Public Sector Enterprises have got SCOPEMeritorious Awards for 2005-06?
a) 6

For more materials visit www.educationobserver.com/forum

b) 8
c) 15
d) 12
e) None of these

Q.167. Who said that there is a need of World Space Council?
a) A.P.J.Abdul Kalam
b) Adam Griffith
c) SunitaWilliams
d) George. W.Bush
e) None of these

Q.168. Who got the Basav Award, the highest civilian honour of Karnataka?
a)G.Madhavan Nair
b)Rahul Dravid
c)Manmohan Singh
d) Mahesh Bhupati
e) None of these

Q.169. Which of the following age group people get benefitted under the old age pension scheme whoare under the below poverty level?
a) 50 yrs.
b) 60 yrs.
c) 65 yrs.
d) 55 yrs.
e) None of these

Q.170. Which state government has announced to give 4%reservation in educational institution to sociallyand educationally backward Muslims?
a)West Bengal
b) Andhra Pradesh
c)Maharashtra
d) Kerala
e) None of these

Q.171. Which among the following films has been selected as the official entry of India to OscarAwards?
a) Chak De India
b) Eklavya -The Royal Guard
c) Lage RahoMunnabhai
d) Parzania
e) None of these

Q.172. Upto howmuch percent the Central Government has reduced the foreign direct investment limitin internet services?
a) 24%
b) 54%
c) 74%
d) 85%
e) None of these

For more materials visit www.educationobserver.com/forum

Q.173. The Public Sector Banks has disturbed Agricultural credit of approximately how many crore inthe financial year 2006-07?
a) Rs.104137 cr.
b) Rs.94278 cr.
c) Rs. 142211 cr.
d) Rs.182560 cr.
e) None of these

Q.174. What is the rank of India in Asia Pacific Region according to a report on Merger and Acquisitionin Banking Sector?
a) 1st
b) 2nd
c) 3rd
d) 4th
e) None of these

Q.175. According to Reserve Bank of India howmuch amount has been required the recapitalization ofRegional Rural Banks?
a) Rs. 14000cr
b) Rs. 1800cr
c) Rs. 14500cr
d) Rs. 20000cr
e) None of these

TEST - IV
ENGLISHLANGUAGE
Read the following passage carefully and answer the questions given below it. Certain wordsare printed in **BOLD** to help you to locate them while answering some of the questions.

It is difficult to imagine the **extraordinary** number of controls on Indian industry before1991 Entrepreneurs needed permission to invest and could bepenalized for exceeding production capacity. Even with the given investment capacity they had, entering certain areas wasprohibited as these were reserved for the public sector. If they had to import anything, theyrequired licenses. To get these licenses was tough, they had to persuade a bureaucrat that the item was required but even so permission was unavailable if somebodywas already producing itin India. The impact of the 'reforms was not instantaneously and permanentlywonderful. In India'scase it began to show after about a year and-a-half. After 1993, there came three years of rapidindustrial growth of about 8% or so. But, in the second half of the 90s there was a tapering ofindustrial growth and investment. After 1997 and the East Asian crisis there was global slowdownwhich had an impact on the Indian industry. But, the last few years there has been a tremendous upturn.With the **rise** of investment industrial growth has reached double or close.

However even during the period when industrial growth was not that rapid, there is a lotof evidence that positive results of the reforms were seen. There were companies that didn't lookat all internally but instead performed remarkably in the highly competitive global market. Forinstance, the software sector's performance was outstanding in an almost totally global market.Reliance built a world-class refinery. Tatas developed an indigenously designed car. The success of the software sector has created much higher expectations from and much high confidence in what Indian industry can do. On the Government's side it's a vindication that liberalization of both domestic and external policies, including the increased inflow of Foreign DirectInvestment, has created an environment in which industry can do well, has done well and ispreparing to do even better. What they need is not sops, but good quality infrastructure. For the11th Plan an industrial growth rate of around 12%is **projected**. It will havemethods of developinginfrastructure, which will close the deficit. This can be

For more materials visit www.educationobserver.com/forum

done through increased investment inpublic sector for those infrastructure areas, which cannot **attract** private investment, and throughefforts to improve private participation in different ways of public- private participation.

In the early stages of reforms, the liberalization of trade policies and a shift to a market-determined exchange rate had the effect of removing constraints on agriculture in terms of depressed prices. The removal of protection on industry helped to produce amore level playing field,because the earlier system was extremely unfair to agriculture. The lesson to be learnt from thereforms process is to **persevere** in reforming the strategic parts of the economy, which will lead toeven higher growth rate.India has to do better than its current average growth rate of 8%and ensurethat benefits from this higher growth go beyond industryand urban areas and extend to agriculture.

Q.176. Which of the following was **NOT** a restriction on Indian industry prior to 1991?
(A) A private business needed government sanction to invest in any sector
(B) Industrial growth had to bemaintained at a certain percentage fixed by the government.
(C) It was difficult to obtain licenses.
a) All A, B and C
b) Only B
c) Only C
d) Both A and C
e) None of these

Q.177. How did software companies deal with slow industrial growth in an open Indian economy?
a) They focused on strengthening their position in the domestic market.
b) They campaigned for infrastructure development.
c) They diversified into different sectors.
d) They entered into partnerships with public sector enterprises in reserved sectors.
e) They targeted global markets.

Q.178. Which of the following is **NOT** true in the context of the passage?
(A) India experienced a slowdown in growth during the late 1990s because initially the economicgrowth rate was too rapid.
(B) There were a few stringent regulations on Indian industries which kept economic growthbelow 12%
(C) Companies did not get import licenses for goods if they were being indigenously produced.
a) Only A
b) Both B & C
c) Both A and B
d) All A,B and C
e) None of these

Q.179. Why was investment by private businesses disallowed in certain sectors?
a) To ensure proper development in these sectors
b) To prevent corruption in key sectors like infrastructure
c) To ensure steady not inconsistent growth in key sectors
d) To protect the interests of the public sector in these sectors
e) None of these

Q.180. What was the impact of the flourishing Indian software sector?
a) Other companies were unable to be competitive in the global market
b) It fuelled expectations of a good performance from the Indian economy.

For more materials visit www.educationobserver.com/forum

c) Growth rate rose to 12%.
d) It created cut throat competition among software companies which would hinder the sector inthe long run.
e) None of these

Q.181. Which of the following factors was responsible for the fall In India's growth rate in the late 1990s?
a) The implementation of economic reforms was too rapid.
b) It was expected after achieving & high growth rate of 10%.
c) There was a slowdown in the global economy.
d) There were sanctions against East Asian countries byWTO.
e) The software sector grew but the other sectors were neglected.

Q.182. Which of the following can be said about the reforms of 1991?
a) They benefited Indian industry immediately
b) All Indian companies began to focus on indigenous development instead of looking foropportunities abroad.
c) They were targeted only at the software sector.
d) India was among the worst affected countries by the East Asian economic crisis because ithad opened up its economy
e) They encouraged foreign direct Investment in India.

Q.183. What does the author recommend to ensure that the industrial sector continues to perform better?
a) Subsidies should be provided in infrastructure development
b) Government should keep control of and monitor all infrastructure projects.
c)Wipe out any infrastructure deficit by transferring responsibility of those projects to the privatesector
d) Ensure a combination of public and private sector involvement in developing infrastructure,
e) None of these

Q.184. What is the author's opinion about the government's decision to liberalise the economy in 1991?
a) It was beneficial because it created confidence in the Indian economy.
b) The timing was wrong since the economy experienced a slowdown in growth rate,
c) It led to a focus on software and other sectors were neglected
d) Foreign companies took advantage of the new policies and exploited certain sectors
e) None of these

Q.185. How did the economic reforms affect the agriculture sector?
a) A system of market determined exchange rate was introduced.
b) Constraints in agriculture increased.
c) Prices were depressed because there was a removal of protection of the sector.
d) Agriculture growth rate doubled.
e) The agriculture sector was not a part of the reforms process.

Choose the word which is most nearly the **SAME** in meaning as the word given in bold asused in the passage.
Q.186. extraordinary
a) unusual
b) wonderful

For more materials visit www.educationobserver.com/forum

c) rare
d) beautiful
e) small

Q.187. rise
a) stand
b) increase
c) slope
d) upward
e) progress

Q.188. projected
a) discussed
b) needed
c) estimated
d) achieved
e) thrown

Choose the word which Is most **OPPOSITE** in meaning of the word given in bald as used inthe passage.
Q.189. attract
a) ugly
b) offend
c) push
d) sick
e) repel

Q.190. persevere
a) give up
b) hide
c) chase
d) disturb
e) slope

Read each sentence to find out whether there is any error in it. The error, if any, will be in onepart of the sentence. The number of that part is the answer. If there is no error, the answer is e).
(Ignore errors of punctuation, if any).
Q.191. There is a shortage/ for qualified staff / in many software / companies in India.
a)There is a shortage
b)for qualified staff
c)in many software
d)companies in India
e)No error

Q.192. Mr. Bajaj has resigned / from the post of the Director /which he holds / for over ten years.
a)Mr. Bajaj has resigned
b)from the post of the Director
c)which he holds
d)for over ten years
e)No error

For more materials visit www.educationobserver.com/forum

Q.193. To improve its efficiency / all income tax officers / will be provided with / laptops by next year.
a)To improve its efficiency
b)all income tax officers
c)will be provided with
d)laptops by next year
e)No error
Q.194. He was not a / good manager because / he did not know / what to react in a crisis.
a)He was not a
b)good manager because
c)he did not know
d)what to react in a crisis
e)No error

Q.195. The Reserve Bank of India are / responsible for ensuring / that the banking sector/ functionseffectively.
a)The Reserve Bank of India are
b)responsible for ensuring
c)that the banking sector
d)functionseffectively
e)No error

Q.196. Since most of the / employees were in / favour of the merger / it was a success.
a)Since most of the
b)employees were in
c)favour of the merger
d)it was a success
e)No error

Q.197. According to the survey /more of forty percent / of Indians do not/ have access to banks.
a)According to the survey
b)more of forty percent
c)of Indians do not
d)have access to banks
e)No error

Q.198. Ram will be suspended / because he opened an account / without obtaining none /of thenecessary documents.
a)Ram will be suspended
b)because he opened an account
c)without obtaining none
d)of thenecessary documents
e)No error

Q.199. Mr Patil has approached / the bank for / a loan to finance / his son college education.
a)Mr Patil has approached
b)the bank for
c)a loan to finance
d)his son college education
e)No error

For more materials visit www.educationobserver.com/forum

Q.200. Inspite of living / in Kerala for two years / he yet does / not speak Malayalam.
a)Inspite of living
b)in Kerala for two years
c)he yet does
d)not speak Malayalam
e)No error

In each question below a sentence with four words printed in **bold** type is given. Those arenumbered as a)b)c) and d)One of these four words printed in **bold**may by either wrongly speltor inappropriate in the context of the sentence Find out the word,which is wrongly spelt or inappropriate, if any. The number of that word is your answer. If all the words printed in **bold** are correctlyspell and also appropriate in the context of the sentence,mark e) i.e. 'All Correct' as your answer.

Q.201. In his speech Mr. Leeladhar **revealed** that banks have to **comply** with Basel **norms last** byMarch next year.
a)revealed
b)comply
c)norms
d) last
e)All correct

Q.202. The government is **commited** to providingworld class infrastructure to **sustain extensive growth**of industries.
a)commited
b)sustain
c)extensive
d) growth
e)All correct

Q.203. The **entire process** of **assinging** projects has **undergone** a charge.
a)entire
b)process
c)assinging
d)undergone
e) All correct

Q.204. The **scheme**was **launched** to **allow**a customer to knowthe **states** of his loan application.
a) scheme
b)launched
c)allow
d)states
e)AllCorrect

Q.205. The **objective** of the seminar was to **raise awareness** about the **consequences** of corruption.
a)objective
b)raise
c)awareness
d) consequences
e)All Correct

For more materials visit www.educationobserver.com/forum

Which of the phrases a), b), c) and d) given belowshould replace the phrase given in bold inthe following sentences tomake the sentence grammatically correct? If the sentence is correct asit is and there is no correction required mark e) i e. 'No correction required' as the answer.

Q.206. The appointments to these posts **were temporarily** so we shall have to apply to other companies.
a) is temporary
b) being temporarily
c) will be temporarily
d) are temporary
e) No correction required

Q.207. In our opinion Mr. Dayal's son has **carry forward** the business well in his absence,
a) carried through
b) been carried out
c) carried on
d) seen carrying away
e) No correction required

Q.208. We have r**eliably Inform** that the new branch will not open till next year.
a) reliably to inform
b) reliable information
c) informed reliability
d) to be reliably inform
e) No correction required

Q.209. In anticipation of the transport strike we have decided **for delayed** our vacation
a) to delay
b) on delay
c) in delaying
d) delaying
e) No correction required

Q.210. You cannot dismiss him **unless you had** good reason.
a) until having
b) without
c) except you have
d) if there being
e) No correction required

Arrange the following sin sentences (A), (B), (C), (D), (E) and (F) in the proper sequence toform a paragraph; then answer [he questions given below them

(A) He then hid nearby to watch and see who would remove it.
(B) He saw a purse full of gold lying in the middle of the road. It was the king's reward for theperson who did something about the problem.
(C) The king was tired of his subjects only complaining but doing nothing to solve their problems.
(D) A youth on his way to market saw the stone, put down his produce and rolled the stone to theside of the road.
(E) Many people passed by but dodged their duty of moving the stone instead blaming the kingfor not keeping the highways clear.
(F) One day he placed a heavy stone in the middle of the road.

Q.211. Which of the following is the FIRST sentence after rearrangement?

For more materials visit www.educationobserver.com/forum

a) A
b) B
c) C
d) D
e) F

Q.212. Which of the following is the SECOND sentence after rearrangement?
a) B
b) C
c) D
d) E
e) F

Q.213. Which of the following is the THIRD sentence after rearrangement?
a) A
b) B
c) C
d) D
e) E

Q.214. Which of the following is the FIFTH sentence after rearrangement?
a) B
b) C
c) D
d) E
e) F

Q.215. Which of the following is the SIXTH (LAST) sentence after rearrangement?
a) A
b) B
c) C
d) D
e) E

In the following passage there are blanks each of which has been numbered,these numbers are printed below the passage and against each five words are suggested one of which tits theblank appropriately. Find out the appropriate word in each case.

Our company has set up a foundation which is **(216)** to spreading literacy. To **(217)** this cause thefoundation has a project called 'A Library for Every School' through **(218)** the foundation donatesbooks mainly to government school libraries so that children have easy **(219)** to books on varietyof subjects. In my **(220)** as Chairperson of the foundation I travel **(221)** in rural areas. All thistravelling has **(222)** me to understand what children want to read in different parts of the country.**(223)** my travels I frequently stay in the houses of people I meet as **(224)** there are no hotels insmall towns and villages that I visit. In India a guest is always treated well; an old Sanskrit sayingis 'Atithi Devo Bhava' **(225)** that God comes in the form of a guest.

Q.216.
a) trying
b) catered
c) involved
d) dedicated
e) responsible

For more materials visit www.educationobserver.com/forum

Q.217.
a) aim
b) contribute
c) perform
d) awaken
e) further

Q.218.
a)whom
b) where
c) these
d) those
e) which

Q.219.
a) purchase
b) access
c) contact
d) opportunity
e) admission

Q.220.
a) role
b) knowledge
c) order
d) feeling
e) decision

Q.221.
a) extremely
b) hastily
c) sometime
d) extensively
e) somehow

Q.222.
a) enabled
b) deprived
c)made
d) ensured
e) provided

Q.223.
a) From
b) Through
c) Besides
d) During
e) Since

Q.224.

For more materials visit www.educationobserver.com/forum

a) neither
b) often
c) either
d) while
e) actual

Q.225.
a) fearing
b) imply
c) naturally
d) threatens
e)meaning

ANSWERS

Q.1	D	Q.30	C	Q.59	B	Q.88	D
Q.2	B	Q.31	C	Q.60	C	Q.89	E
Q.3	C	Q.32	B	Q.61	B	Q.90	B
Q.4	E	Q.33	D	Q.62	C	Q.91	D
Q.5	C	Q.34	E	Q.63	D	Q.92	A
Q.6	A	Q.35	A	Q.64	B	Q.93	C
Q.7	B	Q.36	E	Q.65	D	Q.94	B
Q.8	B	Q.37	B	Q.66	D	Q.95	E
Q.9	B	Q.38	A	Q.67	A	Q.96	C
Q.10	D	Q.39	D	Q.68	E	Q.97	A
Q.11	A	Q.40	B	Q.69	D	Q.98	B
Q.12	C	Q.41	B	Q.70	A	Q.99	E
Q.13	B	Q.42	D	Q.71	D	Q.100	D
Q.14	E	Q.43	C	Q.72	A	Q.101	C
Q.15	D	Q.44	D	Q.73	B	Q.102	D
Q.16	D	Q.45	B	Q.74	D	Q.103	D
Q.17	E	Q.46	C	Q.75	E	Q.104	A
Q.18	E	Q.47	A	Q.76	E	Q.105	A
Q.19	D	Q.48	B	Q.77	C	Q.106	E
Q.20	B	Q.49	E	Q.78	D	Q.107	A
Q.21	D	Q.50	E	Q.79	B	Q.108	C
Q.22	B	Q.51	E	Q.80	E	Q.109	D
Q.23	C	Q.52	E	Q.81	E	Q.110	B
Q.24	A	Q.53	E	Q.82	C	Q.111	C
Q.25	E	Q.54	B	Q.83	D	Q.112	D
Q.26	B	Q.55	A	Q.84	B	Q.113	E
Q.27	A	Q.56	C	Q.85	A	Q.114	A
Q.28	C	Q.57	D	Q.86	C	Q.115	B
Q.29	E	Q.58	A	Q.87	B	Q.116	C

For more materials visit www.educationobserver.com/forum

Q.117	E	Q.161	C	Q.205	E
Q.118	C	Q.162	C	Q.206	D
Q.119	D	Q.163	C	Q.207	C
Q.120	A	Q.164	A	Q.208	B
Q.121	C	Q.165	B	Q.209	A
Q.122	D	Q.166	A	Q.210	B
Q.123	C	Q.167	A	Q.211	C
Q.124	B	Q.168	E	Q.212	E
Q.125	B	Q.169	C	Q.213	A
Q.126	A	Q.170	B	Q.214	C
Q.127	B	Q.171	B	Q.215	B
Q.128	C	Q.172	C	Q.216	D
Q.129	A	Q.173	A	Q.217	E
Q.130	B	Q.174	B	Q.218	E
Q.131	B	Q.175	B	Q.219	B
Q.132	A	Q.176	B	Q.220	A
Q.133	C	Q.177	E	Q.221	D
Q.134	A	Q.178	C	Q.222	A
Q.135	E	Q.179	E	Q.223	D
Q.136	C	Q.180	B	Q.224	B
Q.137	D	Q.181	C	Q.225	E
Q.138	A	Q.182	E		
Q.139	A	Q.183	D		
Q.140	A	Q.184	A		
Q.141	B	Q.185	A		
Q.142	C	Q.186	A		
Q.143	C	Q.187	B		
Q.144	E	Q.188	C		
Q.145	C	Q.189	E		
Q.146	B	Q.190	A		
Q.147	D	Q.191	B		
Q.148	D	Q.192	C		
Q.149	A	Q.193	A		
Q.150	B	Q.194	D		
Q.151	C	Q.195	A		
Q.152	B	Q.196	E		
Q.153	B	Q.197	B		
Q.154	C	Q.198	C		
Q.155	C	Q.199	D		
Q.156	C	Q.200	C		
Q.157	B	Q.201	D		
Q.158	C	Q.202	A		
Q.159	C	Q.203	C		
Q.160	A	Q.204	D		

For more materials visit www.educationobserver.com/forum