find more materials at www.educationobserver.com/forum

# CORPORATION BANK PO EXAM

## 16.01.2011

### REASONING & COMPUTER COMPETENCY

**Directions (1-5)**: Study the following information carefully and answer he given questions:

Eight friends P, Q, R, S, T, V, W and Y are sitting around a square table in such a way that four of them sit at four corners of the square while four fit in the middle of each of the four sides. The ones who sit at the four corners face the centre while those who sit in the middle of the sides face outside.

P who faces the centre sits third to the right of V. T, who faces the centre, is not an immediate neighbour of V. Only one person sits between V and, W. S sits second to right of Q. Q faces he centre. R is not an immediate neighbour of P.

**1.** Who sits second to the left of Q ?
(1) V (2) P
(3) T (4) Y
(5) Cannot be determined

**2.** What is the position of T with respect to V ?
(1) Fourth to the left
(2) Second to the left
(3) Third to the left
(4) Third to the right
(5) Second to the right

**3.** Four of the following five are alike in a certain way and so form a group. Which is the one that does not belong to that group ?
(1) R (2) W
(3) V (4) S
(5)Y

**4.** Which of the following will come in place of the question mark based upon the given seating arrangement?
WP TR QW RS ?
(1) YT (2) VY
(3) VQ (4) PY
(5) QV

**5.** Which of the following is true regarding R ?
(1) R is an immediate neighbour of V
(2) R faces the centre
(3) R sits exactly between T and S
(4) Q sits third to left of R
(5) None is true

**Directions (6-10)** : Study the following information to answer the given questions :

In a certain code **'a friend of mine'** is written as '4 9 16' **'mine lots of metal'** is written as ' 3 1 0 9' and **'a piece of metal'** is written as '7 1 6 3'.

**6.** What is the code for 'piece' ?
(1) 3 (2) 6
(3) 1 (4) 7
(5) Cannot be determined

**7.** What does '9' stand for ?
(1) of (2) mine
(3) friend (4) lots
(5) metal

**8.** Which of the following may represent 'a pleasure of mine' ?
(1) 6309 (2) 5216
(3) 9216 (4) 3694
(5) 5041

9. What does '0' stand for ?
(1) mine (2) metal
(3) of (4) lots
(5) a

**10.** '8 7 3' would mean
(1) a metal piece
(2) metal for friend
(3) piece of advise
(4) friend of mine
(5) large metal piece

**Directions (11-16)** : Study the following information to answer the given questions :

Twelve people are sitting in two parallel rows containing six people each, in such a way that there is an equal distance between adjacent persons. In row-1, P, Q, R, S, T and V are seated and all of them are facing south. In row-2, A, B, C, D, E and F are seated and all of them are facing north. Therefore, in the given seating arrangement each member seated in a row faces another member of the other row.

A sits third to right of D. Neither A nor D sits at extreme ends. T faces D. V does not face A and V does not sit at any of the extreme ends. V is not an immediate neighbour of T. B sits at one of the extreme ends. Only two people sit between B and E. E does not face V. Two persons sit between R and Q. R is not an immediate neighbour of T. C does not face V. P is not an immediate neighbour of R.

**11.** Who amongst the following sit at extreme ends of the rows ?
(1) B, E (2) S, T
(3) P, R (4) B, F
(5) None of these

**12.** Who amongst the following faces A ?
(1) R (2) **T**
(3) P (4) Q.
(5) S

**13.** How many persons are seated between T and S ?
(1) One (2) Two
(3) Three (4) Four
(5) None

**14.** P is related to V in the same way as C is related to F. To which of the following is E related to. following the same pattern ?
(1) B (2) D
(3) C (4) A
(5) None of these

**15.** Which of the following is true regarding F?
(1) F sits second to right of C
(2) F is not an immediate neighbour of A
(3) F sits third to left of D
(4) F sits at one of the extreme ends of the line
(5) F faces V

**16.** Who amongst the following sits exactly between P and Q ?
(1) R (2) V
(3) S (4) T
(5) Cannot be determined

**Directions (17-21)**: Each of the questions below consists of a question and two statements numbered I and II given below it. You have to decide whether the data provided in the statements are sufficient to answer the question. Read both the statements and —

find more materials at www.educationobserver.com/forum

**Give answer (1)** if the data in **statement I alone** are sufficient to answer the question, while the data in statement II alone are not sufficient to answer the question.

**Give answer (2)** if the data in statement II alone are sufficient to answer the question, while the data in statement I alone are not sufficient to answer the question.

**Give answer (3)** if the data either in statement I alone or in statement II alone are sufficient to answer the question.

**Give answer (4)** if the data even in both statements I and II together are not sufficient to answer the question.

**Give answer (S)** if the data in both statements I and II together are necessary to answer the question.

**17.** Who amongst L, M, N, O and P is the shortest.
I. O is shorter than P but taller than N.
II. M is not as tall as L.

**18.** Are all the five friends viz. Leena, Arriit, Arun, Ali and Ken who are seated around a circular table facing the centre ?
I. Leena sits second to left of Amit. Amit faces the centre. Arun sits second to right of Leena.
II. Ali sits third to the left of Ken. Ken faces the centre. Amit sits to the immediate left of Ali but Ken is not an immediate neighbour of Amit.

**19.** Is T grandmother of Q ?
I. P is the mother of Q. Q is the son of R. R is the son of T.
II. L is father of N and N is daughter of T.

**20.** Point A is towards which direction from point B ?
I. If a person walks 4m towards the north from point A, and takes two consecutive right turns, each after walking 4 m, he would reach point C, which is 8m away from point B.
II. Point D is 2m towards the east of point A and 4m towards the west of point B.

**21.** How many brothers does Bharat have ?
I. Shiela, the mother of Bharat has only three children.
II. Meena, the grandmother of Bharat has only one granddaughter.

**Directions (22 - 26)** : In each question below is given a statement followed by two assumptions numbered I and II. An assumption is something supposed or taken for granted. You have to consider the statement and the following assumption and decide which of the assumptions is implicit in the statement.

**Give answer (1)** if only assumption I is implicit.

**Give answer (2)** if only assumption II is implicit.

**Give answer (3)** if either assumption I or assumption II is implicit.

**Give answer (4)** if neither assumption I nor assumption II is implicit.

**Give answer (5)** if both assumptions I and II are implicit.

**22.** **Statement**: If parking space is not available in office, park your vehicles in the mall and walk to the office.
**Assumptions**
I. The mall is at a walkable distance from the office.
II. The office does not allow visitors' vehicles in its premises.

**23.** **Statement**: Farmers must immediately switch over to organic fertilizers from chemical fertilizers for better yield.
**Assumptions**
I. All the farmers use only chemical fertilizers.
II. Organic fertilizers are readily available to the farmers.

**24.** **Statement** : An advertisement by bank X 'Our interest rates for education loans are lower than any other bank'.
**Assumptions:**
I. Some other banks also provide education loans.
II. Interest rates charged on education loans are different for different banks.

**25.** **Statement** : For any kind of problem with your mobile phone, contact our help desk immediately.
**Assumptions:**
I. Help desk has a solution to all kinds of problems related to mobile phones or will guide accordingly.
II. Unless the problem is reported immediately, it cannot be solved.

**26.** **Statement** : Use our medicine to fight the problem of obesity.
**Assumptions:**
I. Other slimming medicines available in the market do not reduce weight.
II. Obesity cannot be controlled without medicines.

**Directions (27 - 31)**: Study the following information carefully and answer the given questions :

One of the seven subjects, viz., Maths, Zoology, Botany, Chemistry, Physics, English and Statistics is taught on one day in a week starting from Monday and ending on Sunday. Chemistry is taught on Thursday. En-, glish is taught the day immediately next to the day when Zoology is taught. English is neither taught on Tuesday nor Saturday. Only one lecture is held between Chemistry and Botany. Two lectures are scheduled between Maths and Zoology. Statistics is neither taught on Monday nor Sunday.

**27.** On which of the following days is Physics taught ?
(1) Monday (2) Tuesday
(3) Wednesday (4) Thursday
(5) Friday

**28.** How many subjects are taught between Botany and Zoology ?
(1) None (2) One
(3) Two (4) Three
(5) Four

**29.** Which of the following subjects is taught on Saturday ?
(1) Botany (2) Statistics
(3) Zoology (4) Maths
(5) Physics

**30.** On which of the following days is statistics taught ?
(1) Tuesday (2) Wednesday
(3) Thursday (4) Friday
(5) Cannot be determined

**31.** If Statistics is related to Zoology and Physics is related to Botany in a certain way, then to which of the following would Chemistry be related to, following the same pattern ?
(1) Maths (2) Statistics
(3) Physics (4) English
(5) Cannot be determined

**Directions (32 -34)** : The following questions are based upon the alphabetical series given below :
S L U A Y J V E I O N Q G Z B D R H

**32.** If 'SU' is related to 'HD' and 'UY' is related to 'DZ' in a certain way,

find more materials at www.educationobserver.com/forum

to which of the following is YV related to, following the same pattern ?

(1) ZQ (2) IN
(3) BG (4) QO
(5) DZ

**33.** What will come in place of question (?) mark in the following series ?

LA UJ YI EG ?

(1) ZH (2) IB
(3) NR (4) QR
(5) QH

**34.** If in a certain code 'VERB' is coded as YJBG' and 'QUIZ' is coded as'QSVQ'how will' JOHN'be coded in the same code language?

(1) EQDG (2) AEDI
(3) YIRO (4) VNRQ
(5) EQGD

**Directions (35-36)** : Read the following information carefully and answer the questions which follow :

If 'A x B' means 'A is son of B'.
If'A + B' means 'A is daughter of B'.
If 'A + B' means 'A is wife of B'.
If 'A - B' means 'A is father of B'.

**35.** What will come in the place of the question mark, to establish that Q is mother of N in the expression :

' N + O - P ? Q'

(1) + (2) x
(3) - (4)÷
(5) Either (1) or (2)

**36.** Which of the following relations are true based upon the relations given in the equation :

' S ÷ H T X V - W ÷ Y ?

(1) T is brother of Y
(2) S is daughter-in-law of W
(3) S is daughter-in-law of Y
(4) Y is daughter of V
(5) None is true

**Directions (37 - 40)**: Study the following information to answer the given questions:

In a certain code, **!ze lo ka gi'** is a code for 'must save some money',**'fe ka so ni'** is a code for 'he made good money', **'ni to da so'** is a code for 'he must be good' and **'we so ze da'** is a code for 'be good save grace'.

**37.** Which of the following is the code of'must' ?

(1) so (2) da
(3) lo (4) ni
(5) Cannot be determined

**38.** What does the code 'ze' stand for ?

(1) some (2) must
(3) be (4) grace
(5) save

**39.** Which of the following is the code of'good' ?

(1) so (2) we
(3) ze (4) lo
(5) fe

**40.** 'grace of money', may be coded as

(1) ka da fe (2) we ka so
(3) ja da we (4) ka we yo
(5) ja ka ze

**Directions (41-45)**: Study following information to answer the given questions:

A word and number arrangement machine when given an input line of words rearranges them following a particular rule. The following is an illustration of input and rearrangement.

**Input** : age road own wire tire ink pen uni dice eat
Step I : uni age road own wire tire ink pen eat dice
Step II : uni own age road wire tire ink eat pen dice
Step III : uni own ink age wire tire eat road pen dice
Step IV : uni own ink eat age wire tire road pen dice
And step four is the last step of the rearrangement.

As per the rules followed in the above steps, find out in each of the following questions the appropriate steps for the given input.

Input for the questions

**Input : gem stat ace cast omit fan rate uncut era input**

**41.** Which of the following would be the final arrangement ?

(1) cast gem fan rate stat uncut omit input era ace
(2) uncut omit input era ace cast fan gem rate stat
(3) uncut omit input era ace stat rate gem fan cast
(4) uncut omit input era ace stat fan gem rate cast
(5) None of these

**42.** In Step III, which of the following word would be at 6th position from the left ?

(1) rate (2) ace
(3) stat (4) gem
(5) None of these

**43.** Which step number would be the following output ?

uncut omit gem stat ace rate er; input fan cast

(1) II (2) III
(3) V (4) IV
(5) None of these

**44.** In step IV of the rearrangement if omit is related to **era** and **rati** is related to **fan** in a certain way to which of the following wouli **ace** be related to, following th same pattern ?

(1) rate (2) input
(3) stat (4) gem
(5) None of these

**45.** Which of the following would be Step VII ?

(1) Uncut omit input era ace stat rate gem fan cast
(2) Uncut omit input era ace rate stat fan gem cast
(3) Uncut omit input era ace cast fan gem rate stat
(4) Uncut omit input era stat ace rate gem fan cast
(5) There will be no such step ace the input gets rearranged before step VII

**Directions (46-50)** : In these questions, relationship between different elements is shown in the statements. These statements are followed by two conclusions.

| Mark answer | If |
|---|---|
| (1) | Only conclusion I follows. |
| (2) | Only conclusion II follows. |
| (3) | Either conclusion 1 & II follows. |
| (4) | Neither conclusion nor II follows. |
| (5) | Both conclusions I and II follow. |

**46.** **Statement:**

$P \geq Q = R > S > T$

**Conclusions:**

I. $P \geq T$
II. $T < Q$

**47.** **Statement:**

$L \leq M < N > O \geq P$

**Conclusions:**

I. $O < M$
II. $P \leq N$

**48.** **Statement:**

$A > B, B \geq C = D < E$

**Conclusions:**

I. $C < A$
II. $D \leq B$

find more materials at www.educationobserver.com/forum

**49. Statement :**

H > J = K, K ≥ L, L > T, T < V,

**Conclusions :**

I. K > T

II. L ≤ H

**50. Statement :**

A ≤ B = C, D > C = E

**Conclusions :**

I. E ≥ A

II. A < D

**Directions** (51 - 55): Study the following arrangement carefully and answer the questions given below :

4 2 6 1 3 8 9  5 8 1 6 5 1 5 8 5

3 9 4 9 2 3 2  1 5 7 2 6 2 4 2 7 4

51. If all the even digits are deleted from the above arrangement, which of the following will be seventh from the right end of the arrangement ?
(1) 3 (2) 5
(3) 1 (4) 9
(5) 7

52. How many such 2s are there in the above arrangement each of which is immediately preceded by an odd digit and also immediately followed by an odd digit ?
(1) None (2) One
(3) Two (4) Three
(5) More than three

53. How many such Is are there in the above arrangement, each of which is immediately preceded by a perfect square ?
(1) None (2) One
(3) Two (4) Three
(5) More than three

54. If one is added to each of the even digits and two is added to each of the odd digits given in **BOLD** in the above arrangement, how many digits will appear twice in the new number thus formed ?
(1) None (2) One
(3) Two (4) Three
(5) More than three

55. Which of the following is seventh to the right of the nineteenth digit from the right end of the above arrangement ?
(1) 3 (2) 5
(3) 1 (4) 7
(5) None of these

**Directions** (56 - 57): Study the following information to answer the given questions:

Point P is 9m towards the East of Point Q. Point R is 5 m towards the South of point P. Point S is 3m towards the West of point R. Point T is 5m towards the North of point S. Point V is 7m towards the South of point S.

56. If a person walks in a straight line for 8m towards west from point R, which of the following points would he cross the first ?
(1) V (2) Q
(3) T (4) S
(5) Cannot be determined

57. Which of the following points are in a straight line ?
(1) P, R, V (2) S, T. Q
(3) P, T, V (4) V, T, R
(5) S, V, T

**Directions** (58-60) : Study the following information to answer the given questions:

A building has seven floors numbered one to seven, in such a way that the ground floor is numbered one, the floor above it, number two and so on such that the topmost floor is numbered seven. One out of seven people viz. A, B, C, D, E, F and G lives on each floor. A lives on fourth floor. E lives on the floor immediately below F's floor. F does not live on the second or the seventh floor.

C does not live on an odd numbered floor. B does not live on a floor immediately above or below C's floor. D does not live on the topmost floor. G does not live on any floor below E's floor.

58. Who lives on the topmost floor ?
(1) B
(2) C
(3) E (4) G
(5) Cannot be determined

59. Who lives immediately above D's floor ?
(1) A (2) B
(3) C (4) F
(5) G

60. Four of the following five are alike in a certain way. and so form a group. Which is the one that does not belong to that group ?
(1) F (2) D
(3) B (4) G
(5) C

**Directions** (61 - 75) : In each of the questions given below which one of the five answer figures on the right should come after the problem figures on the left, if the sequence were continued ?

**PROBLEM FIGURES** **ANSWER FIGURES**

61. 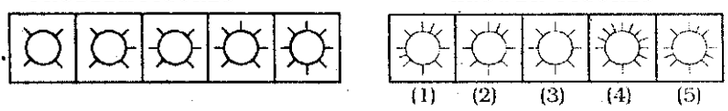
(1) (2) (3) (4) (5)

62. 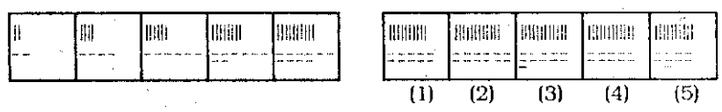
(1) (2) (3) (4) (5)

63. 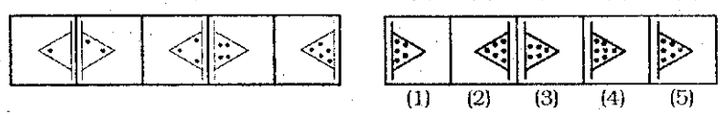
(1) (2) (3) (4) (5)

64. 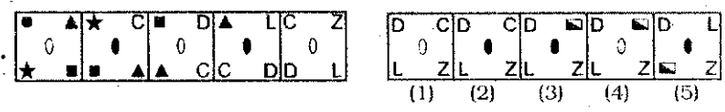
(1) (2) (3) (4) (5)

65. 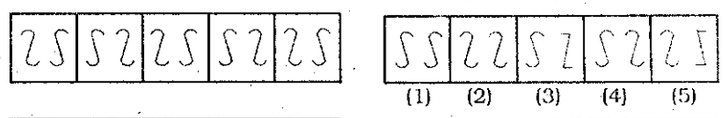
(1) (2) (3) (4) (5)

66. 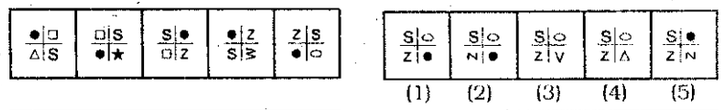
(1) (2) (3) (4) (5)

67. 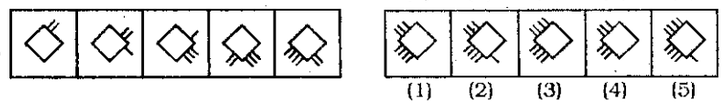
(1) (2) (3) (4) (5)

find more materials at www.educationobserver.com/forum

68. 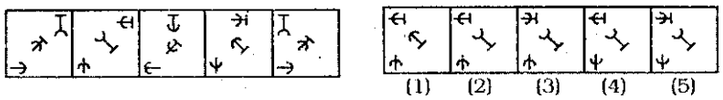


69. 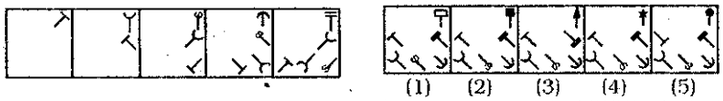


70. 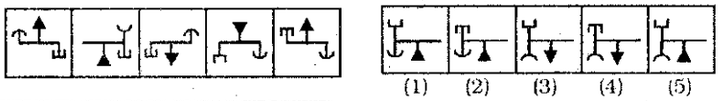


71. 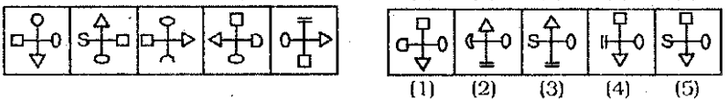


72. 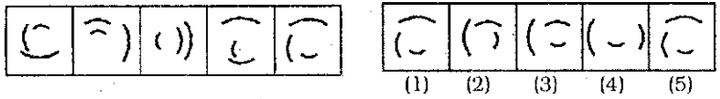


73. 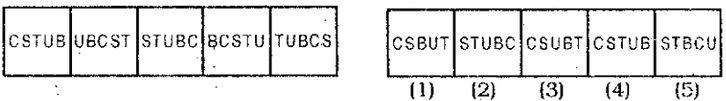


74. 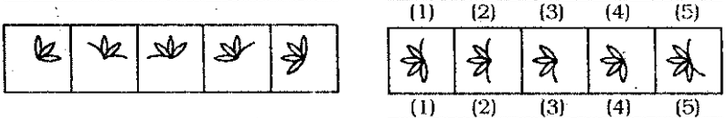


75. 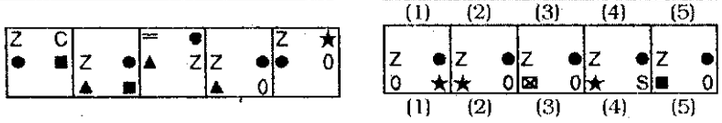


**Directions (76 – 80) :** In each questions below five figures are given. Four are similar in a certain way and so form a group. The question is which one of the figure **does not** belong to that group ?

76. 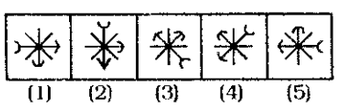


77. 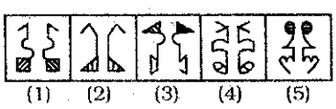


78. 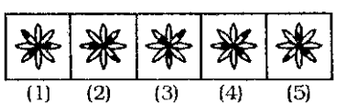


79. 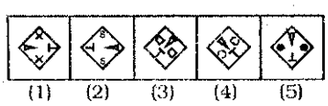


80. 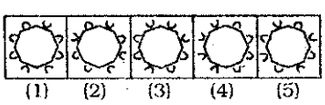


**81.** To navigate to a new Web page for which you know the URL, type that URL in the browser's..... and press Enter.
(1) Address bar (2) Domain bar
(3) Address button
(4) Name button (5) None of these

**82.** The CPU, also called the..... when talking about PCs, does the vast majority of the processing for a computer.
(1) macroprocessor
(2) RAM
(3) Memory System
(4) microprocessor
(5) None of these

**83.** A Computer's type, processor, and operating system define its
(1) brand (2) size
(3) platform (4) speed
(5) None of these

**84.** A kiosk
(1) is data organised and presented in a manner that has additional value beyond the value of the data itself
(2) combines microscopic electronic components on a single integrated circuit that processes bits according to software instructions
(3) is a computer station that provides the public with specific and useful information and service
(4) describes a computer's type processor, and, operating system
(5) None of these

**85.** The part of the CPU that accesses and decodes program instructions, and coordinates the flow of data among various system components is called
(1) ALU (2) control unit
(3) megahertz (4) motherboard
(5) None of these

**86.** Computer programs are written in a high-level programming language; however, the human-readable version of a program is called
(1) cache
(2) instruction set
(3) source code
(4) word size
(5) None of these

**87.** What is the difference between CD-ROM and a CD-RW ?
(1) They are the same-just two different terms used by different manufacturers
(2) ACD-ROM can be written to and a CD-RW cannot
(3) A CD-RW can be written to but a CD-ROM can only be read from
(4) ACD-ROM holds, more information than a CD-RW
(5) None of these

**88.** What is the term for how word will appear on a page ?
(1) text formatting
(2) Character formatting
(3) Point size
(4) Typeface
(5) None of these

**89.** The process of a computer receiving information from a server of the Internet is known as
(1) pulling (2) pushing
(3) downloading (4) transferring
(5) None of these

**90.** When sending an e-mail, the .....line describes the content of the message.
(1) subject (2) to
(3) contents (4) cc
(5) None of these

find more materials at www.educationobserver.com/forum

**91.** All the deleted files go to
(1) Recycle Bin
(2) Task Bar
(3) Tool Bar
(4) My Computer
(5) None of these

**92.** You organise files by storing them in
(1) archives (2) folders
(3) indexes (4) lists
(5) None of these

**93.** A Web site address is a unique name that identifies a specific .....on the Web.
(1) Web browser (2) Web site
(3) PDA (4) link
(5) None of these

**94.** ..... are specially designed computer chips that reside inside other devices, such as your car or your electronic thermostat
(1) Servers
(2) Embedded computers
(3) Robotic computers
(4) Mainframes
(5) None of these

**95.** Which of the following places the common data elements in order from smallest to largest ?
(1) Character, file, record, field, database
(2) Character, record, field, file, database
(3) Character, field, record, file, database
(4) Bit, byte, character, record, field, file, database
(5) None of these

**96.** Which of the following statements is false concerning file names ?
(1) Files may share the same name or the same extension but not both
(2) Every file in the same folder must have a unique name
(3) File extension is another name for file type
(4) The file extension comes before the dot (.) followed by the file name
(5) None of these

**97.** A disk's content that is recorded at the time of manufacture and that cannot be changed or erased by the user is
(1) memory-only (2) write-only
(3) read-only (4) run-only
(5) None of these

**98.** Distributed processing involves
(1) solving computer component problems from a different computer
(2) solving computing problems by breaking them into smaller parts that are separately processed by different computers
(3) allowing users to share files on a network
(4) allowing users to access network resources away from the office
(5) None of these

**99.** The operating system determines the manner in which all of the following occurs except
(1) user creation of a document
(2) user interaction with the processor
(3) printer output
(4) data displayed on the monitor
(5) None of these

**100.** Office LANs that are spread geographically apart on a large scale can be connected using a corporate
(1) CAN (2) LAN
(3) DAN (4) WAN
(5) TAN

## QUANTITATIVE APTITUDE

**Directions (101-105):** What will come in place of the question mark (?) in the following questions ?

**101.** $348 \div 29 \times 15 + 156 = (?)^3 + 120$
(1) 12 (2) 6
(3) 36 (4) 9
(5) None of these

**102.** $(4 \times 4)^3 \div (512 \div 8)^4 \times (32 \times 8)^4 = (2 \times 2)^{? + 4}$
(1) 8 (2) 12
(3) 6 (4) 14
(5) None of these

**103.** $\left(2\sqrt{392} - 21\right) + \left(\sqrt{8} - 7\right)^2 = (?)^2$
(1) 4 (2) −4
(3) 12 (4) 2
(5) 6

**104.** $1\frac{1}{4} + 1\frac{1}{6} - 1\frac{1}{8} = ? + 1\frac{1}{12}$
(1) $\frac{5}{24}$ (2) $\frac{7}{24}$
(3) $\frac{5}{12}$ (4) $\frac{7}{12}$
(5) None of these

**105.** 76% of 1285 = 35% of 1256 + ?
(1) 543 (2) 537
(3) 547 (4) 533
(5) None of these

**Directions (106 - 110) :** What. **approximate** value will come in place of the question mark (?) in the following questions? (You are not expected to calculate the exact value)

**106.** $499.99 + 1999 \div 39.99 \times 50.01 = ?$
(1) 3200 (2) 2700
(3) 3000 (4) 2500
(5) 2400

**107.** $[(7.99)^2 - (13.001)^2 + (4.01)^3]^2 = ?$
(1) −1800 (2) 1450
(3) −1660 (4) 1660
(5) −1450

**108.** $\frac{601}{49} \times \frac{399}{81} \div \frac{29}{201} = ?$
(1) 520 (2) 360
(3) 460 (4) 500
(5) 420

**109.** $441.01 - 232.99 + 1649.99 = ? + 1225.92$
(1) 600 (2) 630
(3) 660 (4) 690
(5) 720

**110.** $(21.5\% \text{ of } 999)^{1/3} + (42\% \text{ of } 601)^{1/2} = ?$
(1) 18 (2) 22
(3) 26 (4) 30
(5) 33

**Directions (111 – 115) :** What will come in place of the question mark (?) in the following number series ?

**111.** 15 21 39 77 143 (?)
(1) 243 (2) 240
(3) 253 (4) 245
(5) None of these

**112.** 33 39 57 87 129 (?)
(1) 183 (2) 177
(3) 189 (4) 199
(5) None of these

**113.** 15 19 83 119 631 (?)
(1) 731 (2) 693
(3) 712 (4) 683
(5) None of these

**114.** 19 26 40 68 124 (?)
(1) 246 (2) 238
(3) 236 (4) 256
(5) None of these

find more materials at www.educationobserver.com/forum

115. 43 69 58 84 73 (?)
(1) 62 (2) 98
(3) 109 (4) 63
(5) None of these

Directions (116 - 120) : In the following questions two equations numbered I and II are given. You have to solve both the equations and

**Give answer if**
(1) $x > y$
(2) $x \geq y$
(3) $x < y$
(4) $x \leq y$
(5) $x = y$ or the relationship cannot be established

**116.** I. $x^2 - 11x + 24 = 0$
II. $2y^2 - 9y + 9 = 0$

**117.** I. $x^3 \times 13 = x^2 \times 247$
II. $y^{1/3} \times 14 = 294 \div y^{2/3}$

**118.** I. $\frac{12 \times 4}{x^{4/7}} - \frac{3 \times 4}{x^{4/7}} = x^{10/7}$
II. $y^3 + 783 = 999$

**119.** I. $\sqrt{500}x + \sqrt{402} = 0$
II. $\sqrt{360}y + (200)^{1/2} = 0$

**120.** I. $(17)^2 + 144 \div 18 = x$
II. $(26)^2 - 18 \times 21 = u$

**121.** The respective ratio between the present ages of Ram and Rakesh is 6 : II, Four years ago the ratio of their ages was 1 : 2 respectively. What will be Rakesh's age after live years ?
(1) 45 years (2) 29 years
(3) 49 years
(4) Cannot be determined
(5) None of these

**122.** The circumference of two circles is 88 metres and 220 metres respectively. What is the difference between the area of the larger circle and the smaller circle ?
(1) 3422 sq. metre
(2) 3242 sq. metre
(3) 3244 sq. metre
(4) 3424 sq. metre
(5) None of these

**123.** One of the angles of a triangle is two-third of sum of adjacent angles of parallelogram. Remaining angles of the triangle are in ratio 5 : 7 respectively. What is the value of second'largest angle of the triangle ?
(1) 25°
(2) 40°
(3) 35°
(4) Cannot be determined
(5) None of these

**124.** Pradeep invested 20% more than Mohit. Mohit invested 10% less than Raghu. If the total sum of their investment is ₹ 17,880, how much amount did Raghu invest ?
(1) ₹ 6,000 (2) ₹ 8,000
(3) ₹ 7,000 (4) ₹ 5,000
(5) None of these

**125.** Average score of Rahul, Manish and Suresh is 63. Rahul's score is 15 less than Ajay and 10 more than Manish. If Ajay scored 30 marks more than the average score of Rahul, Manish and Suresh, what is the sum of Manish's and Suresh's scores ?
(1) 120 (2) 111
(3) 117
(4) Cannot be determined
(5) None of these

**126.** Fifty three per cent of a number is 358 less than the square of 26. What is the value of three-fourth of 23 per cent of that number ?
(1) 101 (2) 109.5
(3) 113 (4) 103.5
(5) None of these

**127.** The average speed of a car is $1\frac{4}{5}$ times the average speed of a bus. A tractor covers 575km in 23 hours. How much distance will the car cover in 4 hours if the speed of the bus is twice the speed of the tractor ?
(1) 340 km (2) 480 km
(3) 360 km (4) 450 km
(5) None of these

**128.** The simple interest accrued on a sum of certain principal is 2,000 in five years at the rate of 4 p.c.p.a. What would be the compound interest accrued on same principal at same rate in two years ?
(1) ₹ 716 (2) ₹ 724
(3) ₹824 (4) ₹ 816
(5) None of these

**129.** Rehaan purchased a bike for ₹ 54,000. He sold it at a loss of 8 per cent. With that money he again purchased another bike and sold it at a profit of 10 per cent. What is his overall loss/profit ?
(1) Loss of ₹ 657
(2) Profit of ₹567
(3) Loss of ₹ 648
(4) Profit of ₹ 648
(5) None of these

**130.** Two men alone or three women alone can complete a piece of work in 4 days. In how many days can 1 woman and one man together complete the same piece of work ?
(1) 6 days (2) $\frac{24}{5}$ days
(3) $\frac{12}{1.75}$ days
(4) Cannot be determined
(5) None of these

**Directions (131 - 135)**: Study the following table carefully to answer the questions that follow:

**Number of employees working in four different companies in five different years**

| Years | Company | | | | | | | |
|---|---|---|---|---|---|---|---|---|
| | A | | B | | C | | D | |
| | Male | **Female** | **Male** | **Female** | **Male** | **Female** | **Male** | **Female** |
| 2004 | 200 | 400 | 250 | 450 | 350 | 600 | 400 | 450 |
| 2005 | 250 | 150 | 400 | 100 | 550 | 350 | 550 | 600 |
| 2006 | 400 | 250 | 850 | 400 | 350 | 500 | 650 | 450 |
| 2007 | 650 | 400 | 500 | 150 | 650 | 500 | 700 | 600 |
| 2008 | 750 | 300 | 600 | 350 | 400 | 300 | 650 | 400 |

**131.** What was the total number of males working in company A in the year 2007, males working in company-B in the year 2005 and females working in company-D in the year 2006 together ?
(1) 1550 (2) 1600
(3) 1450 (4) 1400
(5) None of these

**132.** What was the average number of female employees working in all the companies together in the year 2004 ?
(1) 475
(2) 385
(3) 450
(4) 300
(5) None of these

find more materials at www.educationobserver.com/forum

**133.** Total number of male employees working in company-C over all the years together was **approximately** what percentage of total number of employees working in the year 2007 in all the companies together ?

(1) 41 (2) 46
(3) 51 (4) 55
(5) 59

**134.** If 20 per cent of male and 30 per cent of female employees in company-**B** in the year 2004 were handicapped, then what was the total number of handicapped candidates in that company in that year ?

(1) 185 (2) 170
(3) 190 (4) 195
(5) None of these

**135.** What was the respective ratio between the number of males in company-D in the year 2005, number of females in company-A in the year 2006 and the number of males in company-B in the year 2005 ?

(1) 11 : 5 : 8 (2) 11 : 6 : 8
(3) 12 : 5 : 9 (4) 12 : 5 : 7
(5) 1 1 : 5 : 9

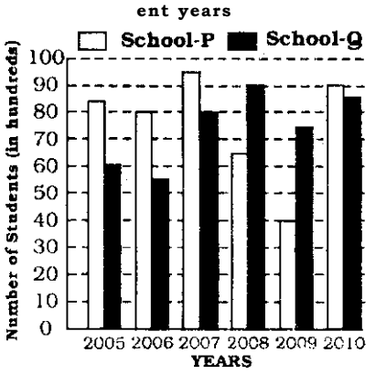

**Directions (136-140)** : Study the following graph carefully to answer the questions that follow :

**Number of students (in hundreds) from two different schools who qualified in an exam in six different years**

**136.** What was the **approximate** per cent increase in the number of students who qualified in the exam from school-Q in the year 2007 as compared to the previous year ?

(1) 30 (2) 36
(3) 45 (4) 49
(5) 26

**137.** What was the respective ratio between the number of students who qualified in the exam from School-P in the year 2005 and the number of students who qualified in the exam from school-Q in the year 2008 ?

(1) 13 : 18 (2) 17 : 18
(3) 17 : 19 (4) 13 : 19
(5) None of these

**138.** What was the difference between the total number of students who qualified in the exam in the year 2005 from both the schools together and the total number of students from school-Q who qualified in exam over all the years together ?

(1) 30000 (2) 30500
(3) 29000 (4) 29500
(5) None of these

**139.** Total number of students who qualified in the exam from school-P over all the years together was **approximately** what percentage of total number of students who qualified in the exam from both the schools together in the years 2006 and 2007 together ?

(1) 143 (2) 159
(3) 155 (4) 165
(5) 147

**140.** If 40 per cent of the total students who qualified in the exam from both the schools together over all the years are females, then what was the total number of males who qualified in the exam over ali the years from both the schools together ?

(1) 51000 (2) 54000
(3) 56000 (4) 52000
(5) None of these

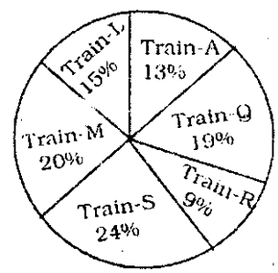

**Directions (141 - 145)** : Study the following Pie-chart carefully to answer these questions.

**Total Number of Passengers** = 8500

**Percentage of Passengers**

**141.** What was the **approximate** average number of passengers in train-S, train M and train-L together ?

(1) 1521
(2) 1641
(3) 1651
(4) 1671
(5) 1691

**142.** If in train-R 34 percent of the passengers are females and 26 percent are children, what is the number of males in that train ?

(1)306 (2)316
(3)308 (4)318
(5) None of these

**143.** Number of passengers in the train-Q is approximately what percentage of the total number of passengers in train-A and train-R?

(1) 90 (2) 70
(3) 75 (4) 80
(5) 86

**144.** Which train has second highest number of passengers ?

(1) A (2) Q
(3) S (4) M
(5) L

**145.** How much more percent (approximately) number of passengers are there in train-M as compared to the number of passengers in train L ?

(1) 29 (2) 49
(3) 43 (4) 33
(5) 39

find more materials at www.educationobserver.com/forum

**Directions (146 -150)**: Study the following table carefully to answer the questions that follow:

**Monthly Rent (in ₹ thousands) at five different places in six different years**

| | Place | | | | |
|---|---|---|---|---|---|
| **Years** | **Churchgate** | **Dadar** | **Kandivali** | **Borivali** | **Virar** |
| 2005 | 5.3 | 3.8 | 1.5 | 2.7 | 1.1 |
| 2006 | 12.5 | 8.3 | 3.4 | 4.8 | 2.1 |
| 2007 | 16.7 | 11.7 | 5.5 | 6.6 | 1.8 |
| 2008 | 20.9 | 13.6 | 9.8 | 12.7 | 3.6 |
| 2009 | 25.8 | 14.5 | 11.5 | 14.1 | 5.5 |
| 2010 | 30.3 | 20.9 | 15.6 | 15.9 | 7.8 |

**146.** In which place the monthly rent did not increase consistently from year 2005 to 2010 ?
(1) Churchgate (2) Dadar
(3) Kandivali (4) Borivali
(5) Virar

**147.** In which year at Churchgate, the monthly rent increased more than 100 percent from the previous year?
(1)2006 (2)2007
(3) 2008 (4) 2009
(5) 2010

**148.** What was the difference between the monthly rent at Dadar in the year 2009 and Borivali in the year 2007 ?
(1) ₹7,6001 (2) ₹ 7 ,9001
(3) ₹ 8,1001 (4) ₹ 8,6001
(5) None of these

**149.** Monthly rent at Kandivali in the year 2008 was **approximately** what percent of the total monthly rent at Virar over all the years together ?
(1) 30 (2) 33
(3) 38 (4) 42
(5) 45

**150.** Which city was most expensive in terms of rent ?
(1) Churchgate (2) Dadar
(3) Kandivali (4) Borivali
(5) Virar

## GENERAL AWARENESS ON SOCIO ECONOMIC DEVELOPMENT

**151.** As per the decision taken by the Government of India now the National Rural Employment Guarantee Act is extended to all the districts of India. This means it will now be applicable to about
(1) 200 districts
(2) 300 districts
(3) 400 districts
(4) 500 districts
(5) 600 districts

**152.** Which of the following is the amount of insurance cover provided to the workers of the unorganised sector under Rashtriya Swasthya Bima Yojana ?
(1) ₹ 10,000 (2) ₹ 20,000
(3) ₹ 30,000 (4) ₹ 40,000
(5) ₹50,000

**153.** Which of the following banks has taken over the Centurion Bank of Punjab ?
(1) ICICI Bank
(2) IDBI Bank
(3) HDFC Bank
(4) AXIS Bank
(5) None of these

**154.** Unique Identification Authority of India will set up data base for
(1) Identity and biometrics details of Indian residents
(2) Identity and biometrics details of Indian citizens
(3) Identity and biometrics details of person's residents in India or visiting India
(4) All the above
(5) None of these

**155.** The biggest Public Sector undertaking in the country is
(1) Iron & steel plants
(2) Roadways
(3) Railways
(4) Airways
(5) None of these

**156.** Which of the following is Horticulture Crop ?
(1) Paddy (2) Wheat
(3) Mango (4) Bajara
(5) None of these

**157.** Which of the following nation is considered the originator of the concept of Micro Finance?
(1) India (2) Bangladesh
(3) South Africa (4) USA
(5) None of these

**158.** Very often we read in news papers about 3G or 3rd Generation technology. This is a set of standards used for which of the following purposes ?
(1) To combat climatic changes
(2) Production of Nuclear Energy
(3) Film Production
(4) Mobile Telecommunications
(5) All of these

**159.** What is the full form of'ULIP, the term which was in the news recently ?
(1) Universal Life & Investment Plan
(2) Unit Loan & Insurance Plan
(3) Universal Loan & Investment Plan
(4) Uniformly Loaded Investment Plan
(5) Unit Linked Insurance Plan

**160.** The main function of I. M. F. is to
(1) Finance investment loans to developing countries
(2) Act as a private sector lending arm of the World Bank
(3) Help to solve balance of payment problems of member countries
(4) Arrange international deposits from banks
(5) None of these

**161.** The difference between visible exports and visible imports is defined as
(1) Balance of trade
(2) Balance of payment
(3) Balanced terms of trade
(4) Gains from trade
(5) All the above

**162.** Invisible Export means export
(1) Services
(2) Prohibited goods

find more materials at www.educationobserver.com/forum

(3) Unrecorded goods
(4) Goods through smuggling
(5) All the above

**163.** Indira Gandhi Canal which is around 450 km long provide Irrigation facility mainly to which of the following states ?
(1) Punjab (2) Haryana
(3) Madhya Pradesh
(4) Gujarat (5) Rajasthan

**164.** The rate of MAT has been increased from the present 15% to 18% with effect from April 2010. What the full form of MAT?
(1) Maximum Alternate tax
(2) Minimum Alternate Tax
(3) Minimum Affordable Tax
(4) Maximum Affordable Tax
(5) None of these

**165.** RBI has asked banks to make a plan to provide banking services to all villages having a population upto 2000. This directive issued by the RBI will fall in which of the following categories?
(1) Plan for Financial Inclusion
(2) Efforts to meet the targets of Priority Sector Lending
(3) Extension of Relief Packages to the Farmers
(4) Plan for opening more rural branches
(5) None of these

**166.** Which of the following is not a part of the scheduled banking structure in 'India ?
(1) Money Lenders
(2) Public Sector Banks
(3) Private Sector Banks
(4) Regional Rural Banks
(5) State Co-operative Banks

**167.** The rate of interest on Savings Bank Account is stipulated by
(1) The concerned bank
(2) RBI
(3) Indian Banks Association
(4) Government of India
(5) Banking Codes and Standards Board of India

**168.** Many times we read a term CBS used in banking operation. What is the full form of the letter 'C in the term 'CBS' ?
(1) Core
(2) Credit
(3) Continuous
(4) Complete
(5) None of these

**169.** In the year 2010, Commonwealth Games were organised in which of the following countries ?
(1) China (2) South Africa
(3) Canada (4) Brazil
(5) India

**170.** Which of the following metals is used for generation of nuclear Energy by most of the Nuclear Power Plants ?
(1) Zinc (2) Platinum
(3) Uranium (4) Nickel
(5) None of these

**171.** Many a time we read a term 'PPP in financial dailies/magazines. What is the full form of the same as used in financial world ?
(1) Public Per Capita Power
(2) Per Capita Potential Purchases
(3) Purchasing Power Parity
(4) Present Purchasing Power
(5) None of these

**172.** The recent press report indicates that one of the Economies of the world took over another Economy in GDP terms to gain number Two ranking at world level. Which one of the following country is that ?
(1) Japan (2) China
(3) Germany (4) Australia
(5) India

**173.** Which of the following villagers received first lot of UID numbers?
(1) Vaijapur in Maharashtra
(2) Bedkihal in Karnataka
(3) Tembhli in Maharashtra
(4) Navagam in Gujarat
(5) None of these

**174.** The highest weight in the revised Whole Sale Price Index, implemented from September 2010 is given to which of the following item?
(1) Fuel
(2) Food items
(3) Manufactured items
(4) Primary Articles
(5) All of these

**175.** Which one of the following Is a driving force influencing the industrial growth of an economy ?
(1) Economic Factors only
(2) Investment only
(3) Innovation/Market Base only
(4) Only (1) &{2)
(5) All(1), (2)&(3)

**176.** What do you understand by Community Development programmes ?
(1) Villages participation in the programme
(2) A movement to promote better living for the whole community
(3) A movement to promote better living for the whole community with the assistance of local Government
(4) A movement designed to promote better living for the whole community with the active participation and on the initiative of the community
(5) None of these

**177.** In which one of the following activities percentage share of cooperative sector is the highest ?
(1) Agricultural Credit disbursement
(2) Sugar production
(3) Wheat procurement
(4) Fertiliser distribution
(5) Handlooms

**178.** What is a Panchayati Raj ?
(1) It is a community development programme
(2) It is a cooperative movement
(3) It is a scheme of self governance
(4) It is an exercise in decentralisation of administrative authority
(5) It is an out dated system, not followed now

**179.** Which one of the following is the updated base for Wholesale Price Index (WPI) ?
(1) 2002 - 2003
(2) 2003 - 2004
(3) 2004 - 2005
(4) 2005 - 2006
(5) 2006 - 2007

**180.** What is a Green Index ?
(1) It measures nation's wealth according to GNP per capita
(2) It measures nation's wealth according to GDP per capita
(3) It measures nations wealth according to provisions of control on Green house gases
(4) It measures nation's wealth in terms of coverage of forest area
(5) None of these

find more materials at www.educationobserver.com/forum

**181.** In which one of the following city, 2012 Olympics are proposed to be held?
(1) Frankfurt (2) London
(3) Tokyo (4) Washington
(5) Dubai

**182.** In which one of the following states, Rosa Power Plant is located ?
(1) U.P. (2) M.P.
(3) Orissa (4) Haryana
(5) Punjab

**183.** Which one of the following is present Savings Bank Interest Rate (in percentage terms) ?
(1) 3.0 (2) 3.5
(3) 4.0 (4) 4.5
(5) 5.0

**184.** For calculation of poverty line in rural area, which one of the following calories consumption per day per person has been stipulated by Planning Commission ?
(1)2000 (2)2100
(3) 2400 (4) 2500
(5) None of these

**185.** Who is Julian Assange ?
(1) Founder, Googles
(2) Founder, Rediffmail
(3) Nominee, Nobel Prize for literature 2010
(4) Founder, Wikileaks
(5) None of these

**186.** For which one of the following States, interloculators' panel has been appointed by the Centre ?
(1) Manipur
(2) Arunachal Pradesh
(3) Assam
(4) Nagaland
(5) Jammu & Kashmir

**187.** Expand the term BCBS.
(1) Bank's Committee on Banking Supervision
(2) Basel Committee on Banking Supervision
(3) Bank's Commission on Banking Supervision
(4) Basel Commission on Banking Supervision
(5) None of these

**188.** By which one of the following years. Government proposes to introduce IFRS norms ?
(1) April 2011 (2) October 2011
(3) April 2012 (4) October 2012
(5) None of these

**189.** As per World Development Report 2009, if the poverty is measured by the international poverty line standard of below a dollar a day, **approximately** what percent of people will be living in India below poverty line ?
(1) 25.0 (2) 27.5
(3) 34.5 (4) 58.5
(5) 10.5

**190.** Who is Kaushik Basu ?
(1) Dy. Governor, RBI
(2) Member Planning Commission
(3) Chairman, Prime Ministers' Economic Advisory Council
(4) Chief Economic Advisor
(5) Secretary General FICCI

**191.** In a Poverty Pyramid index, which one of the following segments of population face highest poverty risk ?
(1) Formal wage employment
(2) Informal Self Employment : Employers
(3) Regular Informal Wage employment
(4) Informal self Employment : own account
(5) Casual Informal Wage Employment and domestic work

**192.** Which one of the following is a Self Employment Programme for Educated Unemployed Youth ?
(1) Prime Minister's Rozgar Yojana
(2) Swaran Jayanti Sahakari Rozgar Yojana
(3) National Social Assistance Programme
(4) Swaran Jayanti Gram Swarozgar Yojana
(5) None of these

**193.** In which one of the following States, Sariska Tiger Reserve is located ?
(1) M. P. (2) Gujarat
(3) Rajasthan (4) West Bengal
(5) Orissa

**194.** Who is Mohammed Yunus ?
(1) Finance Minister, Bangladesh
(2) Founder, Grameena Bank
(3) Nobel Laureate for peace
(4) Foreign Minister, Pakistan
(5) Founder Micro Finance Institutions in India

**195.** Which one of the following is the primary source of energy in India?
(1) Hydel Power
(2) Natural Gas
(3) Coal
(4) Naptha
(5) Non-conventional energy

**196.** At which one of the following rate, the Central Bank lends to banks against government securities ?
(1) RepoRate
(2) Reverse Repo Rate
(3) Bank Rate
(4) SLR
(5) CRR

**197.** Which one of the following is not a member of BASIC ?
(1) India (2) China
(3) South Africa
(4) Brazil
(5) Indonesia

**198.** Which one of the following Corporate Groups has argued in Supreme Court that leaks of Radia Tapes has affected its reputation?
(1) RIL (2) Jindal Steels
(3) Bajaj Group (4) Adani Group
(5) Tata Group

**199.** Yuan currency belongs to which one of the following countries ?
(1) Japan (2) Thailand
(3) South Korea
(4) China (5) Vietnam

**200.** Aung San Sau Kyi, Nobel Peace Prize Winner belongs to which one of the following countries ?
(1) China (2) North Korea
(3) South Korea
(4) Japan (5) Myanmar

## ENGLISH LANGUAGE

**Directions (201 - 205)** : Rearrange the following five sentences (A), (B), (C), (D) and (E) in the proper sequence to form a meaningful paragraph; then answer the questions given below them.

(A) "What a waste of my tax money", I thought, walking past the people having free Californian Chardonnay.
(B) "Speak to her", he said, "She's into books".
(C) The friend who had brought me there noticed my noticing her.
(D) In late 2003, I was still paying taxes in America, so it horrified me that the US Consulate was hosting a "Gallo drinking appreciation event".
(E) Behind them, a pianist was playing old film tunes, and a slim short woman was dancing around him.

**201.** Which of the following would be the **FOURTH** sentence ?

find more materials at www.educationobserver.com/forum

(1) A (2) B
(3) C **(4)** D
(5) E

**202.** Which of the following would be the **FIRST** sentence ?
(1) A (2) B
(3) C **(4)** D
(5) E

**203.** Which of the following would be the **FIFTH (LAST)** sentence ?
(1) A (2) B
(3) C (4) D
(5) E

**204.** Which of the following would be the **SECOND** sentence ?
(1) A (2) B
(3) C (4) D
(5) E

**205.** Which of the following would be the **THIRD** sentence ?
(1) A (2) B
(3) C **(4)** D
(5) E

**Directions (206 - 215)**: In the following passage there are blanks, each of which has been numbered. These numbers are printed below the passage and against each, five words are suggested, one of which fits the blank appropriately. Find out the appropriate word in each case.

The Right of Children to Free and Compulsory Education (RTE) Act, 2009, which came **(206)** effect in April this year, is meant to transform the education sector and take India closer to the goal of universal schooling. But with admissions to the new academic session just **(207)** the corner, it is fast becoming clear that **(208)** well-intentioned ideas into **(209)** will take some doing. For a start, the guidelines for admissions under the RTE prohibit schools from conducting any sort of student profiling. The stress on a random yet justifiable admission process means that schools will have to resort to something as quirky as a lottery system. However, leaving admission to a good school to pure **(210)** will only incentivise manipulations, defeating the very essence of RTE.

The main problem facing the education sector is that of a resource crunch. The provisions for ensuring universal access to education are all very well, **(211)** we have the infrastructure in place first. Brick and mortar schools need to precede open admission and not the **(212)** way around. In that sense, legislators' assessment of ground realities is **(2131** target when they endorse the closure of tens of thousands of low-cost private schools for not meeting the minimum standards of land plot, building specifications and playground area as laid out in the RTE Act. Instead of bearing down **(214)** on private schools for failing to conform to abstract bureaucratic criteria, efforts to bring about universal education should focus on upgrading and expanding the existing government school infrastructure to accommodate all. Only then can we ensure the much-needed supply-demand **(215)** in the education sector.

**206.** (1) with (2) for
(3) on (4) into
(5) in

**207.** (1) around (2) near
(3) into (4) about
(5) reaching

**208.** (1) forming (2) translating
(3) having (4) taking
(5) framing

**209.** (1) affect (2) ideas
(3) practice (4) concept
(5) procedure

**210.** (1) benefit (2) merit
(3) chance (4) basis
(5) method

**211.** (1) Unless (2) until
(3) executed (4) provided
(5) exercised

**212.** (1) other (2) any
(3) two (4) differ
(5) after

**213.** (1) on (2) of
(3) often (4) taken
(5) off

**214.** (1) soft (2) more
(3) less (4) only
(5) hard

**215.** (1) need (2) equilibrium
(3) expectation (4) attempt
(5) aspects

**Direction (216 - 225)** : Read each sentence to find out whether there is any grammatical error or idiomatic error in it. The error, if any, will be in one part of the sentence. The number of that part is the answer. If there is no error, the answer is (5). (Ignore errors of punctuation, if any).

**216.** The President has denied (1)/ that the economy Is in recession (2)/ or was go into one (3)/ despite a spate of downcast reports. (4)/ No error (5).

**217.** The angry at being (1)/ left out of the bonanza (2)/ is palpable among (3)/ employees of the organisation. (4)/ No error (5).

**218.** His comments came after (1)/ the research group said that its (2)/ consumer confidence index were (3)/ slumped to its lowest level. (4)/ No error (5).

**219.** If all goes well, (1)/ the examination scheduled for next month (2)/ is all set to be completely free (3)/ from annoying power cuts and disruptions. (4)/ No error (5).

**220.** There arejust too few trains (1)/ for the ever-grow (2)/ number of passengers (3)/ in the city. (4)/ No error (5).

**221.** The buzz at the party was (1)/ that a famous (2)/ filmstar and politician, (3)/ would probable drop bv for a while. (4)/ No error (5).

**222.** The Opposition disrupted proceedings (1)/ in both Houses of Parliament (2)/ for the second consecutive day (3)/ above the plight of farmers in the country. (4)/ No error (5).

**223.** In response to the growing crisis, (1)/ the agency is urgently asking for (2)/ more contributions, to make up for (3)/ its sharp decline in purchasing power. (4)/ No error (5).

**224.** The tennis player easy through (1)/ the opening set before her opponent, (2)/ rallied to take the final two sets (3)/ for the biggest victory of her young career. (4)/ No error (5).

**225.** Aggression in some teenage boys (1) / may be linkage to overly (2) / large glands in their brains, (3)/ a new study has found. (4)/ No error (5).

**Directions (226 - 240)** : Read the following passage carefully and answer the questions given below it. Certain words/phrases have been printed in **bold** to help you locate them while answering some of the questions.

A new analysis has determined that the threat of global warming can still be greatly **diminished** if nations cut emissions of heat-trapping greenhouse gases by 70% this century. The analysis was done by scientists at the National Center for Atmospheric Re-

find more materials at www.educationobserver.com/forum

search (NCAR). While global temperatures would rise, the most dangerous potential aspects of climate change, including **massive** losses of Arctic sea ice and permafrost and **significant** sea-level rise, could be partially avoided.

"This research indicates that we can no longer avoid significant warming during this century," said NCAR scientist Warren Washington, the study paper's lead author. "But, if the world were to implement this level of emission cuts, we could stabilize the threat of climate change", he added.

Average global temperatures have warmed by close to 1 degree Celsius since the pre-industrial era. Much of the warming is due to human-produced emissions of greenhouse gases, **predominantly** carbon dioxide. This heat-trapping gas has increased from a pre-industrial level of about 284 parts per million (ppm) in the atmosphere to more than 380 ppm today. With research showing that additional warming of about 1 degree C may be the threshold for dangerous-climate change, the European Union has called for **dramatic** cuts in emissions of carbon dioxide and other greenhouse gases.

To examine the impact of such cuts on the world's climate, Washington and his colleagues ran a series of, global studies with the NCAR-based Community Climate System Model (CCSM), They assumed that carbon dioxide levels could be held to 450 ppm at the end of this century. In contrast, emissions are now on track to reach about 750 ppm by 2100 if unchecked. The team's results showed that if carbon dioxide were held to 450 ppm, global temperatures would increase by 0.6 degrees Celsius above current readings by the end of the century. In contrast, the study showed that temperatures would rise by almost four times that amount to 2.2 degrees Celsius above current readings, if emissions were allowed to continue on their present course. Holding carbon dioxide levels to 450 ppm would have other impacts, according to the climate modeling study.

Sea-level rise due to thermal expansion as water temperatures warmed would be 14 centimetres (about 5.5 inches) instead of 22 centimetres (8.7 inches). Also, Arctic ice in the summertime would **shrink** by about a quarter in volume and stabilize by 2100, as **opposed** to shrinking at least three-quarters and continuing to melt, and Arctic warming would be reduced by almost half.

**226.** Why has the European Union called for dramatic cuts in carbon dioxide and greenhouse gas emissions ?
(1) As global warming is not an issue of concern
(2) As the temperatures may rise almost by an additional one degree and this may lead to severe climate change.
(3) As the NCAR has forced the European Union to announce the cuts.
(4) As all the nations have decided to cut emissions of carbon dioxide.
(5) None of these

**227.** What would **NOT** be one of the impacts of cutting greenhouse gas emissions ?
(1) Temperatures will stop soaring
(2) Ice in the Arctic sea would melt at a slower pace
(3) The rise in sea level would be lesser
(4) All of the above would be the impact
(5) None of these

**228.** What would be the impact of unchecked greenhouse gas and carbon dioxide emissions ?
(1) The temperature would rise from the current temperature by 2.2 degrees Celsius
(2) The sea-level would rise by about 5.5 inches
(3) The arctic ice would stabilize by 2100
(4) The arctic ice would reduce by one-fourth
(5) None of these

**229.** What can be the most appropriate title of the above passage ?
(1) A study of the rise in water level
(2) A study of rise in temperatures
(3) A study of the effects of greenhouse gas emissions
(4) A study of the Arctic region
(5) A study of change in seasons

**230.** Which of the following statements is true in context of the passage?
(1) At present the carbon dioxide emission is about 284 ppm.
(2) The carbon dioxide emissions will be about 450 ppm at the end of this century if unchecked.
(3) The carbon dioxide emission was about 380 ppm during the pre-industrial era.
(4) The carbon dioxide emissions will be about 750 ppm at the end of this century if unchecked.
(5) None of these

**231.** What does the scientist Warren Washington mean when he says "we could stabilize the threat of climate change" ?
(1) Climate change can be stopped completely.
(2) Climate change can be regularized.
(3) Climate change and its effects can be studied extensively.
(4) The ill-effects of the change in climate can be minimized.
(5) None of these

**232.** Why did Washington and his colleagues conduct a series of studies ?
(1) Because they realized that the temperature increase was almost about 1 degree
(2) So that they could stabilize the climate change
(3) So that they could help the European Union in cutting the carbon dioxide emissions
(4) Because they found out that the greenhouse gas emissions could be cut by 70%
(5) To examine the impacts of emission cuts on climate

**233.** What would be the impact of holding the carbon dioxide level at 450 ppm at the end of this century ?
(A) Global temperatures would increase by 0.6 degrees Celcius.
(B) Arctic warming would be reduced by half.
(C) Thermal expansion will stop completely.
(1) Only (A)
(2) Only (A) and (B)
(3) Only (B) and (C)
(4) All the three (A), (B) and (C)
(5) None of these

**Directions (234 - 237)**: Choose the word which is **most similar** in meaning to the word printed in **bold** as used in the passage.

find more materials at www.educationobserver.com/forum

**234. DRAMATIC**
(1) unprecedented
(2) thrilling (3) spectacular
(4) effective (5) feeble

**235. SHRINK**
(1) contract (2) physician
(3) wither (4) shrivel
(5) reduce

**236. PREDOMINANTLY**
(1) clearly (2) aggressively
(3) mainly (4) firstly
(5) faintly

**287. MASSIVE**
(1) tall (2) tough
(3) total (4) little
(5) severe

**Directions (238-240)**: Choose the word which is **most opposite** in meaning to the word printed in **bold** as used in the passage.

**238. SIGNIFICANT**
(1) substantial
(2) miniscule
(3) incoherent
(4) unimportant
(5) irrelevant

**239. OPPOSED**
(1) resistant (2) against
(3) favouring (4) similar
(5) agree

**240. DIMINISHED**
(1) created (2) rose
(3) increased (4) lessen
(5) finished

**Directions (241 - 245)** : Which of the phrases (1), (2), (3) and (4) given below each sentence should replace the phrase printed in **bold** in the sentence to make it grammatically correct? If the sentence is correct as it is given and no correction is required, mark (5) as the answer.

**241.** Although scared of heights, she **gather all her courage** and stood atop the 24-storey building to participate in the activities.
(1) gathered all her courage
(2) gathered all courageous
(3) gather all courageous
(4) is gathered all courage
(5) No correction required

**242.** Naturally, with everything **gone so well** for them, it was time for celebration.
(1) go so well
(2) going so well
(3) gone as well
(4) going as well
(5) No correction required

**243.** The ban was imposed by the state's commercial taxes department last Friday after protests by a certain community, which **had threat to burn** cinema halls screening the controversial movie
(1) had threats of burning
(2) had threated to burn
(3) had threatened to burn
(4) had threatened to burning
(5) No correction required

**244.** Rakesh, an avid football player who captained his team in school and college, **will inaugurate** the match tomorrow in Pune.
(1) will be inaugurate
(2) is inauguration
(3) will inaugurating
**(4)** is inaugurate
(5) No correction required

**245.** At a musical night organised for them, the artistic side of the doctors **came as forward,** as they sang beautifully and made the evening truly memorable.
(1) come forward
(2) come to the fore
(3) came to the forth
**(4)** came to the fore
(5) No correction required

**Directions (246-250)** : Each question below has two blanks, each blank indicating that something has been omitted. Choose the set of words for each blank which best fits the meaning of the sentence as a whole.

**246.** Behaving in a_____and serious way, even in a_____situation, makes people respect you.
(1) calm, difficult
(2) steady, angry
(3) flamboyant, tricky
**(4)** cool, astounding
(5) silly, sound

**247.** Along with a sharp rise in_____, a recession would eventually result in more men, women and children living in_____.
(1) crime, apathy
(2) fatalities, poor
(3) deaths, slums
**(4)** unemployment, poverty
(5) migrations, streets

**248.** The government has_____to provide financial aid to the ones _____by severe floods in the city.
(1) desired, troubled
(2) promised, havoc
(3) failed, affected
(4) wanted, struck
(5) decided, ill

**249.** An airplane with_____passengers on board made an unscheduled_____as the airport to which it was heading was covered with thick log.
(1) irritable, slip
(2) faulty, stop
(3) variety, halt
(4) tons, wait
(5) numerous, landing

**250.** Deemed universities_____huge fees, but have not been successful in providing_____education to our students.
(1) collect, maintaining
(2) pay, better
(3) ask, good
(4) charge, quality
(5) demand, quantitative