SUMMATIVE ASSESSMENT TERM I 2025 – 2026

MODEL QUESTION PAPER

MATHEMATICS

CLASS : I **TIME : One Day**

- **Name of Student**.....
- **Name of School**.....
- **Division**.....
- **Teacher Signature**.....
- **Parent Signature** .....

No.	Activity	Grade
1	Let's Draw and Count	
2	To the Garden	
3	Let's play with Balls	
4	Let's draw flowers.	
5	Let's find the way	
TOTAL		

Instructions

- Answer All Activities

Onam

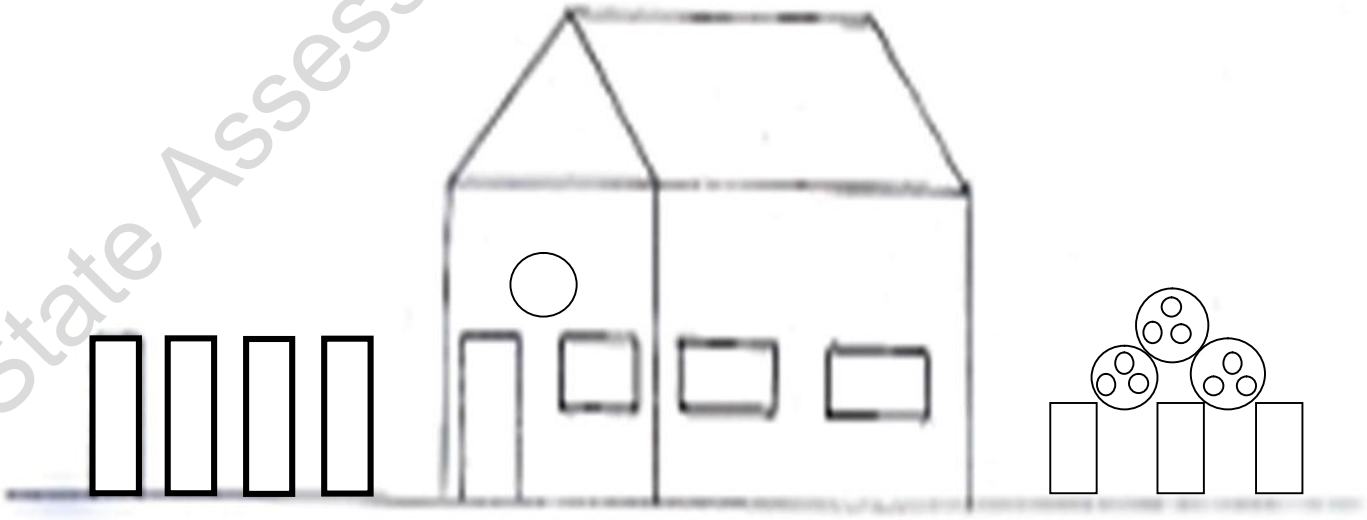

Kunjunni and Kunjatta painted the Play house.
Give colour to the play house.

© State Assessment cell - SCERT Kerala

Activity 1

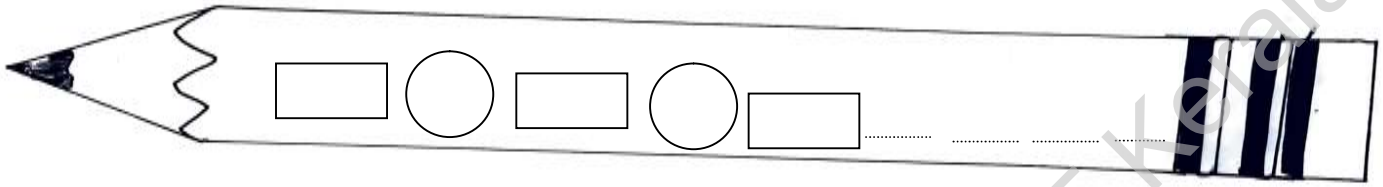

- Let's Draw and Count

Kunjatta draw the figure of a pencil and shapes on it. She gave colour to the shapes.

a) Draw the shapes on the pencil and colour it.

b) What is the total number of the shape ☐ in this picture?

Activity 2

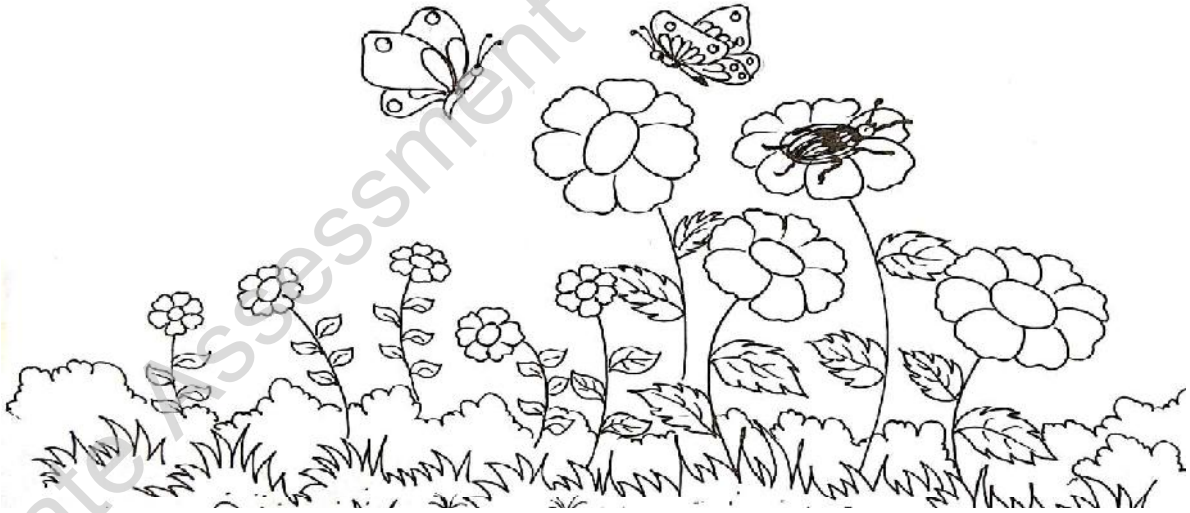

-To the Garden

Kunjatta and her friends decided to make a pookalam. They went to the garden. Big and small flowers. Butterfly and beetle came to suck honey from the flowers.

Give yellow colour to the big flowers and Red to the small flowers.

a) Number of big flowers : ☐

b) Number of small flowers : ☐

© State Assessment cell SCERT Kerala

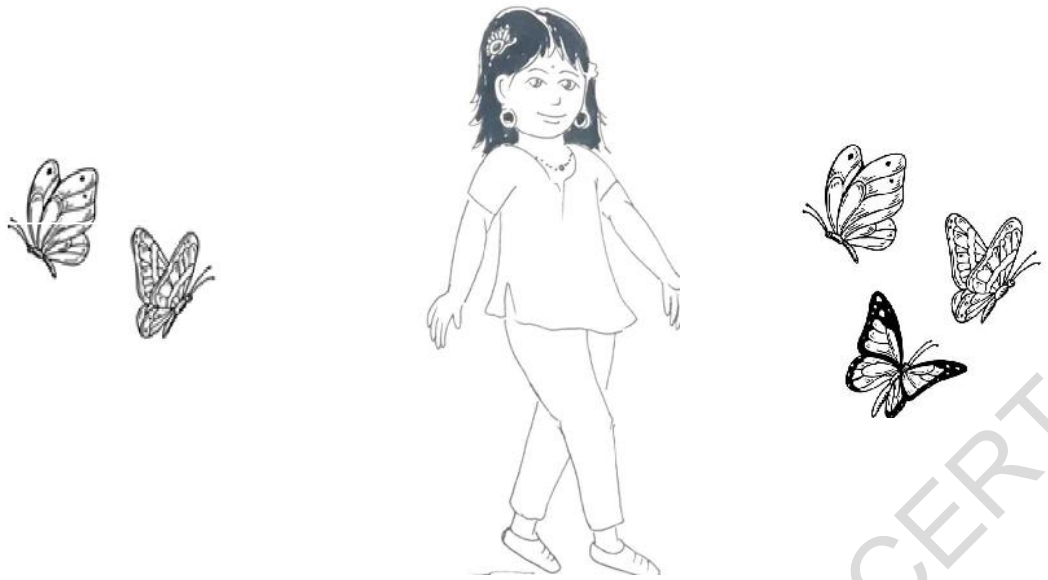

Butterflies fluttered around Kunjatta

c) Number of butterflies in front of Kunjatta

Activity 3

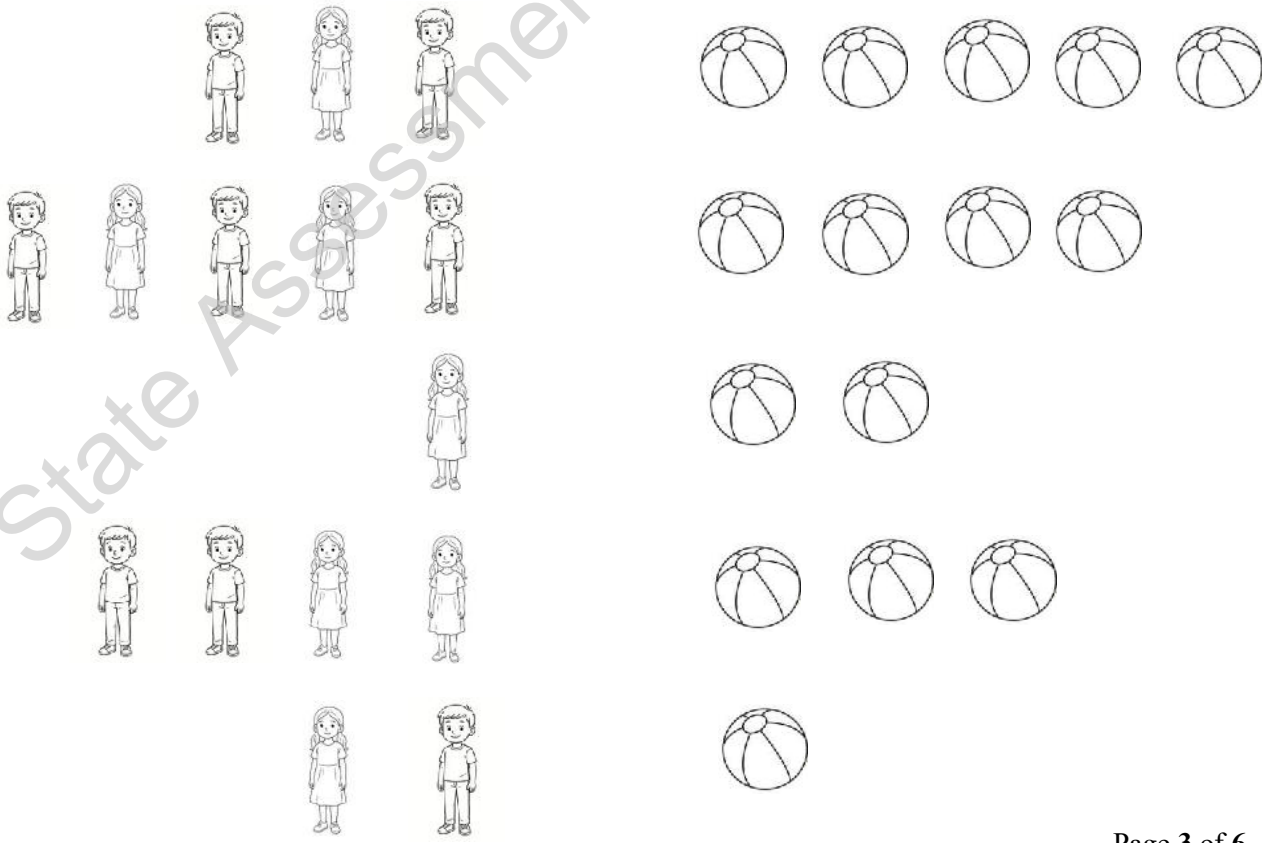

-Let's Play with Balls.

Match and draw to the same numbers.

© State Assessment cell - SCERT Kerala

Activity 4

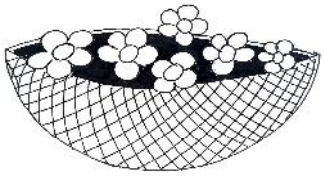

-Let's Draw Flowers.

Put 6 flowers in each basket.

Number of flowers in the basket | 6 |

Number of flowers drawn | 0 |

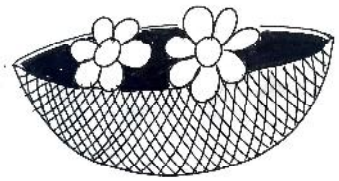

Number of flowers in the basket | 2 |

Number of flowers drawn | |

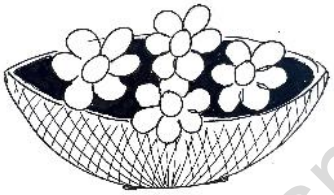

Number of flowers in the basket | |

Number of flowers drawn | |

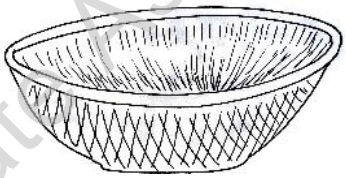

Number of flowers in the basket | |

Number of flowers drawn | |

© State Assessment cell - SCERT Kerala

Activity 5 -Let's find the way

a)

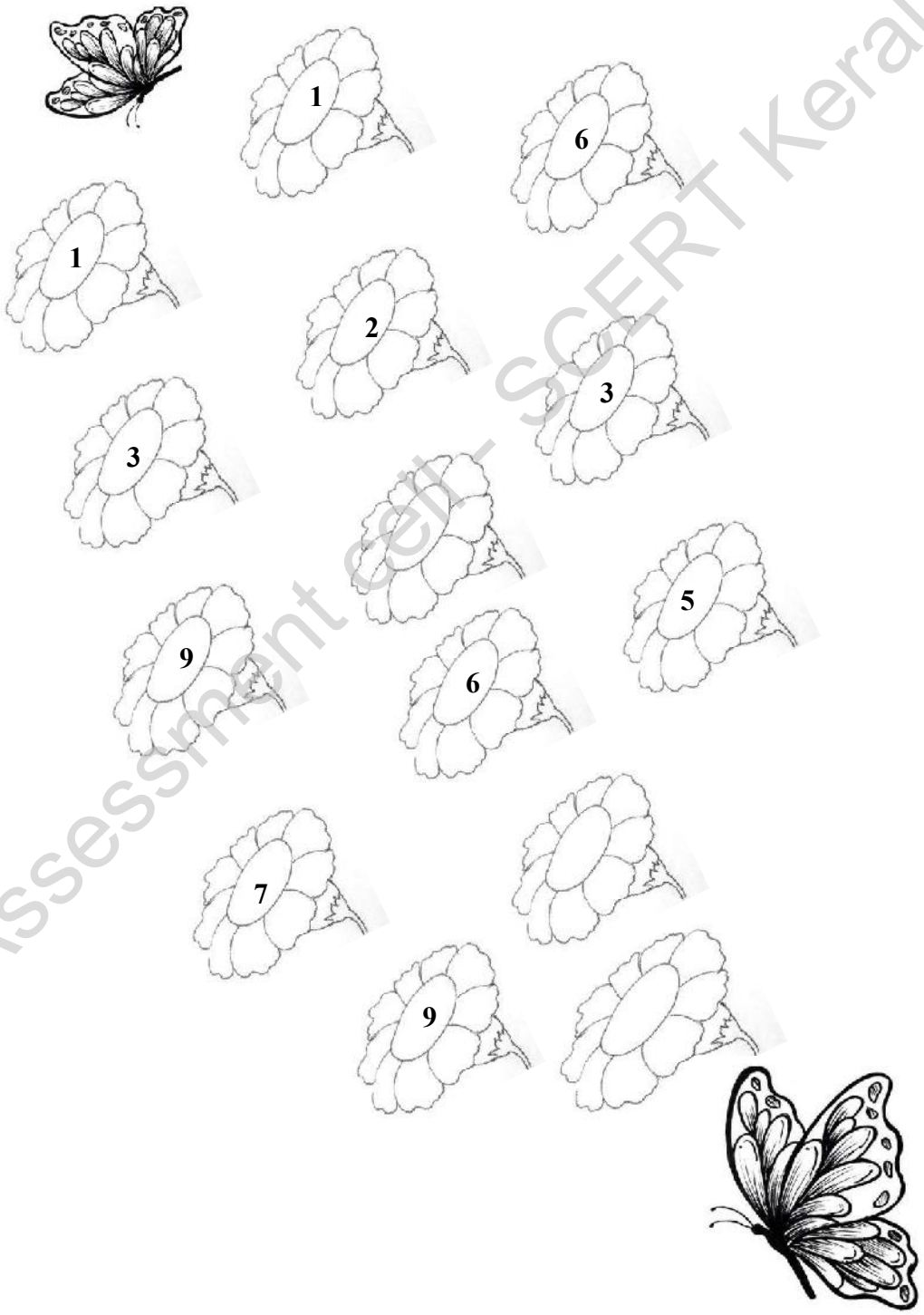

Show the way for the little butterfly to reach her mother. Go through the consecutive numbers.

© State Assessment cell - SCERT Kerala

b)

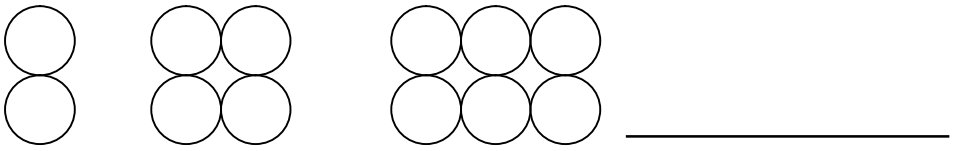

Draw the next figure.

© State Assessment cell - SCERT Kerala