STD 2 UNIT 2

MATHS REVISION

PLAY HOUSE

Name : Class: School:

Activity 1

Draw a picture of a house using shapes.

Activity 2

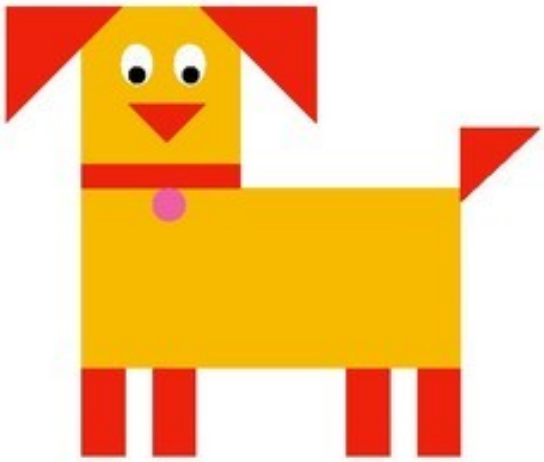

Which shapes are in the picture below?Count and write how many of each one.

Triangle = ...

..... = ...

..... = ...

Activity 3

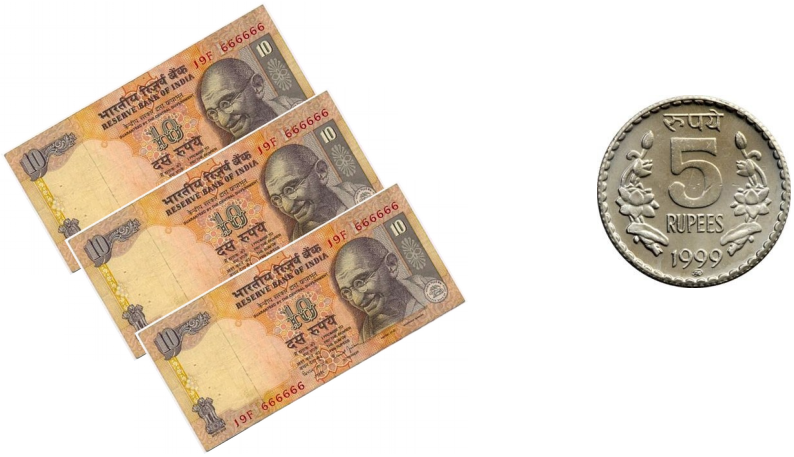

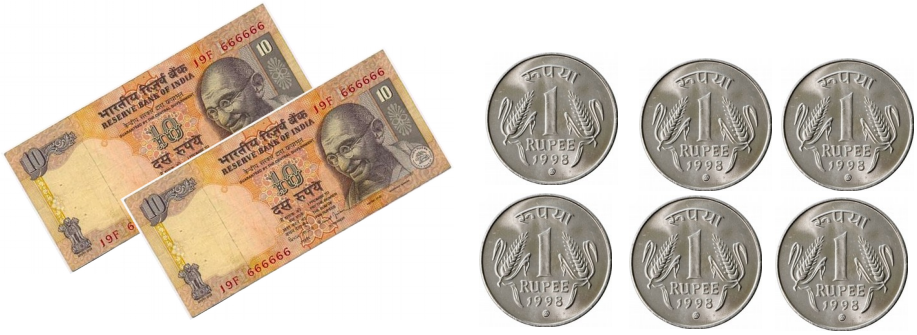

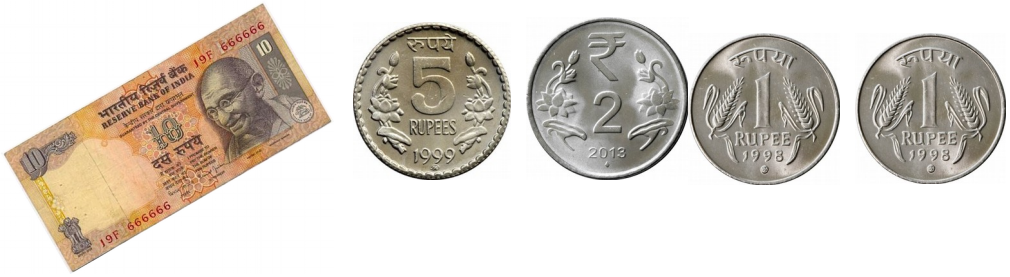

How much money do the following currency notes and coins together make?

Which notes and coins use to make Rs 33?

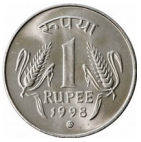

33

Write the above rupees in descending order.

Activity 4

Let's write and draw in abacus.

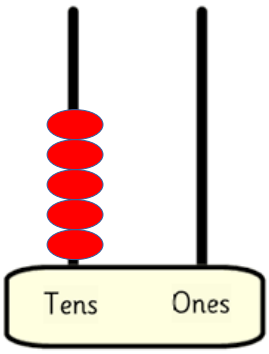

.....

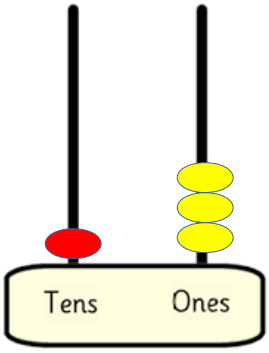

.....

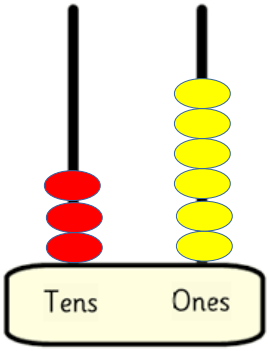

.....

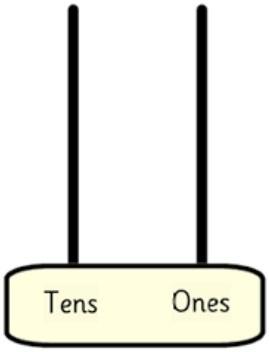

83

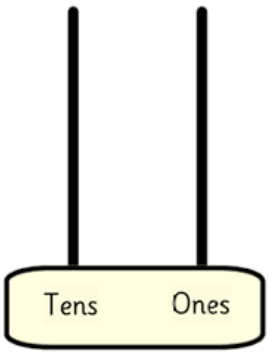

62

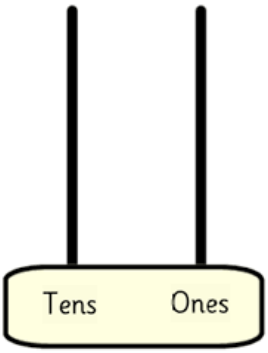

54

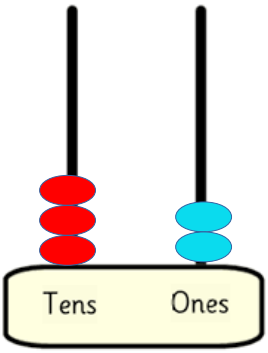

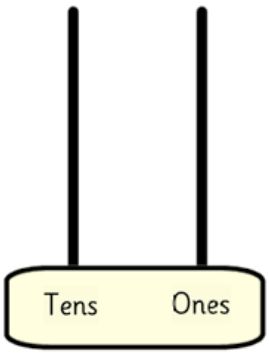

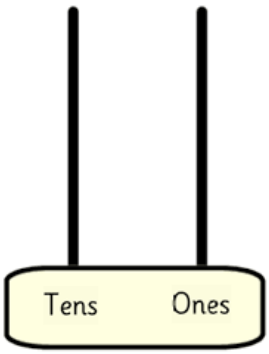

Find the sum

32

+

21

=

.....

Activity 5

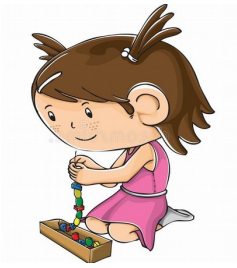

Thara has 30 red beads and 18 blue beads.What is the total number of beads Thara has ?

Number of red beads

Number of blue beads

Total number of beads

3	0
1	8

+

Activity 6

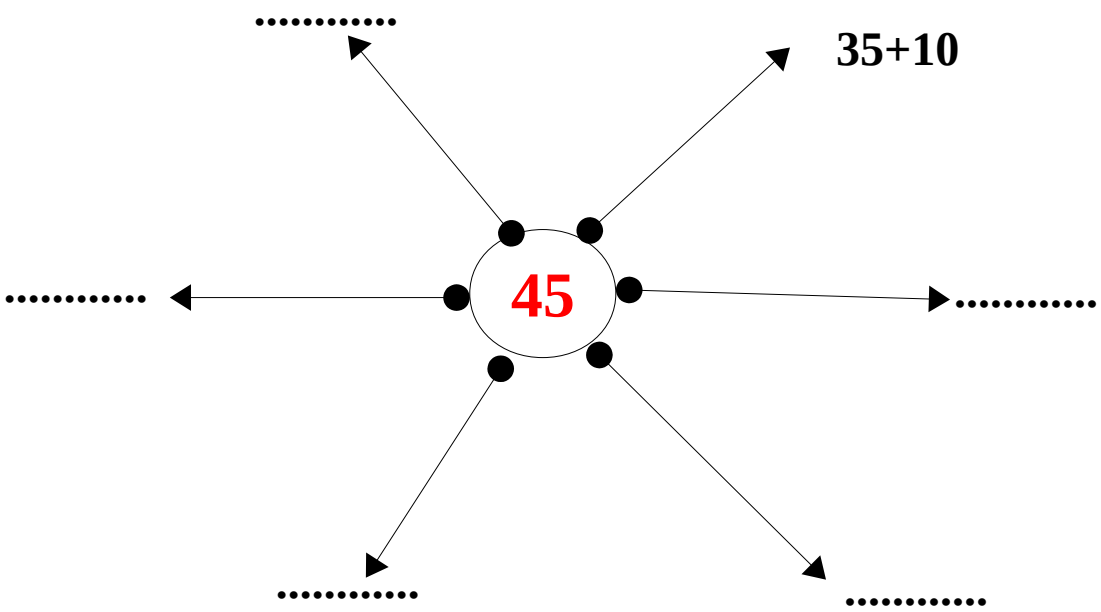

Which of the sums give 45.