Mid Term Examination 2024

Mathematics Class I

I.

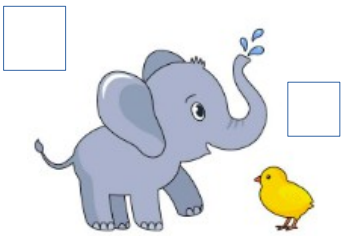

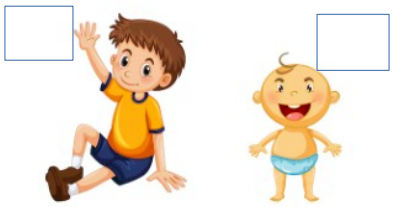

Observe the pictures and ✓ the big One and ✗ the small one

II.

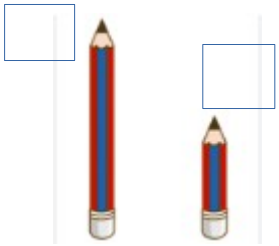

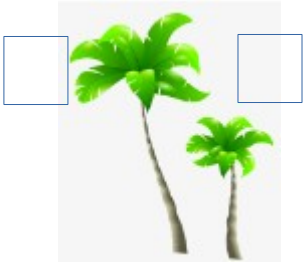

Tick ✓ the taller and ✗ the shorter

III.

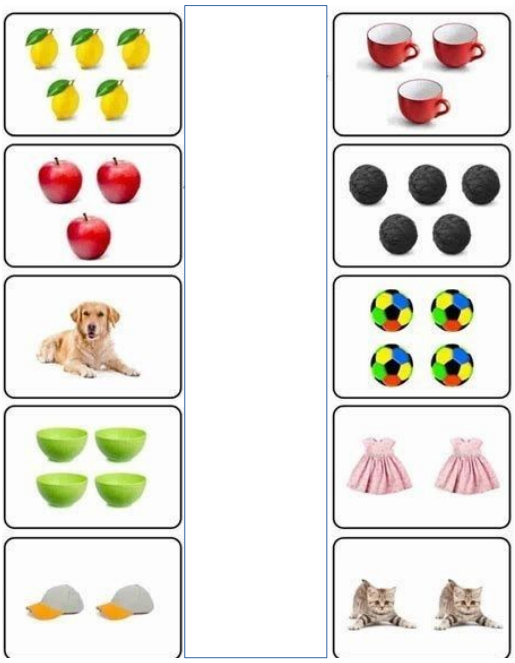

Identify and match the same group

IV.

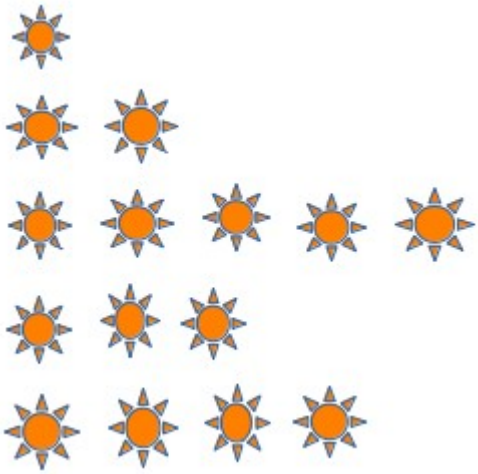

Colour the flower and circle the nunber

4

5

3

1

2

V.

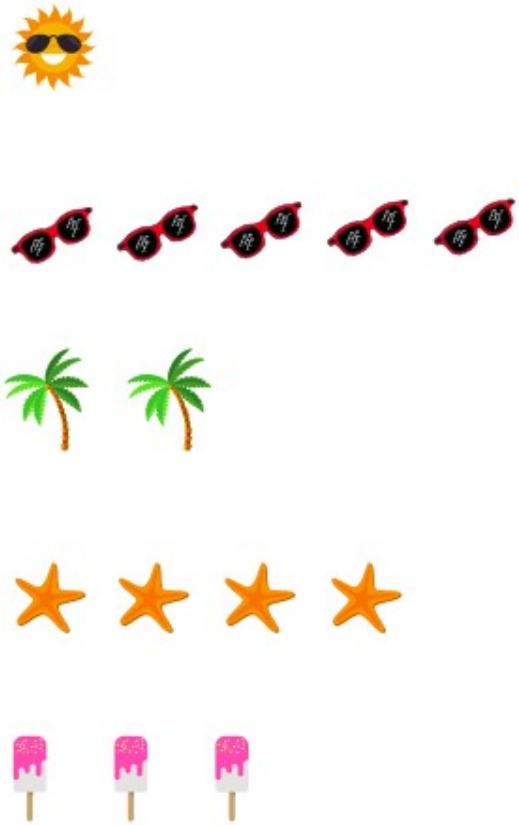

Count and write the number