UNIT TEST - MATHEMATICS V

TIME:40 Minutes MARK:25

Lines and circles & Number World

1)

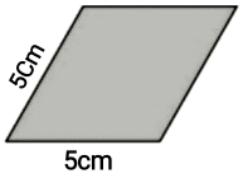

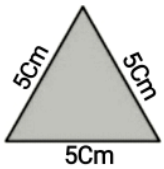

Draw the following figures with the help of set square

2)

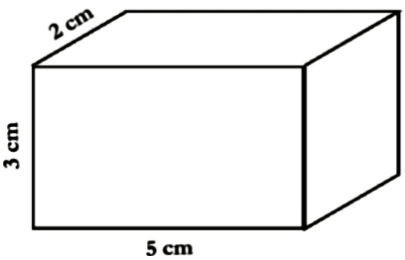

Draw the following figures with the help of set square

3)

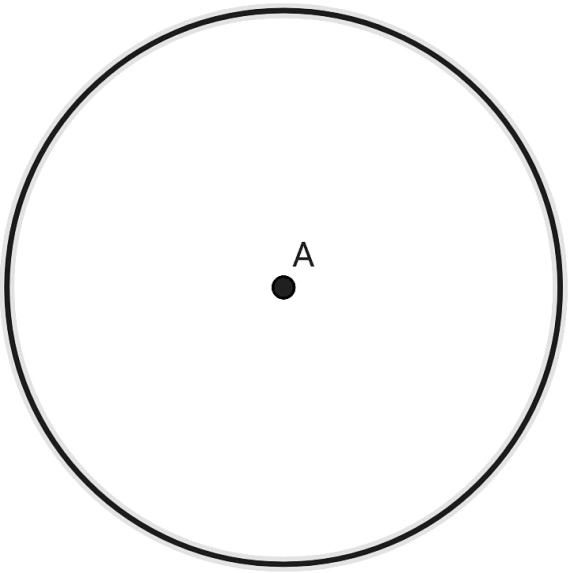

Measure the radius of the circle

Draw a circle of 4cm radius

4) Write in words : 235417

Write in number : Twenty-five lakh thirty-six thousand two hundred and seventeen

5)

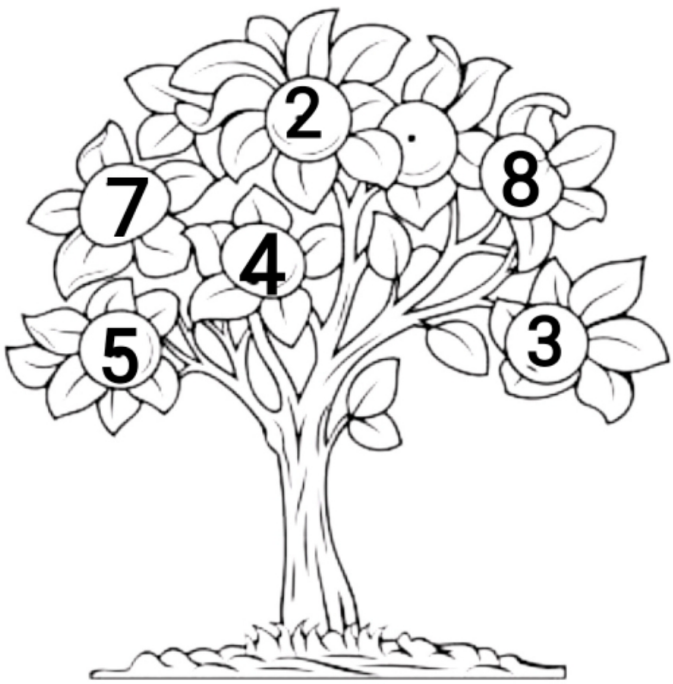

What is the largest number that can be formed using all these numbers?

b) What is the smallest number that can be formed using all these numbers?