Monthly test – Maths 2024

1.

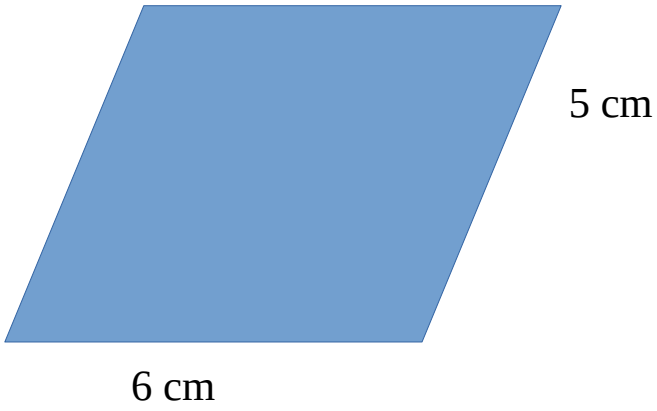

Draw the following picture

2.

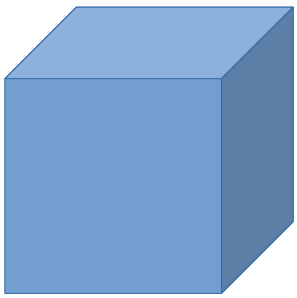

Draw the following cube with sides 3 cm?

3. Draw a circle of radius 3 cm?

4.

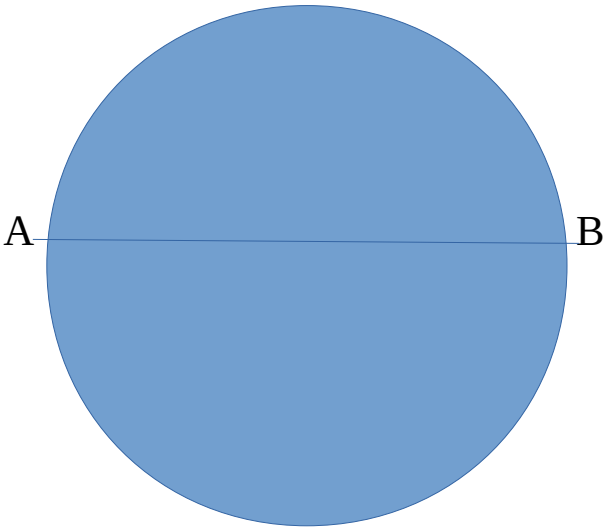

The above circle is of radius 4 cm, then what is the length of AB?

5.

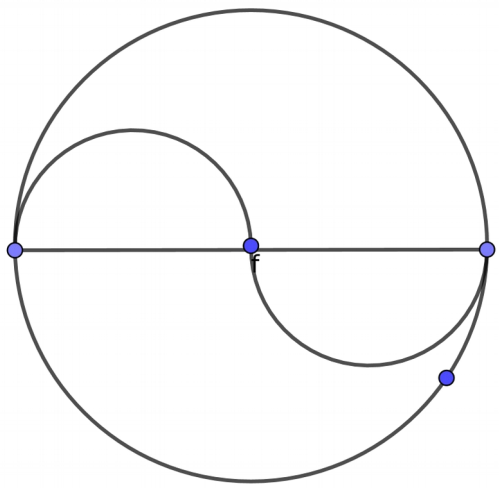

Draw the following Picture?