STD 2
MATHS

Activity 1

Festival Market

Nandana Abhinand and Unni went to festival market.Let's see what they bought from there.

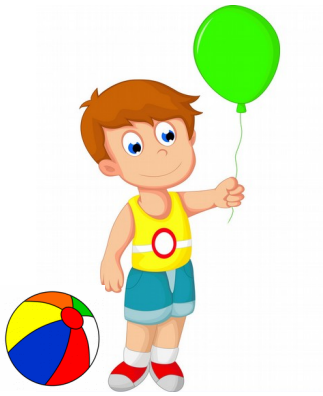

Abhinand

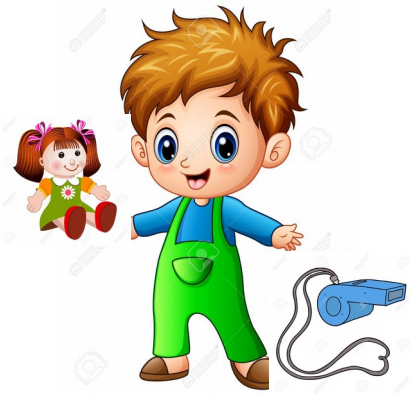

Unni

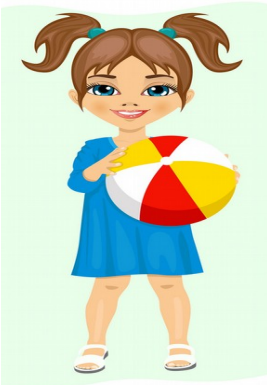

Nandana

Price List

Look at the price list and find out how much each item cost

TOYS	Price (for one)
Balloon	5
Ball	20
Car	16
Doll	15
Whistle	6

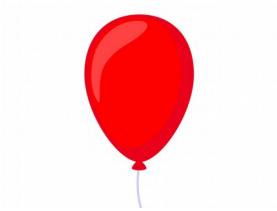

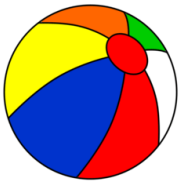

Price of the items which Abhinand bought...

5 ……

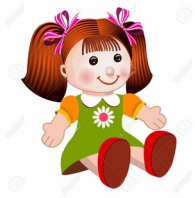

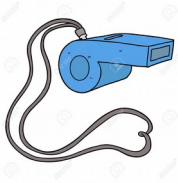

Price of the items which Unni bought...

……. …….

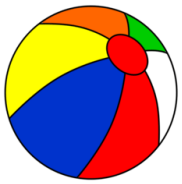

Price of the item which Nandana bought...

…….

How much rupees for each one.....

Complete the table.

(use ten frame.....)

Name	Price	Total sum	Tens and Ones
Abhinand	20, 5	20+5= 25	
Unni			
Nandana			

Abhinand bought a ballon and a ball.How many rupees?

.....

Abhinand gave 3 ten rupee notes.How much would he get back?

30 -- ..... = ...

Activity 2

Help me.....

Price 1List

TOYS	PRICE
Trumpet	20
Rattle	7

- Teacher bought a trumpet and a rattle. How many rupees?

.....

- Teacher gave 3 ten rupees notes.How much would she get back?

.....

Activity 3

Which are the two toys you like among these?

How much do you need to buy them?