STD 2
MATHS

Activity 1

Numbers can be written as tens and ones

Numbers		Tens	Ones
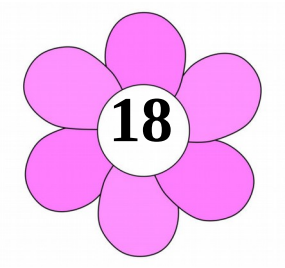	18 Eighteen	1	8
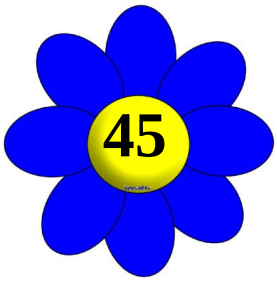	45		
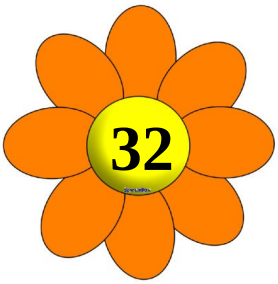	....		
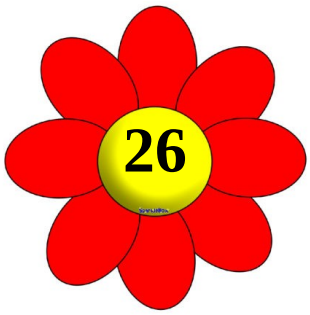	....		

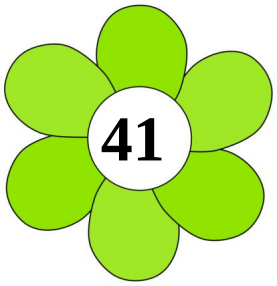

.....

.....

Tens	Ones

Which is the largest number?

Which is the smallest number?

Write the numbers from smallest to largest.

Activity 2

Find the numbers

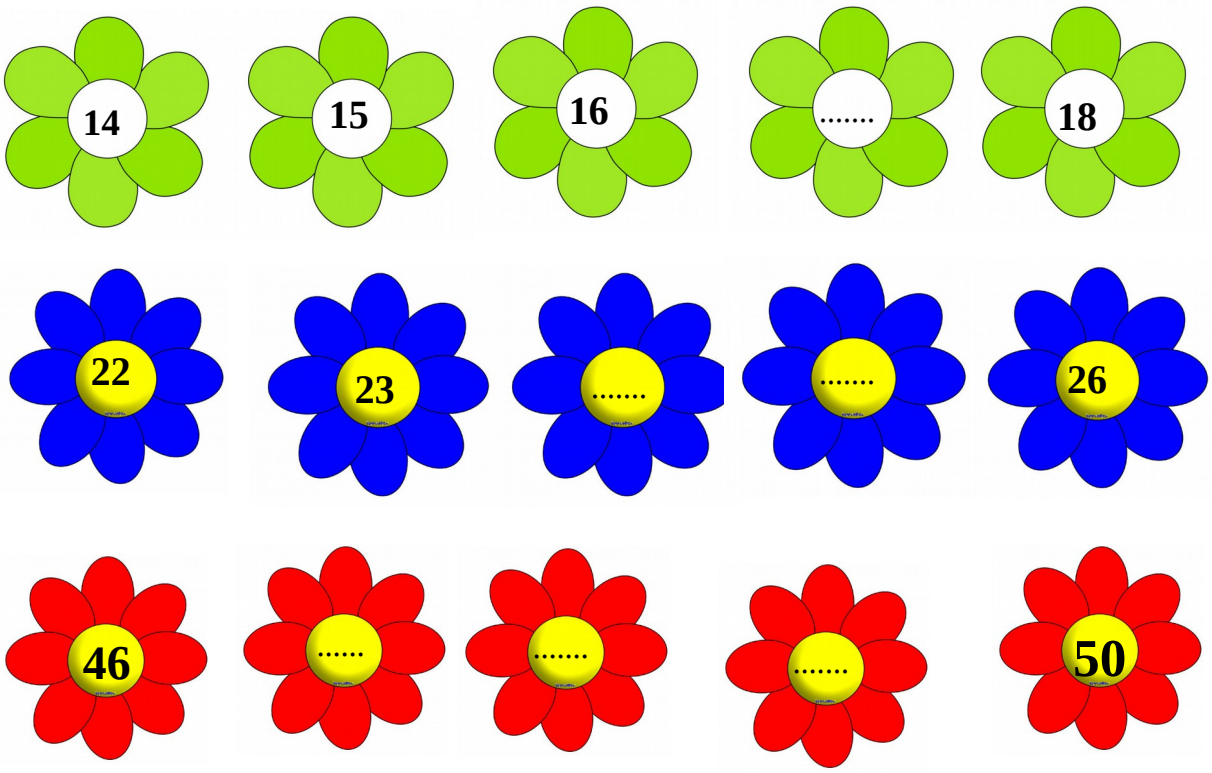

Write the missing numbers in the flowers

Activity 3

Who comes before .... after and between

26	.....	28
.....	45	46
33	34	.....
19	.....	21
.....	30	31

Activity 4

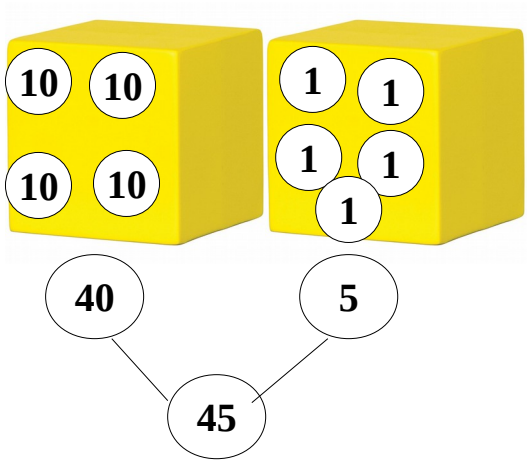

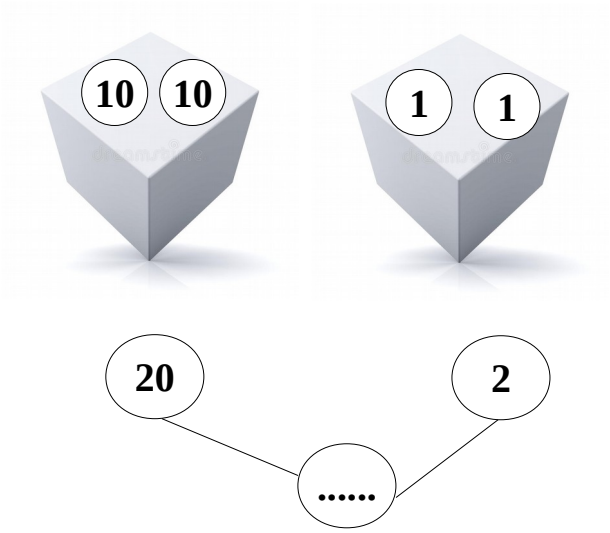

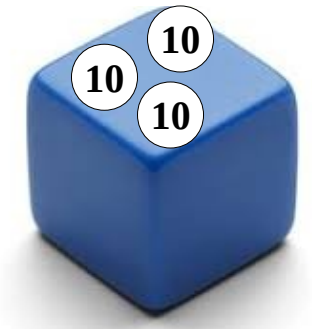

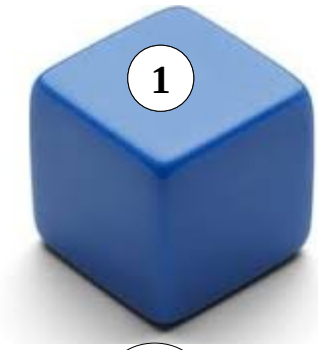

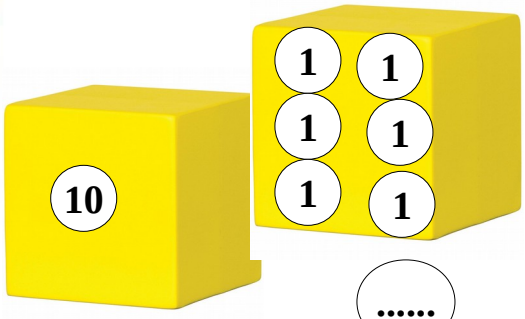

Find the sum of the numbers in the dice.

....

....

Activity 5

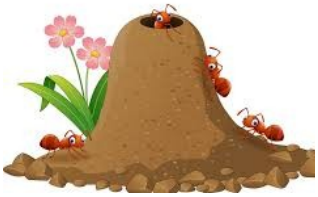

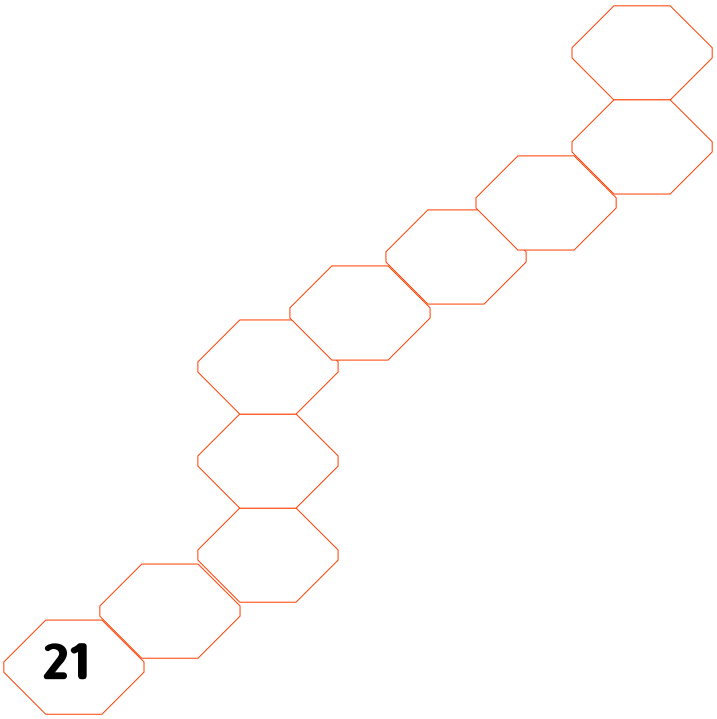

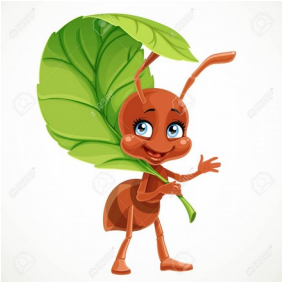

Can kunjan ant to show the way to his home

Write the numbers from 21 to 30