KENDRIYA VIDYALAYA SANGATHAN, AGRA REGION

Sample Question Paper (SEE-TERM –II)

(SET 2) **SESSION 2021-22**

CLASS -IV **MAX. MARKS- 40**

SUBJECT - MATHS **TIME – 60 min**

INSTRUCTIONS

EXAM MODE- ONLINE

NOTE: offline only for those who don't have access to devices or connectivity related issues.

All questions are compulsory

Each VSA carries 1 mark.

Each SA carries 2 marks.

Each LA carries 4 marks.

((KNOWLEDGE – 10)

(VSA)

Q1. Fill in the blanks. (1x6=6)

I. A circle has only one _____. (Centre, radius, diameter).

II. The total length of boundary of any figure is called _____ .

III. 1 week = _____days .

IV. 1litre = _____millilitre.

V.

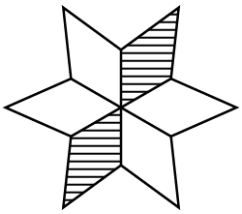

What part of the shape is unshaded in the given figure:

_____

VI. What divides the circle into two equal parts _____

(SA)

Q2.Name the two things (2)

That you usually buy in gram	That you usually buy in kilogram

Q3. Arrange 12 glasses in two different way so that each row has same number of glasses . (2)

(UNDERSTANDING-10)
(VSA)

Q4. I. Half of half of 40_____(10,20,30) (1x2=2)
II. How many grams are there in 3/4kg? _____

(SA)

Q5.

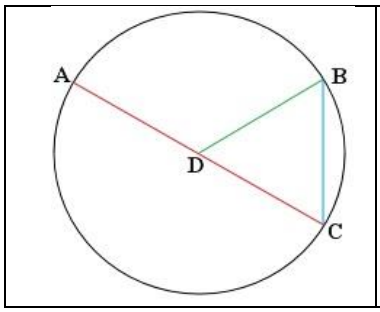

Observe the given circle and answer the questions given below. (2)

Circle _____
Radius _____
Chord_____
Diameter_____

Q6.Write secret message in numbers i.e.A-1,B -2 and so on. (2)

I. Respect the the elders - _____
II. Help the needy - _____

(LA)

Q7.

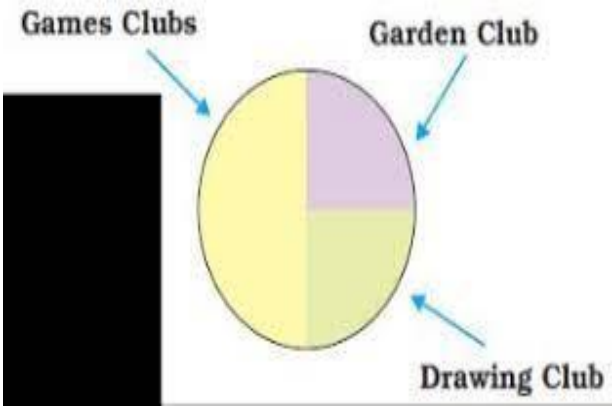

See the Chapati chart and answer the questions given below**:** (4)

a) How many children like Games Club?
(i) Half (ii) One – fourth (iii) Three- fourth
b) How many children like Garden Club?
(i) One – third (ii) Half (iii) One - fourth
c) Which Club are liked by equal number of students?
(i) Garden Club and Games Club (ii) Garden Club and Drawing Club
(iii) Drawing Club and Games Club
d) If total numbers of children are 400 then tell the number of children like Drawing Club?
_____

ABILITY TO COMPUTE-10)

(VSA)

Q8. Complete the table. (1)

Radius		8cm	
Diameter	12 cm		

Q9. Add the following (1)

45 Kg300 gm and 17 Kg 279 gm

(SA)

Q10.

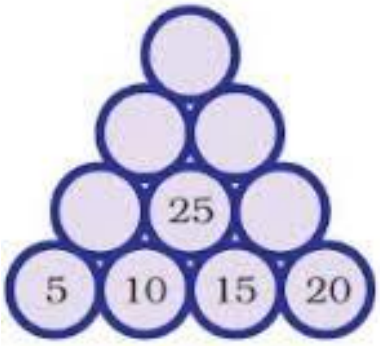

Complete the number tower. (2)

Q11.

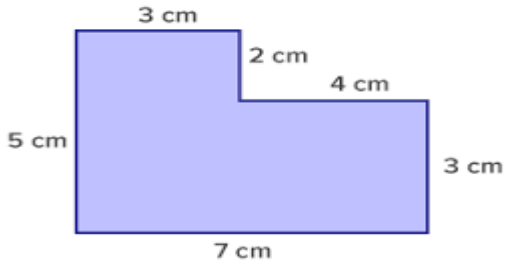

Find the boundary of the given figure. (2)

Boundary length =

(LA)

Q12 Find out the following rates and answer the following questions. (4)

Postal Items	Postal Rates(in Rs.)
Single postcard	0.50
Printed post card	6.00
Inland Letter	2.50
Letter weighing i) 20 grams or less ii)For every additional 20 grams	 5.00 2.00
Parcel weighing i)50 grams or less ii)For every additional 50 grams	 5.00 3.00

a. What is the cost of 4 single postcards ? _____

b. What is the cost of 2 inland letters? _____

c. How much will you have to pay for stamps on a letter weighing 60 grams?

_____

d. What is the cost of 2 Single postcard, 1Printed postcard and 1 Inland letter ?

_____

(PROBLEM SOLVING ABILITY – 10)

(VSA)

Q13.

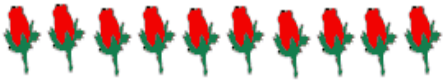

Amy has 10 roses and she puts equal number of roses in each of the 3 baskets she has. How many ro ses are there in each basket and how many are left over? (1)

I. 3 roses in each basket, 1 left over

II.4 roses in each basket, 0 left over

III. 3 roses in each basket, 2 left over

Q14 A chocolate has 20 pieces. Prerna eat ¼ of it. How many pieces remain? (1)

(SA)

Q15. A vegetable seller has 15 kg of carrots. He sold 7kg 250 gm. How many carrots are left with him? (2)

Q16. An elephant weighs 1250 kg and a toy bike weighs 400g.How many toy bikes weigh equal to an elephant? (2)

(LA)

Q17. The Number of loaves of bread baked in a bakery in four different months of a year are given below. Each picture represents 100 loaves. (4)

January :

February : BREAD BREAD

March : BREAD BREAD BREAD BREAD

April : BREAD BREAD BREAD BREAD

Answer the following questions:

I.Name the months in which the number of loaves baked was the same ?

_____

II. How many loaves were baked in January ? _____

III. In which month the number of loaves baked was minimum ? _____

IV. What is the number of loaves baked in all the four months? _____