A

SAMAGRA SHIKSHA KERALA

E-705

Second Term Evaluation 2023 – 2024

Social Science

Std : 7

Time : 2 hrs

Instructions

- 15 minutes is given as cool - off time. This time to be used for reading the question paper.
- Attempt any 8 from the 10 questions given below.

Activity 1

The economic activities around us can be divided into different sectors.

The sector that manufactures goods making use of the raw materials.

The sector involving activities making direct use of natural resources.

The sector that includes all services.

A. Connect the above mentioned statements with different economic sectors and write them in the correct order.

Economic Sector.	Features.
1.	
2.	
3.	

B. Which sector is more important in economic activities? Why?

Activity 2

The social reformers and their movements played a major role in the later development of Kerala.

A) Identify the social reformers from the given hints.

i)
- Born at Shastamkovil in Kanyakumari.
- Began the practice of inter-dining.
- Raised voice against the evil custom of preventing women from wearing upper cloth.

i. .....

ii) • Born at Kannammoola in Thiruvananthapuram.
• Inter-dined with the depressed classes.
• 'Vedadhikaraniroopanam' is one of his major works.

ii. .....

iii) • The declaration 'the caste of humanity is being humane'.
• Born at Chembazhanthi in Thiruvananthapuram.
• 'Daivadasakam' is one of his major works.

iii. .....

iv) • Born at Venganur in Thiruvananthapuram.
• Founded Sadhujana Paripalana Sangham.
• Became a member of the Sree Moolam Praja Sabha.

iv. .....

v) • Mastered various languages like Malayalam,Urdu, Arabic and Sanskrit.
• Born at Vakkom in Thiruvananthapuram
• Started the newspaper 'Swadesabhimani'

v. .....

Activity 3

Natural disasters are the phenomena that occur naturally and result in the loss of life and property of man.

A) Land slide is one of the natural disasters that occur in our state. What is land slide?

B) What security measures are to be taken during land slide?

Activity 4

We use sketch, plan and maps to describe the geographic peculiarities of each locality.

A) Identify and write down sketch, plan and map from the pictures given below.

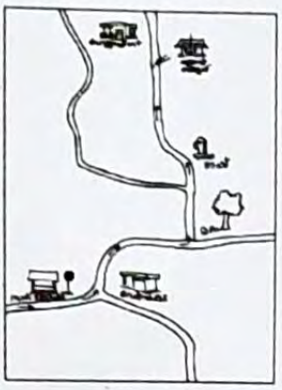

a. .....

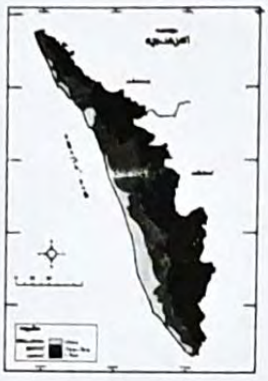

b. .....

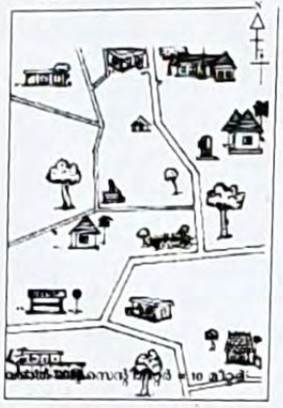

c. .....

B) How are sketch and plan different?

Activity 5

Poverty still persist in various parts of India even after the increased food production.

A) What might be the reason?

B) Explain food security.

C) Name two programmes implemented by the government to eradicate poverty.

Activity 6

Man's indiscrete actions affect not just the soil but also the lithosphere.

A) Write any four land forms in the Lithosphere.

B) Which is the deepest trench in the Pacific Ocean?

a) Challenger Deep
b) Java Deep
c) Putorica Deep
d) None of these.

Activity 7

The development of nationalism among Indians led to the formation of organisations and associations in different parts of the country.

A) Match the following leaders with their respective organisations.

Leaders
A.O. Hume
Raja Rammohan Roy
Jyotirao Phule
Nawab Salimullah Khan
Annie Besant

Organisations
All India Muslim League
Home Rule League
Brahma Samaj
Satyasodhak Samaj
Indian National Congress

Activity – 8

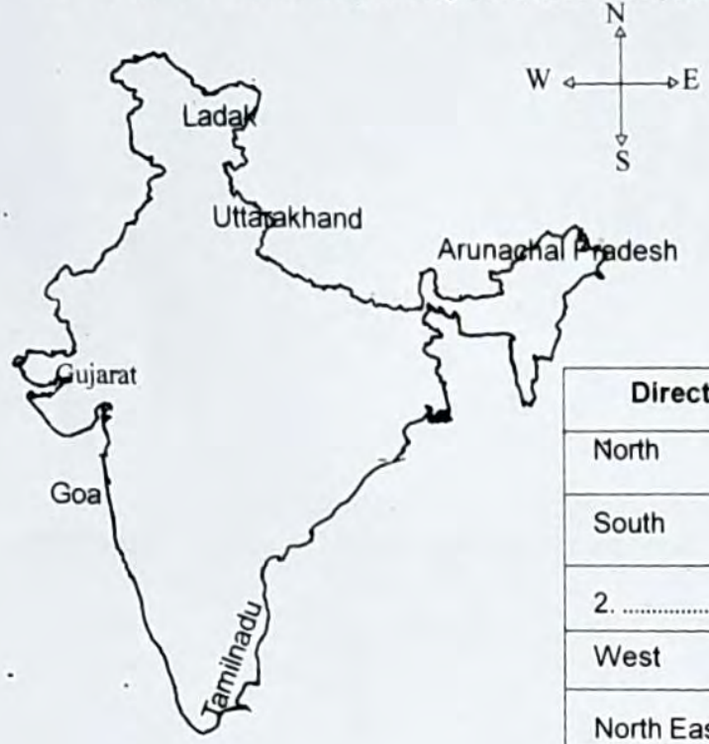

A) Complete the table by finding out the different states and its directions given in the map.

Direction	States
North	Ladak
South	1 .....
2.	Arunachal Pradesh
West	3. .....
North East	Uttarakhand
4.	Goa

B) Who is known as the father of modern Cartography?

(Mercator, Anaximander, Hipparchus)

Activity – 9

As Gandhiji came to the leadership, the freedom struggle of India became a massive movement of the people.

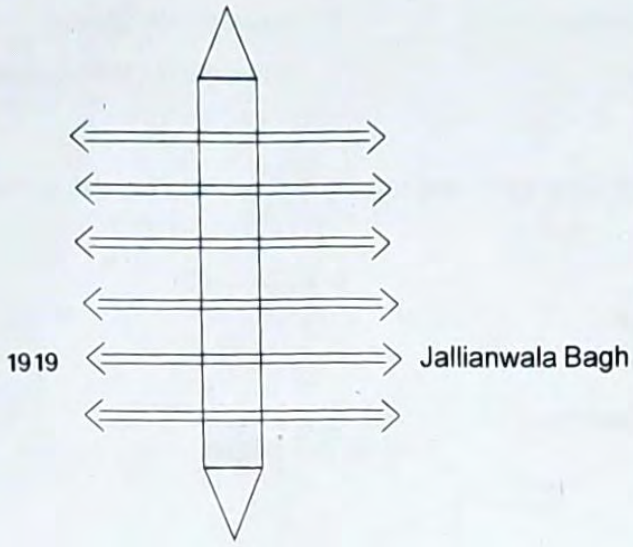

A) Arrange and complete the timeline.

• Malabar Rebellion • Jallianwala Bagh • Non Cooperative Movement • Chauri Chaura Incident • Ahmedabad Mill Strike • Vaikom Satyagraha	1918 1924 1921 1919 1920 1922

Activity – 10

Many social evils like the denial of equal opportunity and exploitation prevailed in Kerala. This situation changed as a result of the activities of the social reformers of that time.

A) Write down any two evil practices existed in Kerala.

B) Who founded 'Athmavidya Sangh'?

a) Sree Narayana Guru
b) Ayyankali
c) Vagbhadanandan
d) Vaikunda Swamikal

C) Write down any two evil practices existing nowadays in our society.