GOVT HIGHER PRIMARY SCHOOL _____

SUB : MATHS **FIRST SUMMATIVE EVALUATION (Bilingual) 2022-23** **STD : 1**

Student Name : _____ **Marks : 100**

Roll Number : _____ **Date :**

1.

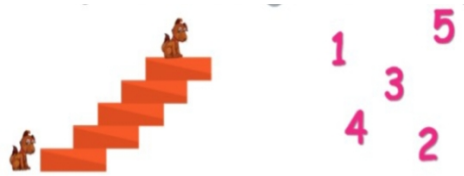

Circle the bottom of stairs and the number at the top. **1x2=2**

2.

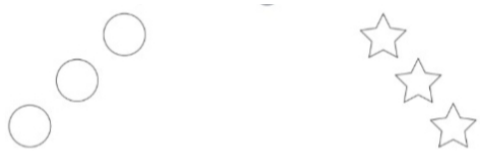

Colour the circle at the top and the star at the bottom. **1x2=2**

3.

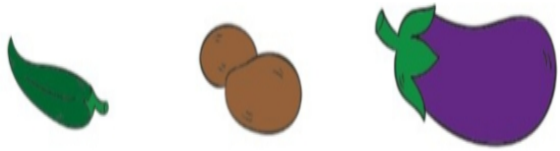

Circle the bigger vegetable. **1x1=1**

4.

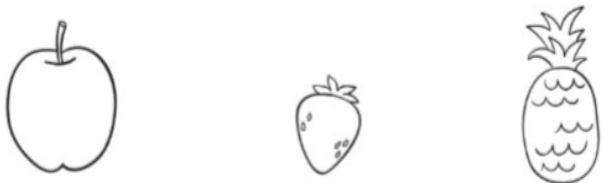

Colour the bigger fruit green and smaller fruit red. **1x1=1**

5.

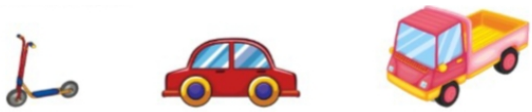

Circle the smallest object. **1x1=1**

6.

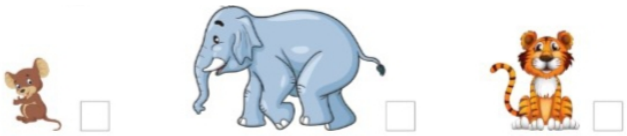

Tick ( ) the biggest animal. **1x1=1**

7.

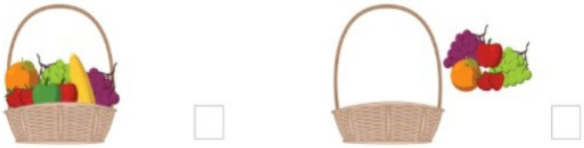

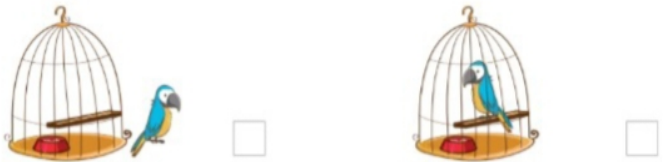

Tick ( ) the objects which are inside and cross ( ) the objects which are outside. **1x2=2**

8.

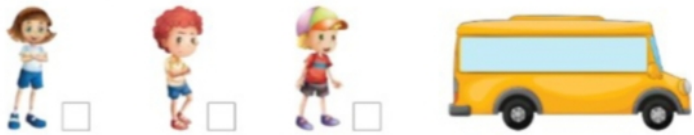

Tick ( ) the child which is farthest from the bus. **1x1=1**

9.

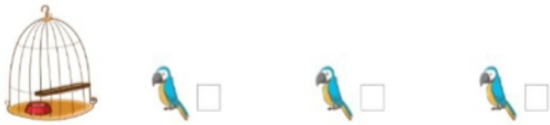

Tick ( ) the bird which is nearest from the cage. **1x1=1**

10.

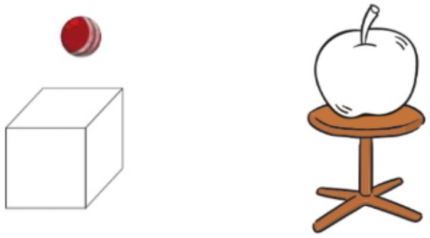

Colour the object below the ball and fruit on the table. **1x2=2**

11.

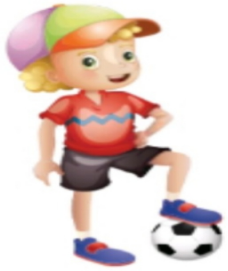

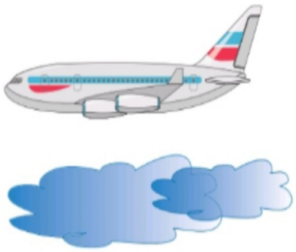

Fill in the blanks. **1x2=2**

The ball is _____the girl. The aeroplane is _____the cloud.

(below/above) **(above/below)**

12.

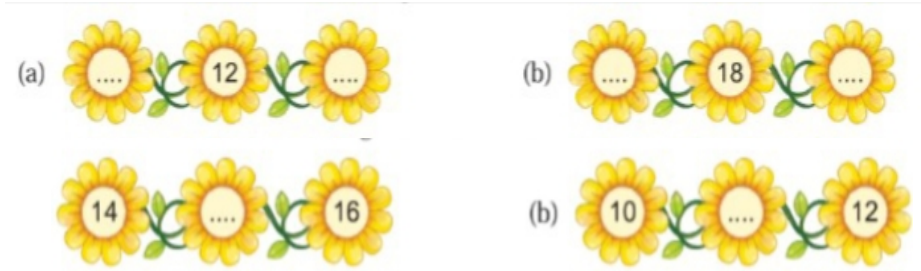

Write the numbers before,after and between the two numbers. **1x4=4**

13.

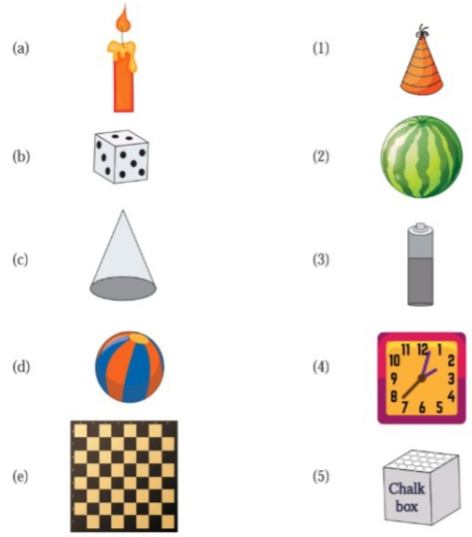

Match the same Shapes. **1x5=5**

14.

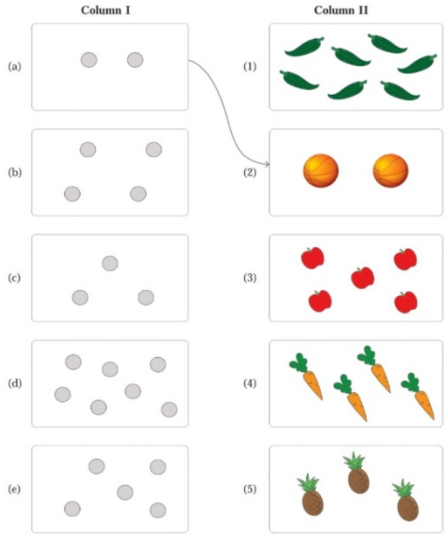

Count and match. **1x5=5**

15.

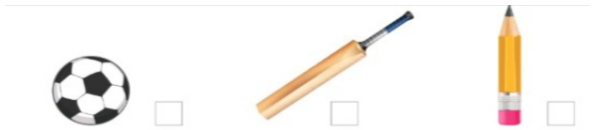

Tick ( ) the object which can roll. **1x1=1**

16.

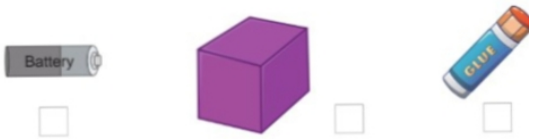

Tick ( ) the object which can slide. **1x1=1**

17.

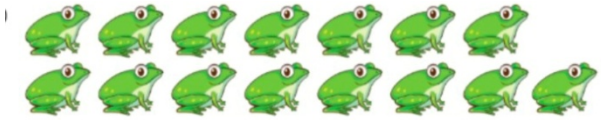

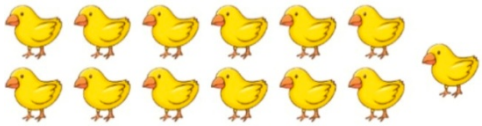

Count and write. **1x2=2**

18.

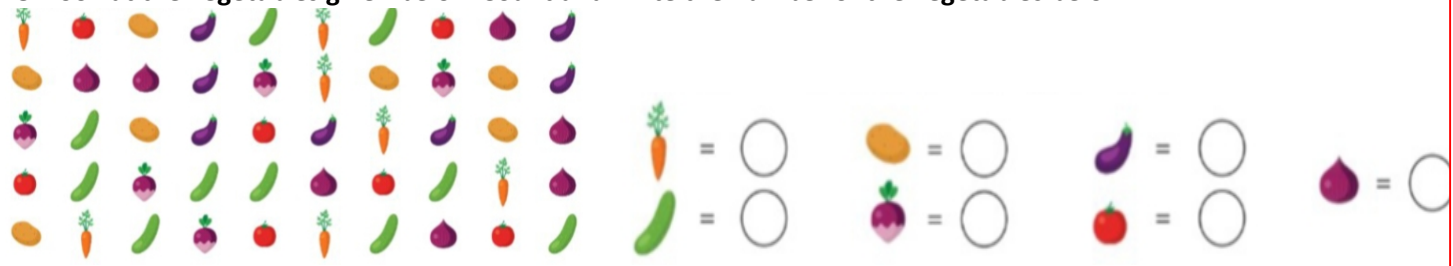

Look at the vegetables given below Count and write the number of the vegetables below. **1x7=7**

19.

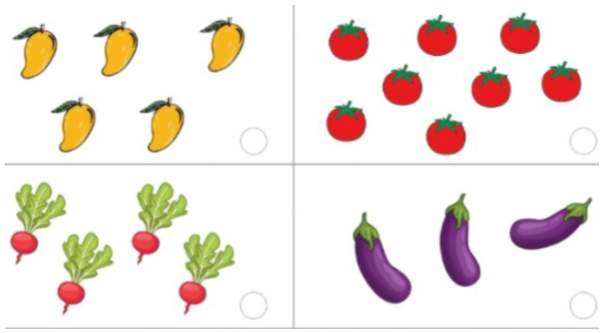

Count the object and tick( ) more and cross( ) less objects. **1x4=4**

20.

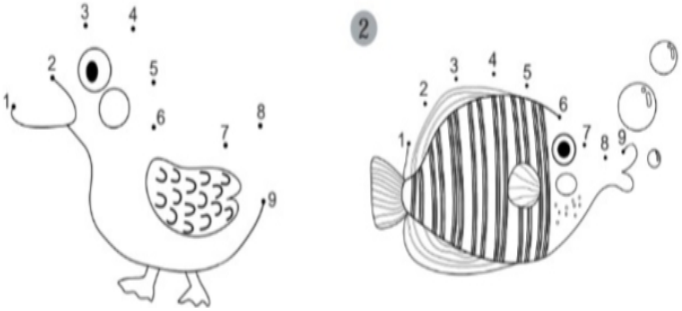

Join the numbers in the order of 1 to 9. **2x2=4**

21.

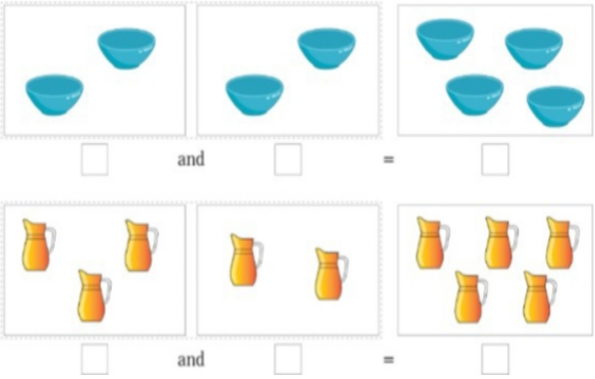

Add and write the missing numbers. **2x2=4**

22. Add and write. **1x4=4**

1	6	3	3
+ 5	+ 2	+ 0	+ 1

23.

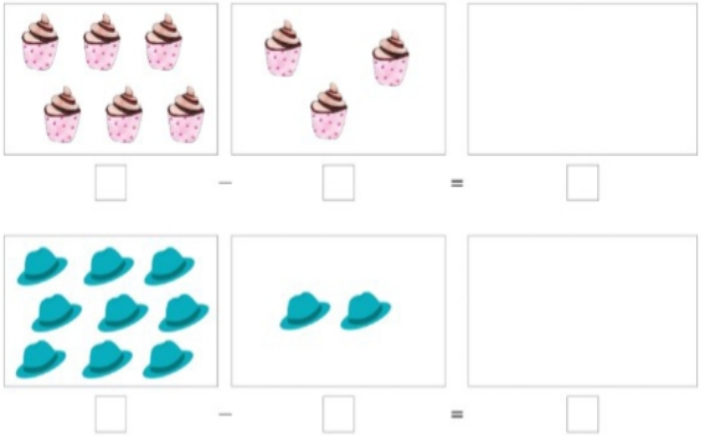

Count and substract. **2x2=4**

24. Substract and write. **1x4=4**

6	4	3	5
- 4	- 3	- 1	- 2

25.

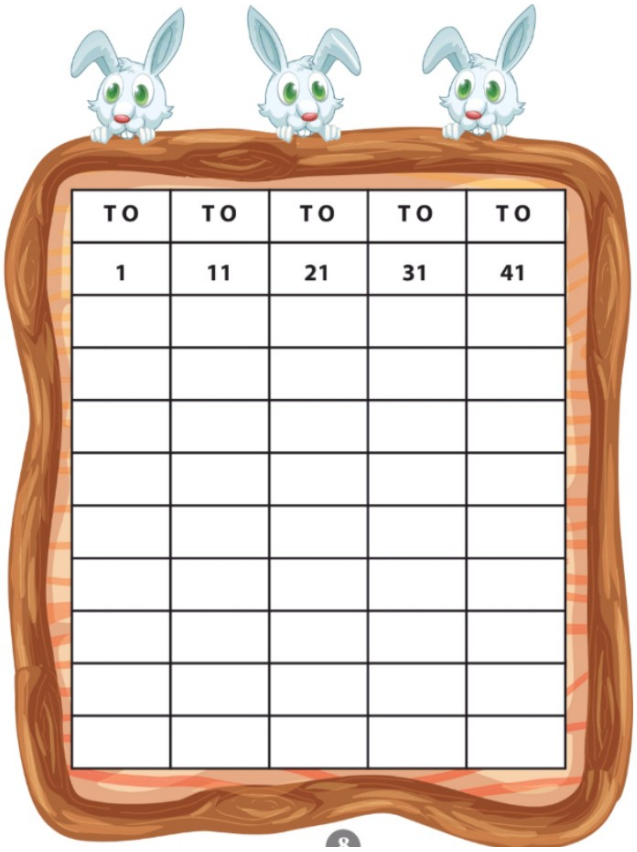

Fill in the blanks with counting. **1x15=15**

TO	TO	TO	TO	TO
1	11	21	31	41

26.

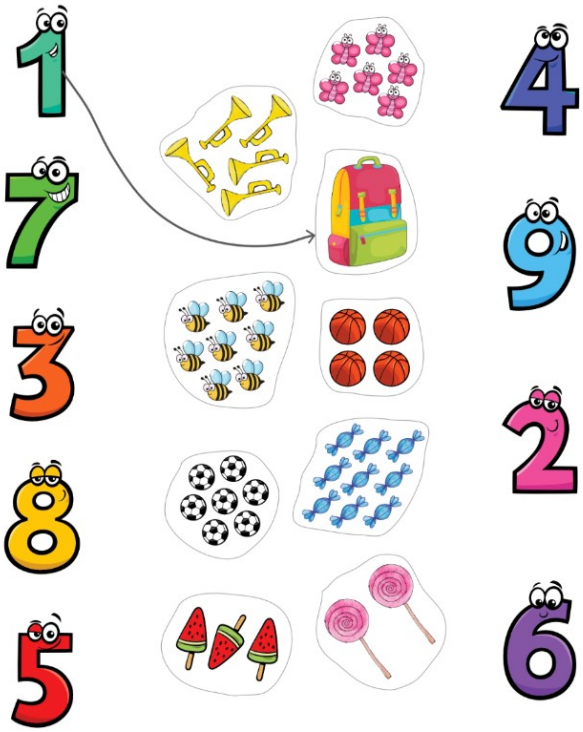

Count the things and draw a line to join the correct number. One has been done for you. **1x8=8**

27.

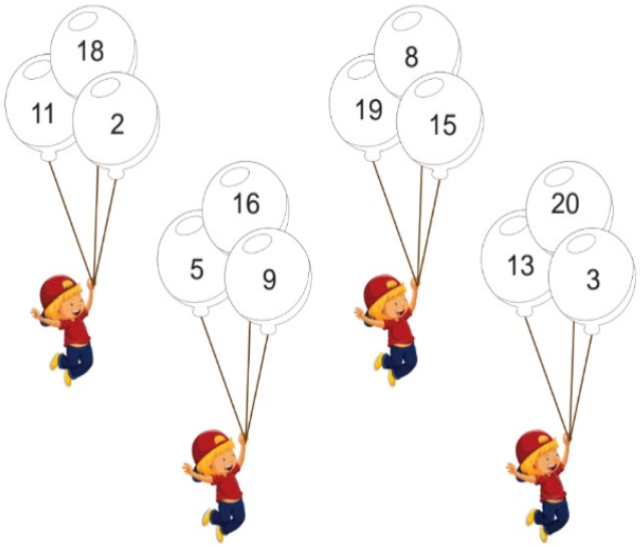

Colour the biggest number balloon with red And smallest number balloon with green. 1x4=4

28.

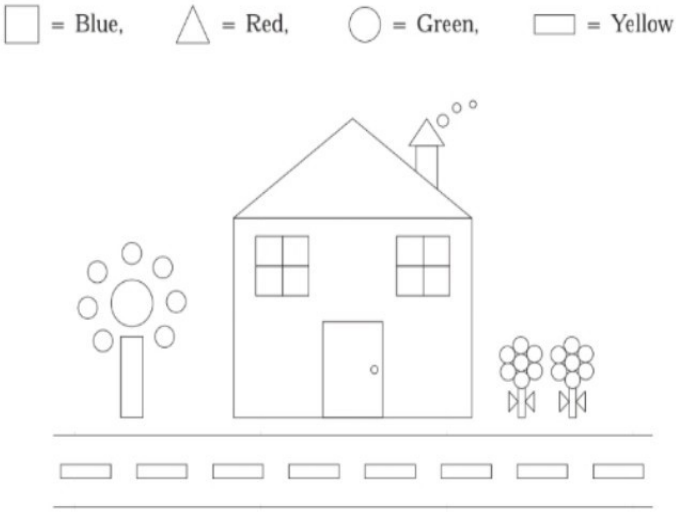

Colour the figures with the help of instructions given in Each part. 1x4=4

29.

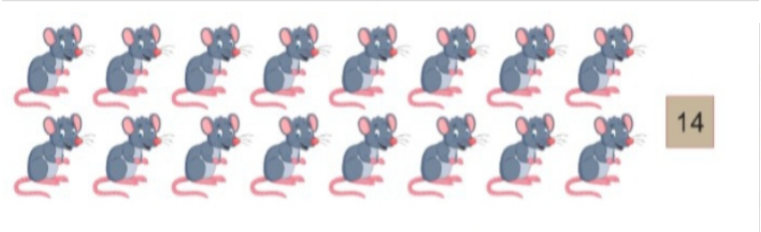

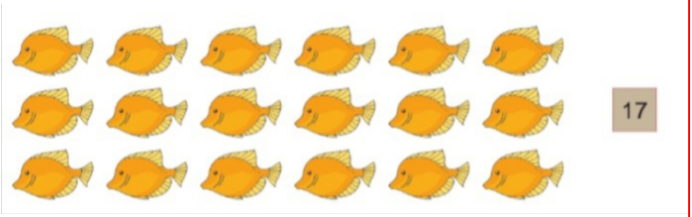

Make a group of objects according to the number given below. 1x2=2

30. Count objects and circle the correct number. 1x2=2

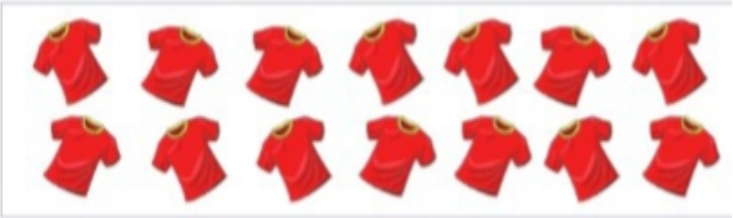

16	15	14

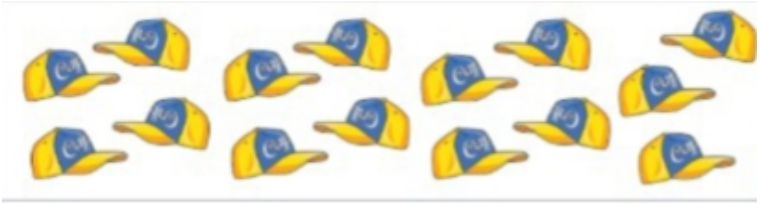

17	14	15