HEADMASTERS' FORUM, TIRUR

SSLC മാതൃകാ പരീക്ഷ

ഫെബ്രുവരി 2022

ദിശ 22

BIOLOGY

Instructions :

* First 15 minutes – Cool off time
* Answer **4** questions from **Part-I(A)**
* Answer **1** questions from **Part-II(A)**
* Answer **3** questions from **Part-III(A)**
* Answer **2** questions from **Part-IV(A)**
* Answer **1** questions from **Part-V**
* Answer **3** questions from **Part-I(B)**
* Answer **1** questions from **Part-II(B)**
* Answer **1** questions from **Part-III(B)**
* Answer **1** questions from **Part-IV(B)**

PART-I (A)

(Answer any **4** questions)

Analyse the word pair relationship and find out the missing word : **(2 X 1 = 2)**

1) Rodhopsin : Rode cell ; ..... : Cone cell
2) AIDS : HIV ; Malaria : .....

Find the odd one and write the common feature of others : **(2 X 1 = 2)**

3) Medulla oblongata, central canal, cerebellum, hypothalamus
4) Cochlea, ear ossicle, vestibule, tympanum

Rerrange the following terms in correct sequence considering any scientific basis

5) DNA, Cell, Gene, Chromosome, Nucleus (2 X 1 = 2)
6) Tympanum, Hair cells, Oval window, Cochlea, Ear ossicle

PART-I (B)

(Answer all the **3** questions)

Correct the statement by changing the underlined part : **(2 X 1 = 2)**

7) In the process of blood clotting prothrombin in plasma reacts with <u>fibrinogen</u> to form thrombin.
8) The rise in body temperature increases <u>the rate of multiplication of pathogens</u>

Select the most appropriate answer from the given choices : **(1 X 1 = 1)**

9) A hormone secreted by medulla of Adrenal gland
(Cortisol, Epinephrine, Aldosterone, Sex hormone)

PART-II(A)

10. Name the part of eye which perform the following functions ? **(4 X $^1/_2$ = 2)**

Function	Part of eye
* protects the anterior part of eye from being dry	* .....
* refracts light rays to focus on retina	* .....
* alter the curvature of lens	* .....
* transmits impulses from retina to the brain	* .....

PART-II(B)

(Answer any **1** question)

11.

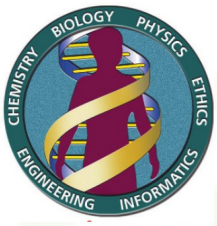

Observe the picture **(2 X 1 = 2)**

a) Identify the logo ?
b) Write down any two findings of the project related with this logo ?

12.

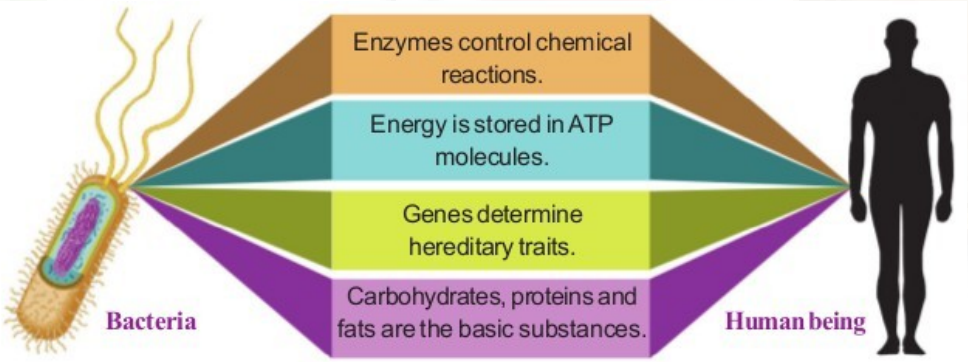

Analyse the close resemblances in the biochemistry and physiology of human beings and Bacteria . Write any two inferences related to the evidences for evolution ? **(2)**

PART-III(A)

(Answer any **3** questions)

13.

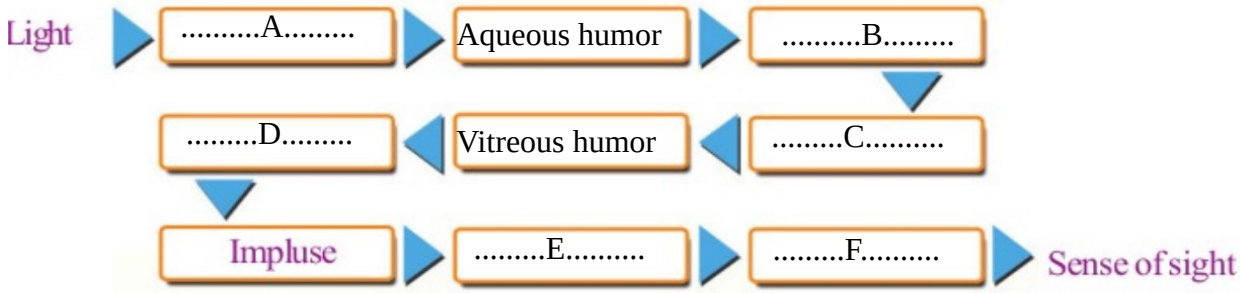

Prepare a flow chart of vision ?. **(6 X $^1/_2$ = 3)**

14.

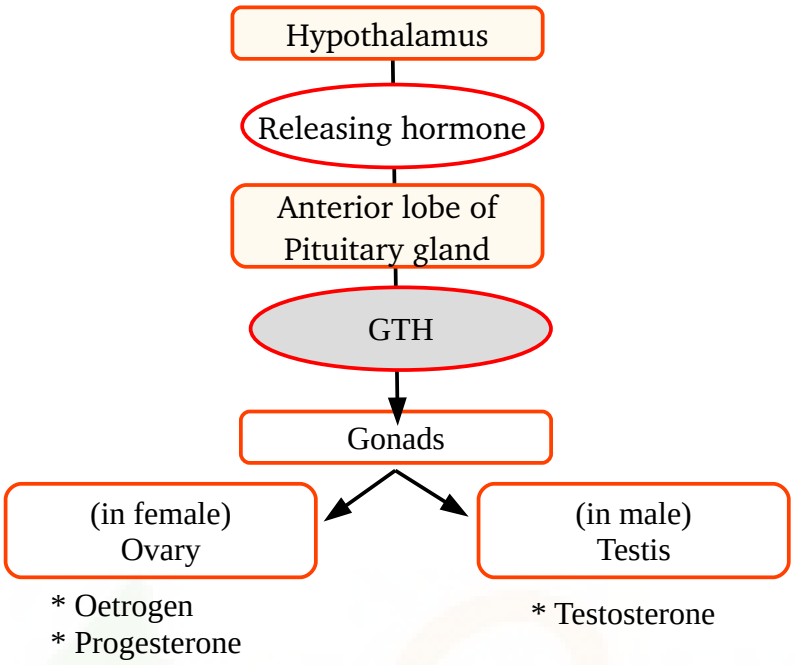

Analyse the flowchart given below and Replace the hormone 'GTH' with 'ACTH' **(3 X 1 = 3)**

15. Tabulate the following activities suitably **(6 X ½ = 3)**

* Stimulate other defense cells of the body. * Destroy cancer cells.
* Neutralise the toxin of the antigens. * Destroy the cells affected by virus.
* Destroy the pathogens by stimulating other white blood cells.
* Destroy the bacteria by disintegrating their cell membrane.

Activities of B-Lymphocytes	Activities of T-Lymphocytes

16. Complete the table of proteins prepared by Genetic engineering ? (3 X 1 = 3)

Protein required for treatment	**Usage**
.....	Treatment of viral diseases
.....	To reduce pain
Somatotropin	.....

PART-III(B)

17.

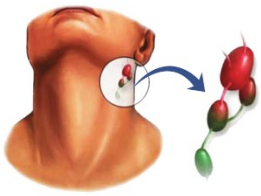

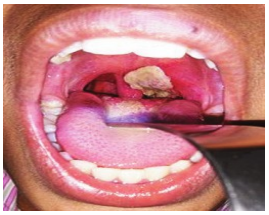

Observe these pictures and answer the following questions : **(3 X 1 = 3)**

a) These pictures indicate a disease. Which is the disease ?
b) Write the name of bacteria that causes this disease ?
c) What are the major symptoms of this disease ?

PART-IV(A)

(Answer any **2** questions)

18.

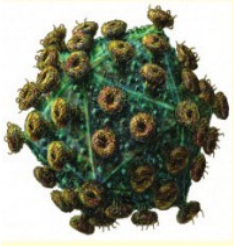

Observe the picture : **(4 X 1 = 4)**

a) Identify the Microorganism ?
b) How does this pathogen affects our immune system ?
c) Write any two methods of transmission of this disease ?

19.

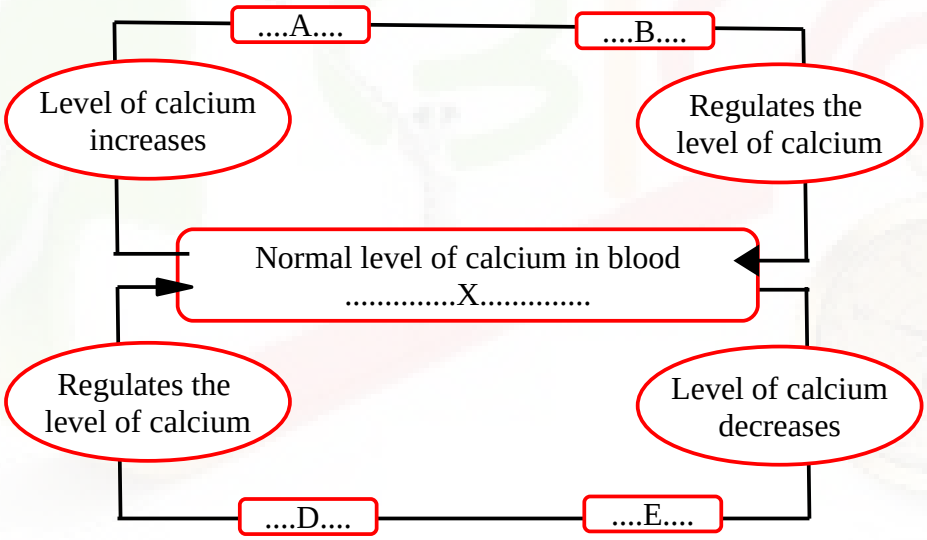

Observe the illustration and answer the questions **(4 X 1 = 4)**

a) What is the normal level of **calcium ('X')** in blood ?
b) Name the glands denoted by '**A**' and '**E**'
c) Name the hormones denoted by '**B**' and '**D**'
d) Write any one function of the hormone '**B**'

20.

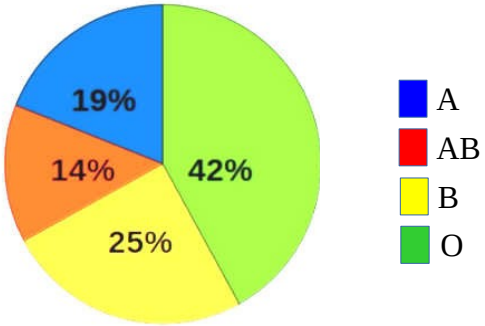

The pie diagram shows the blood group of the people of a particular locality. Analyse it and answer the questions. **(4 X 1 = 4)**

a) What is the percentage of blood group having both the antibodies '**a**' and '**b**' ?
b) What is the percentage of blood group having only the antigen '**B**' ?
c) What is the percentage of blood group having only the antibody '**b**' ?
d) What is the percentage of blood group in which both the antibodies '**a**' and '**b**' are absent ?

PART-IV(B)

(Answer any **1** question)

21.

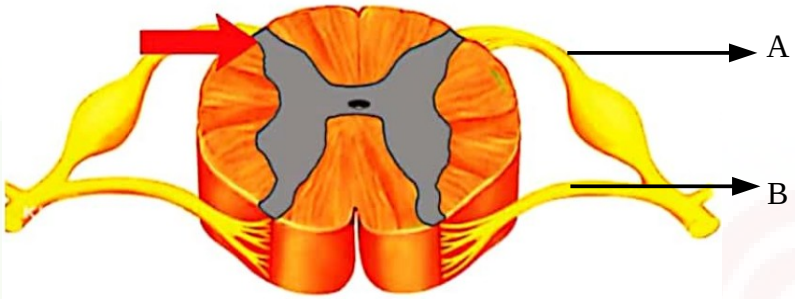

Observe the diagram and answer the following questions : (4)

a) label the parts '**A**' and '**B**' ?
b) Which is the branch of spinal nerve that carry impulses in to the spinal cord ?
c) Which is the tube that seen at middle of spinal cord ?
d) Which is the fluid filled in this part ?

22.

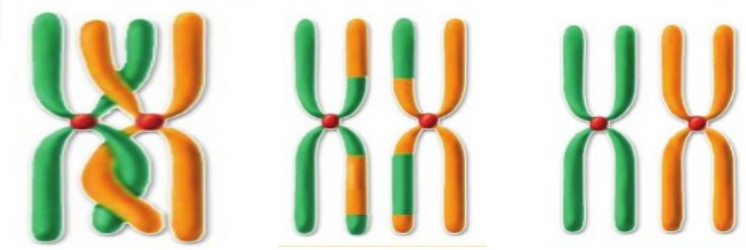

Observe the illustration : (4 X 1 = 4)

a) Identify the process.
b) Re-arrange them in correct order.
c) At which situation this process is taking place ?
d) What is the role of this process in causing variations ?

PART-V

(Answer any **1** question)

23.

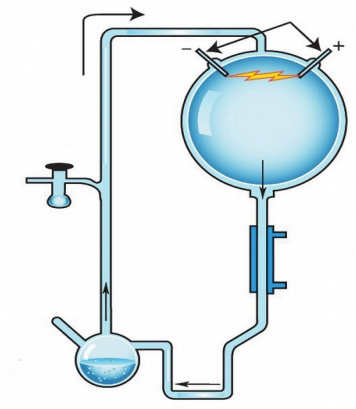

Analyse the experiment setup given below : (5)

a) Who conducted this experiment ?
b) Name four inorganic gasses used in the glass flask ?
c) What type of organic molecules are obtained in the 'U' tube ?
e) Which hypothesis was proved by this experiment ?

24.

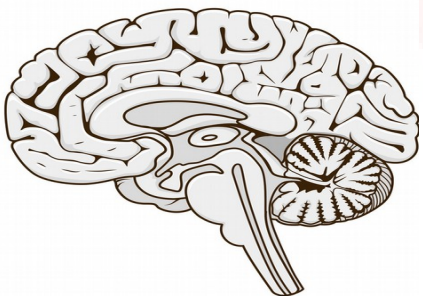

Copy the diagram of Brain and label the following parts by writing their names (5)

a) Part which controls involuntary movements.
b) Part which acts as relay station of impulses.
c) Part that helps in the maintenance of homeostasis.
d) Part that maintain body equilibrium.

****

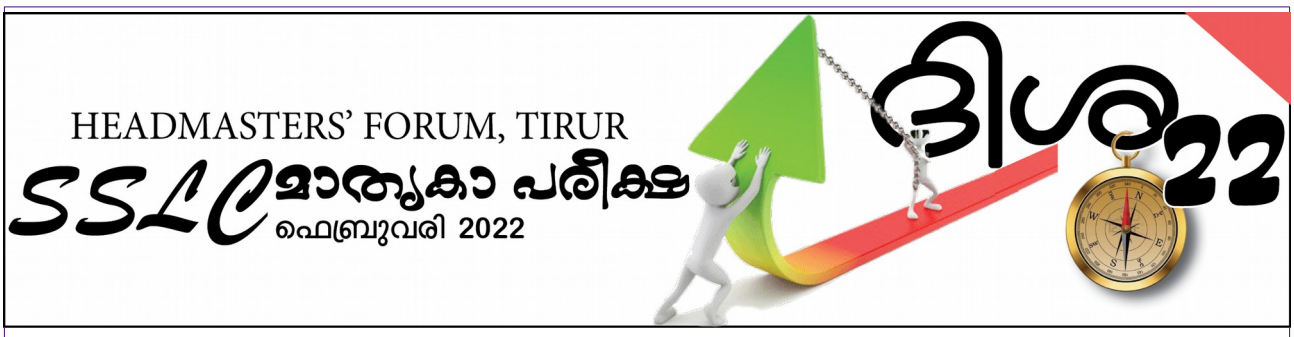

BLUE PRINT

Unit	Type of Questions					Total Questions
	Objective Type (Score-1)	Very Short Answer (Score-2)	Short Answer (Score-3)	Long Answer (Score-4)	Essay Type (Score-5)	
1	1	---	---	1	1	3
2	3	1	1	---	---	5
3	1	---	1	1	---	3
4	1	---	1	1	---	3
5	2	---	1	1	---	4
6	1	---	---	1	---	2
7	---	1	1	---	---	2
8	---	1	---	---	1	2
Total	9	3	5	5	2	24

Weightage to the Units		
Unit	**Score**	**%**
1	10	17
2	8	13
3	8	13
4	8	13
5	9	15
6	5	8.5
7	5	8.5
8	7	12
Total	**60**	**100 %**

Weightage to type of questions		
Questions Type	**Score**	**%**
Objective Type	9	15
Very Short Answer	6	10
Short Answer	15	25
Long Answer	20	33
Essay Type	10	17
Total	**60**	**100 %**