Second Term Evaluation 2017-18

Art, Work, Health and Physical Education

Class: VII **Time: 2 Hours**

Instructions

1. Cool off time 15 minutes. Read all the questions carefully.
2. Write answers for all questions from Work Experience, Health and Physical Education.
3. In Art Education out of four areas (Drawing, Music, Dance, Drama) answer the question from any one area.
4. Questions are given in three sections. You have to answer three sections in three separate papers. Write your name, subject, class number and class.
5. Two hours is allowed for three sections. Take 40 minutes for each section.

Section - 1 - Art Education

Area - Drawing

1. Match the following

Ram Kimkar	Words and Symbols
K.C.S Paniker	Cubism
Vincent Van Gogh	Sculpture
Pablo Picasso	Sunflower

2. It's Summer vacation. Children assembled under the mango tree. Some of them are climbing on the tree. Lekha and Aleena are going on a swing. Amina is busy picking mangoes. Squirrel and different types of birds are also there on the branches of the tree. There are some others who are throwing stones at mangoes.

   - Based on the details given above draw the picture and colour it.

3. What is the difference between wall painting and sketches.

Area - Music

1. The complete form of 'Sa' in Sapthaswaras' is .....
   (Madhyamam, Shadjam, Dhaivatham)
2. Which of the following is the style of singing similiar to that of Sopanam singing.
   (Bhadrakalipattu, Velakalipattu, Kathakali music)
3. Purandara Dasa is the father of .....music.
   (Ravindra Music, Hindusthani Music, Karnatic Music)
4) Classify the following into Western Musical instruments and Oriental musical instru ments.
   (Violin, Veena, Jass, Guittar, Mrudangam, Nadaswaram)
5) Write an appreciation of a lullaby (Cradle song) you have heard in cinema or social media.
6) Both the singer and audience equally enjoy the western music. Give the reasons.

Area - Dance

1. The names of a few famous personalities and the field in which they are famous are given. Match them suitably.

a) Margi Sathi	Bharathanattyam
b) Dr. Padma Subrahmanyam	Kadhakali
c) Kalamandalam Krishnan Nair	Kerala Nadanam
d) Kalamandalam Leelamma	Koodiyattam
c) Guru Gopinath	Mohiniyattam

2. The pictures of a few familiar mudras (with two hands) are given below. Match them properly

a) 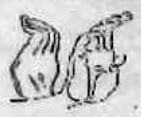

1) Praying

b) 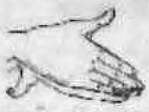

2) taking water

c) 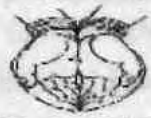

3) Hiding Objects

d) 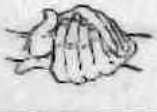

4) Fish

e) 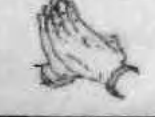

5) Related to snake

3. Your friends are going to present a group dance on Independence Day. What are the things that you will consider to select the best dance group. (mention five indicators)

Area- Drama

A popular song in Malayalam film is given below. This should be presented on stage as a drama.

Read the songs.

അണ്ണാരാക്കണ്ണാവാ പൂവാല
ചങ്ങാത്തം കൂടാൻ വാ
മൂവാണ്ടൻ മാവേൽ വാ വാ
ഒരു പുന്നാര തേൻ കനി താ താ
നങ്ങേലി പശുവിന്റെ പാല്
വെള്ള പിഞ്ഞാണത്തിൽ നിറക്കേകാം....
(അണ്ണാറാക്കണ്ണാവാ)

1. If this song is in a happy situation explain the situation, the scene and the characters
2. According to your imagination what may be the actions they may perform ?
3. Is this song suitable for a sad situation? If not,why? If yes, what would be that situation? Explain the situation, the scenes, and the activities.

Section - 2 - Work Education

Answer all the questions from 1 to 3.

1. Name two products produced by Pineapple preservation.
2. Name two decorative household items made by using Plaster of Paris
3. Which stitch is called Queen of Embroidery?

Answer any four questions from 4 to 8

4. Thickness of GI sheets are mentioned in SWG. What is the full form of SWG?
5. What is budding?
6. Identify the following stiches

A

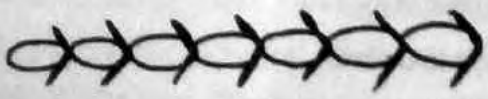

B

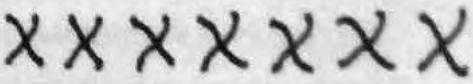

C

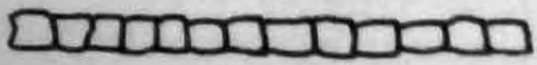

D

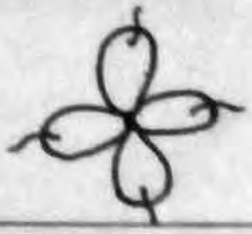

7. Identify the techniques used in the following pictures

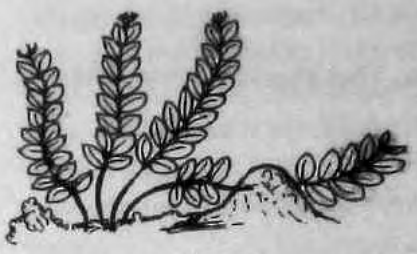

A

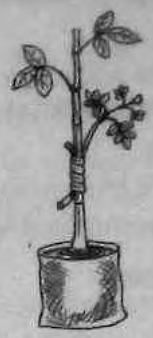

B

8. What are the raw materials required for making bath soap.

Answer any two of the following.

9. Describe the preparation and use of pipe compost with the help of pictures

or

10. Explain the making of a periscope with pictures

Section - 3 - Physical Education

I

1. The person who gives warning to people in beaches and rescues them from danger are called .....

   (Forest guard, Life guard, Fire man, Security guard)

2. Which is the life saving instrument/device found normally in the water transport vehicles.

   (Bandage, Life jacket, First aid box, Parachute)

3. The capacity of the muscles to exert force is called.....

   (speed, muscle strength, energy, flexibility)

4. To protect oneself and save others' life in water, what is the essential thing to be known ?

(Swimming, Running, Cycling, Driving)

II. Answer any four from question No. 5-9

5. What do you mean by breathing capacity ?

6. What are the benefits of practicing padmasanam continuously?

7. Look at the pictures below. Identify the circumstances which are conducive for swimming.

A

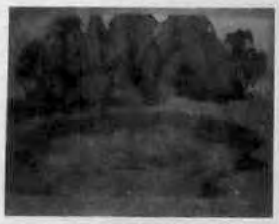

B

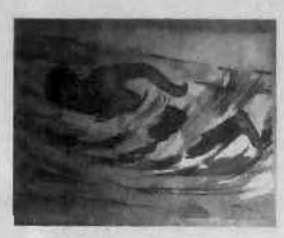

C

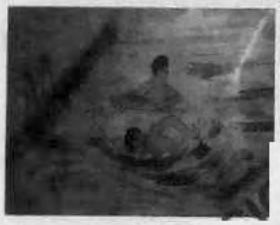

D

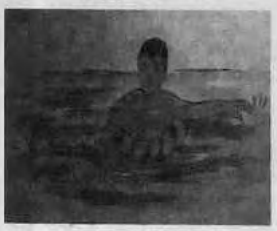

8. What do you mean by Aerobics. What immediate action should be taken to rescue a person from drowning?

III Answer any one from 11-12

10. What are the physical fitness factors related to health.

11. What are the benfits of practicing swimming?