SAMAGRA SHIKSHA KERALA

# INTERBELL STUDENT SUPPORT MATERIAL

## A JOINT VENTURE OF DIET PALAKKAD & SSK

ഇന്റർബെൽ 2.0

3 Chemical Messages for Homeostasis

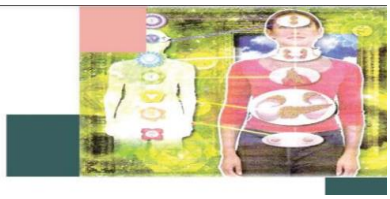

STANDARD: 10

CLASS : 15

BIOLOGY

DATE: 16-08-2021

1) Complete the statement suitably :

"In …(a)…., the specialised part in pancreas two types of cells are found. Of these ...(b)… cells produce insulin".

2) Glucose $\xrightarrow{A}$ Glycogen

a) Which is the hormone indicated as "A"?
b) Write two functions of "A".

3)

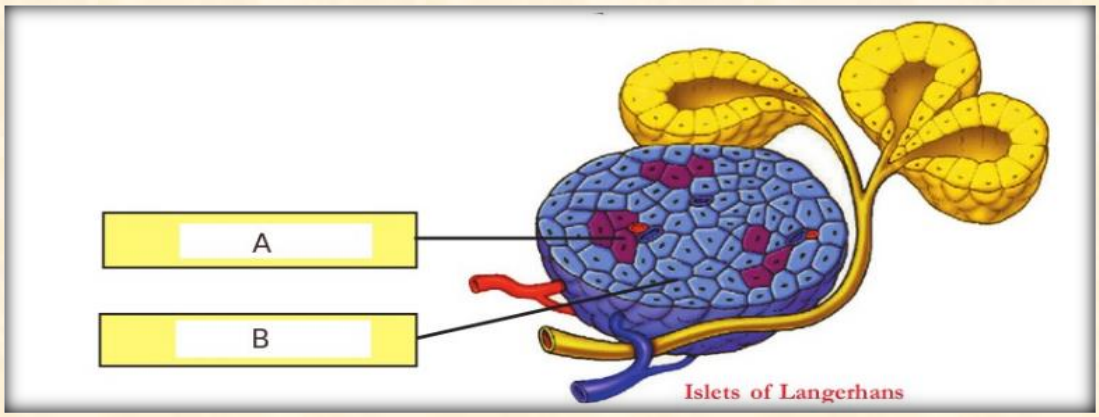

Observe the figure and answer the following questions.

a) Name the cells "A" and "B".
b) Which are the hormones they produce?
c) Write the functions of hormones produced by "A".

4)

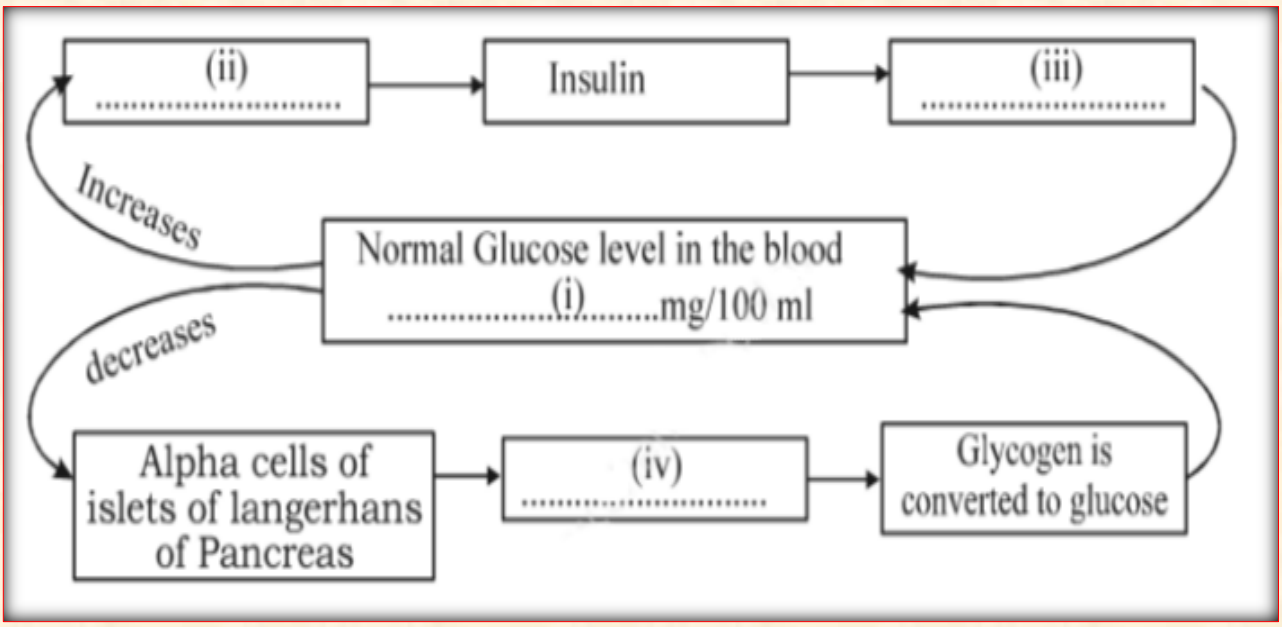

Illustration showing the maintenance of blood glucose level is given below. Analyse the illustration and answer the questions that follow.

a) Complete (i),(ii),(iii) and (iv).
b) How does the deficiency of insulin affect the body?

5.

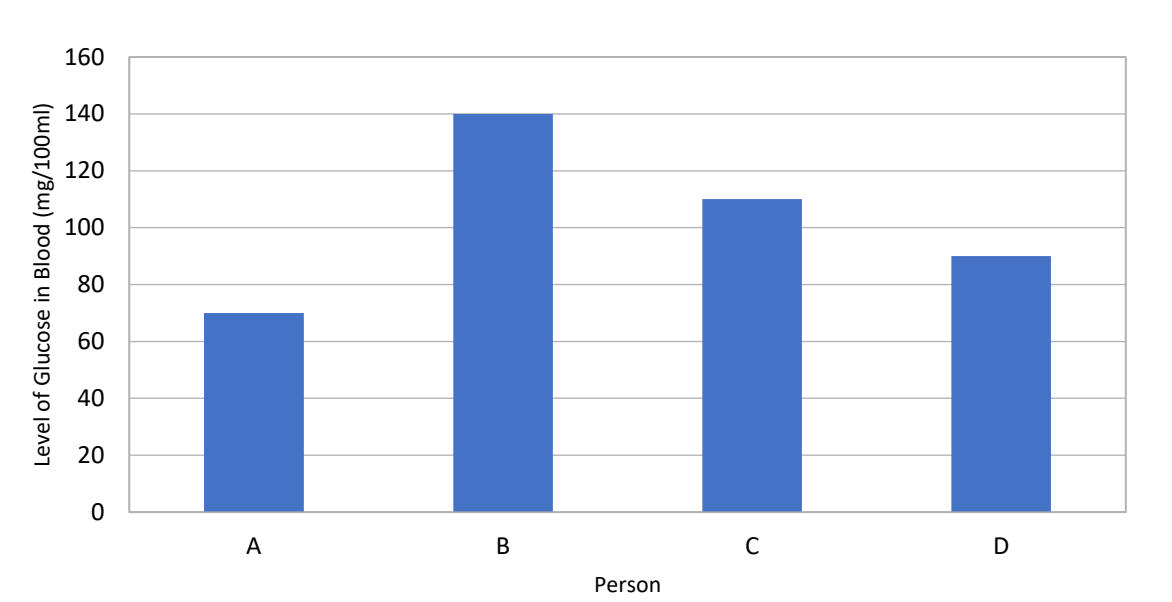

Examine the graph indicating the blood glucose level of different persons before breakfast and answer the following questions.

a) Which person is affected by diabetes?
b) Write the major symptoms of diabetes.
c) Name a test to detect the presence of glucose in urine.

**To watch online biology class 15, Tap on the below image.**

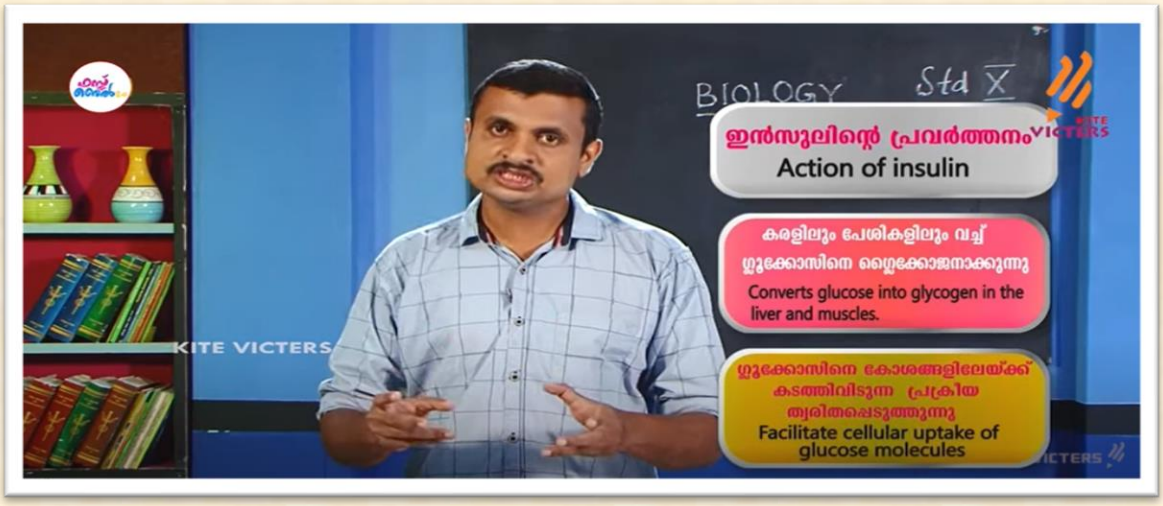


**KITE VICTERS STD-10 BIOLOGY CLASS 15**