BIOLOGY

THIRUVANANTHAPURAM EDUCATIONAL DISTRICT

BWS14 X

Standard X

5. SOLDIERS OF DEFENSE

1.

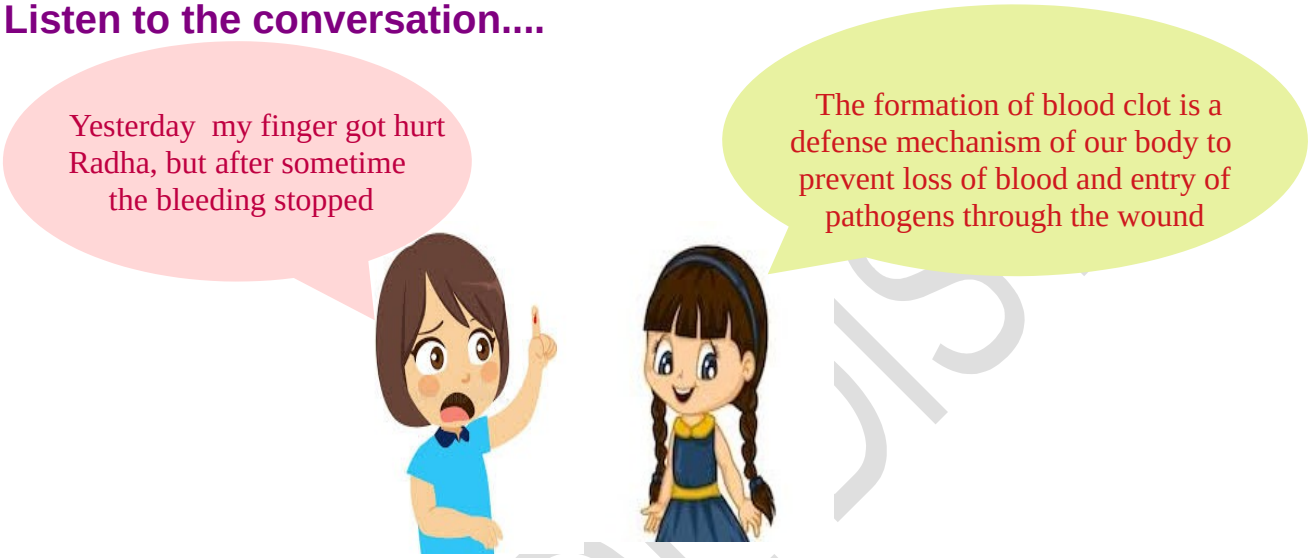

Listen to the conversation....

a. How blood clotting becomes a defense mechanism **?**

b. The changes that take place during blood clotting is given below, arrange them in order.

- Prothrombin in plasma $\xrightarrow[\text{Calcium, Vitamin K}]{\text{Thromboplastin}}$ Thrombin
- Tissues and platelets at the site of the wound degenerate to form the enzyme called Thromboplastin.
- The red blood cells and platelets get entangled in the network of fibrin fibres to form the blood clot.
- Fibrinogen $\xrightarrow{\text{Thrombin}}$ Fibrin fibres

c. Name the vitamin and mineral involved in blood clotting.

2. " A black mole on the right wrist, A scar on the left elbow"

These are the two identification marks given by Anitha a 10th std student.

a. Why did the wound scar remain permanently on her elbow ?

b. The scars do not remain in most cases of wounds. Why **?**

BIOLOGY

3.

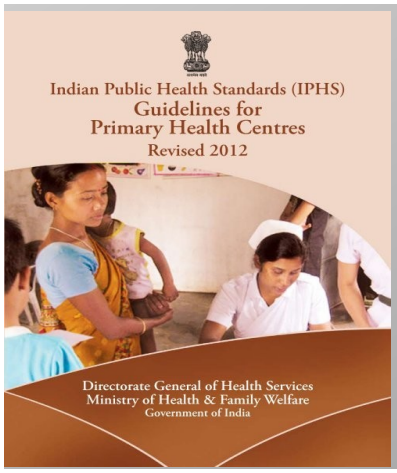

This is a poster seen by Manu during a health centre visit. Analyse the given statement and answer the following questions.

"Fever is a defense mechanism of the body, but the high temperature is dangerous. So better take a doctor's advice.....

a. Why do we take medicines when we have fever? Why should we consult a doctor ?

b. How is the rise in body temperature beneficial to body ?

c. Complete the following flow chart based on this.

Pathogens enter the body.

.....A.....

The chemical substances produced by the white blood cells raises the body temperature.

.....B.....

BIOLOGY

4. a. What is specific defense mechanism **?** Name the blood cells that participate in this. Where are these cells formed ?

b. Complete the following flowchart.

Specific defense mechanism

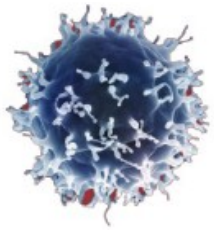

.....A.....

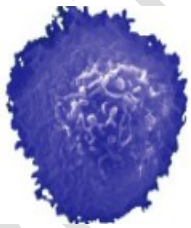

.....B.....

They produce antibodies against the antigens which invade the body

They directly act

* **Destroy the bacteria by disintegrating their cell membrane.**

*.....C.....

*.....D.....

* **Stimulate other defense cells of the body.**

*.....E.....

*.....F.....

BIOLOGY

5.

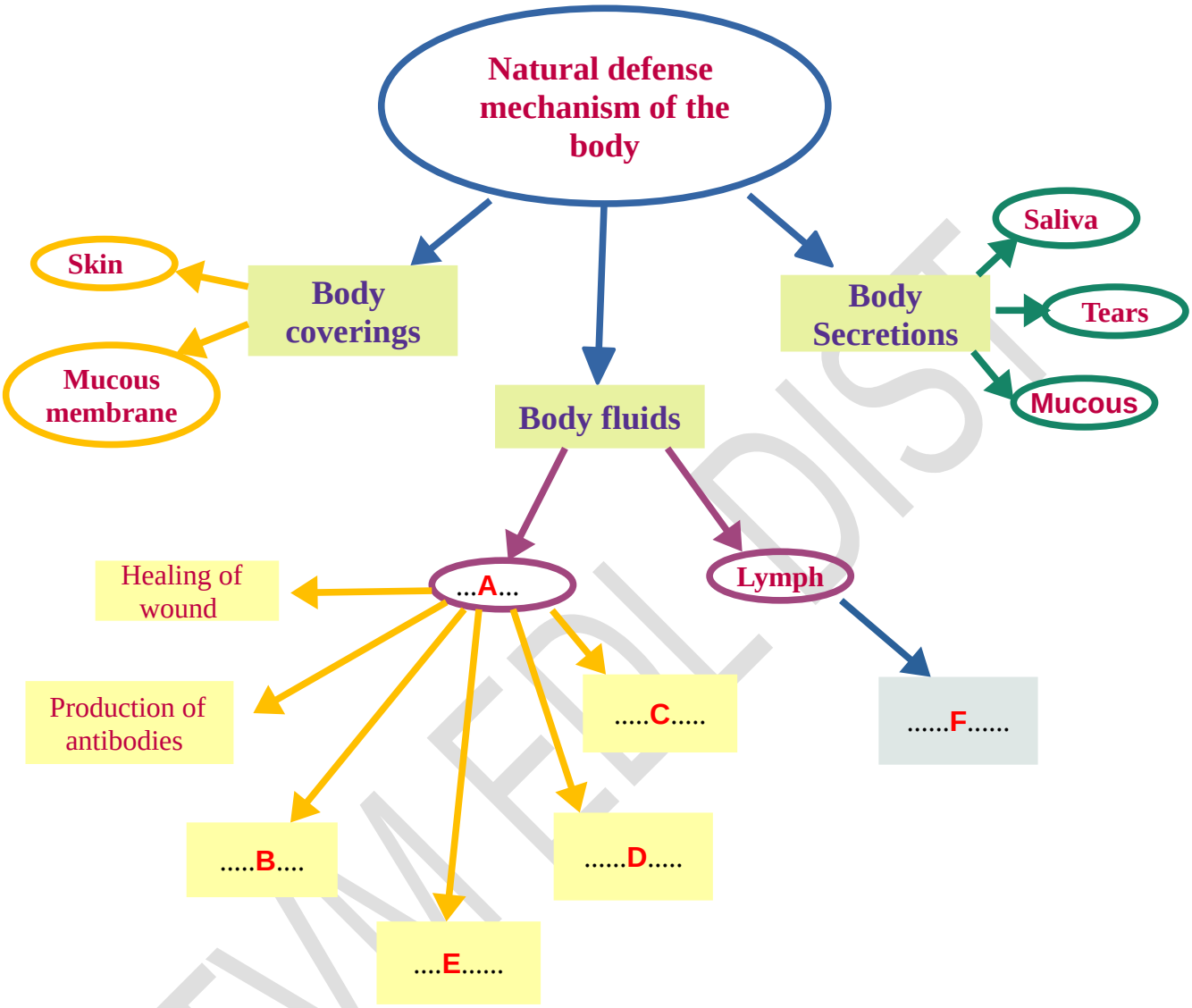

Based on the natural defense mechanism of the body complete the following illustration.

TVM EDI DIST

BIOLOGY

6.

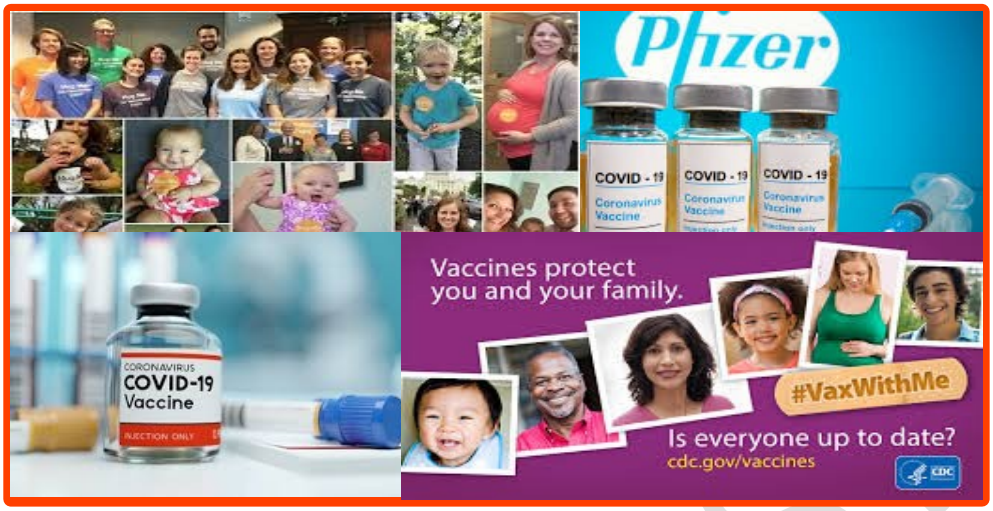

The picture given below shows the importance of immunization.

a. What is immunization **?**

b.

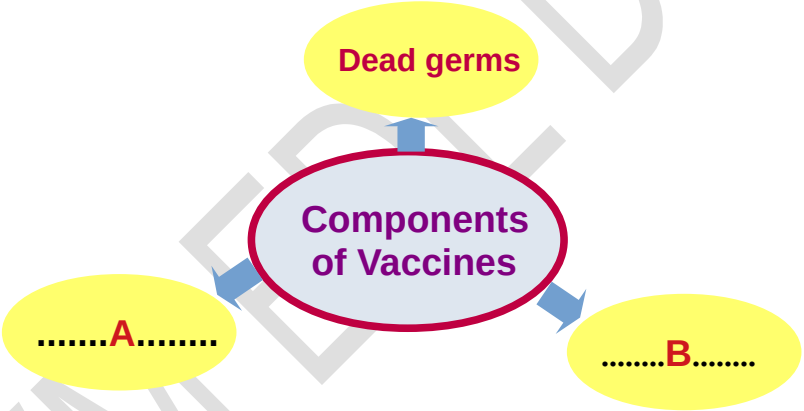

Complete the word sun showing the different components of vaccines.

c. Complete the given table showing the vaccines to be given to a child in time.

Vaccine	Disease
B.C.G	.....(i).....
.....(ii).....	Polio
Pentavalent	.....(iii).....
.....(iv).....	.....(v).....
T.T	.....(vi).....

TVM ED DIST