UNIT&LO:**LANDSCAPE ANALYSIS THROUGH MAPS CONTOUR ANALYSIS**

Class:10	Subject:Social Science	Date26:11.20	Work Sheet No:34	Class link:

1)'A' and 'B' are the pictures of contour lines and the shape of landforms represented by them, What are contour lines?

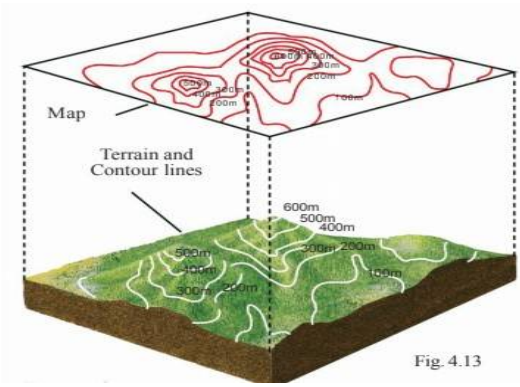

A

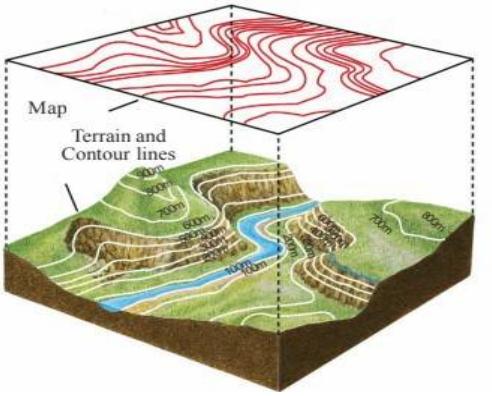

B

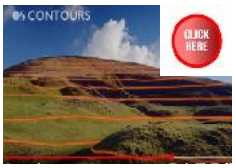

2). A few terms related to contour lines are given below. Define them

a)Contour values .....

b)Contour interval .....

3 What are the things that can be assessed from the contour lines drawn in topographic maps?

A	
B	
C	

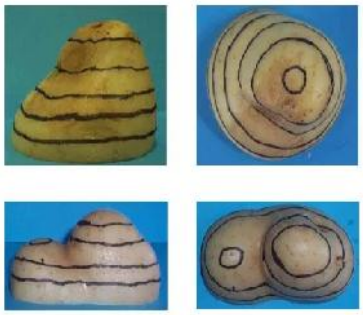

4,Analyse the contour and answer the following questions

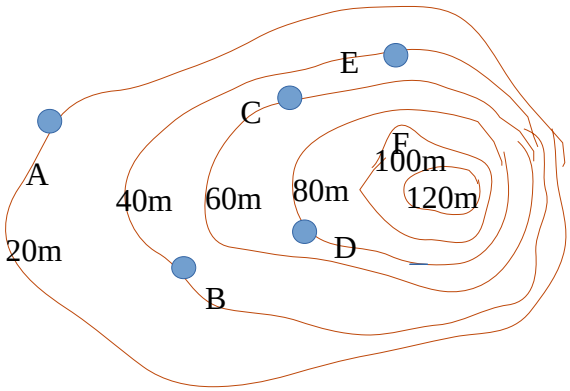

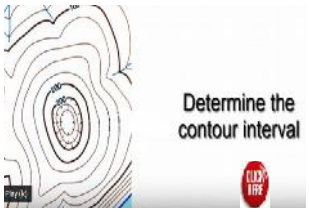

i) What are the contour values?

ii)What is the contour interval?

iii) Which among the following points have approximately the same elevation? Justify your answer

a)C and D

b)D and E

c) B and E

iv) Which side of the contour is more steep?Justify your answer

a)North side

b) South side

c)West side

d)East side

5.

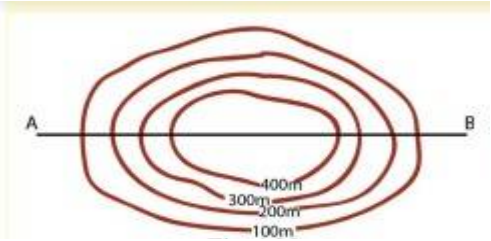

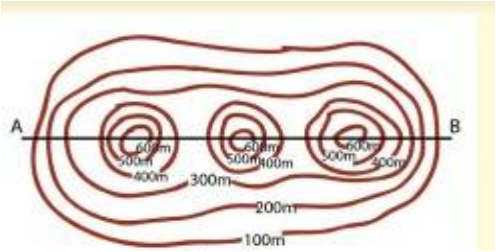

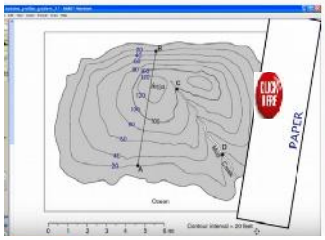

Find the shape of the landforms represented by the following contour patterns

6.

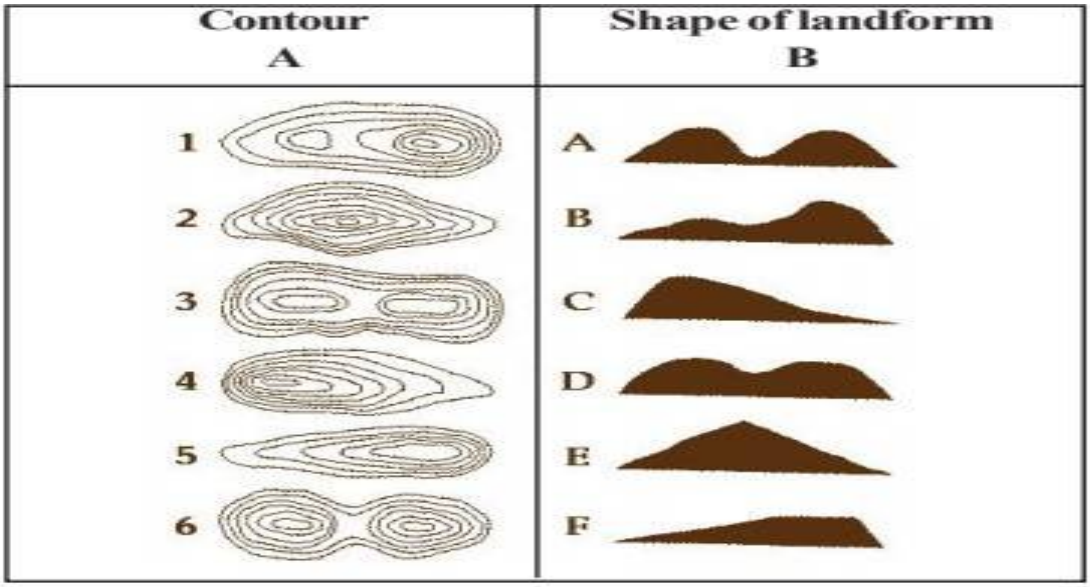

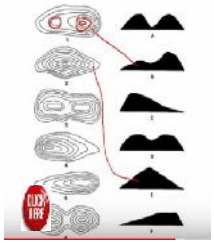

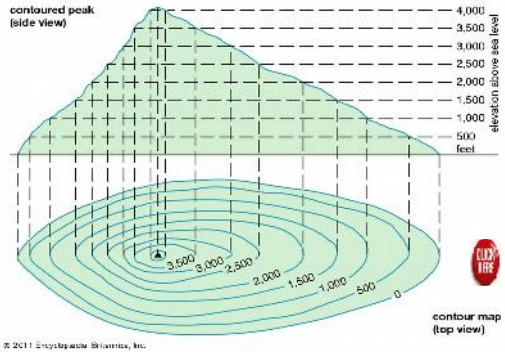

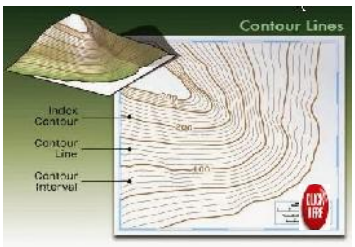

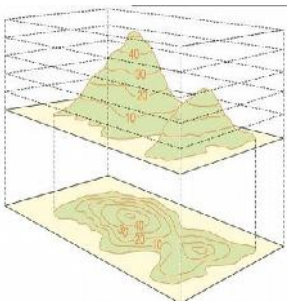

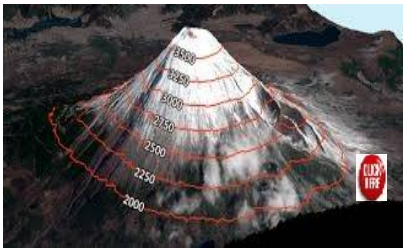

Match the contours in column A with appropriate landform shapes in column B