Class : 10	Subject : Biology	Class 27 (Date : 22/10/2020)	Worksheet No: 27

Chapter 4

Keeping Diseases Away

1. Write any two diseases caused by fungus.

2. Complete the table

Disease	Symptoms	Mode of transmission
Ringworm	_____	_____
_____	Reddish scaly rashes that cause itching	_____

3.

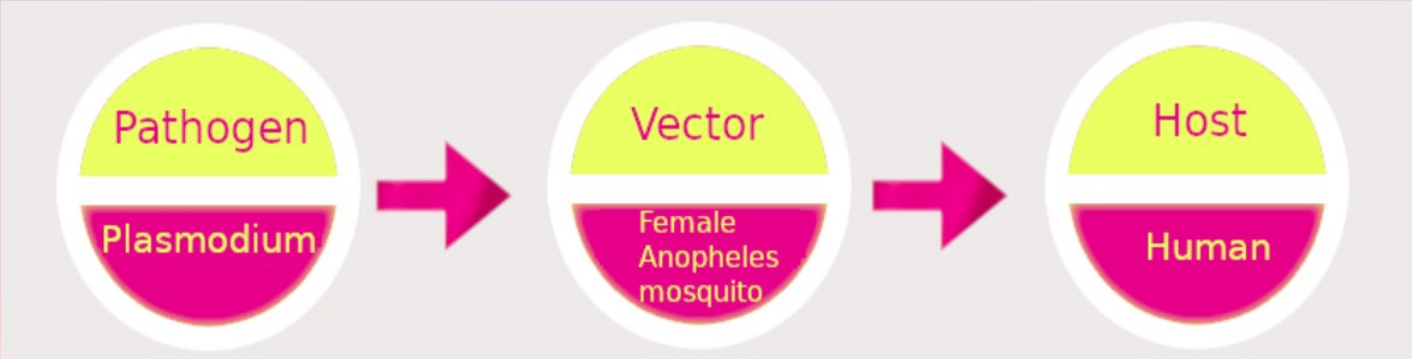

Prepare a note by analysing illustration and information on malaria.

4. Name the pathogen causing Filariasis.

5. What is the significance of observing 'Dry day' in schools and at home?

6. "Diseases are caused only by pathogens". Do you agree with this statement? Explain.

7.

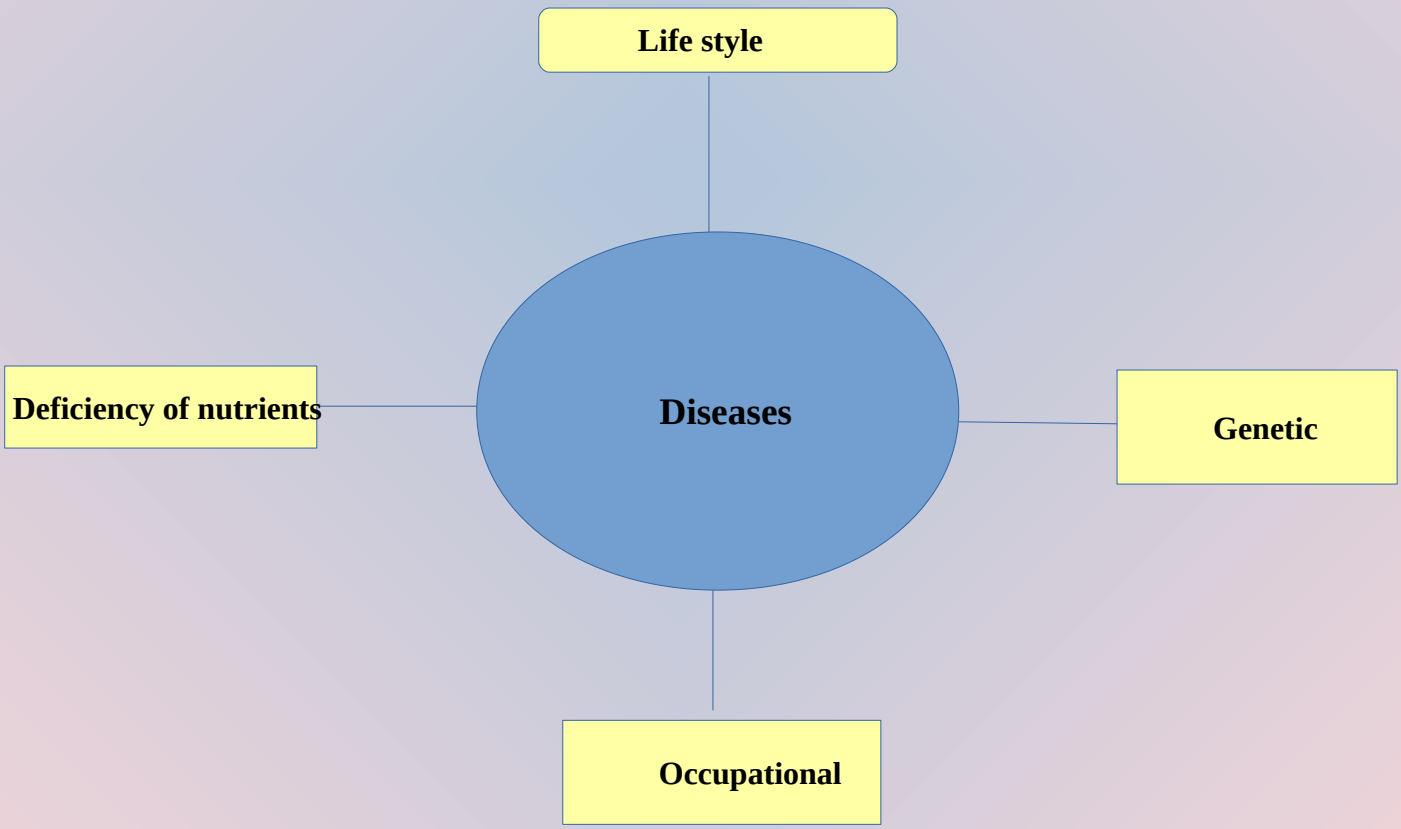

Observe the illustration. Give example of diseases for each category.

8. Haemophilia is an incurable disease. Why ?

9. Why do Haemophilia patients loose blood excessively through minor wounds ?

10. How does the deformity of red blood cells in sickle cell anaemia patients affect their body?

11.

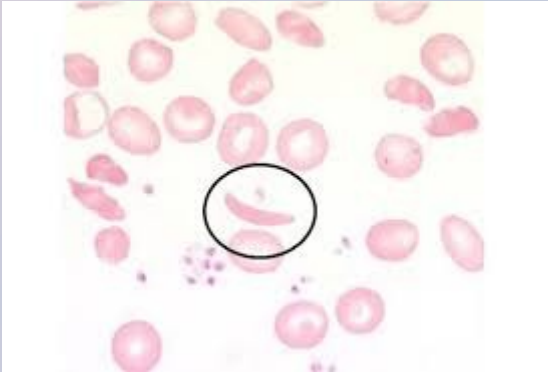

Identify the disease . Prepare short note on it.

To watch the class

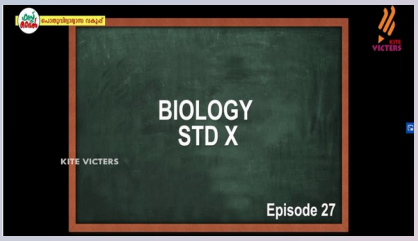