MADE EASY

India's Best Institute for IES, GATE & PSUs

GATE 2018

Civil Engineering

Date of Test 11-02-2018 : Shift -1

Detailed Solutions

- MADE EASY has taken due care in making solutions. If you find any discrepancy/ typo/technical error, kindly share/post your views.
- If you want to contest the answer key given by MADE EASY, kindly post your suggested answer with detailed explanations at www.madeeasy.in
- Students are requested to share their expected marks in GATE 2018.

www.madeeasy.in

Corporate Office: 44-A/1, Kalu Sarai, New Delhi - 110016 | **Ph:** 011-45124612, 9958995830

Delhi | Hyderabad | Noida | Bhopal | Jaipur | Lucknow | Indore | Pune | Bhubaneswar | Kolkata | Patna

GENERAL APTITUDE

Q.1 The temperature T in a room varies as a function of the outside temperature T_0 and the number of persons in the room p, according to the relation $T = K(\theta p + T_0)$, where θ is K are constants. What would be the value of θ given the following data?

T_0	p	T
25	2	32.4
30	5	42.0

(a) 0.8
(b) 1.0
(c) 2.0
(d) 10.0

Ans. (b)

$$32.4 = K(2\theta + 25) \quad \text{...(i)}$$
$$42 = K(5\theta + 30) \quad \text{...(ii)}$$
$$\theta = 1$$

End of Solution

Q.2 "The driver applied the _____ as soon as she approached the hotel where she wanted to take a _____."

The words that best fill the blanks in the above sentence are

(a) brake, break
(b) break, break
(c) brake, brake
(d) break, brake

Ans. (a)

- Brake is a device which is used for stopping or moving a vehicle.
- Break refers to a pause in work or during an activity.

End of Solution

Q.3 Tower A is 90 m tall and tower B is 140 m tall. They are 100 m apart. A horizontal skywalk connects the floors at 70 m in both the towers. If a taut rope connects the top of tower A to the bottom of tower B, at what distance (in meters) from tower A will the rope intersect the skywalk?

Ans. (22.22)

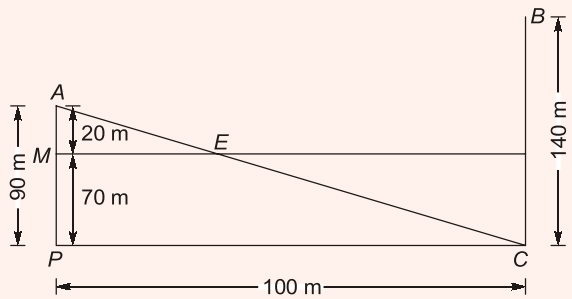

$\Delta AME \approx \Delta APC$

$$\frac{AM}{AP} = \frac{ME}{PC}$$

$$\Rightarrow \quad \frac{20}{90} = \frac{ME}{100}$$

$$\Rightarrow \quad ME = 22.22$$

End of Solution

Q.4 "It is no surprise that every society has had codes of behaviour; however, the nature of these codes is often _____."

The word that best fills the blank in the above sentence is

(a) unpredictable
(b) simple
(c) expected
(d) strict

Ans. (a)

Unpredictable - Contrary word required

End of Solution

Q.5 Hema's age is 5 years more than twice Hari's age. Suresh's age is 13 years less than 10 times Hari's age. If Suresh is 3 times as old as Hema. How old is Hema?

(a) 14
(b) 17
(c) 18
(d) 19

Ans. (d)

Using options (a) and (c) cannot be answer.

As Hema's age = $2n + 5$, where n is a natural number.

$$\left.\begin{array}{l}(2n + 5 \neq 14)\\(2n + 5 \neq 18)\end{array}\right\} \text{for any natural number } n$$

(b) and (d) remains

Let us take Hema's age as option (d) which is 19.

So, Hari's age = 7 and Suresh age = 57

Verifies all condition "answer (d)"

Alternate Method

$$\text{Hema} = 2\ \text{Hari} + 5$$

$$\text{Suresh} = 10\ \text{Hari} - 13 = 3\ \text{Hema}$$

Solving equations.

$$\text{Hari} = 7$$

$$\text{Hema} = 19$$

$$\text{Suresh} = 57$$

End of Solution

Q.6 Consider a sequence of number $a_1, a_2, a_3, \ldots, a_n$ where $a_n = \frac{1}{n} - \frac{1}{n+2}$, for each integer $n > 0$. What is the sum of the first 50 terms?

(a) $\left(1+\frac{1}{2}\right)-\frac{1}{50}$

(b) $\left(1+\frac{1}{2}\right)+\frac{1}{50}$

(c) $\left(1+\frac{1}{2}\right)-\left(\frac{1}{51}+\frac{1}{52}\right)$

(d) $1-\left(\frac{1}{51}+\frac{1}{52}\right)$

Ans. (c)

Sum of series will be

$$\left(1-\frac{1}{3}\right)+\left(\frac{1}{2}-\frac{1}{4}\right)+\left(\frac{1}{3}-\frac{1}{5}\right)\ldots\ldots\left(\frac{1}{48}-\frac{1}{50}\right)+\left(\frac{1}{49}-\frac{1}{51}\right)+\left(\frac{1}{50}-\frac{1}{52}\right)$$

All like terms will cancel out and we will be left with

$$\left(1+\frac{1}{2}\right)-\left(\frac{1}{51}+\frac{1}{52}\right)$$

End of Solution

Q.7 A fruit seller sold a basket of fruits at 12.5% loss. Had he sold it for Rs. 108 more, he would have made a 10% gain. What is the loss in Rupees incurred by the fruit seller?

(a) 48

(b) 52

(c) 60

(d) 108

Ans. (c)

$$12.5\%x + 10\%x = 108$$

$$x = \frac{108}{22.5}$$

So loss $\quad 108 \times \frac{12.5}{22.5} = 60$

End of Solution

Q.8 Each of the letters arranged as below represents a unique from 1 to 9. The letters are positioned in the figure such that (A × B × C), (B × G × E) and (D × E × F) are equal. Which integer among the following choices cannot be represented by the letters A, B, C, D, E, F or G?

A		D
B	G	E
C		F

(a) 4

(b) 5

(c) 6

(d) 9

Ans. (b)

$$A \times B \times C = B \times G \times E = D \times E \times F = 72$$

$$8 \times 9 \times 1 = 9 \times 2 \times 4 = 3 \times 4 \times 6 = 72$$

Any of A, B, C, D, E, F, G cannot be 5.

End of Solution

Q.9 The price of a wire made of a superalloy material is proportional to the square of its length. The price of 10 m length of the wire is Rs. 1600. What would be the total price (in Rs.) of two wires of lengths 4 m and 6 m?

(a) 768 (b) 832
(c) 1440 (d) 1600

Ans. (b)

$$C \propto W^2$$

$$C = kW^2$$

$$\Rightarrow \quad C = k(10)^2 = 100k = 1600 \Rightarrow k = 16$$

$$C_1 = k(4)^2 = 16k$$

$$C_2 = k(6)^2 = 36k$$

Now total cost $= 52k = 52 \times 16 = 832$

End of Solution

Q.10

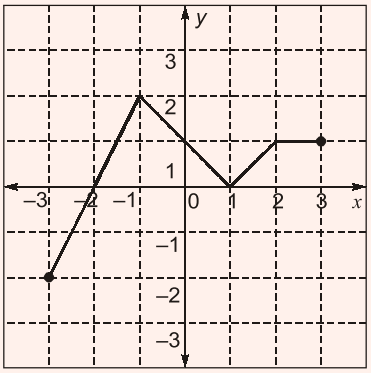

What of the following function(s) in an accurate description of the graph for the range(s) indicated?

(a) $y = 2x + 4$ for $-3 \le x \le -1$ (b) $y = |x - 1|$ for $-1 \le x \le 2$

(c) $y = \left||x| - 1\right|$ for $-1 \le x \le 2$ (d) $y = 1$ for $2 \le x \le 3$

(a) (i), (ii) and (iii) only (b) (i), (ii) and (iv) only
(c) (i) and (iv) only (d) (ii) and (iv) only

Ans. (b)

Put value and verify

(i) $y = 2x + 4$ is true in $-3 \le x \le -1$

On putting $x = -3$, $y = -2$ and $x = -2$, $y = 0$ and $x = -1$, $y = 2$

(ii) $y = |x - 1|$ is also true $(x = -1, y = 2)$, $(x = 0, y = 1)$ and $(x = 1, y = 0)$

(iv) $y = 1$ in $(2 \le x \le 3)$ always true

(i), (ii) and (iv) are true.

End of Solution

Regular and Weekend Classroom Courses for ESE 2019 & GATE 2019

MADE EASY

India's Best Institute for IES, GATE & PSUs

1 YEAR / 2 YEARS PROGRAMME

Regular & Weekend Batches Commencement Dates

Delhi
Regular Batches from 26th Feb, 2018
Weekend Batches from 17th Feb, 2018

Noida
Weekend Batches from 10th Feb, 2018

Indore
Regular Batches from 19th Feb, 2018

Pune
Regular Batches from 12th Feb, 2018

Patna
Regular Batches from 26th Feb, 2018

Lucknow
Regular Batches from 8th Mar, 2018

Hyderabad
Regular Batches from 19th Feb, 2018

Jaipur
Regular Batches from 18th Feb, 2018

Kolkata
Regular Batches from 15th Feb, 2018
Weekend Batches from 24th Feb, 2018

Bhubaneswar
Regular Batches from 15th Feb, 2018

Bhopal
Regular Batches from 15th Feb, 2018

ADMISSION OPEN at all Centres

MADE EASY Centres

Delhi 011-45124612 | Hyderabad 040-66774612 | Noida 0120-6524612 | Jaipur 0141-4024612 | Bhopal 0755-4004612 | Lucknow 09919111168 | Indore 0731-4029612 | Bhubaneswar 0674-6999888, | Pune 020-26058612 | Kolkata 033-68888880 | Patna 0612-2356615

CIVIL ENGINEERING

Q.1

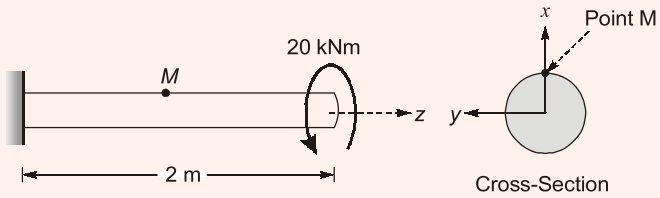

A solid circular beam with radius of 0.25 m and length of 2 m is subjected to a twisting moment of 20 kNm about the *z*-axis at the free end, which is the only load acting as shown in the figure. The stress component τ_{xy} at Point '*M*' in the cross-section of the beam at a distance of 1 m from the fixed end is

(a) 0.0 MPa
(b) 0.51 MPa
(c) 0.815 MPa
(d) 2.0 MPa

Ans. (a)

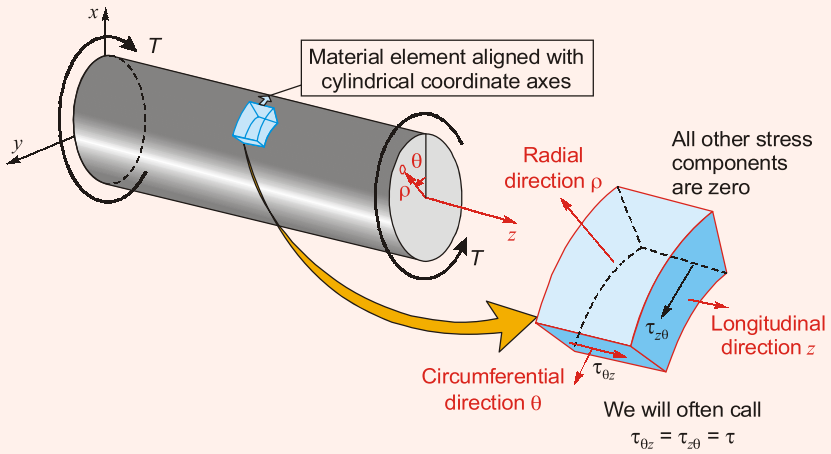

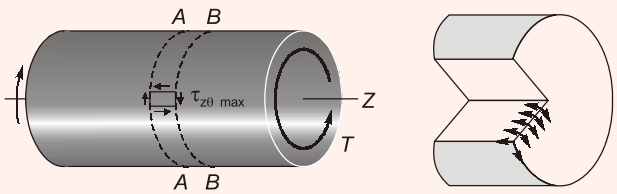

The only non-zero stresses are $\tau_{\theta z} = \tau_{z\theta} = \tau$, if θ is 90° then $\theta = y$

Hence $\tau_{zy} = \tau_{yz} = \tau_{max} = 16T/\pi d^3 = 0.815$ MPa

But in rest of the planes shear stresses are zero, hence, $\tau_{xy} = \tau_{yx} = 0$

End of Solution

Q.2 In a fillet weld, the direct shear stress and bending tensile stress are 50 MPa and 150 MPa, respectively. As per IS 800: 2007, the equivalent stress (in MPa, up to two decimal places) will be _____.

Ans. (173.21)

Direct bending tensile stress,

$$f_a = 150 \text{ MPa}$$

Direct shear stress, $q = 50$ MPa

According to IS 800 : 2007, clause 10.5.10.1.1

The equivalent stress, $f_e = \sqrt{f_a^2 + 3q^2} \le \dfrac{f_u}{\sqrt{3}\,\gamma_{mw}}$

$$f_e = \sqrt{150^2 + 3 \times 50^2} = 173.21 \text{ MPa}$$

$$\Rightarrow \quad f_e \le \frac{f_u}{\sqrt{3}\,\gamma_{mw}} \left(= \frac{400}{\sqrt{3} \times 1.25} = 184.75 \text{ MPa} \right) \quad \text{(Hence OK)}$$

Note: The above check for combination of stresses need not be done for fillet welds where the sum of normal and shear stresses does not exceed f_{wd} [Clause 10.5.10.1.2 (b)].

Thus, $f_a + q = 150 + 50 = 200$ MPa

$f_a + q > f_{wd}$ (= 184.75 MPa)

$\Rightarrow$ $f_e = 173.21$ MPa

Thus, the weld is designed for an equivalent stress of 173.21 MPa.

End of Solution

Q.3 The percent reduction in the bearing capacity of a strip footing resting on sand under flooding condition (water level at the base of the footing) when compared to the situation where the water level is at a depth much greater than the width of footing, is approximately

(a) 0
(b) 25
(c) 50
(d) 100

Ans. (b)

For strip footing on sand (c = 0)

$$q_u = \gamma D_f N_q + 0.5 B \gamma N_\gamma$$

In flooding condition water level rises to base of footing hence IIIrd term unit weight of soil will change and IInd term unit weight will be unaffected.

$$\therefore \quad q_u = \gamma D_f N_q + 0.5 B \gamma' N_\gamma$$

$$\because \quad \gamma' \simeq \frac{1}{2}\gamma_{sat}$$

Hence third term reduced and second term will be same thereby percentage reduction will not be 50%.

According to option approach answer should be 25%.

Note: If water table rises to ground level then both γ will reduce to γ' hence percentage reduction would be approximately 50%.

End of Solution

Q.4 The deformation in concrete due to sustained loading is

(a) creep
(b) hydration
(c) segregation
(d) shrinkage

Ans. (a)

Creep is inelastic deformation with time due to sustained loading.

End of Solution

Q.5

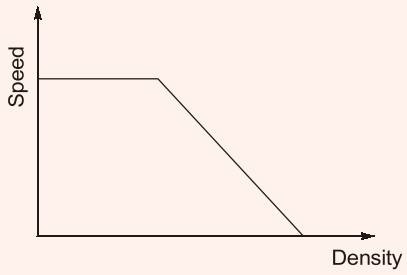

The speed-density relationship for a road section is shown in the figure.

The shape of the flow-density relationship is

(a) piecewise linear
(b) parabolic
(c) initially linear then parabolic
(d) initially parabolic then linear

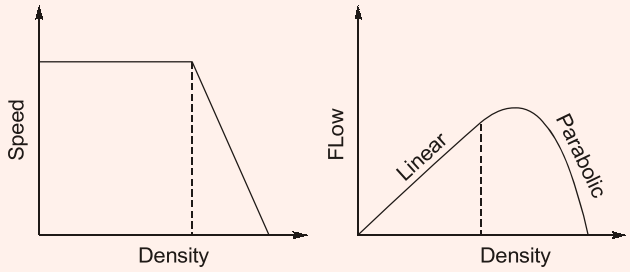

Ans. (c)

End of Solution

Q.6 A steel column of ISHB 350 @ 72.4 kg/m is subjected to a factored axial compressive load of 2000 kN. The load is transferred to a concrete pedestal of grade M20 through a square base plate. Consider bearing of concrete as 0.45 f_{ck}, where f_{ck} is the characteristic strength of concrete. Using limit state method and neglecting the self weight of base plate and steel column, the length of a side of the base plate to be provided is

(a) 39 cm
(b) 42 cm
(c) 45 cm
(d) 48 cm

Ans. (d)

$$\text{Area required for base plate} = \frac{\text{Factored load}}{\text{Bearing capacity of concrete}}$$

$$= \frac{2000 \times 10^3}{0.45 \times 20} = 222222.222 \text{ mm}^2$$

So, side of base plate $= \sqrt{\text{Area}}$

$= 471.4$ mm

$= 47.14$ cm

Since, provided area must be more than required so answer should be 48 cm.

End of Solution

Q.7 For routing of flood in a given channel using the Muskingum method, two of the routing coefficients are estimated as $C_0 = -0.25$ and $C_1 = 0.55$. The value of the third coefficient C_2 would be _____.

Ans. (0.7)

In Muskingum flood routing method $C_0 + C_1 + C_2 = 1$

$\Rightarrow \quad C_2 = 1 - (-0.25) - 0.55 = 0.7$

End of Solution

Q.8 A column of height h with a rectangular cross-section of size $a \times 2a$ has a buckling load of P. If the cross-section is changed to $0.5a \times 3a$ and its height changed to $1.5h$, the buckling load of the redesigned column will be

(a) $\frac{P}{12}$ (b) $\frac{P}{4}$

(c) $\frac{P}{2}$ (d) $\frac{3P}{4}$

Ans. (a)

For column, $$P = \frac{\pi^2 E I_{min}}{L^2}$$

$$= \frac{\pi^2 E\left(\frac{2a \times a^3}{12}\right)}{h^2} = \frac{\pi^2 E a^4}{6h^2}$$

For new column, $$P' = \frac{\pi^2 E\left[\frac{3a \times (0.5a)^3}{12}\right]}{(1.5h)^2}$$

$$= \frac{1}{12} \times \frac{\pi^2 E a^4}{6h^2} = \frac{P}{12}$$

End of Solution

Q.9 Bernoulli's equation is applicable for
(a) viscous and compressible fluid flow
(b) inviscid and compressible fluid flow
(c) inviscid and incompressible fluid flow
(d) viscous and incompressible fluid flow

Ans. (c)

End of Solution

Q.10 The frequency distribution of the compressive strength of 20 concrete cube specimen is given in the table.

f (MPa)	Number of specimens with compressive strength equal to *f*
23	4
28	2
22.5	5
31	5
29	4

If μ is the mean strength of the specimens and σ is the standard deviation, the number of specimens (out of 20) with compressive strength less than $\mu - 3\sigma$ is _____.

Ans. (0)

Average strength,

$$\mu = \frac{(4\times 23)+(2\times 28)+(5\times 22.5)+(5\times 31)+(4\times 29)}{20} = 26.575 \text{ MPa}$$

$$\sigma = \sqrt{\frac{\Sigma(\mu - f)^2}{n-1}}$$

$$= \sqrt{\frac{(26.575-23)^2\times 4+(26.575-28)^2\times 2+(26.575-22.5)^2\times 5 +(26.575-31)^2\times 5+(26.575-29)^2\times 4}{(20-1)}} = 3.7$$

Now, $\mu - 3\sigma = 26.575 - 3 \times 3.7 = 15.48$

Thus, no specimen is having compressive strength less than $\mu - 3\sigma$.

End of Solution

Q.11 The width of a square footing and the diameter of a circular footing are equal. If both the footings are placed on the surface of sandy soil, the ratio of the ultimate bearing capacity of circular footing to that of square footing will be

(a) $\frac{4}{3}$
(b) 1
(c) $\frac{3}{4}$
(d) $\frac{2}{3}$

Ans. (c)

Footing placed on surface

$\therefore$ $D_f = 0$

For square footing, $q_u = CN_c + \gamma D_f N_q + 0.4B\gamma N_\gamma$

For circular footing, $q_u = CN_c + \gamma D_f N_q + 0.3B\gamma N_\gamma$

For sandy soil, $C = 0$

$$\text{Ratio } \frac{(q_u)_{circular}}{(q_u)_{square}} = \frac{3}{4}$$

End of Solution

Q.12 In a shrinkage limit test, the volume and mass of a dry soil pat are found to be 50 cm^3 and 88 g. respectively. The specific gravity of the soil solids is 2.71 and the density of water is 1 g/cc. The shrinkage limit (in % up to two decimal places) is _____.

Ans. (19.90)

Dry soil mass = 88 gm

Volume of dry soil = 50 cc

Dry density of soil mass,

$$\rho_d = \frac{M_d}{V_d} = \frac{88}{50} \text{ gm/cc}$$

$\because$ Shrinkage limit, $$w_s = \frac{1}{R} - \frac{1}{G} = \frac{1}{(\rho_d / \rho_w)} - \frac{1}{G}$$

$$w_s = \frac{\rho_w}{\rho_d} - \frac{1}{G} = \frac{1}{1.76} - \frac{1}{2.71} = 0.1990 = 19.90\%$$

End of Solution

Q.13 A core cutter of 130 mm height has inner and outer diameters of 100 mm and 106 mm. respectively. The area ratio of the core cutter (in %, up to two decimal places) is _____.

Ans. (12.36)

$$\text{Area ratio} = \frac{A_{outer} - A_{inner}}{A_{inner}} \times 100 = \frac{\frac{\pi}{4}D_0^2 - \frac{\pi}{4}D_i^2}{\frac{\pi}{4}D_i^2} \times 100$$

$$= \frac{\frac{\pi}{4}(106)^2 - \frac{\pi}{4}(100)^2}{\frac{\pi}{4}(100)^2} \times 100 = 12.36\%$$

End of Solution

Q.14 Two rectangular under-reinforced concrete beam sections X and Y are similar in all aspects except that the longitudinal compression reinforcement in section Y is 10% more. Which one of the following is the correct statement?

(a) Section X has less flexural strength and is less ductile than section Y
(b) Section X has less flexural strength but is more ductile than section Y
(c) Section X and Y have equal flexural strength but different ductility
(d) Sections X and Y have equal flexural strength and ductility.

Ans. (a)

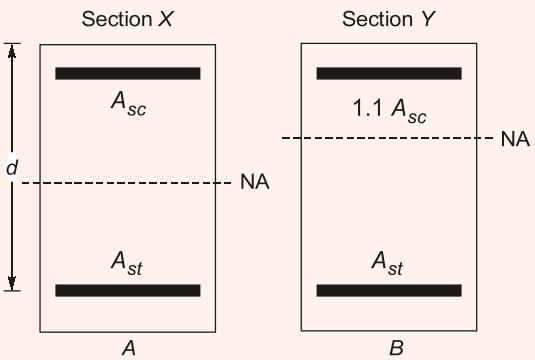

Due to presence of more compression steel in section Y, NA of section of Y is above than as of X. It means Y is more under-reinforced than X so ductility of Y is more. Since compression steel of Y is more so flexure resistance of X is less than as of Y.

End of Solution

Q.15 At the point $x = 0$, the function $f(x) = x^3$ has
(a) local maximum
(b) local minimum
(c) both local maximum and minimum
(d) neither local maximum nor local minimum

Ans. (d)

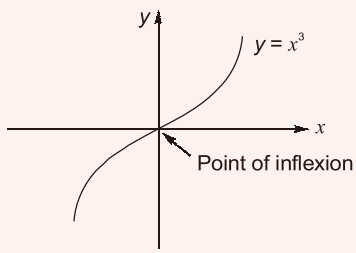

$$f(x) = x^3 \text{ at } x = 0$$

At $x = 0$, the function $y = x^3$ has neither minima nor maxima.

End of Solution

Q.16 A well-designed signalized intersection is one in which the
(a) crossing conflicts are increased
(b) total delay is minimized
(c) cycle time is equal to the sum of red and green times in all phases
(d) cycle time is equal to the sum of red and yellow times in all phases

Ans. (b)

End of Solution

Q.17 A flow field is given by $u = y^2$, $v = -xy$, $w = 0$. Value of the z-component of the angular velocity (in radians per unit time, up to two decimal places) at the point (0, –1,1) is _____.

Ans. (1.5)

$$\omega_z = \frac{1}{2}\left[\frac{\partial v}{\partial x} - \frac{\partial u}{\partial y}\right]$$

$$= \frac{1}{2}\left[\frac{\partial}{\partial x}(-xy) - \frac{\partial}{\partial y}(y)^2\right]$$

$$= \frac{1}{2}[-y - 2y]$$

$$= -\frac{3y}{2}$$

At point (0, –1, 1) $\omega_z = -\frac{3}{2} \times -1 = 1.50$ rad/s

Note: Since the density variation is not given continuity equation of incompressible flow can not be applied directly to check the possibility of flow.

End of Solution

Q.18 A bitumen sample has been graded as VG30 as per IS : 73-2013. The '30' in the grade means that

(a) penetration of bitumen at 25°C is between 20 and 40
(b) viscosity of bitumen at 60°C is between 2400 and 3600 Poise
(c) ductility of bitumen at 27°C is more than 30 cm
(d) elastic recovery of bitumen at 15°C is more than 30%

Ans. (b)

End of Solution

Q.19 The Le Chatelier apparatus is used to determine

(a) compressive strength of cement
(b) fineness of cement
(c) setting time of cement
(d) soundness of cement

Ans. (d)

Le Chatelier Apparatus is used to determine the soundness of cement as per IS code 4031 (part 3); this cement testing procedure is called Le Chatelier test for determining the unsoundness properties of cement due to presence of "free lime".

End of Solution

Q.20 A city generates 40 × 10^6 kg of municipal solid waste (MSW) per year, out of which only 10% is recovered/recycled and the rest goes to landfill. The landfill has a single lift of 3 m height and is compacted to a density of 550 kg/m^3. If 80% of the landfill is assumed to be MSW, the landfill area (in m^2, up to one decimal place) required would be _____.

Ans. (27272.7)

Total weight generated by city = 40×10^6 kg/year

Weight of MSW going into landfill

$= 0.9 \times 40 \times 10^6$ kg/year

$= 36 \times 10^6$ kg/year

Compacted density = 550 kg/m^3

Compacted volume of MSW

$$= \frac{36 \times 10^6 \text{ kg/year}}{550 \text{ kg/m}^3} = 65454.5454 \text{ m}^3\text{/year}$$

Total landfill volume = Volume of MSW + Volume of cover

Given, Volume of MSW = 0.8 × Total landfill volume

∴ Volume of cover = 0.2 × Total landfill volume

$$\therefore \text{ Total landfill volume} = \frac{65454.5454}{0.8} \text{ m}^3\text{/year} = 81818.18175 \text{ m}^3\text{/year}$$

Height of landfill = 3 m

$$\therefore \text{ Area of landfill} = \frac{81818.18175}{3} = 27272.7 \text{ m}^2\text{/year}$$

End of Solution

Q.21 There are 20,000 vehicles operating in a city with an average annual travel of 12,000 km per vehicle. The NO_x emission rate is 2.0 g/km per vehicle. The total annual release of NO_x will be

(a) 4,80,000 kg
(b) 4,800 kg
(c) 480 kg
(d) 48 kg

Ans. (a)

Total no. of kms. travelled by all the vehicles

$= 20000 \times 12000$ km $= 24 \times 10^7$ km

Total NO_x emission $= 2$ g/km $\times 24 \times 10^7$ km

$= 48 \times 10^7$ g

$= 48 \times 10^4$ kg

End of Solution

Q.22 For the given orthogonal matrix Q,

$$Q = \begin{bmatrix} \frac{3}{7} & \frac{2}{7} & \frac{6}{7} \\ -\frac{6}{7} & \frac{3}{7} & \frac{2}{7} \\ \frac{2}{7} & \frac{6}{7} & -\frac{3}{7} \end{bmatrix}$$

The inverse is

(a) $\begin{bmatrix} \frac{3}{7} & \frac{2}{7} & \frac{6}{7} \\ -\frac{6}{7} & \frac{3}{7} & \frac{2}{7} \\ \frac{2}{7} & \frac{6}{7} & -\frac{3}{7} \end{bmatrix}$

(b) $\begin{bmatrix} -\frac{3}{7} & -\frac{2}{7} & -\frac{6}{7} \\ \frac{6}{7} & -\frac{3}{7} & -\frac{2}{7} \\ -\frac{2}{7} & -\frac{6}{7} & \frac{3}{7} \end{bmatrix}$

(c) $\begin{bmatrix} \frac{3}{7} & -\frac{6}{7} & \frac{2}{7} \\ \frac{2}{7} & \frac{3}{7} & \frac{6}{7} \\ \frac{6}{7} & \frac{2}{7} & -\frac{3}{7} \end{bmatrix}$

(d) $\begin{bmatrix} -\frac{3}{7} & \frac{6}{7} & -\frac{2}{7} \\ -\frac{2}{7} & -\frac{3}{7} & -\frac{6}{7} \\ -\frac{6}{7} & -\frac{2}{7} & \frac{3}{7} \end{bmatrix}$

Ans. (c)

$$|Q| = \frac{3}{7}\left(-\frac{9}{49}-\frac{12}{49}\right)-\frac{2}{7}\left(\frac{18}{49}-\frac{4}{49}\right)+\frac{6}{7}\left(\frac{-36}{49}-\frac{6}{49}\right) = -1$$

$$\text{Adj. } Q = \begin{bmatrix} -\frac{21}{49} & \frac{42}{49} & -\frac{14}{49} \\ -\frac{14}{49} & -\frac{21}{49} & -\frac{42}{49} \\ -\frac{42}{49} & -\frac{14}{49} & \frac{21}{42} \end{bmatrix}$$

$$\therefore \quad Q^{-1} = \frac{Adj\,Q}{|Q|} = \begin{bmatrix} \frac{3}{7} & -\frac{6}{7} & \frac{2}{7} \\ \frac{2}{7} & \frac{3}{7} & \frac{6}{7} \\ \frac{6}{7} & \frac{2}{7} & -\frac{3}{7} \end{bmatrix}$$

Or $\because$ Q is orthogonal

$$\therefore \quad Q^{-1} = Q^T$$

End of Solution

Q.23 A 10 m wide rectangular channel carries a discharge of 20 m^3/s under critical condition. Using g = 9.81 m/s^2, the specific energy (in m, up to two decimal places) is _____

Ans. (1.11)

$$E_c = \frac{3}{2}y_c$$

$$y_c = \left(\frac{q^2}{g}\right)^{1/3}$$

Here, $q = \frac{20}{10} = 2$

$\Rightarrow$ $E_c = \frac{3}{2}\left(\frac{2^2}{9.81}\right)^{1/3} = 1.11\text{ m}$

End of Solution

Q.24 A 1:50 model of a spillway is to be tested in the laboratory. The discharge in the prototype spillway is 1000 m^3/s. The corresponding discharge (in m^3/s up to two decimal places) to be maintained in the model, neglecting variation in acceleration due to gravity, is _____.

Ans. **(0.06)**

Froude law is valid

$$Q_r = L_r^{2.5}$$

$$\frac{Q_m}{Q_p} = \left(\frac{1}{50}\right)^{2.5}$$

$$\frac{Q_m}{1000} = \left(\frac{1}{50}\right)^{2.5}$$

$$Q_m = 0.0566\text{ m}^3/\text{s}$$

So, $Q_m \simeq 0.06\text{ m}^3/\text{s}$

End of Solution

Q.25 Which one of the following matrices is singular?

(a) $\begin{bmatrix} 2 & 5 \\ 1 & 3 \end{bmatrix}$ (b) $\begin{bmatrix} 3 & 2 \\ 2 & 3 \end{bmatrix}$

(c) $\begin{bmatrix} 2 & 4 \\ 3 & 6 \end{bmatrix}$ (d) $\begin{bmatrix} 4 & 3 \\ 6 & 2 \end{bmatrix}$

Ans. **(c)**

Option (a): $|A| = 6 - 5 = 1$

Option (b): $|A| = 9 - 4 = 5$

Option (c): $|A| = 12 - 12 = 0$

Option (d): $|A| = 8 - 18 = -10$

Hence matrix (c) is singular.

End of Solution

MADE EASY

India's Best Institute for IES, GATE & PSUs

ESE-2018 Mains Batches

Conventional Questions Practice Program + Mains Offline Test Series

Mains batches are exclusively designed for practice of conventional questions for ESE-2018. Although the syllabus of ESE pre & mains is well covered in classroom course, but still interested candidates can enroll in these batches to develop additional skills in order to excel in main examination. The approach followed in these batches are very beneficial to improve answer writing skills and special emphasis is given on presentation of answers. These batches are supplemented by well-designed ESE-2018 mains offline test series as per UPSC-QCAB pattern.

Key Features

- Very useful to develop numerical solving approach & improving writing skills.
- Discussion on probable questions.
- Helps to develop step by step question solving approach.
- Comprehensive and in-depth discussion on collection of conventional questions, thus strengthening fundamental concepts.
- Special focus on improving answer layout specially for theory questions.
- Classes will be delivered by senior faculties.
- **Updated Mains workbook for every subject having varied practice question sets (unsolved and solved).**
- Test series will be conducted on every Sunday in synchronisation with the syllabus taught in classes.

Batch Details

COURSE DURATION	CLASS DURATION	TEST SERIES
70 to 80 days | 250-300 hours	5-6 days a week and 6-7 hours a day	Every Sunday evening

Streams	Centre (Delhi)	Batch Type	Date	Timings
ME	Ghitorni Centre	Regular	5th March, 2018	7:30 AM to 1:30 PM
CE	Kalu Sarai	Regular	Batches Commencing from 25th February, 2018	7:30 AM to 1:30 PM
EE	Kalu Sarai (Choudhary House)	Regular		7:30 AM to 1:30 PM
E & T	Lado Sarai Centre	Regular		7:30 AM to 1:30 PM

Program	Commencing Date	Ex. MADE EASY Students (Enrolled in Postal, Rank Improvement, Conventional, GS, Post-GATE, GATE, I+G+P Batches)	Non MADE EASY students
Mains Exclusive Batch Inclusive of Mains Classroom Test Series for ESE-2018	25th February, 2018	₹ 12,500	₹ 16,500
Mains Test Series (Offline/Online)	18th March, 2018	₹ 2,000	₹ 3,000

ADMISSION OPEN

44-A/1, Kalu Sarai, Sarvapriya Vihar, New Delhi - 110016

Documents Required

- 2 Photographs + Valid photo ID proof
- Ex MADE EASY students should produce their MADE EASY ID card

011-45124612

www.madeeasy.in

Note : These batches will be conducted at Delhi centre only

Q.26 A waste activated sludge (WAS) is to be blended with green waste (GW). The carbon (C) and nitrogen (N) contents, per kg of WAS and GW on dry basis are given in the table.

Parameter	*WAS*	*GW*
Carbon (g)	54	360
Nitrogen (g)	10	6

The ratio of WAS to GW required (up to two decimal places) to achieved a blended C:N ratio of 20:1 on dry basis is _____.

Ans. **(1.64)**

Let 20 kg of C and 1 kg of N is required

Let x kg of WAS is taken

$\therefore$ Carbon in x kg = 0.054 x kg

Nitrogen in x kg = 0.010 x kg

Let y kg of GW is taken

$\therefore$ Carbon in y kg = 0.360 y kg

Nitrogen in y kg = 0.006 y kg

Total Carbon,

$$0.054x + 0.36\,y = 20 \text{ kg} \quad \text{...(i)}$$

Total Nitrogen,

$$0.01x + 0.006\,y = 1 \text{ kg} \quad \text{...(ii)}$$

$$x = 73.26 \text{ kg}$$

$$y = 44.566 \text{ kg}$$

$$\therefore \quad \frac{x}{y} = \frac{\text{WAS}}{\text{GW}} = 1.6438 \simeq 1.64$$

End of Solution

Q.27 Variation of water depth (y) in a gradually varied open channel flow is given by the first order differential equation

$$\frac{dy}{dx} = \frac{1 - e^{-\frac{10}{3}\ln(y)}}{250 - 45e^{-3\ln(y)}}$$

Given initial conditions: $y(x = 0) = 0.8$ m. The depth (in m, up to three decimal places) of flow at a downstream section at $x = 1$ from one calculation step of Single Step Euler Method is _____.

Ans. (0.793)

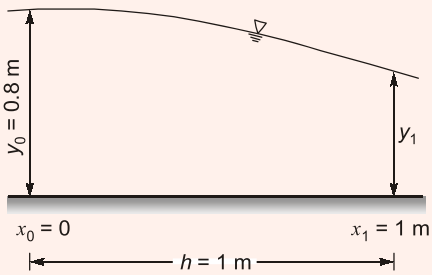

$$\frac{dy}{dx} = \frac{1-e^{-\frac{10}{3}\ln y}}{250-45e^{-3\ln y}}$$

$$y_1 = y_0 + hf(x_0, y_0)$$

$$\Rightarrow \quad y_1 = 0.8 + 1\left[\frac{1-e^{-\frac{10}{3}\ln 0.8}}{250-45e^{-3\ln 0.8}}\right]$$

$$= 0.8 + 1\left(\frac{-1.1039}{162.109}\right)$$

$$= 0.793 \text{ m}$$

End of Solution

Q.28 A rapid sand filter comprising a number of filter beds is required to produce 99 MLD of potable water. Consider water loss during backwashing as 5%, rate of filtration as 6.0 m/h and length to width ratio of filter bed as 1.35. The width of each filter bed is to be kept equal to 5.2 m. One additional filter bed is to be provided to take care of break-down repair and maintenance. The total number of filter beds required will be

(a) 19 (b) 20
(c) 21 (d) 22

Ans. (c)

Total water to be filtered = 99 × 1.05 MLD = 103.95 MLD
(Addition of 5% to be used for backwashing)

$$\frac{L}{B} = 1.35 \qquad \text{where } B = 5.2 \text{ m}$$

$\therefore$ $L = 7.02$ m

$\therefore$ Surface area of each filter = 36.504 m^2

$$\text{Total surface area required} = \frac{\text{Discharge through filter}}{\text{Rate of filtration}} = \frac{103.95\times10^3}{6\times24} = 721.875 \text{ m}^2$$

Total no. of working units required

$$= \frac{721.875}{36.504} = 19.77 \text{ filters} = 20 \text{ filters}$$

1 unit is to added as standby, thus total no. of units required = 21

End of Solution

Q.29

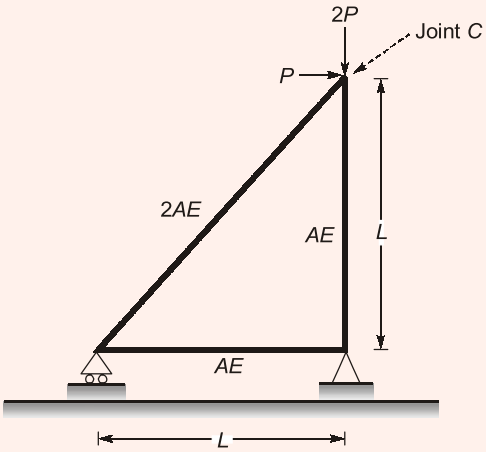

Consider the deformable pin-jointed truss with loading, geometry and section properties as shown in figure.

Given that $E = 2 \times 10^{11}$ N/m^2, $A = 10$ mm^2, $L = 1$ m and $P = 1$ kN. the horizontal displacement of Joint C (in mm, up to one decimal place) is _____

Ans. (2.7)

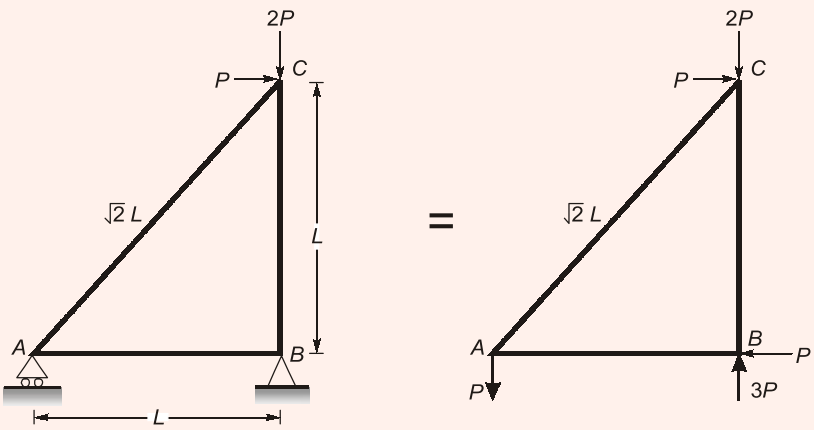

Force is each member due to applied loading.

F_{AB} = P (Comp.)

F_{BC} = 3P (Comp.)

$F_{AC} = \sqrt{2}P$ (Tension)

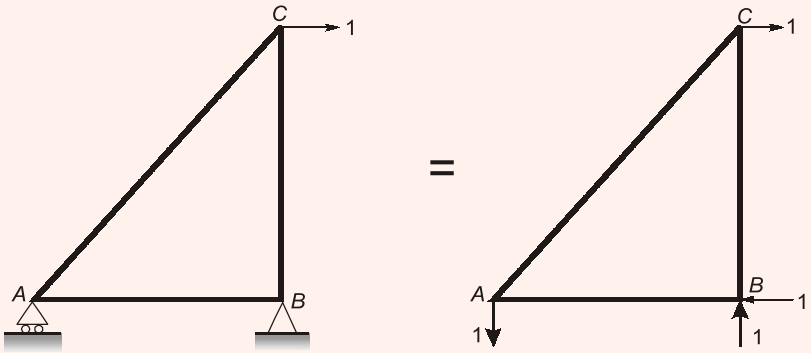

Force in each member due to unit load.

F_{AB} = 1 (Comp.)

F_{BC} = 1 (Comp.)

$F_{AC} = \sqrt{2}$ (Tension)

Member	P	k	L	AE	$\frac{PkL}{AE}$
AB	– P	–1	L	AE	$\frac{PL}{AE}$
BC	–3P	–1	L	AE	$\frac{3PL}{AE}$
CA	$\sqrt{2}P$	$\sqrt{2}$	$\sqrt{2}L$	2AE	$\frac{2\sqrt{2}PL}{2AE}$
					$\Sigma = \frac{5.414PL}{AE}$

$$\therefore \text{ Total deflection} = \delta_{H_C} = \Sigma\frac{PkL}{AE} = \frac{5.414\times(1000\text{N})\times(1000\text{mm})}{(10\text{mm}^2)\times(2\times10^5\ \text{N/mm}^2)} = 2.7 \text{ mm}$$

End of Solution

Q.30 Rainfall depth over a watershed is monitored through six number of well distributed rain gauges. Gauged data are given below:

Rain Gauge Number	1	2	3	4	5	6
Rainfall Depth (mm)	470	465	435	525	480	510
Area of Thiessen Polygon ($\times10^4 m^2$)	95	100	98	80	85	92

The Thiessen mean value (in mm, up to one decimal place) of the rainfall is_____

Ans. (479.1)

Thiessen mean value of rainfall;

$$P_{avg} = \frac{\sum_{i=1}^{6} P_i A_i}{\sum_{i=1}^{6} A_i}$$

$$\Rightarrow \quad P_{avg} = \frac{470 \times 95 + 465 \times 100 + 435 \times 98 + 525 \times 80 + 480 \times 85 + 510 \times 92}{95 + 100 + 98 + 80 + 85 + 92}$$

$$= 479.09 \text{ mm}$$

End of Solution

Q.31 The infiltration rate f in a basin under ponding condition is given by $f = 30 + 10e^{-2t}$, where, f is in mm/h and t is time in hour. Total depth of infiltration (in mm, up to one decimal place) during the last 20 minutes of a storm of 30 minutes duration is ____

Ans. (11.7)

Infiltration rate $f(t) = 30 + 10e^{-2t}$

Total infiltration depth in time 10 min. to 30 min. i.e., 0.166 hour to 0.5 hour

$$= \int_{0.166}^{0.5} \left(30 + 10e^{-2t}\right) dt$$

$$= 11.74 \text{ mm}$$

End of Solution

Q.32 A rigid smooth retaining wall of height 7 m with vertical backface retains saturated clay as backfill. The saturated unit weight and undrained cohesion of the backfill are 17.2 kN/m^3 and 20 kPa, respectively. The difference in the active lateral forces on the wall (in kN per meter length of wall, up to two decimal places), before and after the occurrence of tension cracks is _____

Ans. (–46.72)

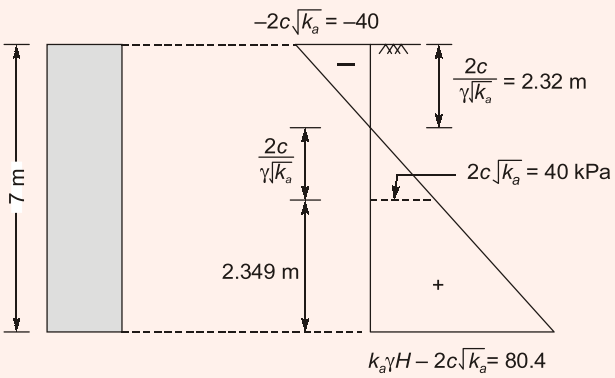

For clay $\phi = 0$

$$\therefore \quad k_a = \frac{1-\sin 0}{1+\sin 0} = 1$$

Earth pressure when tension cracks are not developed.

$$P_a = \frac{1}{2}(40+80.4)\times 2.349 = 141.4098$$

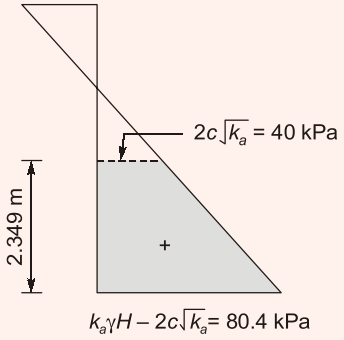

Earth pressure when tension cracks are developed

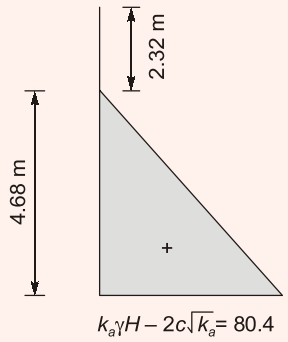

$$P_a = \frac{1}{2}\times 80.4\times 4.68 = 188.136$$

Difference = 141.4098 – 188.136

= –46.7262 kN/m^2

End of Solution

Q.33 An aircraft approaches the threshold of a runway strip at a speed of 200 km/h. The pilot decelerates the aircraft at a rate of 1.697 m/s^2 and takes 18 s to exit the runway strip. If the deceleration after exiting the runway is 1 m/s^2, then the distance (in m, up to one decimal place) of the gate position from the location of exit on the runway is _____

Ans. (312.8)

Speed of aircraft, u_i = 200 km/hr

$$= \frac{200\times 1000}{3600} = 55.56 \text{ m/s}$$

MADE EASY

India's Best Institute for IES, GATE & PSUs

National Scholarship Test (NST)

For GATE 2019 & ESE 2019 Aspirants

As it is rightly said, "An unfulfilled vocation drains the colour from a man's existence". Every budding engineer and engineering graduates dream about engineering service examination, public sectors, IITs, etc but often these sharp minds have to take step back due to unfavourable economic conditions. MADE EASY has taken an initiative to acknowledge these talented students by giving scholarship for coaching guidance and thereby assisting them in accomplishing their dreams. MADE EASY will provide scholarship worth Rs.5 crores for those students who wish to enroll in classroom courses for ESE-2019 and GATE-2019.

Category	Scholarship % in Tuition fee
A	100%
B	75%
C	50%
D	25%
E	10%

Scholarship will vary from 10% to 100% in tuition fee, based on merit list.

Avail Scholarship Worth

Rs. 5 Crores

NST 2

11 Mar, 2018

for batches commencing from Apr, 2018 to Jul, 2018

NST-2 : Test Centres

Agra, Ahmedabad, Allahabad, Amrawati, Bangalore, Bhilai, Bhopal, Bhubaneswar, Chandigarh, Chennai, Dehradun, Delhi, Dhanbad, Ghaziabad, Gorakhpur, Greater Noida , Gurgaon, Gwalior, Hyderabad, Indore, Jabalpur, Jaipur, Jalandhar, Jhansi, Jodhpur, Kanpur, Kochi, Kolkata, Lucknow, Mumbai, Nagpur, Noida, Patna, Pune, Ranchi, Roorkee, Tirupati, Varanasi, Vijayawada, Visakhapatnam, Warangal

Test Pattern : Objective Type Offline Test

Part-A:		
Engineering Discipline	:	50 Qns
Part-B:		
Engineering Mathematics	:	20 Qns
Reasoning & Aptitude	:	20 Qns
General English	:	10 Qns
Total Marks	:	100
Total Questions	:	100
Time Duration	:	2 hour
Per Question	:	1 mark
Negative Marking	:	0.33 marks

Test Syllabus

Part - A: Engineering Discipline

Civil Engineering : Strength of Materials, Design of Concrete Structures , Soil Mechanics, Environmental Engg, Fluid Mechanics & Highway Engg.

Mechanical Engineering : Basic Thermodynamics, Heat & Mass Transfer, Fluid Mechanics, Industrial Engg, Production Engg and Theory of Machines.

Electrical Engineering : Network Theory, Control System, Electrical Machines, Power Systems, Electrical Measurements, Analog Electronics.

Electronics Engineering : Network Theory, Control System, Electronic Devices & Circuits, Analog & Digital Electronics, Communication Systems.

Computer Science Engg : TOC, Algorithms and Programming Methodology, Operating System, DBMS, Computer Networks, Compiler design.

Part - B: Engineering Aptitude

Engineering Mathematics, Reasoning & Aptitude, General English as per GATE - 2018 Syllabus

Procedure of Registration

- Log on to www.madeeasy.in
- Fill NST online registration form & pay the registration fee.
- Log in credentials will be mailed to your respective e-mail id.
- Log in & download your Admit Card.
- Venue & timing will be mentioned on Admit Card.
- Candidate should produce Admit Card along with valid Photo ID proof to enter the examination hall.

Important Dates

Registration Opens from	20 Aug 2017
Last date to register online	20 Feb 2018
Download Admit Card	7 Mar to 11 Mar 2018
Test Date	11 Mar 2018
Results	26 Mar 2018

Note 1 : Separate stream-wise merit list will be prepared for each center of MADE EASY.

Note 2 : Ex. MADE EASY Students refers to those students who were previously enrolled in regular & weekend classroom courses like GATE, ESE+GATE+PSUs, Super Talent, GS, Conventional Practice, Post GATE, Rank Improvement batches.

Note 3 : This scholarship is applicable for GATE & GATE+ESE batches only.

Note 4 : Both Ex. MADE EASY & Non-MADE EASY students can appear for NST.

Fee: ₹200/-

For online registration, visit : www.madeeasy.in 011-45124612 nst@madeeasy.in

Deceleration of aircraft on the runway = 1.697 m/s^2

Aircraft takes 18 sec to exit the runway strip.

Speed of the aircraft at the exit of the runway

$$u_f = u_i + at$$
$$= 55.56 - 1.697 \times 18 = 25.014 \text{ m/s}$$

After runway aircraft decelerate with 1 m/s^2

Total distance travelled by the aircraft from the location of exit on the runway

$$U^2 = u^2 + 2aS$$
$$0 = 25.014^2 - 2 \times 1 \times S$$
$$S = 312.8 \text{ m}$$

End of Solution

Q.34 A 0.5 m × 0.5 m square concrete pile is to be driven in a homogeneous clayey soil having undrained shear strength, c_u = 50 kPa and unit weight, γ = 18.0 kN/m^3. The design capacity of the pile is 500 kN. The adhesion factor α is given 0.75. The length of the pile required for the above design load with a factor of safety of 2.0 is

(a) 5.2 m
(b) 5.8 m
(c) 11.8 m
(d) 12.5 m

Ans. (c)

$$C_u = 50 \text{ kPa}, \ \gamma = 18 \text{ kN/m}^3, \ \text{FOS} = 2$$

$$Q_{up} = 9C \times B^2 + \alpha\bar{C}(4BL) = 1000 \text{ kN}$$

$$1000 = 9 \times 50 \times 0.5 \times 0.5 + 0.75 \times 50 \ (4 \times 0.5 \ L)$$
$$L = 11.83 \text{ m}$$

End of Solution

Q.35 An RCC beam of rectangular cross-section has factored shear of 200 kN at its critical section. Its width b is 250 mm and effective depth d is 350 mm. Assume design shear strength τ_c of concrete as 0.62 N/mm^2 and maximum allowable shear stress $\tau_{c\,max}$ in concrete as 2.8 N/mm^2. If two legged 10 mm diameter vertical stirrups of Fe250 grade steel are used, then the required spacing (in cm, up to one decimal place) as per limit state method will be _____

Ans. (8.2)

Nominal shear stress = $\tau_v = \dfrac{V_u}{bd} = \dfrac{200 \times 10^3}{250 \times 350} = 2.286 \text{ N/mm}^2 < \tau_{c,max}$ (OK)

SF taken by stirrups = $(\tau_v - \tau_c)\ bd$

$$= (2.286 - 0.62) \times 250 \times 350 = 145.75 \text{ kN}$$

Now, $$V_{us} = \frac{0.87 f_y A_{sv} d}{S_v}$$

$$\Rightarrow \qquad S_v = \frac{0.87 \times 250 \times 350 \times 2 \times \frac{\pi}{4} \times 10^2}{145.75 \times 10^3}$$

$$= 82 \text{ mm} = 8.2 \text{ cm}$$

End of Solution

Q.36

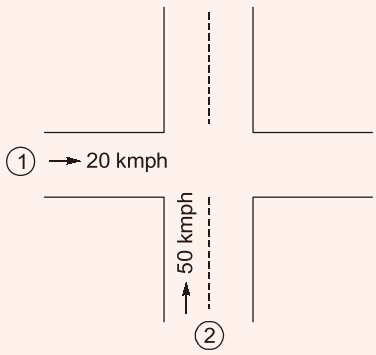

A priority intersection has a single-lane one-way traffic road crossing an undivided two-lane two-way traffic road. The traffic stream speed on the single-lane road is 20 kmph and the speed on the two-lane road is 50 kmph. The perception-reaction time is 2.5 s, coefficient of longitudinal friction is 0.38 and acceleration due to gravity is 9.81 m/s^2. A clear sight triangle has to be ensured at this intersection. The minimum lengths of the sides of the sight triangle along the two-lane road and the single-lane road, respectively will be

(a) 50 m and 20 m
(b) 61 m and 18 m
(c) 111 m and 15 m
(d) 122 m and 36 m

Ans. (b)

$$SSD_2 = 0.278 \times Vt_R + \frac{V^2}{254f}$$

$$= 0.278 \times 50 \times 2.5 + \frac{50^2}{254 \times 0.38} \simeq 61 \text{ m}$$

$$SSD_1 = 0.278 \times 20 \times 2.5 + \frac{20^2}{254 \times 0.38} \simeq 18 \text{ m}$$

End of Solution

Q.37 An RCC short column (with lateral ties) of rectangular cross-section of 250 mm × 300 mm in reinforced with four members of 16 mm diameter longitudinal bars. The grades of steel and concrete are Fe415 and M20, respectively. Neglect eccentricity effect. Considering limit state of collapse in compression (IS 456 : 2000), the axial load carrying capacity of the column (in kN, up to one decimal place) is _____

Ans. (918.1)

Since eccentricity effect is being neglected so column can be considered as concentrically loaded.

Ultimate axial load carrying capacity of column.

$$P_u = 0.45\ f_{ck}\ A_g + (0.75\ f_y - 0.45\ f_{ck})\ A_{sc}$$

$$= 0.45 \times 20 \times 250 \times 300 + (0.75 \times 415 - 0.45 \times 20)\ 4 \times \frac{\pi}{4} \times 16^2$$

$$= 918.1 \text{ kN}$$

End of Solution

Q.38 The ultimate BOD (L_0) a wastewater sample is estimated as 87% of COD. The COD of this wastewater is 300 mg/L. Considering first order BOD reaction rate constant k (use natural log) = 0.23 per day and temperature coefficient θ = 1.047, the BOD value (in mg/L, up to one decimal place) after three days of incubation at 27°C for the wastewater will be _____

Ans. (160.2)

Ultimate BOD = 0.87 COD = 0.87 × 300 = 261 mg/l

$$BOD_3 = L_0\ (1 - e^{-k_{27} \times 3})$$

$$k_{27} = k_{20}\ (1.047)^{T - 20}$$

For municipal sewage, at standard temperature, value of k (base e) = 0.23 per day. Thus, value 0.23 per day given is w.r.t. the standard temperature of 20°C.

$$= 0.23\ (1.047)^{27 - 20} = 0.317 \text{ days}^{-1}$$

$$BOD_3 = 261\ (1 - e^{-0.317 \times 3}) = 160.226 \text{ mg}/l$$

End of Solution

Q.39

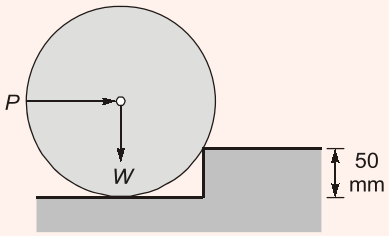

A cylinder of radius 250 mm and weight, W = 10 kN is rolled up an obstacle of height 50 mm by applying a horizontal force P at its centre as shown in the figure.

All interfaces are assumed frictionless. The minimum value of P is

(a) 4.5 kN
(b) 5.0 kN
(c) 6.0 kN
(d) 7.5 kN

Ans. (d)

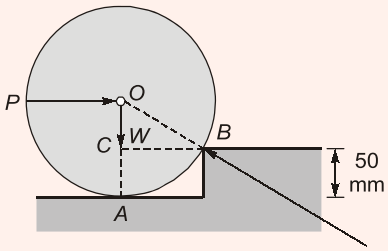

Given: r = 250 mm, W = 10 kN

Note: 1. When the cylinder will be about to move out of the cylinder, it will loose its contact at point A, only contact will be at point B.

2. Considering equation of cylinder of that instant under P, W and R_B (contact force at B).

$$\Sigma \vec{M}_B = 0$$

$$P \times OC - W \times BC = 0$$

In ΔOCB

$$OC^2 + CB^2 = OB^2$$

$$CB = \sqrt{250^2 - 200^2} = 150$$

$$P = \frac{10 \times 10^3 \times 150}{200} = 2.5 \times 3 \text{ kN} = 7.5 \text{ kN}$$

End of Solution

Q.40

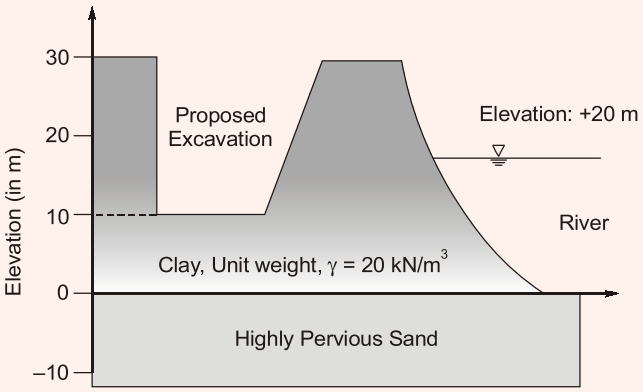

At a construction site, a contractor plans to make an excavation as shown in the figure.

The water level in the adjacent river is at an elevation of +20.0 m. Unit weight of water is 10 kN/m^3. The factor of safety (up to two decimal places) against sand boiling for the proposed excavation is _____

Ans. (1)

$$\text{FOS} = \frac{10 \times \gamma_{sat}}{20 \times \gamma_w} = \frac{10 \times 20}{20 \times 10} = 1$$

End of Solution

Q.41 The solution (up to three decimal places) at $x = 1$ of the differential equation $\frac{d^2y}{dx^2} + 2\frac{dy}{dx} + y = 0$ subject to boundary conditions y(0) = 1 and $\frac{dy}{dx} = (0) = -1$ is ____

Ans. (0.36)

$(D^2 + 2D + 1)y = 0$ ($\therefore$ Roots are –1, –1)

$$\text{CF} = (C_1 + C_2 x)\, e^{-x}$$

$$y = C_1 e^{-x} + C_2 x\, e^{-x} \quad \text{...(i)}$$

$y(0) = 1$ $\quad 1 = C_1$ ...(ii)

$$y' = C_1 e^{-x} + C_2 (e^{-x} - x e^{-x})$$

$y'(0) = -1,$ $\quad -1 = -C_1 + C_2$ ...(iii)

From eq. (ii) and (iii),

$$C_1 = 1,\ C_2 = 0$$

$\therefore$ $\quad y = e^{-x}$

At $x = 1$, $y = e^{-1} = \frac{1}{e} = 0.368$

End of Solution

Q.42 The void ratio of a soil is 0.55 at an effective normal stress of 140 kPa. The compression index of the soil is 0.25. In order to reduce the void ratio to 0.4, an increase in the magnitude of effective normal stress (in kPa, up to one decimal place) should be _____

Ans. (417.3)

$$\Delta H = \frac{H_0 \Delta e}{1 + e_0} = \frac{H_o C_c}{1 + e_0} \log\left(\frac{\sigma_0 + \Delta\sigma}{\sigma_0}\right)$$

$$\Delta H = H_0\left(\frac{0.55 - 0.40}{1 + 0.50}\right) = \frac{H_0 \times 0.25}{1 + 0.50} \log\left(\frac{140 + \Delta\sigma}{140}\right)$$

$$\frac{0.15}{0.25} = \frac{3}{5} = \log\left(\frac{140 + \Delta\sigma}{140}\right)$$

$$\Delta\sigma = 417.35 \text{ kPa}$$

End of Solution

MADE EASY

India's Best Institute for IES, GATE & PSUs

General Studies & Engineering Aptitude Batches for ESE - 2019

MADE EASY announces exclusive batches for General Studies and Engineering Aptitude. These batches are exclusively designed to cover the Paper-I syllabus of Preliminary exam. The classes will be conducted by experienced faculties of MADE EASY focusing on revised exam pattern of Engineering Services Examination. Study material with effective presentation and latest updates will be provided to score well in Paper-I.

Syllabus Covered

1. Current issues of national and international importance relating to social economic and industrial development.
2. Engineering Aptitude covering Logical reasoning and Analytical ability.
3. Engineering Mathematics and Numerical Analysis.
4. General Principles of Design, Drawing, Importance of Safety.
5. Standards and Quality practices in production, construction, maintenance and services.
6. Basic of Energy and Environment : Conservation, Environmental pollution and degradation, Climate Change, Environmental impact assessment.
7. Basic of Project Management.
8. Basics of Material Science and Engineering.
9. Information and Communication Technologies (ICT) based tools and their applications in Engineering such as networking, e-governance and technology based education.
10. Ethics and values in engineering profession.

Batch Details

Course Duration
Regular Batches : 2.5 months
Weekend Batches : 4 months

Timings
Regular : 6 to 7 days a week and 4-6 hours a day
Weekend : Sat, Sun & public holiday, 8 hours each day

Teaching Hours
250-300 hours

Batch Type	Commencing from	Venue	Timing
Regular Batch	20th Feb, 2018	Ghitorni Centre (Delhi)	8:00 AM to 12:00 Noon
Weekend Batch	25th Feb, 2018	Ghitorni Centre (Delhi)	8:00 AM to 5:00 PM

Non-MADE EASY Students	Ex. MADE EASY Students Enrolled in Postal, Rank Improvement, Conventional, GS, Post-GATE, GATE, I+G+P Batches	
₹ 22,500 GS & Engg Aptitude Books will be issued.	₹ 16,500	• GS & Engg Aptitude Books will NOT be issued. • Interested students can avail books by paying the fee of Rs. 2,000/-

Note: Timing & Venue are subjected to periodic changes as per requirements.

ADMISSION OPEN

44-A/1, Kalu Sarai, Sarvapriya Vihar, New Delhi - 110016

Documents Required

- 2 Photographs + Valid photo ID proof
- Ex MADE EASY students should produce their MADE EASY ID card

011-45124612

www.madeeasy.in

Q.43 A water sample analysis data is given below:

Ion	Concentration, mg/L	Atomic Weight
Ca^{2+}	60	40
Mg^{2+}	30	24.31
HCO_3^-	400	61

The carbonate hardness (expressed as mg/L of $CaCO_3$, up to one decimal place) for the water sample is _____

Ans. (273.4)

Carbonate hardness = min. (Total hardness, alkalinity)

$$\text{Total hardness} = \left(\frac{60}{20}\times 50 + \frac{30}{12.155}\times 50\right) \text{ mg/}l \text{ as } CaCO_3$$

$$= 150 + 123.406$$

$$= 273.406 \text{ mg/}l \text{ as } CaCO_3$$

$$\text{Alkalinity} = \left(\frac{400}{61}\times 50\right) \text{ mg/}l \text{ as } CaCO_3$$

$$= 327.868 \text{ mg/}l \text{ as } CaCO_3$$

$\therefore$ CH = 273.4 mg/l as CaCO3

End of Solution

Q.44

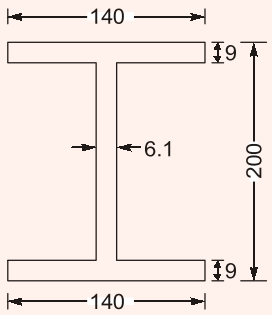

The dimensionless of a symmetrical welded I-section are shown in the figure.

(All dimension are in mm)

The plastic section modulus about the weaker axis (in cm^3, up to one decimal place) is _____

Ans. (89.9)

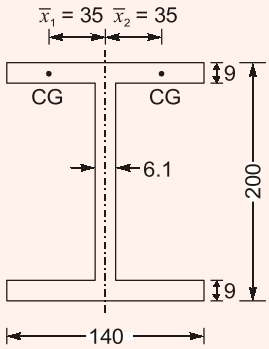

(All dimension are in mm)

$$Z_p = \frac{A}{2}(\bar{x}_1 + \bar{x}_2)$$

$$= \left[\frac{140 \times 9}{2}(35+35)\right] \times 2 + \left[\frac{(200-18) \times 6.1}{2}\right] \times \left(\frac{3.05}{2} + \frac{3.05}{2}\right)$$

$$= 88200 + 1693.055$$

$$= 89893.055 \text{ mm}^3$$

$$\simeq 89.9 \text{ cm}^3$$

End of Solution

Q.45

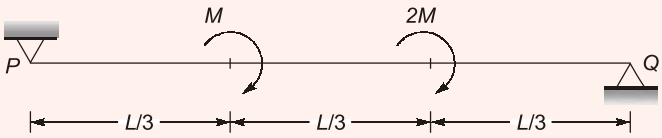

The figure shows a simply supported beam PQ of uniform flexural rigidity EI carrying two moments M and 2M

The slope at P will be

(a) 0
(b) ML/(9EI)
(c) ML/(6EI)
(d) ML/(3EI)

Ans. (c)

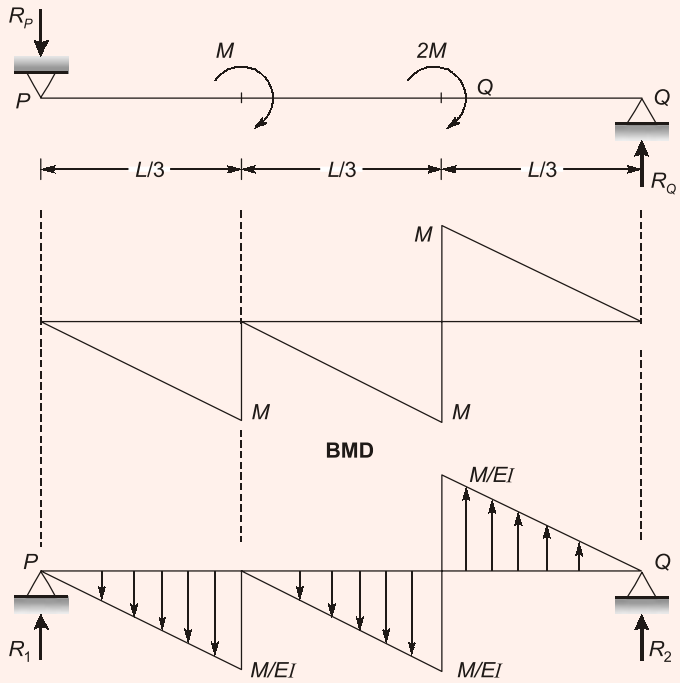

Conjugate Beam

Now $$R_1 + R_2 = \frac{1}{2}\times\frac{L}{3}\times\frac{M}{EI} = \frac{ML}{6EI}$$

$$\Sigma M_Q = 0$$

$$R_1L - \frac{1}{2}\times\frac{L}{3}\times\frac{M}{EI}\left(\frac{2L}{3}+\frac{L}{9}\right) - \frac{1}{2}\times\frac{L}{3}\times\frac{M}{EI}\left(\frac{L}{3}+\frac{L}{9}\right) + \frac{1}{2}\times\frac{L}{3}\times\frac{M}{EI}\times\frac{2L}{9} = 0$$

$$R_1 = \frac{7ML}{54EI} + \frac{4ML}{54EI} - \frac{ML}{27EI} = \frac{ML}{6EI}$$

$\therefore$ Slope at P, $\theta_P = R_1 = \dfrac{ML}{6EI}$

End of Solution

Q.46 A conventional drained triaxial compression test was conducted on a normally consolidated clay sample under an effective confining pressure of 200 KPa. The deviator stress at failure was found to be 400 kPa. An identical specimen of the same clay sample is isotropically consolidated to a confining pressure of 200 kPa and subjected to standard undrained triaxial compression test. If the deviator stress at failure is 150 kPa, the pore pressure developed (in kPa, up to one decimal place) is _____

Ans. (125)

Ist Specimen : Drained condition

$\bar{\sigma}_3 = 200$ kPa : $\sigma_d = 400$ kPa : $\bar{\sigma}_1 = 600$ kPa

IInd Specimen : Undrained condition

$\sigma_3 = 200$ kPa : $\sigma_d = 150$ kPa : $\sigma_1 = \sigma_3 + \sigma_d = 350$ kPa

Let pore pressure developed is u

$$\therefore \quad \bar{\sigma}_3 = (200 - u)$$

$$\bar{\sigma}_1 = (350 - u)$$

From stress relationship

$$\bar{\sigma}_1 = \bar{\sigma}_3 \tan^2\left(45° + \frac{\phi}{2}\right) + 2c\tan\left(45° + \frac{\phi}{2}\right)$$

For clay under drained condition $c = 0$

$$\therefore \quad \bar{\sigma}_1 = \bar{\sigma}_3 \tan^2\left(45° + \frac{\phi}{2}\right)$$

$$600 = 200\tan^2\left(45° + \frac{\phi}{2}\right)$$

$$\phi = 30°$$

For second specimen,

$$\bar{\sigma}_1 = \bar{\sigma}_3 \tan^2\left(45° + \frac{\phi}{2}\right)$$

$$(350 - u) = (200 - u)\ \tan^2\left(45° + \frac{30°}{2}\right)$$

$$u = 125 \text{ kPa}$$

End of Solution

Q.47 Given the following data: design life $n = 15$ years, lane distribution factor $D = 0.75$, annual rate of growth of commercial vehicles $r = 6\%$, vehicle damage factor $F = 4$ and initial traffic in the year of completion of construction = 3000 Commercial Vehicles Per Day (CVPD). As per IRC : 37-2012, the design traffic in terms of cumulative number of standard axles (in million standard axles, up to two decimal places) is _____

Ans. (76.45)

$$N_s = \frac{365A\left[\left(1+\frac{r}{100}\right)^n - 1\right] \times VDF \times LDF}{\frac{r}{100}}$$

$$= \frac{365 \times 3000\left[1.06^{15} - 1\right] \times 4 \times 0.75}{0.06} \times 10^{-6}$$

$$= 76.45 \text{ msa}$$

End of Solution

Q.48

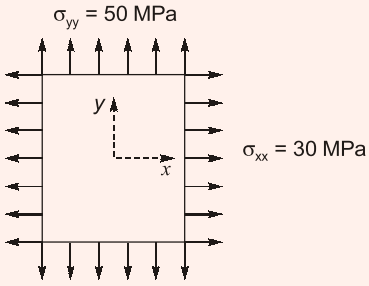

A plate in equilibrium is subjected to uniform stresses along its edges with magnitude σ_{xx} = 30 MPa and σ_{yy} = 50 MPa as shown in the figure

The Young's modulus of the material is 2×10^{11} N/m^2 and the Poisson's ratio is 0.3. If σ_{zz} is negligibly small and assumed to be zero, then the strain ε_{zz} is

(a) -120×10^{-6}
(b) -60×10^{-6}
(c) 0.0
(d) 120×10^{-6}

Ans. (a)

σ_{xx} = 30 MPa, σ_{yy} = 50 MPa, σ_{zz} = 0

$$\varepsilon_{zz} = \frac{\sigma_{zz}}{E} - \mu\frac{\sigma_{xx}}{E} - \mu\frac{\sigma_{yy}}{E} = -\frac{\mu}{E}(\sigma_{xx} + \sigma_{yy})$$

$$= -\frac{0.3}{2\times10^5}(30+50) = -120\times10^{-6}$$

End of Solution

Q.49 In a laboratory, a flow experiment is performed over a hydraulic structure. The measured values of discharge and velocity are 0.05 m^3/s and 0.25 m/s, respectively. If the full scale structure (30 times bigger) is subjected to a discharge of 270 m^3/s, then the time scale (model to full scale) value (up to two decimal places) is _____

Ans. (0.18)

Froude Law $(Fr)_m = (Fr)_p$

$$\left(\frac{V}{\sqrt{Lg}}\right)_m = \left(\frac{V}{\sqrt{Lg}}\right)_p \qquad (g_m = g_p)$$

$$V_r = \sqrt{L_r}$$

or

$$\frac{L_r}{T_r} = \sqrt{L_r}$$

$$T_r = \sqrt{L_r}$$

$$T_r = \sqrt{\frac{1}{30}} = 0.1826$$

End of Solution

NEXT IAS

BIG LEARNINGS MADE EASY

AN INITIATIVE OF MADE EASY GROUP • UNDER THE GUIDANCE OF Mr. B. SINGH (CMD, MADE EASY GROUP)

- Quality Teaching
- Well Planned Curriculum
- Professionally Managed

General Studies
Prelims Specific Batch for CSE 2018

Regular Batch

Commencing from
15th Feb, 2018

Venue : Saket Centre
Timing : 8:00 AM - 12:00 PM

General Studies
Pre cum Main Batches for CSE 2019

Regular Batches :
21st May / 18th June, 2018

Weekend Batches :
23rd June, 2018

Venue : Saket Centre and Old Rajinder Nagar Centre

Features :

- Classes to be taken by renowned faculty group.
- Targeted, focused and current based approach.
- Inclusive of Test Series and detailed study material.
- Provision of regular interaction with faculty, through NEXT IAS online learning platform.
- Well framed modules with systematic subject sequence.
- Timely completion of syllabus giving ample time for revision.
- Daily news & editorial updates (with analysis) of important newspapers.
- Weekly test for self appraisal for both Pre and Main exam.
- Facility of course fee payment in installments.

3 Days Free Demo Classes

Admission Open

Old Rajinder Nagar Centre : Ground Floor, 6, Old Rajinder Nagar (Near Salwan School Gate No. 2) New Delhi - 110060
Ph : 011-49858612, 8800338066

Saket Centre (Classes) : 316/274, Westend Marg (Near ITDC), Saidulajab, Near Saket Metro Station, New Delhi-110030; Ph : 011-45124642, 8800776445
Admission & Enquiry : 44-A/1, Kalu Sarai, Near Hauz Khas Metro Station, New Delhi-110016; Ph : 011-45124642, 8800776445

info@nextias.com www.nextias.com

Q.50 The following details refer to a closed traverse:

Line	Consecutive coordinate			
	Northing (m)	Southing (m)	Easting (m)	Westing (m)
PQ	—	437	173	—
QR	101	—	558	—
RS	419	—	—	96
SP	—	83	—	634

The length and direction (whole circle bearing) of closure, respectively are

(a) 1 m and 90° (b) 2 m and 90°

(c) 1 m and 270° (d) 2 m and 270°

Ans. (a)

$$\text{Latitude}_{PQ} = L_{PQ} = -437 \text{ m}$$
$$L_{SP} = -83 \text{ m}$$
$$L_{QR} = +101 \text{ m}$$
$$L_{RS} = +419 \text{ m}$$
$$\Sigma\text{Latitudes} = -437 - 83 + 101 + 419 = 0 \text{ m}$$
$$\text{Departure}_{PQ} = D_{PQ} = +173 \text{ m}$$
$$D_{QR} = +558 \text{ m}$$
$$D_{RS} = -96 \text{ m}$$
$$D_{SP} = -634 \text{ m}$$
$$\Sigma\text{Departures} = 1 \text{ m}$$

For closure of traverse

$$\Sigma\text{Latitude} = 0$$
$$\Sigma\text{Departure} = 0$$

Then,

$$\text{Departure of closure} = -1 \text{ m}$$
$$\text{Latitude of closure} = 0$$

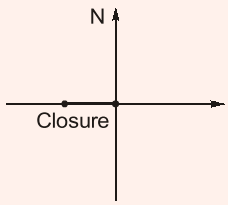

So the length and direction (whole circle bearing of closure is 1 m and 270° respectively.

End of Solution

Q.51 A square area (on the surface of the earth) with side 100 m and uniform height, appears as 1 cm^2 on a vertical aerial photograph. The topographic map shows that a contour of 650 m passes through the area. If focal length of the camera lens is 150 mm, the height from which the aerial photograph was taken, is

(a) 800 m (b) 1500 m

(c) 2150 m (d) 3150 m

Ans. (c)

$$A = 100 \times 100 \text{ m}^2$$

Area on photo, $a = 1 \text{ cm}^2$

Scale $1 \text{ cm} = 100 \text{ m}$

$$f = 150 \text{ mm}$$
$$h = 650 \text{ m}$$

Scale $= \frac{1}{100} = \frac{1}{100 \times 10^2} = \frac{1}{10000} = \frac{f}{H-h}$

$$\Rightarrow \quad \frac{1}{10000} = \frac{150 \times 10^{-3}}{H - 650}$$

$$\Rightarrow \quad H = 2150 \text{ m}$$

End of Solution

Q.52 The solution at $x = 1$, $t = 1$ of the partial differential equation $\frac{\partial^2 u}{\partial x^2} = 25\frac{\partial^2 u}{\partial t^2}$ subject to initial conditions of $u(0) = 3x$ and $\frac{\partial u}{\partial t}(0) = 3$ is _____

(a) 1
(b) 2
(c) 4
(d) 6

Ans. (d)

$$\frac{c^2 \partial^2 u}{\partial x^2} = \frac{\partial^2 u}{\partial t^2}$$

$$u(x, 0) = f(x)$$
$$u_t(x, 0) = g(x)$$
$$\frac{\partial^2 u}{\partial x^2} = 25\frac{\partial^2 u}{\partial t^2}$$
$$f(x) = 3x$$
$$g(x) = 3$$
$$c^2 = \frac{1}{25}$$

D'Alembert's formula,

$$u(x, t) = \frac{1}{2}[f(x+ct) + f(x-ct)] + \frac{1}{2c}\int_{x-ct}^{x+ct} g(y)dy$$

$$= \frac{1}{2}\left[3\left(x + \frac{t}{5}\right) + 3\left(x - \frac{t}{5}\right) + \frac{1}{2(1/5)}\int_{x-\frac{t}{5}}^{x+\frac{t}{5}} 3dy\right]$$

$$= \frac{1}{2}[6x] + \frac{3}{2}(5)\left[x + \frac{t}{5} - x + \frac{t}{5}\right]$$

$$u(x, t) = 3x + 3t$$

At $x = 1$, $t = 1$

$$u(x, t) = 6$$

End of Solution

Q.53 The value of the integral $\int_0^{\pi} x\cos^2 x dx$ is

(a) $\frac{\pi^2}{8}$ (b) $\frac{\pi^2}{4}$

(c) $\frac{\pi^2}{2}$ (d) π^2

Ans. (b)

The value of $\int_0^{\pi} x\cos^2 x dx$

$$= \int_0^{\pi}\left(\frac{x}{2}+\frac{x\cos 2x}{2}\right)dx$$

$$= \left.\frac{x^2}{4}\right|_0^{\pi} + \frac{1}{2}\left(\frac{x\sin 2x}{2}+\frac{\cos 2x}{4}\right)$$

$$= \frac{\pi^2}{4}+\frac{1}{2}\left\{\left(0+\frac{1}{4}\right)-\left(0+\frac{1}{4}\right)\right\}$$

$$= \frac{\pi^2}{4}+\frac{1}{2}\left(\frac{1}{4}-\frac{1}{4}\right)$$

$$= \frac{\pi^2}{4}$$

End of Solution

Q.54

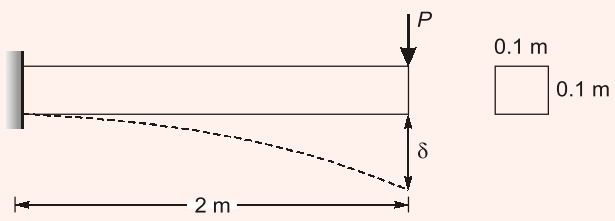

A cantilever beam of length 2 m with a square section of side length 0.1 m is loaded vertically at the free end. The vertical displacement at the free end is 5 mm. The beam is made of steel with Young's modulus of 2.0×10^{11} N/m^2. The maximum bending stress at the fixed end of the cantilever is

(a) 20.0 MPa (b) 37.5 MPa

(c) 60.0 MPa (d) 75.0 MPa

Ans. (b)

$$I = \frac{(0.1)^4}{12}$$

Deflection $\delta = \frac{Pl^3}{3EI}$

$$\Rightarrow \qquad 5 \times 10^{-3} \text{ m} = \frac{P(2)^3}{3 \times 2 \times 10^{11} \times \frac{(0.1)^4}{12}}$$

$$\Rightarrow \qquad P = 3125 \text{ N}$$

Now, $M = Pl$ $\qquad = 3125 \times 2 = 6250$ Nm

As, $$\frac{M}{I} = \frac{\sigma}{y} = \frac{E}{R}$$

$$\Rightarrow \qquad \sigma_{max} = \frac{M}{Z} = \frac{6250}{\frac{(0.1)^3}{6}} = 37.5 \times 10^6 \text{ N/m}^2 = 37.5 \text{ MPa}$$

End of Solution

Q.55

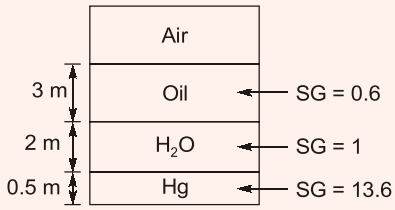

A closed tank contains 0.5 m thick layer of mercury (specific gravity = 13.6) at the bottom. A 2.0 m thick layer of water lies above the mercury layer. A 3.0 m thick layer of oil (specific gravity = 0.6) lies above the water layer. The space above the oil layer contains air under pressure. The gauge pressure at the bottom of the tank is 196.2 kN/m^2. The density of water is 1000 kg/m^3 and the acceleration due to gravity is 9.81 m/s^2. The value of pressure in the air space is

(a) 92.214 kN/m^2
(b) 95.644 kN/m^2
(c) 98.922 kN/m^2
(d) 99.321 kN/m^2

Ans. (a)

P_{air} is in gauge pressure.

$P_{air} + (0.6 \times 10^3)(9.81)(3) + (10^3)(9.81)(2) + (13.6 \times 10^3)(9.81)(0.5) = 196.2 \times 10^3$

$P_{air} = 92.214$ kN/m^2

End of Solution

■■■■