ITL PUBLIC SCHOOL
SECTOR – 9 , DWARKA

SESSION 2014 -2015

SUMMATIVE ASSESSMENT I

DATE : 16th September,2014

CLASS : V
SUBJECT : Science
TIME : 2 Hours
M.M: 60
Students Name :_____
Roll No. :_____
No. of Pages : 4
Invigilator's Signature : ____

General Instructions-
a) All the questions are compulsory.
b) Read the question paper thoroughly and write legibly.
c) Write the correct question number before attempting the answers.
d) Draw diagrams using a pencil and label the parts appropriately.

Q.1 Choose the correct option- 10

1. Which of the following plant reproduces through stem?

a) Sugarcane b) Bryophyllum c) Rose d) Carrot

2. Identify the Rabi crop among the following-

a) Rice b) Cotton c) Gram d) Maize

3. Which of the following animal is a rodent?

a) Cow b) Eagle c) Crow d) Squirrel

4. A disease caused due to deficiency of vitamin D-

a) Goitre b) Anaemia c) Scurvy d) Rickets

5. Identify the reptile among the following-

a) Butterfly b) Snake c) Frog d) Penguin

6.

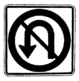

What does the traffic sign on the right indicate?

a) One way b) No horn c) No stopping d) No U turn

7. Which of the following gas is used to fill electric bulbs?

a) Neon b) Carbon dioxide c) Ozone d) Argon

8. A gas that controls fire-

a) Nitrogen b) Hydrogen c) Oxygen d) Helium

9. Which of the following is an extinct volcano?

a) Mt. Fujiyama b) Mt. Etna c) Mt. Kilimanjaro d) Barren Island

10. The meaning of 'Tsunami' is-

a) Tidal waves b) Harbour waves c) Huge waves d) High waves

Q.2 Give the scientific term for- 5

a) The home or natural surroundings of an animal-

b) The diseases that cannot be transferred from a sick person to a healthy person-

c) The immediate help given to an injured person before the doctor arrives-

d) The point or spot on the Earth's surface that lies just above the focus, in an earthquake-

e) The layer of air around the Earth-

Q.3 Define - 5

a) Seismograph

b) Fracture

c) Chlorination

d) Migration

e) Agriculture

Q.4 Give reason- 5

a) Farmers add manure to the soil.

b) Moulds grow on a moist bread piece.

c) Bodies of birds are covered with feathers.

d) We should not consume excess of vitamins.

e) Due to global warming, many countries are in danger of being flooded.

Q.5 Correct the given statements and rewrite them- 5

a) Bryophyllum reproduces through roots.

b) Cotton grows well in sandy soil.

c) Penguins have webbed feet to swim in water.

d) Jet planes fly in the Ionosphere.

e) The mantle of the Earth contains molten rock known as lava.

Q.6 Answer the following in short- **2x9=18**

a) Name the different methods of seed dispersal.

b)

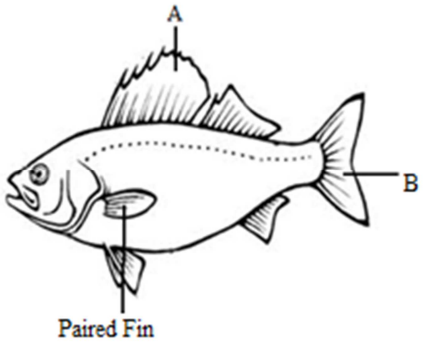

Observe the picture carefully and answer the given questions-

1. Identify A and B.

2. Write the function of unpaired fin.

c) Mention any four ways that lead to the spread of communicable diseases.

d)

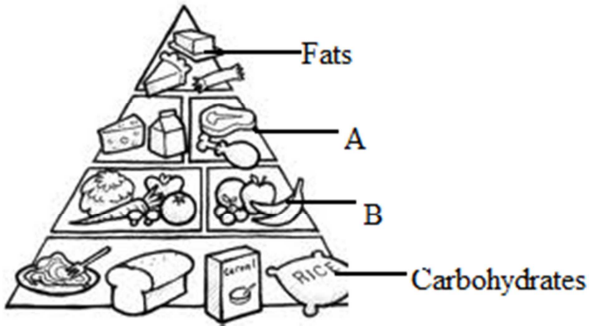

Observe the given picture and answer the questions that follows-

1. Label the nutrients present in the part A and B.

2. What is a food pyramid?

e) What first aid should be administered in case of a chemical burn? (Mention any two)

f) Mention any two effects of volcanic eruption.

g)

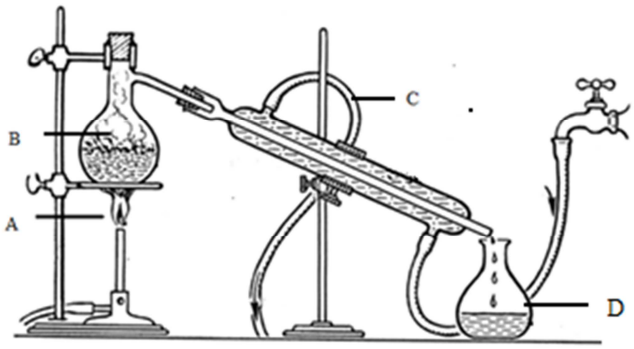

In the given diagram of distillation, label A, B, C and D

h)

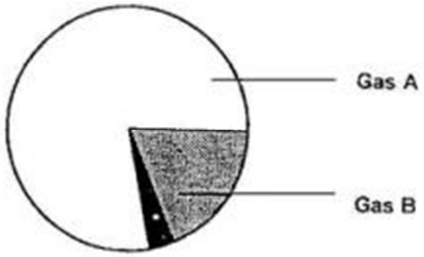

The following picture shows the composition of air-

1. Identify the gases A and B

2. Mention any two properties of air.

i) 'Water, water, everywhere,
not a single drop to drink'

The above mentioned famous quote by the poet S.T. Coleridge correctly expresses the plight of modern world. It is said, that less than 1% of the total water of the world is fit for human consumption. Thus, water is an important natural resource. As a responsible citizen of your country, write any two ways of preserving water.

Q.7 Answer in detail- 12

a) 'Different animals have different organs for breathing.' Justify the statement by describing the organs of breathing in the following animals- 1. Fish 2. Frog 3.Grasshopper

b) Describe the different stages of seed germination.

c) Differentiate between herbivores, carnivores and omnivores on the basis of their feeding habits and the type of teeth present in them.

d) Draw and label the following diagrams-

1. Sedimentation and Decantation

2. Filtration