K V PICKET, SECUNDERABAD HALF YEARLY EXAMINATION

CLASS: V **SUBJECT:MATHEMATICS**

MARKS:20

1.Find the factors of 35?

a)1,5,7,35 b)1,5,7 c)1,5,35 d)5,7,35

2.Find the common multiples of 3 and 9?

a)9 , 18 b)9,18,27 c)18,27 d)3,6,18

3. 1 crore = _____

a)10millions b)100lakhs

c)10lakhs d)100lakhs and 10millions

4.A car travels with speed of 60 km/hr .How many hours it will take to travel 300kms?

a)3hours b)6hours c)5hours d)4hours

5.A polygon with 8 sides is known as _____

a)Hexagon b)Octagon c)Pentagon d)Heptagon

6.Find the area of a square whose side is 8cm?

a)56sq.cm b)32sq.cm c)64sq.cm d)72sq.cm

7.choose the equivalent fraction of 1/6?

a)2/12 b)3/18 c)5/30 d)All the above

8.There are 20 pencils in a box.Find the 1/5 of it.

a)5 b)4 c)10 d)15

9.How many straight angles make a complete angle?

a)4 b)3 c)2 d)1

10.Write the smallest number using the 5 digits 4,5,8,7,3,2,0

a)3207854 b)2034578 c)8754320 d)4578230

11.ABC,CDE,EFG,____,____,_____

a)EFG,GHI,IJK b)GHI,IJK,KLM c)FGH,HIJ,JKL d)EFG,HIJ,JKL

12.Find the LCM of 6 and 8?

a)24 b)48 c)12 d)16

13.The space enclosed within a boundary is called_____

a)Perimeter b)Vertex c)Edge d)Area

14.Which of the following alphabet has the line of symmetry?

a) G b) P c) R d) H

15.A quarter turn =_____ rotation.

a)270 degrees b)90 degrees c)360degrees d)180 degrees

16.Choose the reflex angle from the below figures?

a) 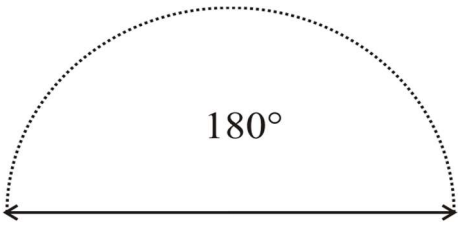

b) 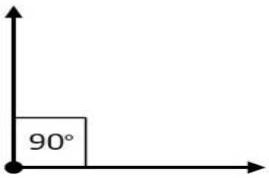

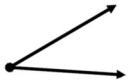

c)

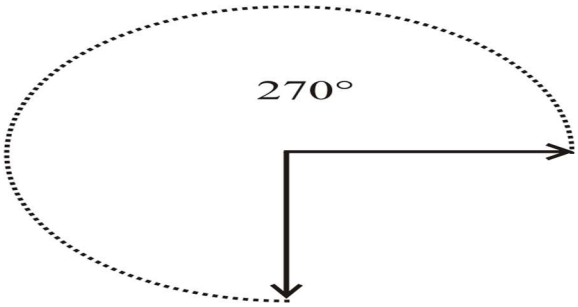

d)

17.Choose the like fractions from the below .

a) 2/3 ,5/3 ,3/5 b) 1/3 ,2/3 ,3/2 c) 2/6, 1/6, 4/6 d) 1/2, 5/2, 7/2

18.The cost of a shirt is Rs.350.What is the cost of 15 shirts?

a)4500 b)5250 c)3550 d)5500

19.Find the perimeter of a rectangle whose length is 6 cm and the breadth is 8cm?

a)28cm b)32cm c)14cm d)48cm

20.A line which divides a figure into two mirror image halves is known as _____

a)Vertical line b)Horizontal line c)Line of symmetry d)None of the above